Geological Structures: a Practical Introduction

Geological Structures: A Practical Introduction

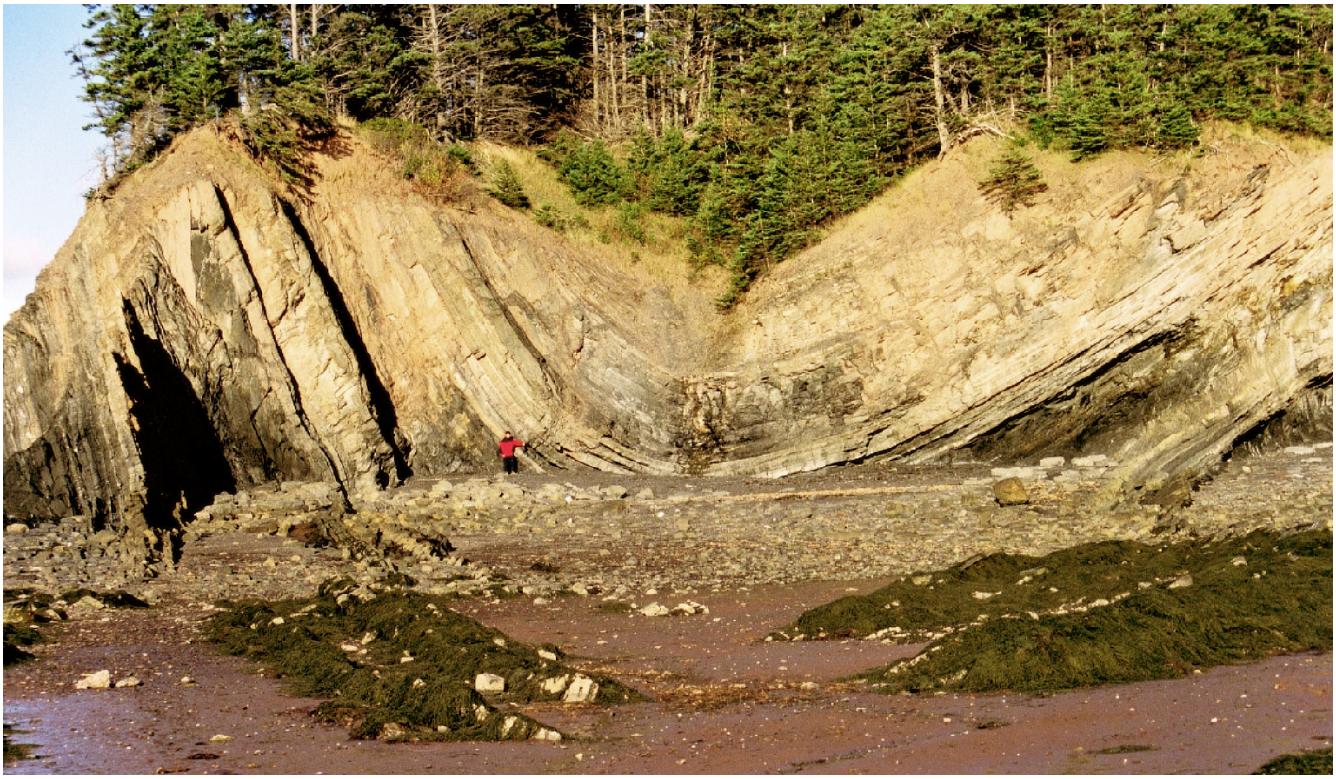

© John W.F. Waldron and Morgan Snyder

2020

University of Alberta

Geological Structures: a Practical Introduction by John Waldron and Morgan Snyder is licensed under a Creative Commons Attribution-NonCommercial 4.0 International License, except where otherwise noted.

Contents

Acknowledgements vii

About this document ix

A. Geological Structures 1

B. Orientation of Structures 5

• Lab 1. Orientation of Lines and Planes 19

C. Primary Structures 23

• Lab 2. Cross-sections and Three-point Problems 39

D. Stereographic Projection 45

• Lab 3. Working with Stereographic Projections 51

E. Folds 63

• Lab 4. Introduction to Folds 79

• Lab 5. More about Folds 81

F. Boudinage 85

G. Kinematic Analysis and Strain 87

H. Fabrics 95

• Lab 6. Fabrics and Folds 105

I. Dynamic Analysis: Stress 107

J. Fractures 113

• Lab 7. Fractures 121

K. Faults 129

Lab 8. Measuring Fault Slip 143

L. Tectonic Environments of Faulting 147

• Lab 9. Field Mapping 157

• Lab 10. Fold and Thrust Belts 161

M. Shear Zones 167

N. Extraterrestrial Impact Structures 175

Glossary of terms 181

Acknowledgements

This manual incorporates exercises and contributions from previous instructors of the course EAS 233 Geologic Structures at the University of Alberta, including Henry Charlesworth, Larry Heaman, Fred Clark, Shawna White, and others. It has also benefited from the proof-reading assistance of Marilyn Huff and from input from several generations of teaching assistants. These contributions are gratefully acknowledged.

The Open Educational Resource version of this manual benefitted from an Open Educational Resources grant from the University of Alberta, and the helpful advice and assistance of Krysta McNutt, Michelle Brailey and Jemma Forgie.

About this document

Learning Outcomes

By the end of this course on **Geological Structures** you should be able to:

- Describe common geological structures in maps, outcrops and samples, using terms that can be understood by other geologists;
- Construct geological cross-sections based on evidence in maps;
- Calculate angles and distances between geological structures using data from geological maps;
- Interpret the history of changes in the Earth's crust that produced geological structures observed at the Earth's surface.

Preliminaries

This manual is about structures that occur within the Earth's crust. Structures are the features that allow geologists to figure out how parts of the Earth have changed position, orientation, size and shape over time. This work requires careful observation and measurements of features at the surface of the Earth, and deductions about what's below the surface. The practical skills you will learn in this course form the foundation for much of what is known about the history of the Earth, and are important tools for exploring the subsurface. They are essential for Earth scientists of all kinds.

The course that this document supports is about *doing* structural geology. It's not possible to be a good geologist (or to pass the course) just by learning facts. You have to be able to solve problems. Do your lab work conscientiously and get as much as possible done during lab sessions when instructors are available to help you.

This manual consists of both readings and lab exercises, which alternate through the text. The readings are designed to be read and understood outside the lab sessions, whereas the labs contain specific instructions and questions to be completed. Before each lab, be sure you have covered the readings that come immediately before it.

Many problems in structural geology involve thinking in three dimensions. This is the largest challenge that you will face in working with the material in this book. Different people use different strategies for thinking in 3D. Your instructors will sometimes be able to offer a range of strategies and techniques. Make use of their skills whenever you have difficulty.

This manual was written to support the course "EAS233 Geologic Structures" at the University of Alberta in Canada. The course is typically taught between January and April. During January and February it is too cold for effective geological fieldwork, so the outdoor lab (lab 9) takes place toward the end of the class. In a warmer climate, the data collection part of this lab could be done earlier in the course.

A word on language: Canadian English, and Canadian geology, follow a mixture of British and American traditions. For example, British geologists will always speak of "geological structures" whereas Americans may say "geologic structures". The British Carboniferous Period is equivalent to the Mississippian and Pennsylvanian in the U.S. Canadian geology follows a mixture of both traditions which can sometimes seem aggravatingly inconsistent. However, we encourage readers to embrace this diversity in the interests of encouraging communication between those interested in the Earth on both sides of the Atlantic!

Things you should know before you start

You should have completed a course in introductory geology. Here are some of the things you are expected to know.

- **Maps and map scales**: You should be able to convert a map scale expressed as a representative fraction (e.g. 1:50,000) to a map scale expressed in metric or imperial length units (2 cm = 1 km) and draw a **scale bar** based on either. You should understand topographic contours and should be able to look at a map with **topographic contours** and identify hills, valleys, and predict which way streams are flowing.
- **Plate tectonics**: Know the difference between **continental** and **oceanic lithosphere**, and the three major types of plate boundary: **spreading centres, subduction zones, transform faults**.
- **Minerals**: Common rock-forming minerals such as **quartz, feldspar, mica, amphibole, calcite**.
- **Basic rock types**: You should know the names of basic rock types and be able to identify them. At minimum, these should include the following:
  - **Igneous rocks**: granite, diorite gabbro, peridotite, rhyolite, andesite, basalt, tuff.
  - **Sedimentary rocks**: conglomerate, sandstone, mudstone and shale, limestone, dolostone, coal, chert, rock salt, gypsum.
  - **Metamorphic rocks**: slate, schist, gneiss, granofels, quartzite, marble.
- **Geological time**: You should know the sequence of eons: **Archean, Proterozoic, Phanerozoic**, and within the Phanerozoic you should know the names of the eras and periods by heart.
  - **Paleozoic: Cambrian, Ordovician, Silurian, Devonian, Carboniferous (Mississippian, Pennsylvanian), Permian**.
  - **Mesozoic: Triassic, Jurassic, Cretaceous**.
  - **Cenozoic: Paleogene, Neogene, Quaternary**.

  We will assume you are familiar with these terms and their meanings. If any of them are unfamiliar, now is the time to review the material from your introductory classes and make sure you know them!

Before you work on the first assignment

Before you come to lab, read the relevant sections of this book, and any other assigned reading, carefully.

- Set up your work on each assignment with a cover page so that it's easy to review and mark. The first page of each set of answers for the assignments should consist of a sheet of paper with (**1**) your name, (**2**) EAS 233, (**3**) Assignment X, (**4**) your laboratory section, and (**5**) the date of submission.
- ***Pass in only those pages of this book on which you have done work***. Keep the instructional pages when possible, so

that you can refer to them while your assignment is being marked.

- Along with the answer to each problem for an assignment, you should ***show the work*** that enabled you to arrive at the answer. There are several reasons for this. First, it's sound scientific practice. Second, you are less likely to make mistakes. Third, if your work shows that you used a correct method but made a minor error, you may still get most of the marks; a wrong answer on its own is not worth any marks at all!.
- Make use of your lab sections and TAs. Try to solve and complete an assignment during your lab section and hand your assignment in at the end of your lab section. If you need more time to complete an assignment, there will be ***deadlines*** for handing them in; these will be announced by the TAs in the first lab.
- ***If you make a mistake*** that can't be corrected with a simple erasure, it's ok to place a piece of tracing paper over the original version and complete your answer on the tracing paper. Note that you don't need to trace the entire question. Just mark the corners or some other conspicuous points so that someone marking your work can place your tracing paper over a clean original to see what you have done.
- Some questions are designated for ***self-marking***. These will be marked with an *asterisk. These will be assessed only as 'complete' or 'incomplete' during marking, but they must be completed to obtain full marks for the lab. Answers will be provided for checking during the following lab. You are advised to complete them conscientiously, as the skills involved will be tested in the exams. If you find you have done poorly in a self-marked question, make sure you know where you went wrong, or ask for help from a teaching assistant. Note that the rules for academic integrity and plagiarism apply to the self-marking questions: ***an answer copied from someone else is a breach of the academic code of conduct and is subject to the same penalties as any other kind of copying***.
- Completed labs should be placed in the appropriate slot for your lab section.
- Grading key if deadline is missed: Max. 70% after deadline; 0 (zero) after assignments were returned (typically your next lab session).

Academic Integrity

All work you present for evaluation in any course must be **your own work**. It is an academic offense if you:

- present someone else's work as your own (plagiarism);
- gain an unfair advantage in a test or an exam (cheating);
- distort the truth for advantage (misrepresentation of facts);
- encourage or help anyone else to do any of these things.

In this course you will sometimes benefit from discussions with other students as well as teaching assistants, especially in the labs. Although this discussion may help you decide how to solve problems in structural geology, ***the actual answers you write down must be written in words and sentences composed by you alone, diagrams must be drawn by you, and any measurements or calculations must be carried out separately by you***. It is not acceptable to share a calculator in determining the answers to questions. Note that these rules apply to 'self marking' questions just as much as to questions that will be given a numerical mark.

A. Geological Structures

Structural geology

What are geological structures?

If the Earth's crust were completely uniform and homogeneous (the same everywhere), we would have great difficulty figuring out anything about its history. Fortunately, the Earth's crust contains **structures** of many kinds. Structures are **variations in the properties of the Earth's crust**. Those variations may be:

- Spatial variations: the rocks of the Earth's crust vary from place to place, either on the surface or below; or
- Directional variations: rocks look different when viewed from different directions.

For example, where one type of rock contacts another, there is a **geological boundary**, a type of structure. Geological boundaries include:

- faults
- bedding planes
- the edges of igneous intrusions (intrusive contacts)
- ancient erosion surfaces (unconformities)

You should have heard about all these types of boundary in your introductory courses. All these boundaries tell you something about the geological history of the area where they are found.

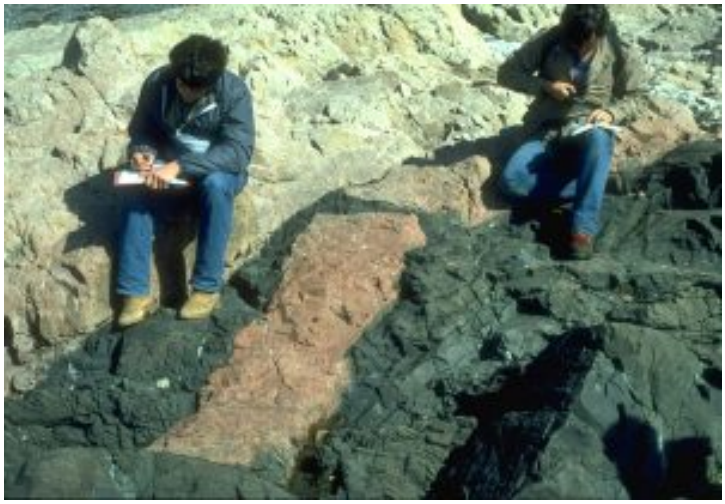

Figure 1. Mapping a geological boundary

Even without looking at boundaries, you may be able to see structure in a rock unit: the properties of many rocks vary with direction because the mineral grains are aligned with one another: we say the rock has **fabric**, another type of structure.

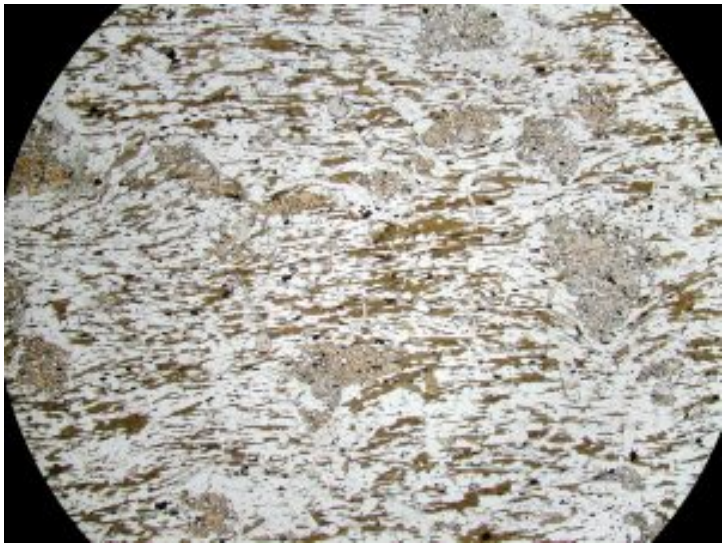

Figure 2. Microscopic thin section of a rock with fabric (field of view 5 mm). The small dark minerals with a strong alignment are biotite mica. Larger grey minerals are mostly the aluminum-rich minerals staurolite and garnet. Light minerals are quartz and feldspar.

Such structures can tell us a great deal about the history of the Earth, and are critical for those seeking resources such as water, petroleum, and minerals.

Some geological structures formed at the same time as the rocks in which they are found. These are **primary structures**. Examples of primary structures include beds and laminae in sedimentary rocks like sandstone, or shale, and lava pillows in extrusive igneous rocks like basalt. In general, you will learn most about primary structures in courses that deal with the formation of various rock-types, but this introduction will cover some of the more important types of primary structure, especially those that are important in figuring out Earth history.

Many structures are formed long after the rocks in which they are found. These are secondary structures. **Secondary structures** include folds, fractures, foliations in metamorphic rocks, and a host of other features. Most secondary structures are products of **deformation** – the movement of parts of the crust relative to one another. **Structural geology** is mainly concerned with secondary structures, and therefore is mostly about the deformation of the Earth.

Tectonics is a closely related term to structural geology. Originally, **tectonics** referred to the mathematical and geometrical description of geological structures at quite small scales. However, in the 1960's it was found that large-scale movements of the outer part of the Earth (the **lithosphere**) could be described by quite simple mathematical and geometrical methods, and **plate tectonics** was born. Since then, the term **tectonics** has mainly referred to the study of large-scale movements of the lithosphere and the structures that these have produced.

Structural analysis

The Earth's crust contains structures almost everywhere, and the aims of structural geology are to document and understand these structures. In general, work in structural geology is targeted at three different aims, or levels of understanding.

- **Descriptive** or **Geometric** analysis – what are the positions, orientations, sizes and shapes of structures that exist in the Earth's crust at the present day?
- **Kinematic** analysis – what changes in position, orientation, size, and shape occurred between the formation of the rocks and their present-day configuration? Together, these changes are called **deformation**. Changes in size and shape are called **strain**; strain analysis is a special part of kinematic analysis.
- **Dynamic** analysis – what **forces** operated and how much **energy** was required to deform the rocks into their present configuration? Most often in dynamic analysis we are interested in how concentrated the forces were. **Stress**, or force per unit area, is a common measure of force concentration used in dynamic analysis.

It is important to keep these three distinct. In particular, make sure you can describe structures first, before attempting to figure out what moved where, and avoid jumping to conclusions about force or stress without first understanding both the geometry and the kinematics of the situation.

Much of this book will focus on the descriptive or geometric objective, which is a foundation for further understanding. Once you have thoroughly described structures, you will be able to proceed to kinematic and sometimes dynamic conclusions.

Scale

Structural geologists look at structures at a variety of scales, ranging from features that affect only a few atoms within mineral grains, to structures that cross whole continents. It's convenient to recognize three different scales of observation.

- **Microscopic** structures are those that require optical assistance to make them visible.
- **Mesoscopic**, or **outcrop-scale** structures are visible in one view at the Earth's surface without optical assistance.
- **Macroscopic, or map-scale** structures are too big to see in one view. They must be mapped to make them visible, or imaged from an aircraft or a satellite.

Geological maps

One powerful representation of the geometry of rock structures is a geological, or geologic map. Geological maps are created through the process of **mapping** in which outcrops are visited in the course of fieldwork, described, and recorded on a topographic base map. The result is an **outcrop map** in which the observed rock types and structures are recorded. In most areas, there will be gaps between the observed outcrops, where the bedrock is obscured by soil, vegetation, or other types of **overburden**.

To make a **geological map**, some interpretation is necessary, in order to fill in the areas between the outcrops. In most cases, some understanding of geological processes is required in order to come up with an interpretation. Figure 3a shows an outcrop map, and Fig. 3b shows an attempt at a geological map made without much understanding of geological processes. Although it satisfies the observations in a simplistic way, it is unlikely to be correct. Figure 3c is a more likely interpretation, made with some understanding of geological processes. Note that this, second version leads to some kinematic interpretations. We can infer that perhaps parallel units B, C and D represent sedimentary layers, and unit A is perhaps a younger intrusion because it cross-cuts them.

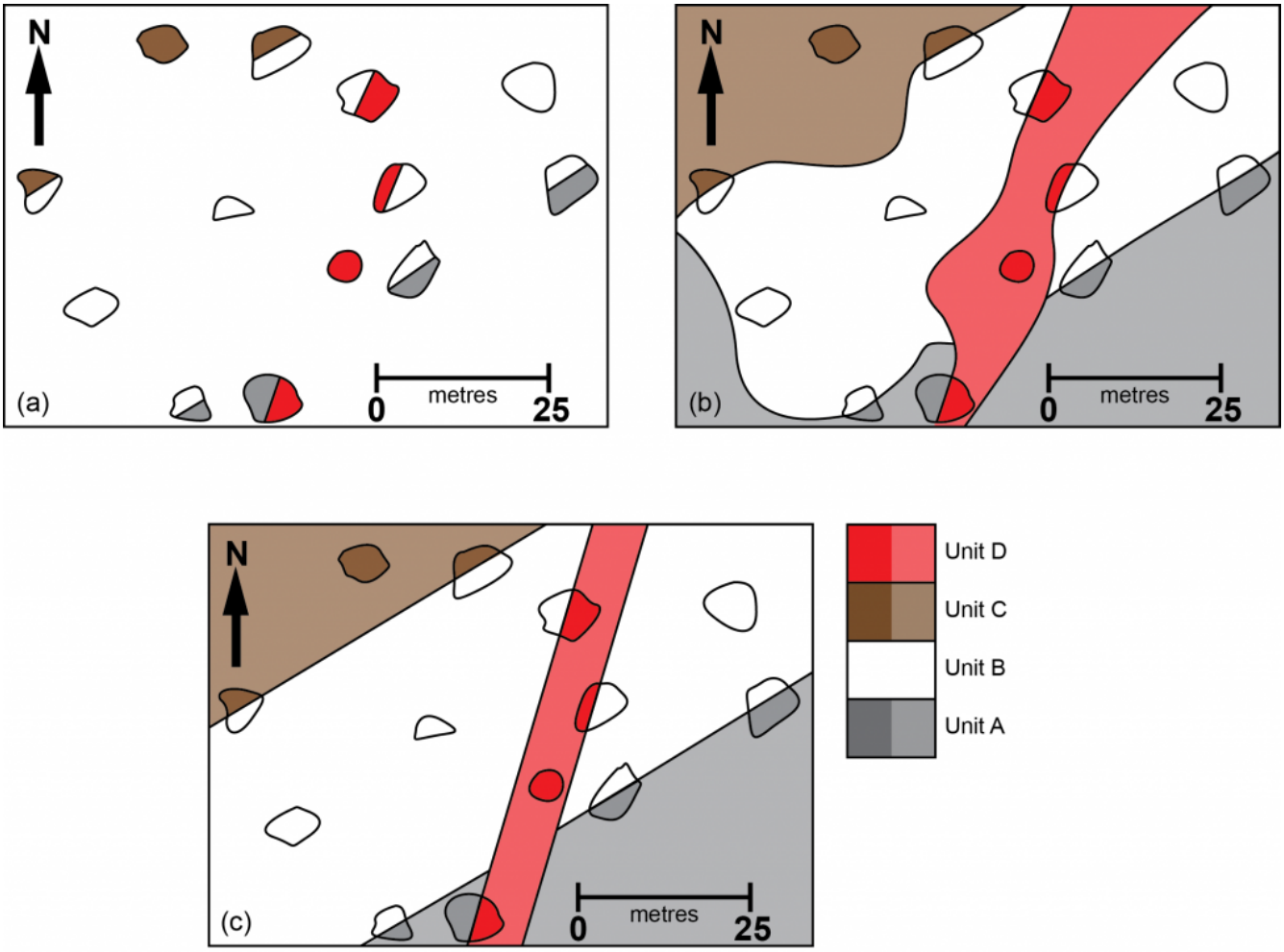

Figure 3. (a) An outcrop map with (b) an unlikely interpretation and (c) a more likely interpretation, producing a reasonable geological map.

B. Orientation of Structures

Lines and Planes

Linear and planar features in geology

Almost all work on geologic structures is concerned in one way or another with **lines** and **planes**.

The following are examples of linear features that one might observe in rocks, together with some kinematic deductions from them:

- **glacial striae** (which reveal the direction of ice movement);
- the **fabric** or **lineation** produced by alignment of amphiboles seen in metamorphic rocks (which reveal the direction of stretching acquired during deformation);
- and the **alignment** of **elongate clasts** or **fossil shells** in sedimentary rocks (which reveals current direction).

Examples of planar features include:

- tabular igneous intrusive bodies such as **dykes** and **sills**;
- **bedding planes** in sedimentary rocks;
- the **fabric** or **foliation** produced by alignment of sheet silicate minerals such as mica in metamorphic rocks, which reveals the direction of flattening during deformation;
- **joints** and **faults** produced by the failure of rocks in response to stress (and which therefore reveal the orientation of stress at some time in the past).

Notice that although several of the above descriptive observations lead to **kinematic** inferences, only the last one allows us to make **dynamic** conclusions!

Bearings

To describe almost any structure, we need to say something about its **orientation** (also known as its attitude): Does it run north-south, or perhaps east-west, or somewhere in between? A direction relative to north is called a **bearing**. In most geologic work, bearings are specified as **azimuths**.

> *An **azimuth** is a bearing measured clockwise from north.*

An azimuth of 000° represents north, 087° is just a shade north of east, 225° represents southwest, and 315° represents NW.

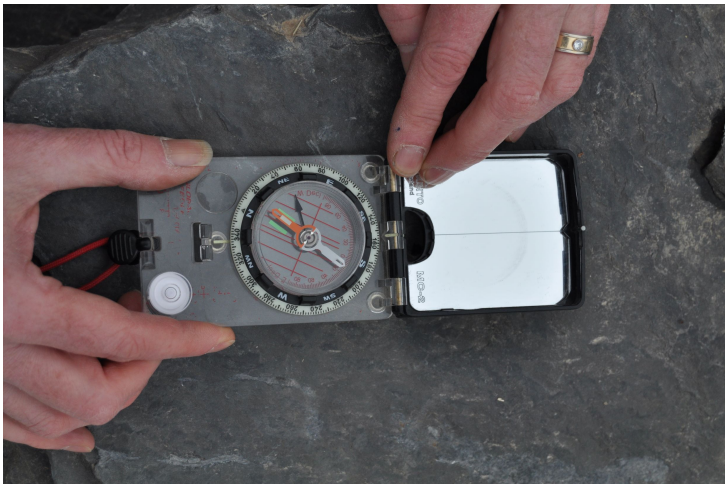

Figure 1: Compass used to measure an azimuth – in this case the strike of a bedding plane.

Notice that it is best to use a three digit number for azimuths. This helps to avoid confusion with inclinations (below). The degree symbol is often omitted when recording large numbers of azimuths.

Confusingly, there are other methods of specifying an azimuth. In the United States, bearings are often specified using **quadrants**.

In the quadrants method of measuring bearings, angles are measured starting at either due north or due south (whichever is closest), and measured by counting degrees toward the east or west.

Here are the four azimuths above, converted to the quadrants representation:

000° N00E

087° N87E

225° S45W

315° N45W

Because it is more confusing, especially when doing calculations, we will not use the quadrants method much in this manual. However, you need to be prepared to understand measurements recorded as quadrants, especially when reading books and geologic reports published in the U.S.

Azimuths are typically measured with a **compass**, which uses the Earth's magnetic field as a reference direction. In most parts of the Earth, the magnetic field is not aligned exactly north-south.

> *The **magnetic declination** is the azimuth of the Earth's magnetic field.*

Magnetic declination varies from place to place and varies slowly over time. Currently (2020) the declination in Edmonton is about 014°.

Most geological compasses have a mechanism for compensating for declination. Of course, the compass must be adjusted for the particular area in which you are working.

Inclinations

Another type of measurement is often used in structural geology:

*An **inclination** is an angle of slope measured downward relative to horizontal.*

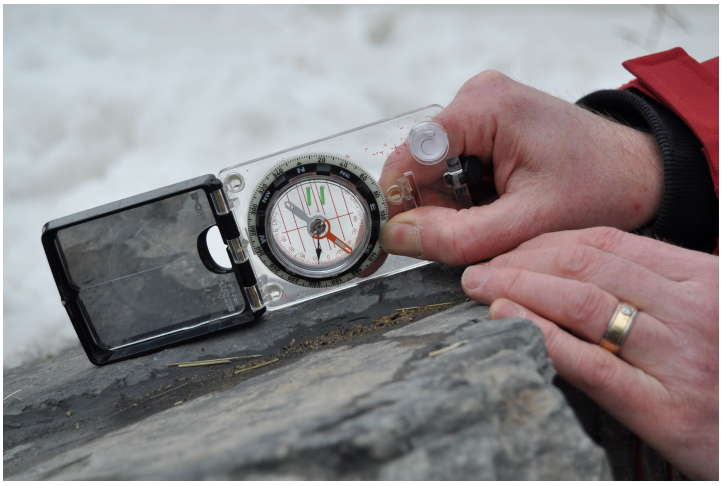

Figure 2: Compass-clinometer used to measure an inclination – in this case the dip of a bedding plane.

A horizontal line has an inclination of 00°, and a vertical one is inclined 90°. Always use two digits for inclination, to distinguish inclinations from azimuths (three digits).

Inclinations are measured using a device called a **clinometer** or **inclinometer**. Geological compasses typically have a built-in clinometer, so one instrument can be used for measuring both types of angle. However, you must hold the compass differently in each case:

*To measure an **azimuth** precisely, using the Earth's **magnetic field**, you must hold the compass **horizontal**;*

*To measure an **inclination**, you are using the Earth's **gravity field**, and the compass must be held in a **vertical plane**.*

Orientation of a line

To specify the orientation of a line requires two measurements, called **plunge** and **trend**:

*The **plunge** of a line is its inclination, measured downward relative to horizontal;*

*The **trend** of a line is its azimuth, measured in the direction of plunge.*

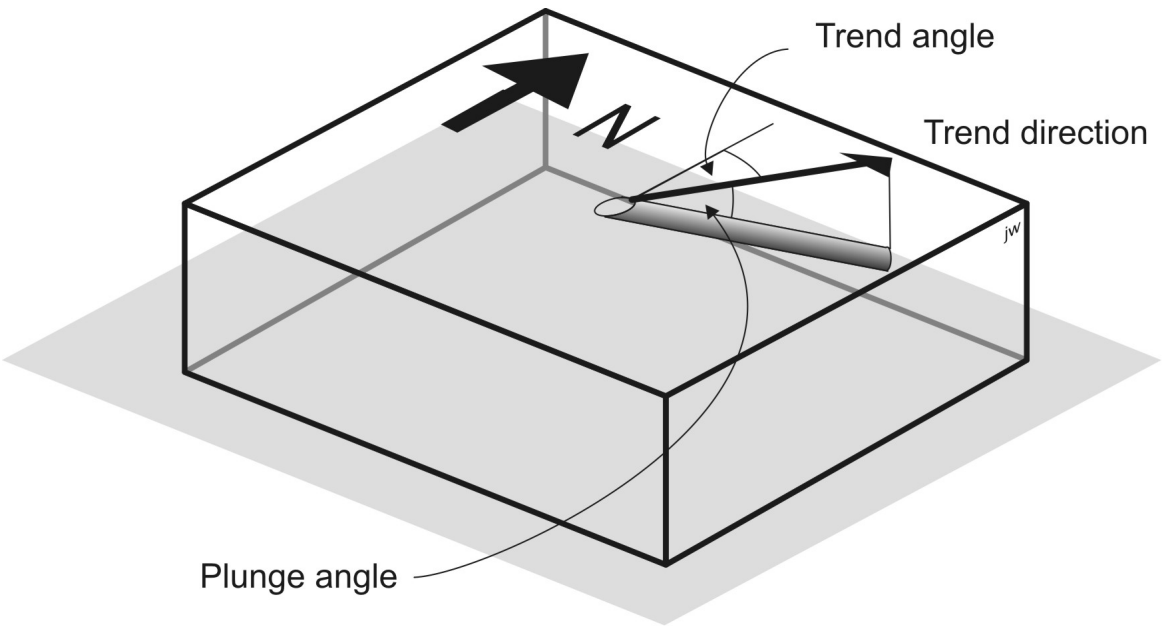

Figure 3: Trend and plunge of a linear geologic feature.

So, a line with plunge 07 and trend 007 slopes downward very gently in a direction just east of north. 227-87 specifies a line that plunges very steeply towards the SW.

There are several different conventions for writing plunge and trend measurements: some geologists write the plunge first and some write it second. The best way to keep things clear is to always use three digits for the trend and two for the plunge. In addition, it's sometimes helpful to specify the compass direction, just as a check, e.g.

025-37 NE

Orientation of a plane

To specify the orientation of a plane, we also need two measurements, an azimuth and an inclination. The **dip** of a plane is its inclination. It's important when measuring dip to measure the steepest possible slope in the plane. If you are in doubt, imagine water running down the surface; it will take the steepest path, in the direction of dip.

*The **dip** of a plane is the inclination of the steepest line in the plane.*

The azimuth of a plane is a bit more complicated. There are several different directions that we might measure. If we measure the direction in which the plane slopes downhill, then we are measuring **dip direction**.

*The **dip direction** of the plane is the azimuth of the steepest line in the plane.*

However, dip direction is not easy to measure accurately with many compasses, because the slope of the plane varies rather gradually on either side of the dip direction. For this reason, many geologists prefer to measure the strike, which refers to the direction of a horizontal line drawn on the surface.

*The **strike** of a plane is the azimuth of a horizontal line that lies in the plane.*

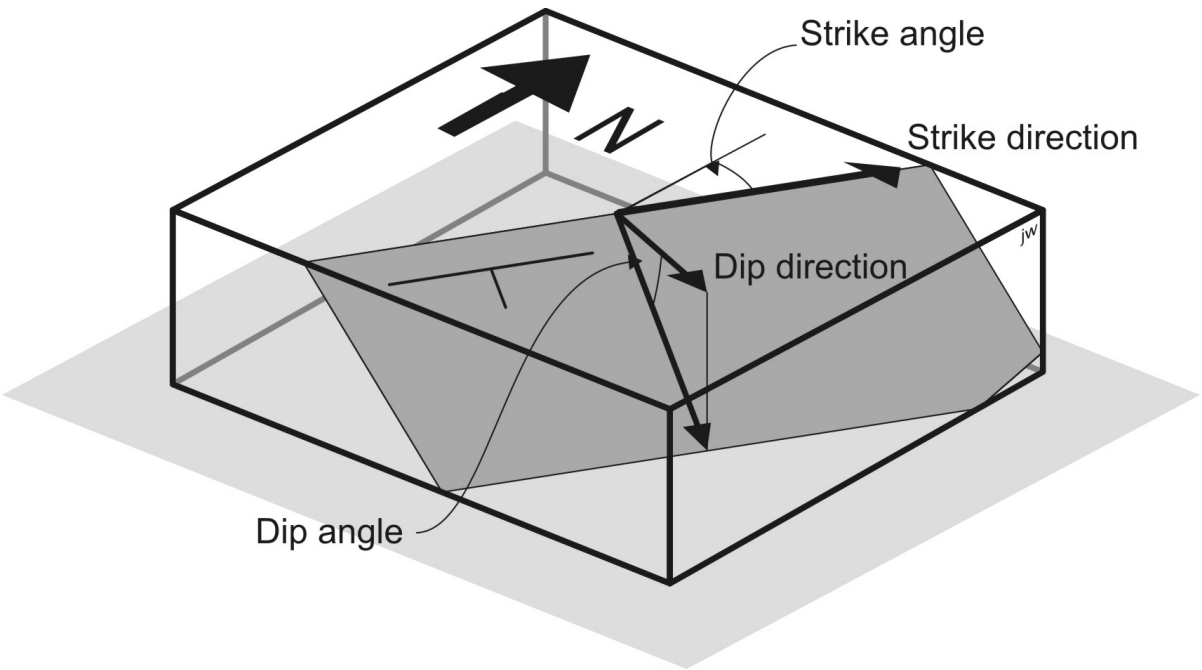

Figure 4. Strike, dip, and dip-direction of a plane.

There are two directions in which we could measure the strike, 180° apart! The dip direction is clockwise from one, and counterclockwise from the other. In most Canadian geological field work, the **right-hand rule** ('**RHR**') is used to avoid this ambiguity.

Right-hand rule: *When you are facing in the strike direction, the plane dips downward to your right.*

An equivalent statement is that strike is always 90° counter-clockwise from the dip direction.

It's a good idea to add a rough compass direction to the dip measurement, just as a check that right-hand rule measurement has been done correctly. For example:

345/45 NE

specifies a plane that dips at 45° with strike roughly NNW. The dip direction is clockwise from the strike, so the dip direction is ENE – but 'NE' indicates that we have the direction right.

Other conventions for defining the orientation of a plane

Unfortunately, there are several other conventions to resolve strike ambiguity.

Some geologists prefer to record whichever strike direction is less than 180, and use letters (e.g. 'NE') to resolve the ambiguity. In this convention ('strike, dip, alphabetic dip direction') the above measurement would be written:

165/45 NE

Other geologists prefer to record dip direction and dip. In the 'dip-direction, dip' (DDD) convention, the above measurement would be written:

075,45

In the UK the strike has sometimes been specified so that the dip direction is counterclockwise from the strike, though confusingly this convention is also called 'right-hand rule'. If you want to know the logic for this convention, ask a British geologist! (It has nothing to do with driving on the left side of the road.) In this convention, our plane would be:

165/45

In most work for this course, planes will be specified using the (Canadian) right-hand rule. However, you should be prepared, as geologists, to work with data collected using any of the other conventions.

Relationship of lines to planes

Often it's possible to measure several different linear and planar structures at a single outcrop. Sometimes there are special relationships between these structures. The following sections describe some of these relationships.

Intersecting planes

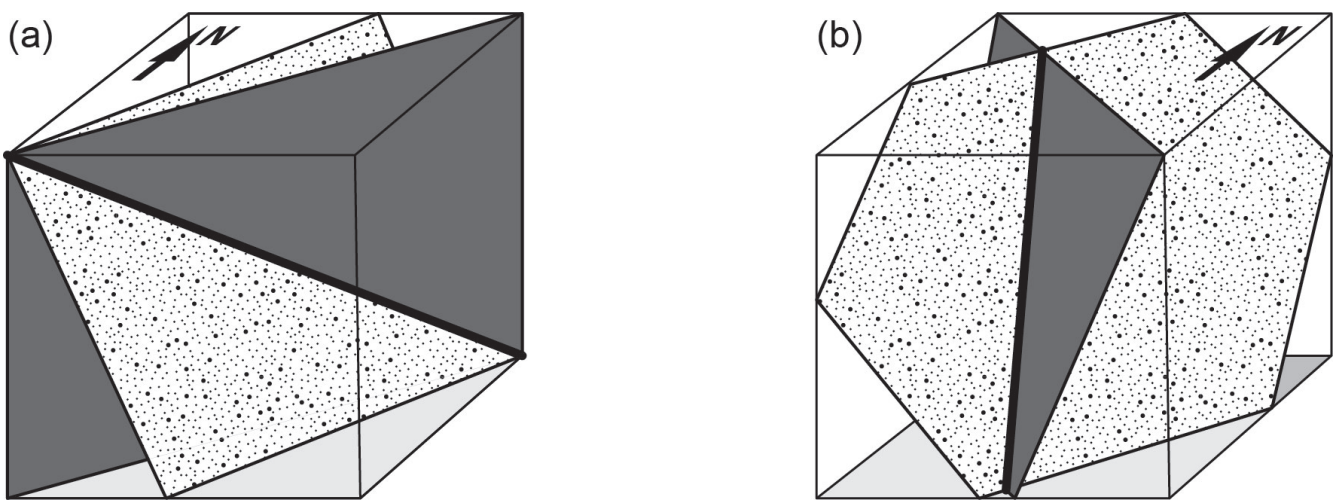

Figure 5: Two examples of intersecting geologic planes. In (a) a dipping plane (stippled) intersects with a vertical plane (shaded) to produce a plunging line of intersection. In (b) neither plane is vertical.

If two planar structures have different orientations, they will intersect in space. The intersection of two non-parallel planes defines a line (Fig 5). The orientation of the intersection line depends only on the orientation of the two planes. (If we change the position of one or both planes but keep their orientation constant, the location of the line of intersection will change, but not its orientation.) There are many situations that you will meet in this manual where planes intersect. The following are particularly important:

- The intersection of a geological surface with the topographic surface (the ground) is called the **surface trace** or **outcrop trace** (or just **trace**) of that surface. Geological maps are typically divided into areas of different colours (for different rock units) that are bounded by lines; these lines on the map are the traces of the geological surfaces

that separate the units.

- The intersection of a fault plane with a planar rock unit that the fault displaces produces a line called the **fault cut-off or cutoff**.
- The two sides, or limbs, of a fold may intersect on a line called the fold **hinge**.
- The truncation, at an unconformity, of an older planar rock unit or surface by a younger one with a different orientation in space produces a line which may be called the **subcrop**, or **subcrop limit**.

Line that lies in a plane

On any given plane, it's possible to draw an infinite number of lines that are parallel to, or '***lie in***', the plane. Some examples are current lineations that lie in bedding planes, and striations on fault planes that lie in the fault plane itself.

The orientation of a line that lies in a plane may be specified by **rake** or **pitch**. Unlike an azimuth (which is measured from north in a horizontal plane) or an inclination (which is measured from horizontal in a vertical plane) a rake is measured from horizontal in an inclined plane as shown in Fig. 6. As with strike, there are several conventions for specifying rake. We recommend measuring the rake of a line from the 'right-hand rule' strike direction, clockwise when looking down on the surface, as an angle between 000° and 180°.

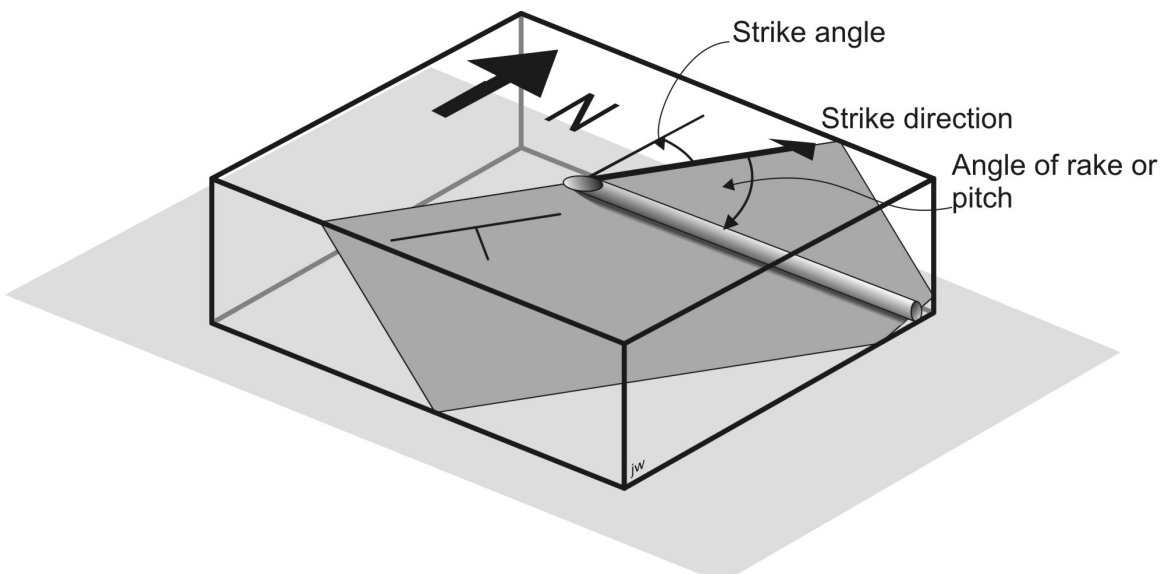

Figure 6: Rake of a linear geologic feature in a planar geologic feature.

For example, a geologist may record a fault surface like this:

Fault plane 075/78 SE; Slickenlines rake 108°

On a vertical plane the rake of a line is the same as its plunge. On all other planes, rake ≥ plunge.

Remember:***it only makes sense to measure a rake when a line lies in a plane***.

Pole to a plane

There's also an infinite number of other lines are *not* parallel to any given plane (they may **pierce** the plane). One special line is perpendicular to any given plane: it's sometimes called the **pole** to the plane. We will meet poles to planes in a later section of the course.

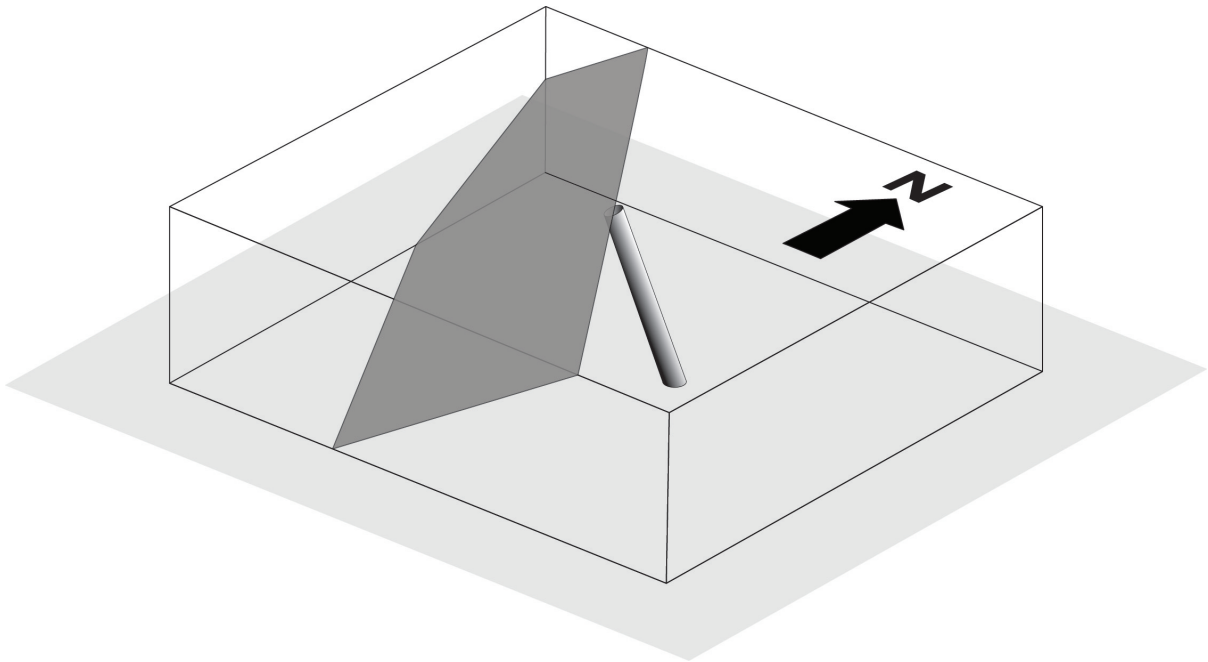

Figure 7: Orientation of a plane and its pole.

Contours

What are contours?

Contours are curving lines on a map that are widely used in the Earth sciences to show the variation of some quantity over the Earth's surface. You are probably most familiar with **topographic contours** that show the shape of the land surface. However, Earth science uses many other types of contours such as:

- **Magnetic contours**: Variations in the strength of the Earth's magnetic field;
- **Isobars**: Variations in air pressure;
- **Isopachs**: Variations in the thickness of a stratigraphic unit;
- **Structure contours**: Variations in the elevation above sea-level or depth below sea-level of a geological surface.

In each of these cases a numerical quantity, such as the elevation of a surface, varies from place to place, and the contour lines illustrate that spatial variation.

A ***contour*** *is a curving line on a map that separates higher values of some quantity from lower values.*

A contour can also be thought of as a line connecting points at which the measured quantity has constant value. Each contour line is labelled with this constant value; a map covered with contour lines is a useful expression of the spatial variation of the measured quantity.

(Note: This property is sometimes used as a *definition* of a contour. For example, a topographic contour is sometimes defined '*as a line joining points of equal elevation*'. Although this is a satisfactory definition, it is harder to apply in practice, for two reasons. First, when the data are sparse, for example when working with drilled wells, it may be difficult to find any points of exactly equal elevation; locating such points requires **interpolation**. Second, it is very easy, when **threading** contours, to end up with "lower" points on both sides of the same contour line. This is always wrong! So, it is imperative when drawing a contour to remember that it has a 'high' side and a 'low' side, so that it always separates higher and lower values.)

Often, the measured quantity is the elevation of the Earth's surface, above or below sea level. A **topographic contour** can be considered as a line on the ground separating points of higher and lower elevation. It can also be thought of as the line of intersection of the ground surface with a horizontal plane. Below sea level, contours showing the elevation of the sea floor are known as **bathymetric** contours.

On most topographic maps, topographic contours are separated by a constant interval: for example, contours on a map might be drawn at 310, 320, 330, 340 m etc. The spacing of the contours is called the **contour interval**. In this example the contour interval is 10 m.

A **structure contour** (Fig. 8) is a contour line on a geologic surface, such as the top or bottom of a rock formation, a fault, or an unconformity. Typically, structure contours are drawn on surfaces that are buried underground. However, sometimes it's possible to guess where a geologic surface was before it was eroded away; structure contours are then drawn for this imaginary surface above ground! Just like a topographic contour, a structure contour is the line of intersection of the contoured surface with a horizontal plane.

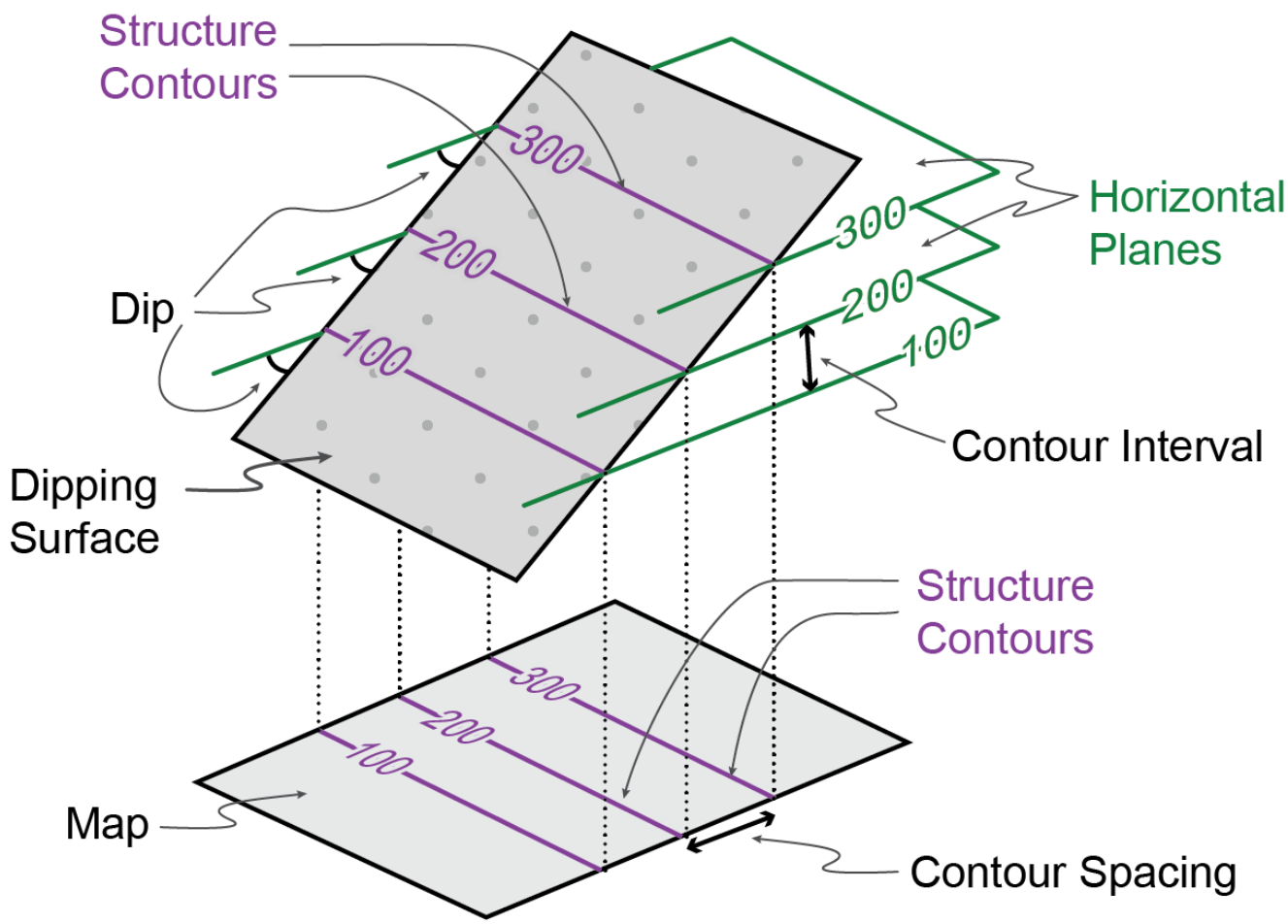

Figure 8. Relationship between dip and contour spacing.

Strike, dip, and contours

Because structure contours are by definition lines of constant elevation, they are parallel to the strike of the geologic surface. They are sometimes called strike lines. So, given a pattern of structure contours it's possible to determine the strike of the surface at any point.

The dip of the surface controls how far apart the contours are. Where a surface dips steeply, the contours are close together; where the surface is near-horizontal the contours are far apart. The horizontal spacing of contours, recorded on the map is called the **contour spacing**. There is a simple relationship between the dip δ of a surface and the spacing of its contours.

$$\tan(\delta) = \text{contour interval} / \text{contour spacing}$$

If a surface is **planar** (i.e. the strike and dip are constant) then the contours will be *parallel*, *equally spaced*, *straight lines*. Thus you can readily determine the orientation of a surface from the azimuth and spacing of its structure contours.

Contours and outcrop traces

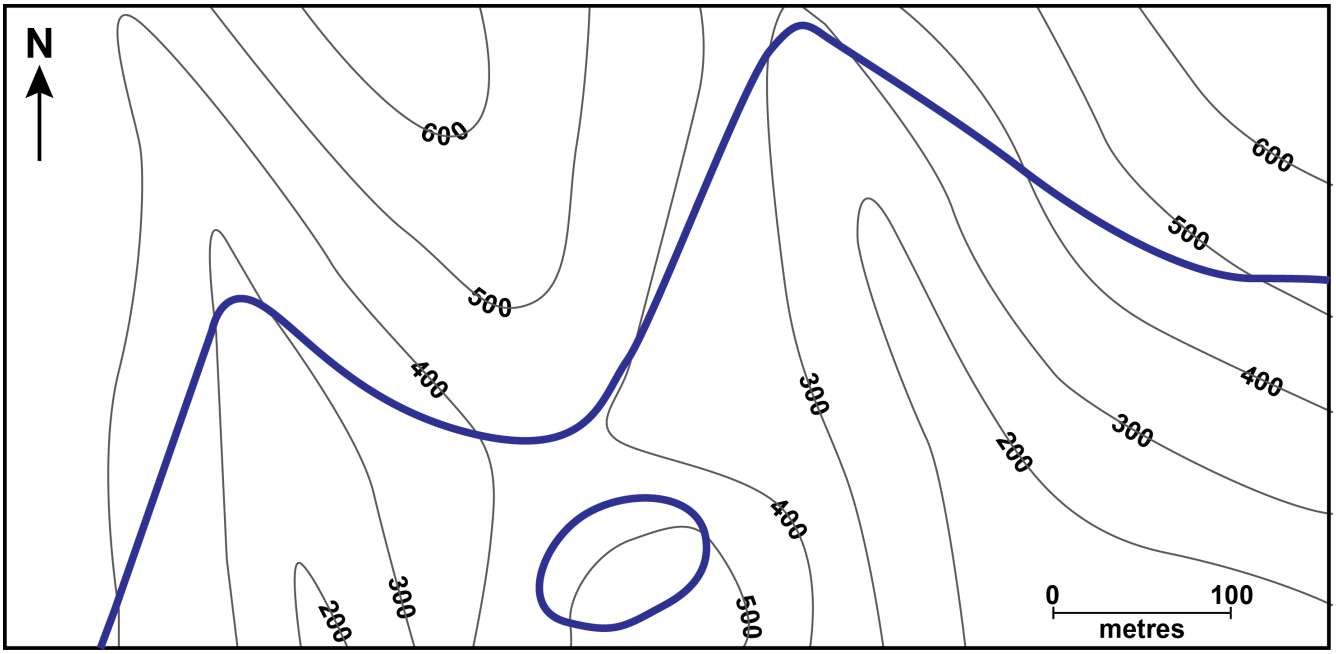

Figure 9. Map showing topographic contours and the outcrop trace of a single geological surface.

On a geologic map, a geologic surface such as the boundary between two map-units appears as a line, called the **outcrop trace** or **topographic trace** of that boundary (Fig. 9). Typically, the outcrop traces of geological units are quite complicated, curving lines, because they are affected both by the dip of the geologic surface and the complex shape of the topographic surface. Because of this, in areas of topographic relief, it's often possible to use the outcrop trace of a boundary between two rock units to make inferences about the strike and dip of the units.

The precise orientation of a surface can be determined from its outcrop trace because *its position and elevation are known at every point where the trace crosses a topographic contour line.* These intersection points can be used for drawing structure contours (Fig. 10). Thus, for example, the 400 m structure contour is constructed by connecting all points where the outcrop trace crosses the 400 m topographic contour. Once a number of structure contours have been drawn, the orientation of the surface may be determined from the spacing and orientation of the structure contours.

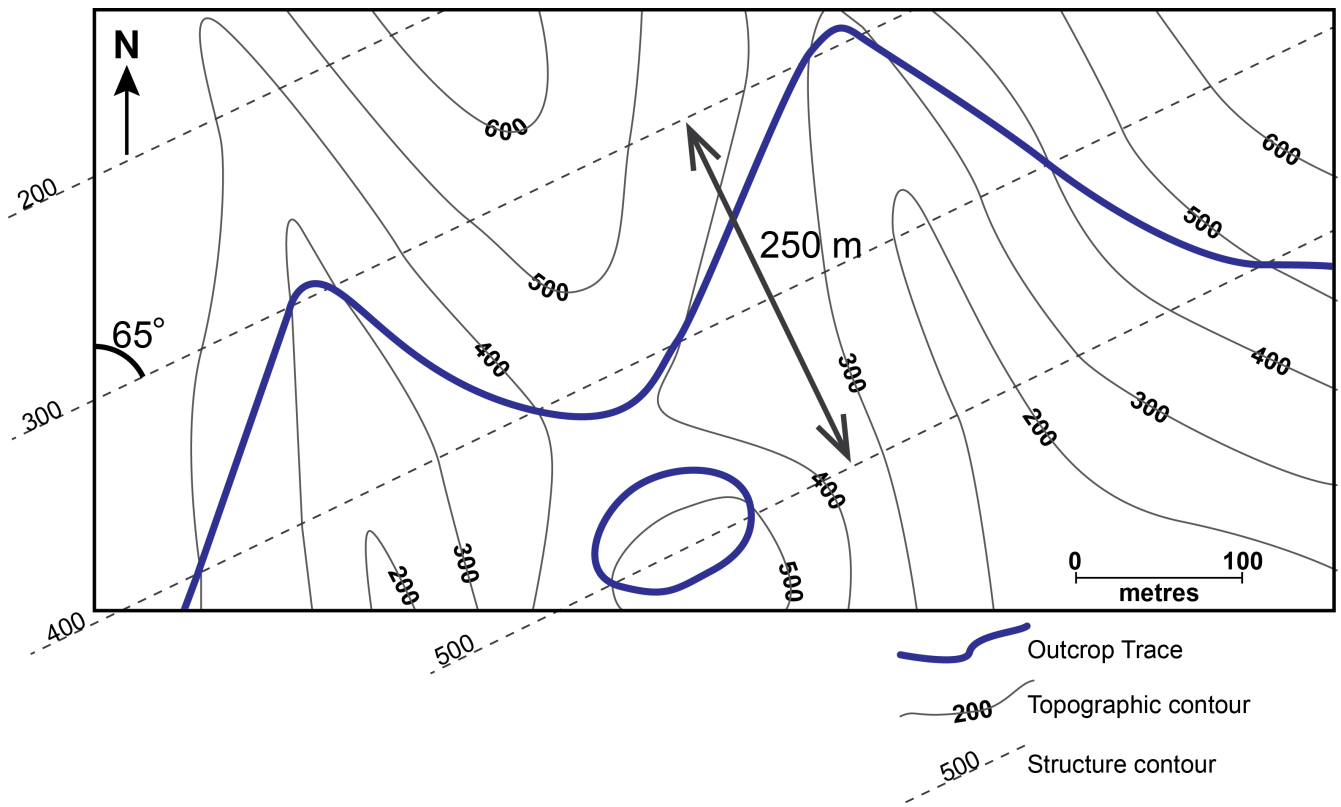

Figure 10. Structure contour construction on the map in Fig. 9. The strike and dip of the surface can be determined from the contour orientation and spacing. In this case, the structure contours are oriented 65° from north, but the numbers on the contours tell us that the surface gets lower towards the NW, so the RHR strike is: 65° + 180° = 245°. The structure contours are 125 m apart and the contour interval is 100 m. Dip = arctan(100/125) = 39°. Therefore the RHR orientation of the surface is: 245/39 NW

Conversely, if structure contours of a geologic surface are known, its trace can be determined *by connecting points where the geologic and topographic surfaces have the same elevation*; i.e. the trace connects points where structure and topographic contours with the same elevation cross one another.

Where the elevation of a structure contour is greater than topographic elevation, this means the geological surface is "above ground", and has thus been removed by erosion at that location. Conversely, where the elevation of a structure contour is less than topographic elevation, this means the geological surface is below ground, or in the **subsurface**, and can be encountered by excavation or drilling. The outcrop trace of a geological surface can thus be thought of as a line that separates a region where that surface is present below ground, from another region where the surface has been eroded away above the present-day ground.

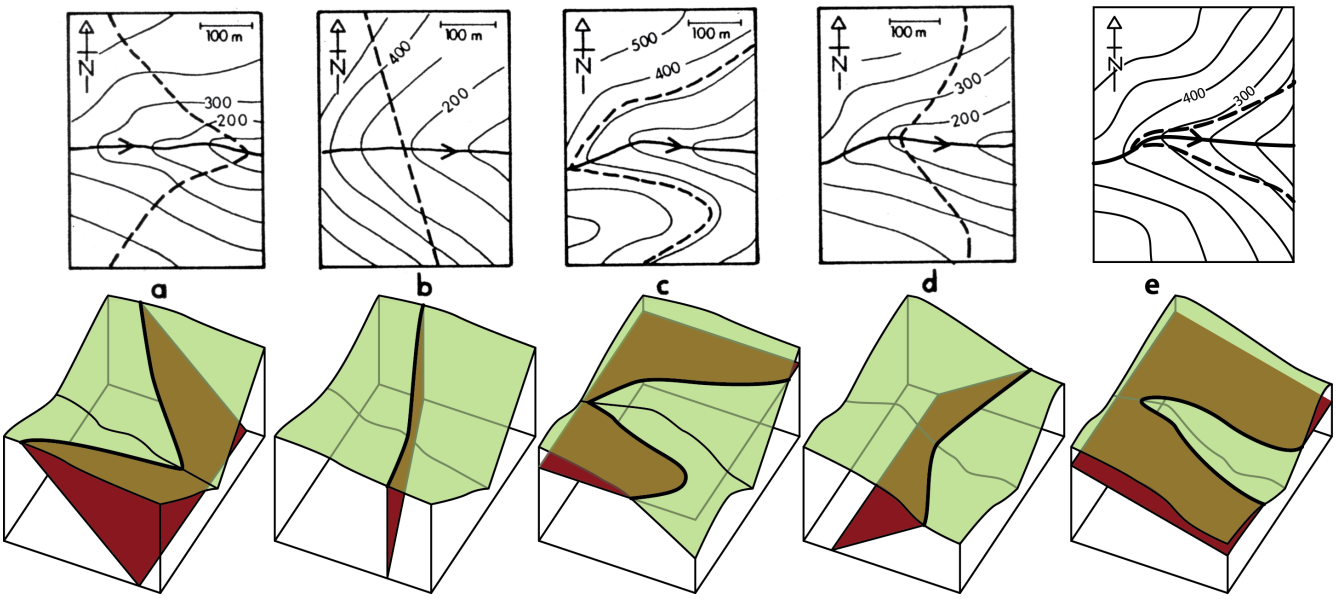

Figure 11. Sketch maps and block diagrams showing the outcrop traces (dashed lines) of geological surfaces of different orientation: (a) Dip to the east; (b) Vertical; (c) Horizontal; (d) Dip to the west; (e) Dip to the east but less steep than valley.

There are some general considerations when constructing geologic traces (Fig. 11).

- The outcrop trace of a horizontal geological surface is parallel to the topographic contours.
- The outcrop trace of a vertical geological surface is a straight line parallel to the strike; it ignores topographic contours.
- The outcrop traces of dipping surfaces show V-shapes as they cross valleys and ridges; these regions are particularly useful in determining strike and dip.
- In general, the V-shape formed as a trace crosses a river valley points in the direction of dip. (This is known as the "rule of vees".) The only exception occurs when the dip is in the same direction as the slope of the valley, but gentler than the gradient of the river; then the V-shapes point up-dip.
- For planar surfaces with shallow dip (gentler than the typical hill slopes of topography in the region) the outcrop trace will generally follow topographic contours quite closely, crossing them at widely spaced intervals.
- In such regions, the relative position of a top or bottom contact of a unit can be inferred from the local topography. For example, if the position of the bottom trace of a unit is known then the top of the unit must be exposed at a higher elevation.

A geologic trace should never cross a topographic contour except where the identical structural and topographic contours intersect.

• Lab 1. Orientation of Lines and Planes

Do the questions in any order to avoid traffic congestion around the rock samples. Rock samples may not be available outside the lab hours.

**An asterisk indicates a question for self-marking. These must be passed in for the lab to be verified as complete, but will not be individually graded. Answers will be verified by a teaching assistant and/or posted for checking in next week's lab.*

1.* To make sure you are conversant with both the quadrant convention (widely used in the USA) and the azimuth convention (used in Canada and most of the rest of the world) for recording bearings, translate the azimuth convention into the quadrant convention, and vice versa, for the following bearings.

    a) N12E

    b) 298

    c) N62W

    d) S55W

2.* Rock samples containing planar structures are set up in the laboratory. **(a)** Using a compass-clinometer, measure the strike of a planar structure. To do this, hold the compass in a horizontal plane so that the needle swings freely in the Earth's magnetic field. Then place the compass so that its horizontal edge is against the surface, keeping the compass level. Note the reading of the compass needle (your instructors will show you how to read the particular model of compass). **(b)** Now measure the dip. To do this, turn the compass so that it is in a vertical plane (the pendulum or spirit bubble – depending on the type of compass – should swing freely in the Earth's gravity field). Place the compass so that its edge is in contact with the surface along the steepest slope. Read the dip (your instructors will show you how to read the number for the particular model of compass). **(c)** Record the strike (right-hand-rule) and the dip. **(d)** Also record the dip direction (N, S, E, W) as a check. **(e)** Repeat for the other samples as directed. (Note that the answers you get will probably not be true orientations because the Earth's magnetic field will be distorted by metal objects in the building: in other words, the declination of the Earth's magnetic field is highly variable indoors.)

    * When you are done, have a teaching assistant check and initial your answers.

3.* Translate the following orientation measurements from the dip-direction and dip (e.g., 060°, 45°) convention into the North American right hand rule convention, adding an alphabetic dip direction as a check (e.g. 330°/45°NE).

    a) 177°, 13°

    b) 032°, 45°

    c) 287°, 80°

4.* Translate the following orientation measurements from the strike, dip, and alphabetic dip-direction (e.g., 087°/21°N) into the North American right hand rule convention.

    a) 087°/21°N

b) 005°/73°W

c) 042°/30°SE

5.* Rock samples containing linear structures are set up in the laboratory. **(a)** Using a compass-clinometer, measure the trend of a linear structure. To do this, hold the compass in a horizontal plane so that the needle swings freely in the Earth's magnetic field. Then place the compass so that its horizontal edge is over the plunging line, keeping the compass level. Note the reading of the compass needle (using the same method as before). **(b)** Now measure the plunge. To do this, turn the compass so that it is in a vertical plane (the pendulum or spirit bubble – depending on the type of compass – should swing freely in the Earth's gravity field). Place the compass so that its edge is in contact with the line. Read the plunge (using the same method as for dip). **(c)** Record the plunge and the trend. **(d)** Add the trend direction (N, NE, E…) as a check. **(e)** Repeat for the other sample(s) as directed. (Note that the answers you get will probably not be true orientations because the Earth's magnetic field will be distorted by metal objects in the building: in other words, the declination of the Earth's magnetic field is highly variable indoors.)

* Have a teaching assistant check and initial your answers.

6.* Topographic and geological surfaces are not always planar. When a surface is curved, the strike and dip vary from place to place. When this happens, **contouring** is a good way to reveal the shape of the surface. Map 1 shows an area of map in which the elevation has been measured at a large number of points. *Place tracing paper over your map*. Using a contour interval of 100 m, thread contours through the measured points. In making your contour map, remember the following points:

- Maps and map scales: You should be able to convert a map scale expressed as a representative fraction (e.g. 1:50,000) to a map scale expressed in metric or imperial length units (2 cm = 1 km) and draw a **scale bar** based on either. You should understand **topographic contours** and should be able to look at a map with topographic contours and identify hills, valleys, and predict which way streams are flowing.
- Your contour map is a hypothesis: it should be the simplest map that is consistent with the data, so your contours should be as smooth as possible; avoid sharp bends and changes in the spacing of contours, unless required by the data;
- Each contour has a high side and a low side. The 200 m contour (for example) separates ground that is above 200 m (on one side) from ground below 200 m (on the other);
- Contours can never branch;
- Rivers flow at the lowest point of a valley and must always flow downhill in the same direction.

Add arrows to show the direction of flow.

7.Map 2 shows the configuration of the topographic surface and the trace of the **top surface** of a unit of banded iron formation. Determine the orientation of the surface, and shade the area of the map where the iron formation crops out.

8.* Map 3 shows the same area as Map 1. Place the contour map you made in the earlier question over Map 3 to compare the contours. If there are differences, try to evaluate whether the two interpretations are equally valid. Show with dashed lines any places where you think changes to your map are required by the data

9.A thin coal seam was observed at point X on Map 3. Unlike the topographic surface, it is perfectly planar; the orientation is everywhere 010°/14°. Determine the spacing and orientation of the structure contours, and draw this second set of contours on Map 3.

Complete the trace of the coal seam. You may assume that the soil cover is negligible.

Lab 1 Map 1: Thread Topographic Contours

Lab 1 Map 2: Determine the orientation of a dipping surface

Lab 1 Map 3: Draw an outcrop trace

C. Primary Structures

Most of structural geology deals with structures that developed in rocks when they were deformed by tectonic processes. However, in describing structures, it's common to find structures that were developed *while the rocks were forming*. These are called **primary structures.** It's important to understand these structures for many reasons. They can give you information about the environment of formation of the rocks, and they can sometimes help with the analysis of later deformation.

In sedimentary rocks, primary structures are all-important clues to the environment of formation. The study of sedimentary structures is a main focus of courses in sedimentology. Here we will make a survey the most important sedimentary structures with an emphasis on the ones most useful to structural geologists. Sometimes these structures give information on things like whether the rocks have been turned upside down since their formation, so it's important for structural geologists, stratigraphers, and paleontologists to recognize and understand them.

In igneous rocks, primary structures are also important: they can tell you whether an igneous body is intrusive or extrusive, for example.

Both sedimentary and extrusive igneous rocks are often **stratified**: they are organized in layers (**strata)** that were originally horizontal. By measuring their orientation and order of formation, structural geologists gather information about Earth history. When strata are thick they show up on geologic maps as distinct units, called **formations, groups, members** etc. The study of the organisation of strata is **stratigraphy.**

Strata and Stratigraphy

Basics

Many sedimentary, and some igneous rocks are **stratified**: formed in layers (**strata)** laid down parallel with the Earth's surface (**principle of original horizontality**) and with the oldest on the bottom, youngest on the top (**principle of superposition**). Stratified units dominate many geological maps. They are conventionally shown in different colours.

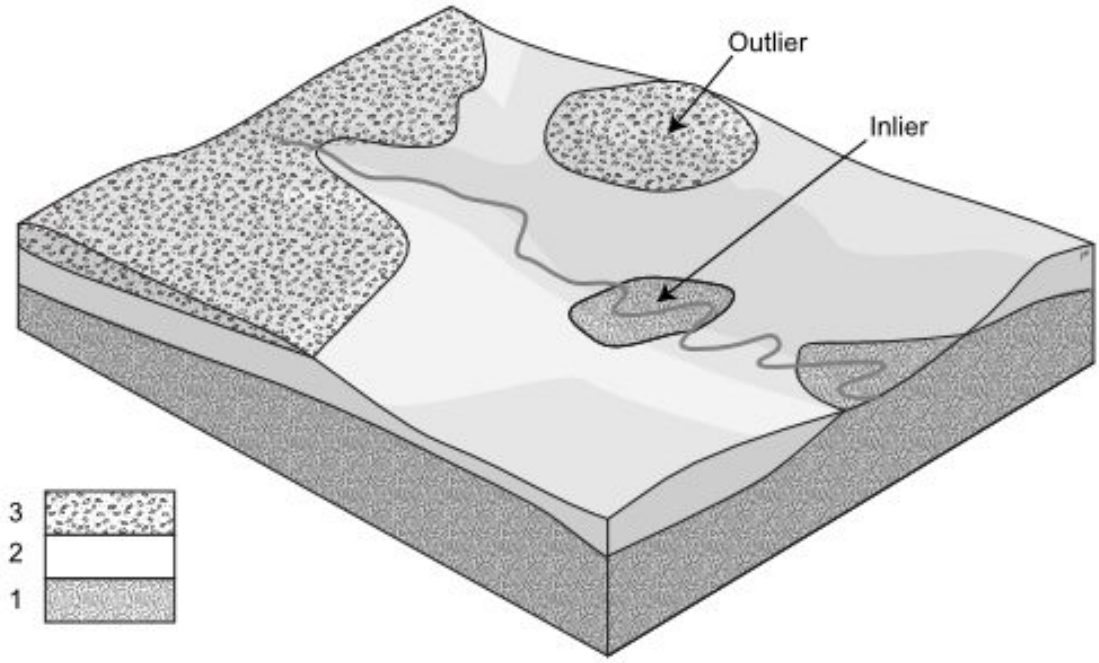

Figure 1. Cross-section and map view showing how the relationship between older and younger units develops for inliers and outliers. Oldest unit is 1, youngest is 3. Inlier of 1 is exposed through overlying unit 2 and thus surrounded by it in map view.

Sometimes the combination of topography and geology can produce map patterns that are quite complicated, with patches of one unit surrounded by others. An **inlier** is an exposure of older strata surrounded by younger, whereas an **outlier** is an exposure or erosional remnant of younger strata that are completely surrounded by older. These relationships are indicated in Figure 1, which represents an eroded succession of strata; unit 1 is the oldest and 3 is youngest.

Stratigraphic units

Formations

The primary unit of mapping in stratified rocks is the **formation.** One of the first jobs in mapping a new area is to define formations.

A formation must be:

- Mappable at whatever scale of mapping is commonly practised in a region;
- Defined by characteristics of lithology that allow it to be recognized;
- It must have a type section that exemplifies those characteristics;
- It must be named after a place or geographical feature.

Other rules for defining formations are contained in the *North American Stratigraphic Code* and the *International stratigraphic code.*

Other lithostratigraphic units

Formations may be organized into **groups.**

Smaller mappable units may sometimes be recognized within formations. These are known as **members.**

Formations, groups, and members are all **lithostratigraphic units.** This means that they are based on lithological characteristics alone; age is not part of the definition.

Thickness calculations

Measured sections, showing the thicknesses of strata in a column format, are used often in stratigraphy and sedimentology. When strata are well exposed, it's possible to measure the thickness of each bed with a tape measure. However, it's often necessary to measure diagonally across dipping strata, so apparent thicknesses must be corrected for the difference between the measured direction and the direction that's perpendicular to strata (called the pole to bedding).

There are numerous trigonometric formulas to convert true thickness to apparent thickness for different combinations of dipping planes and plunging lines of section. However, all are variations on a single basic formula.

True thickness = Apparent thickness × cos(θ)

where θ is the angle between the line of section and the 'ideal' direction represented by the pole to stratification. This angle can easily be determined from a stereographic projection, which we will cover in the next section.

Unconformities

Unconformities are ancient surfaces of erosion and/or non-deposition that indicate a **gap** or **hiatus** in the stratigraphic record. An unconformity may be represented on a map by a different type of line from that used for other geological contacts; in a cross-section an unconformity is often shown by a wavy or crenulated line.

Subtle unconformities are very important in the analysis of sedimentary successions. A **sequence** is a package of strata bounded *both above and below* by unconformities. It may be that an unconformity is a sequence boundary, but that determination depends on finding another unconformity in the succession, either higher up or lower down stratigraphically.

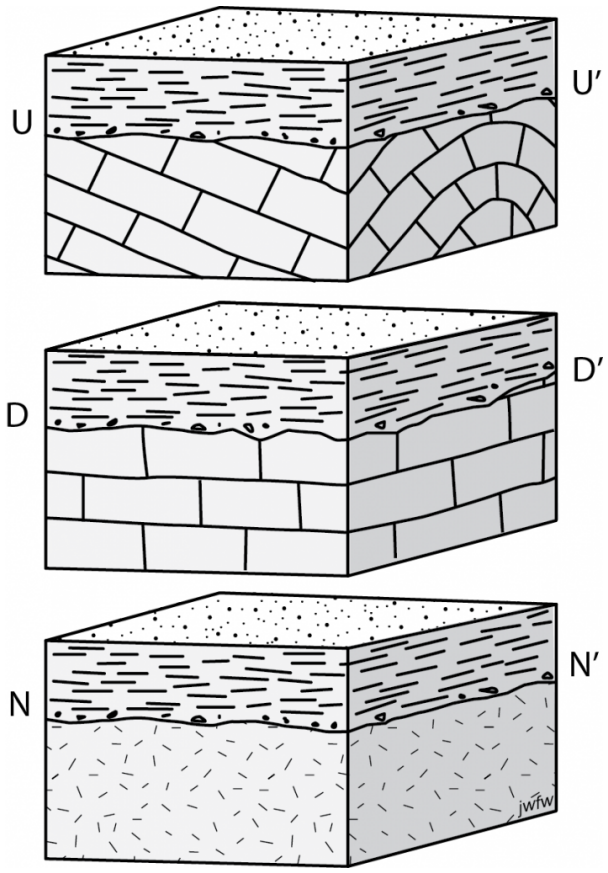

Figure 2. Unconformities. Block diagram of an angular unconformity (UU'), a disconformity (DD'), and a nonconformity (NN').

Angular unconformities

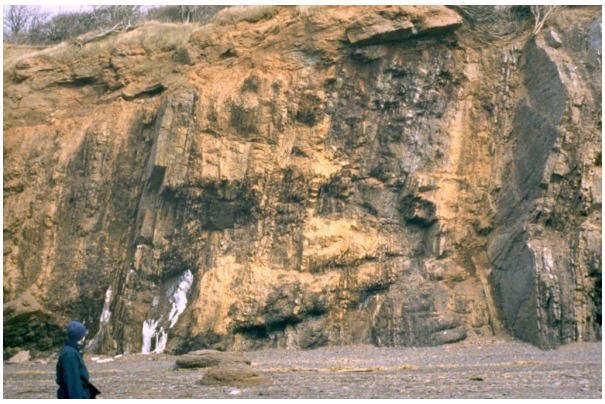

An **angular unconformity** is characterized by an angular **discordance,** a difference of strike or dip or both, between older strata below and younger strata above (Fig. 2a). In the diagram, the younger strata are horizontal. However, subsequent tilting of the entire succession could alter the orientations, but there will still be a discordance between strata above and below the unconformity. Bedding in the younger sequence tends to be parallel to the plane of unconformity, or nearly so.

Structure contours on the younger strata above the unconformity will not have the same orientation and spacing as those on the older strata below; either the strike or the dip, or both, will be different.

Figure 3. Angular unconformity, sandstone and conglomerate (top of cliff) of the Triassic Fundy Group resting on near vertical mudstone and sandstone of the Carboniferous Horton Group, Rainy Cove, Nova Scotia.

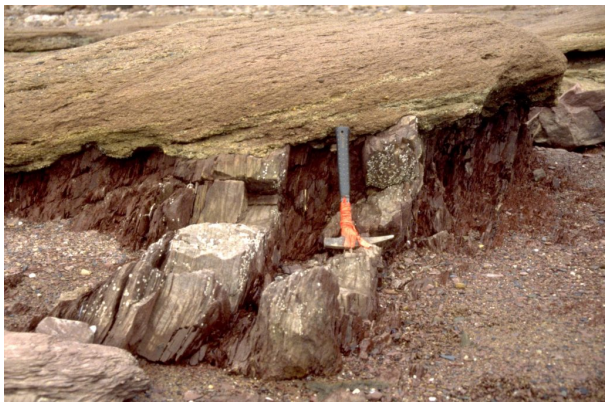

Figure 4. Close-up of the same angular unconformity at beach level, Whale Cove, Nova Scotia.

Disconformities

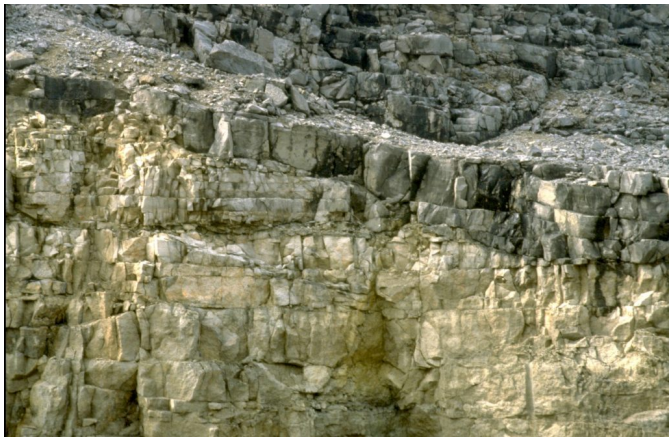

A **disconformity** is a contact between parallel strata whose ages are significantly separated (Fig. 2b). How can it be recognized? One may discern the erosion surface by observations of such features as stream channels, buried soil profiles, and pebbles/conglomerates. If the only evidence for a gap is from detailed paleontological investigation, the surface is a **paraconformity.** In either case, structure contours for strata both above and below the unconformity will be parallel and will have the same spacing.

Figure 5. Disconformity. Middle Ordovician limestone of the Table Head Group (darker grey) resting on eroded surface of Lower Ordovician dolostone of the St. George Group (paler grey and brown), Aguathuna Quarry, Port au Port Peninsula, Newfoundland.

Nonconformities

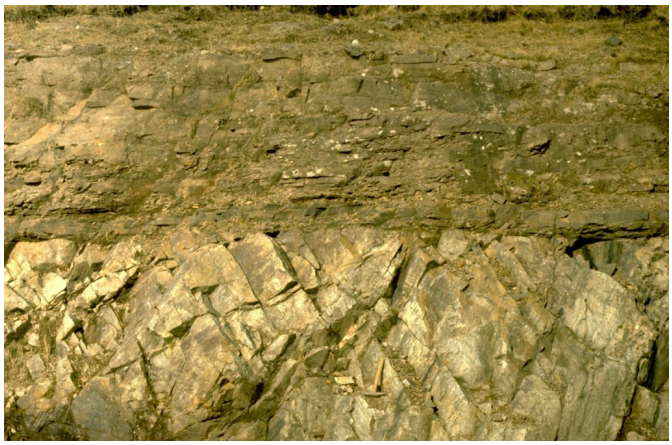

Figure 6. Nonconformity. Proterozoic Torridon Group resting on Paleoproterozoic gneiss, NW Scotland, UK.

The term **nonconformity** is used to describe the contact between **younger** sedimentary strata deposited upon an eroded surface of **older** crystalline (igneous or metamorphic) rocks (Fig. 2c) in which distinct layers cannot easily be recognized. (In other words it is impossible to say whether the unconformity is angular or not.)

Be careful to distinguish a nonconformity from an **intrusive contact**. At a **nonconformity**, *younger sedimentary rocks* were deposited on an *older intrusion*. Typically there may be pebbles of weathered intrusive rock in the sedimentary rocks. At an **intrusive contact**, it is the intrusion which is younger. Surrounding *older sedimentary rocks* may show baking (thermal metamorphism), and the *younger intrusion* may contain pieces (xenoliths) of the older sedimentary rocks. Although an intrusive contact may be strongly discordant, it is not any kind of unconformity.

Unconformities in geologic maps

In many cases, angular unconformities can be recognized from geologic maps. The succession above the unconformity typically shows strata that are approximately parallel to the unconformity, whereas the rocks that underlie the unconformity are sharply cut off at the boundary.

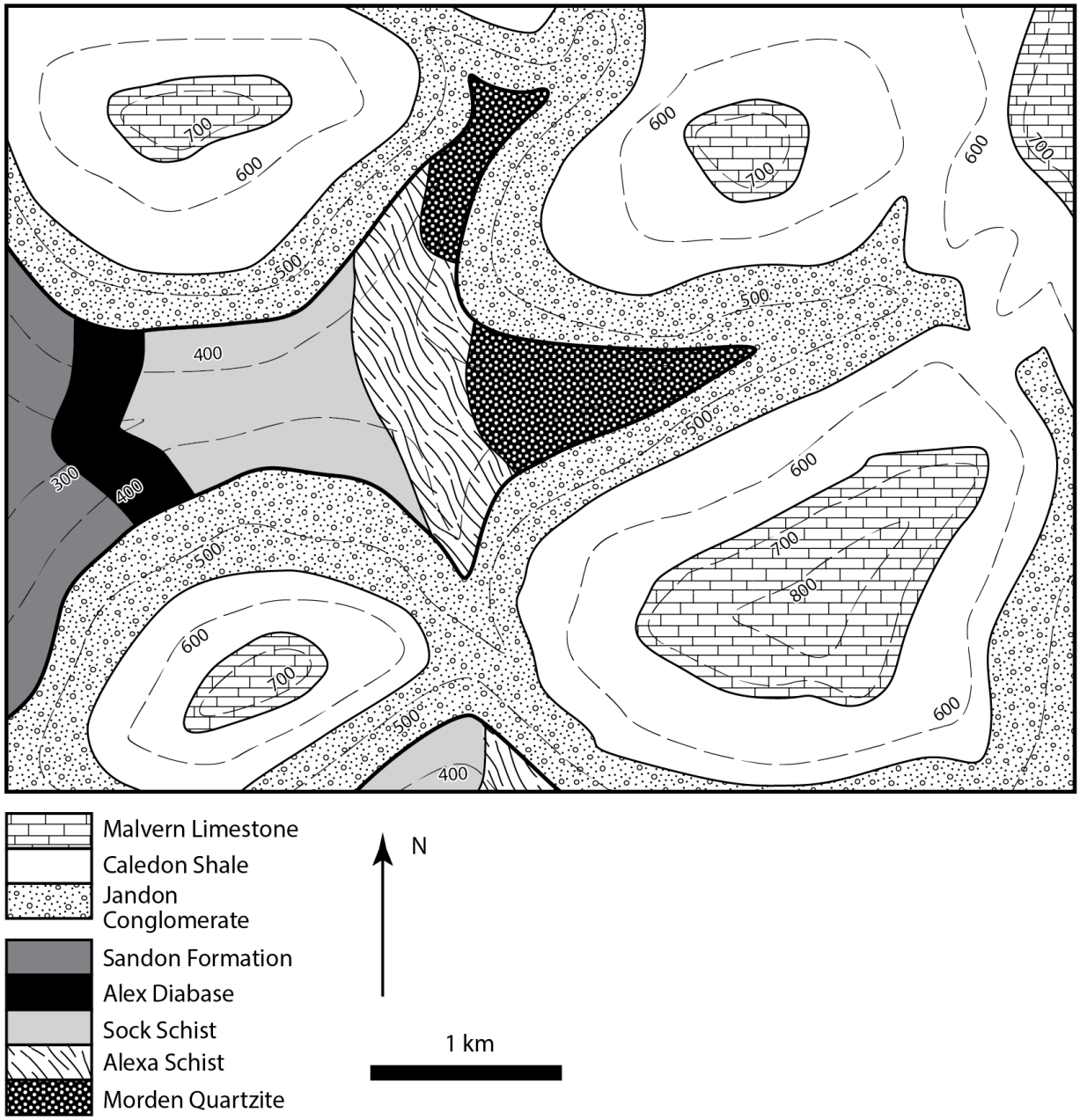

Figure 7. Geological map that includes an unconformity.

Onlap and overstep

In a sedimentary succession containing an unconformity, the beds may show either onlap or overstep or both (Fig. 8). In that part of the succession *above* an unconformity, younger beds **onlap** the succession below if successively younger beds extend farther geographically onto the unconformity surface. The onlap relationship is generally produced by progressive burial of topography by a process called transgression (defined as landward movement of the shoreline). **Overstep** is a relationship involving strata *below* the unconformity, and describe the way the younger succession rests on a variety of units in the lower succession. In Figure 8, Y and Z *onlap* the unconformity, and Y *oversteps* from R onto S and T.

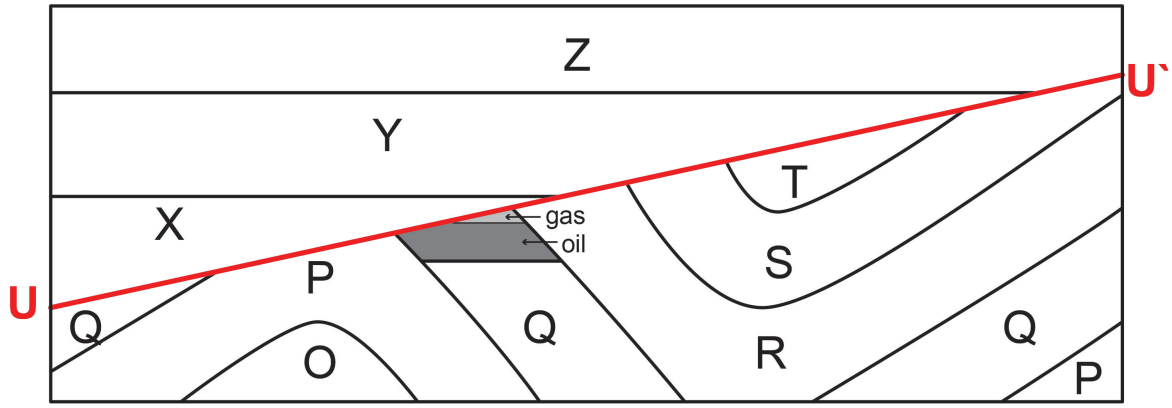

Figure 8. Cross-section of an angular unconformity UU`, showing onlap and overstep. Unit X is impermeable, but unit Q is porous, and contains a petroleum reservoir in a subcrop trap.

Paleogeologic maps and subcrops

If exposures of rock at the present-day erosion surface are referred to as **outcrops**, then rocks that were exposed at ancient erosion surfaces that are now buried are referred to as **subcrops**. Buried surfaces of erosion are unconformities, so subcrops represent those rocks *directly below an unconformity*. If we strip away all the rocks above an unconformity, we can produce a map of the subcropping units, which would be a **paleogeologic map**. In effect, it is a map of the geology as a prehistoric geologist would have recorded it just before renewed deposition began to bury the ancient erosion surface. In the cross-section of Figure 8, a paleogeologic map showing the distribution of rocks prior to deposition of units X-Z would show the eroded exposure of the folded succession P-T. In Figure 9, the subcropping units are shown "greyed out" below the unconformably overlying succession.

The intersection of a plane representing the erosion surface and a geological surface below the unconformity is the **subcrop limit** of that older surface. It can easily be determined by finding the intersections between corresponding structure contours on the unconformity and the older surface. The subcrop limit is the boundary between a region where the older surface is preserved below the unconformity, and a region where it was eroded. In the first region, the unconformity structure contours are higher than the older surface; in the second, the structure contours on the unconformity show it is lower.

In practical terms, there are many hydrocarbon traps at subcrop limits of reservoir rocks below angular unconformities in the Western Canada Sedimentary Basin. Lighter oil and gas migrate in the up-dip direction through buried reservoirs, until they encounter impermeable younger rocks above an unconformity. The search for such an occurrence is called a subcrop play in the petroleum industry.

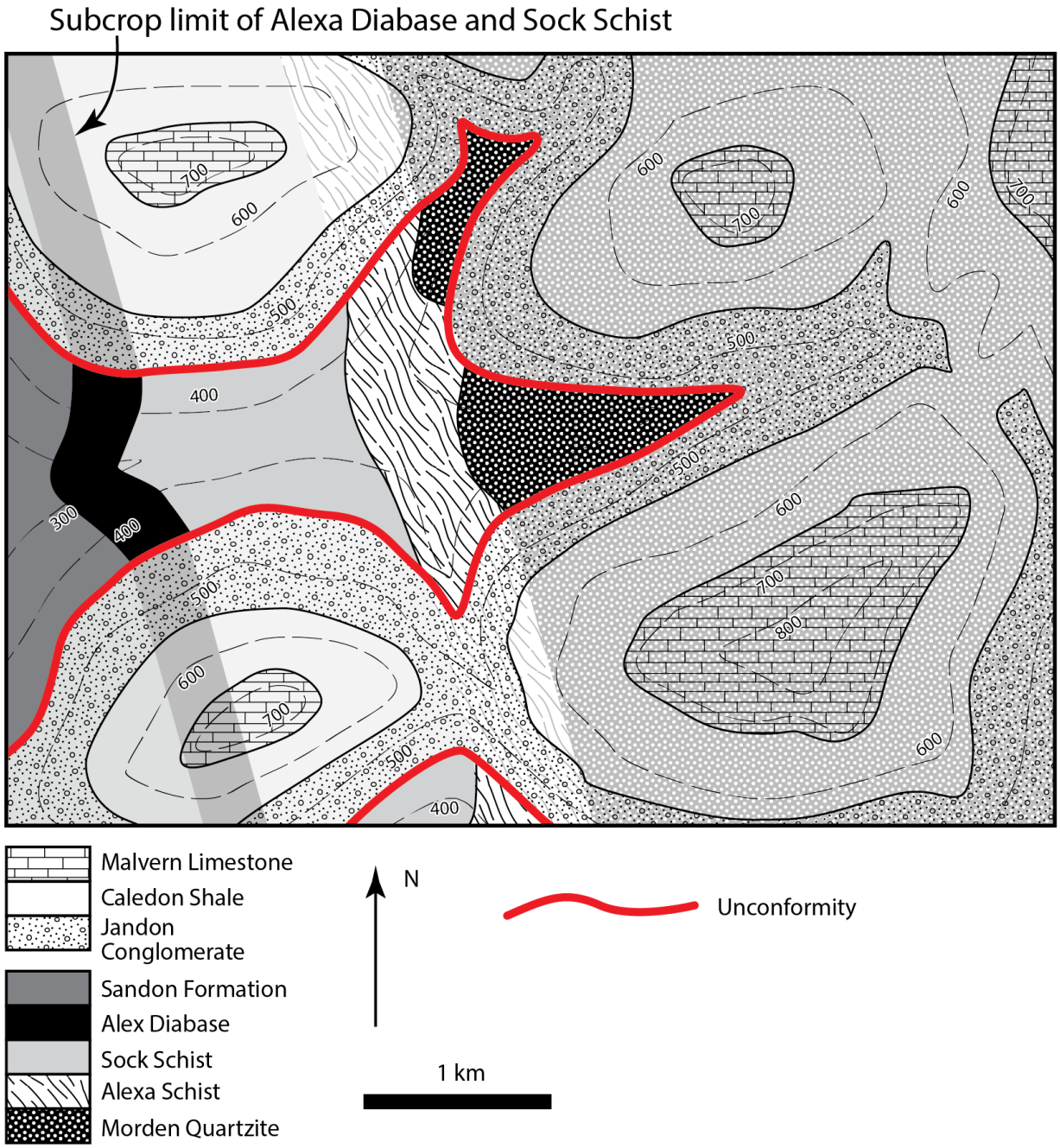

Figure 9. Same geological map as in Fig. 7, but with units above the unconformity (red) shown partially transparent, revealing the subcrops of older units below.

Primary structures in sedimentary rocks

Stratification

Outcrop-scale: bedding, lamination

Strata are often seen at outcrop scale too, and are one of the main characteristics that allow us to recognize sedimentary rocks.

Layers thicker than 1 cm are known as **beds**. A layer thinner than this is a **lamina** (plural **laminae**).

Several sedimentary processes (storms, turbidity currents) suspend large amounts of sediment in a sudden event, and allow it to settle out slowly, producing a **graded bed** with a sharp base, above which the grain-size progressively fines upward**.** Graded beds are useful indicators of **younging direction**: i.e. in highly deformed rocks, they indicate whether or not the strata are overturned. However, graded beds must be used with caution because there are sedimentary processes that can produce **inverse grading**. For example, densely moving masses of colliding grains, avalanching down a steep slope, tend to interact so that the large grains rise to the top. Therefore graded bedding should only be used as a way-up indicator if it is seen multiple times in a succession of strata.

Structures generated by currents, way-up indicators

We have already mentioned graded bedding as an indicator of way-up, or younging direction. Many other sedimentary structures can be used as way-up indicators.

Bedforms and cross-stratification

Amongst the most useful is **cross-stratification**. Cross-stratification results from the migration of **bedforms** during sedimentation. Bedforms are waves on the bedding surface produced by the action of either currents or waves.

Bedforms are generally classified into larger forms, called **dunes,** and smaller types called **ripples.** By convention:

- cross-stratification produced by dunes is called **cross-bedding**;
- cross-stratification produced by ripples is called **cross-lamination.**

Cross-stratification indicates way-up most effectively because it produces **truncations** of laminae, that resemble small-scale angular unconformities. The laminae that are truncated are always *below* the truncation surface.

Even if truncations cannot be seen, it's sometimes possible to use cross lamination by noting that most bedforms have ridges that are sharper – more pointed – than the troughs. However, in deformed rocks it's sometimes the case that the curvature of surfaces is modified. Truncations therefore give a more certain indication of way-up than lamination shape.

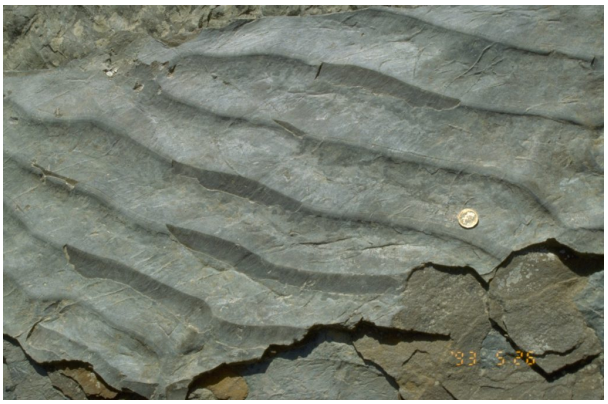

Figure 10. Ripples. Cambrian Gog Group, Lake Louise, Alberta.

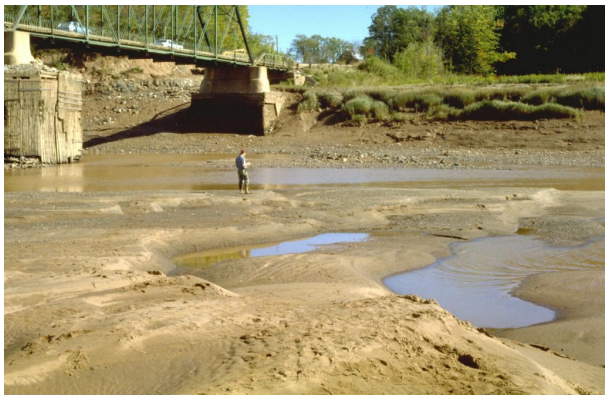

Figure 11. Dunes. Recent sediments of Kennetcook River Estuary, Nova Scotia.

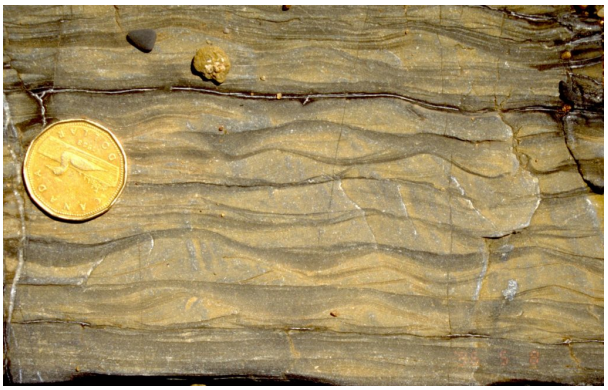

Figure 12. Cross-lamination. Carboniferous Horton Group, Tennycape, Nova Scotia.

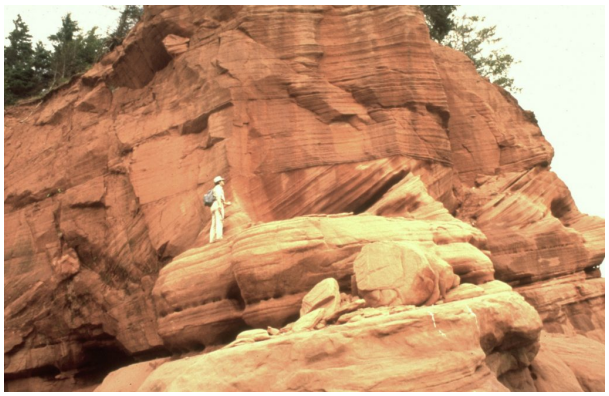

Figure 13. Cross-bedding. Triassic Fundy Group, Burntcoat Head, Nova Scotia.

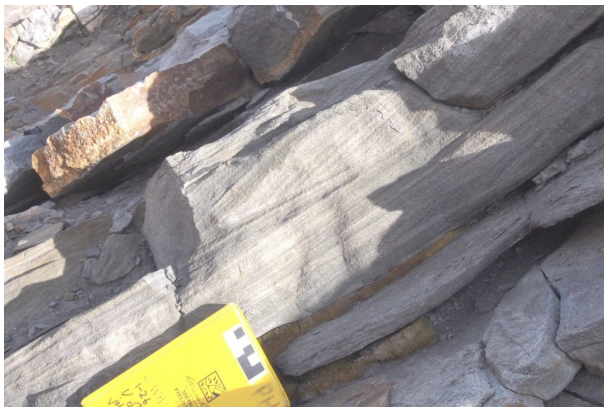

Figure 14. Cross-bedding truncation indicates that these strata are upside down. Banff, Alberta.

Sole markings

Sole markings are a second type of sedimentary structure that is useful for structural geologists. Sole markings are formed when coarse sediment (usually sand) is deposited rapidly (usually by a current) on a muddy substrate. Sole markings include:

- **Groove casts**: grooves are made by currents dragging objects across the mud; these are then filled by sand and preserved as molds on the base of a sandstone bed;
- **Flute casts**: currents produce scoop-like depressions in the mud that fade out in a down-current direction; these are then filled by sand and preserved as molds on the base of a sandstone bed;
- **Bioturbation structures (trace fossils)**: horizontal burrows and trails are filled by sand and preserved as molds on the base of a sandstone bed.
- **Load structures**: bulges in the bottom of a sandstone bed formed when denser sand sinks into less dense wet mud.

Note: strictly speaking, all these structures should be called molds, not casts. However, the term 'cast' is more commonly used.

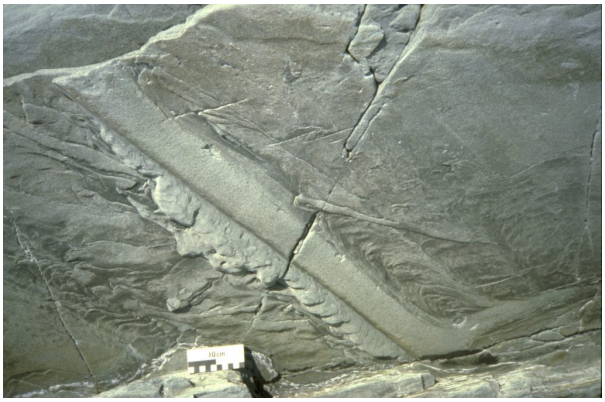

Figure 15. Groove casts. Cambrian Goldenville Group, Nova Scotia.

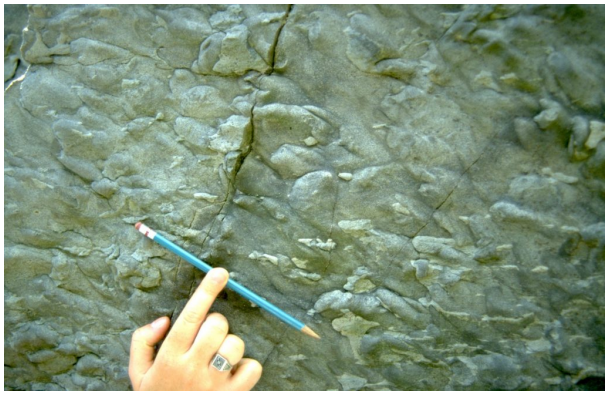

Figure 16. Flute casts. Cambrian Goldenville Group, Nova Scotia.

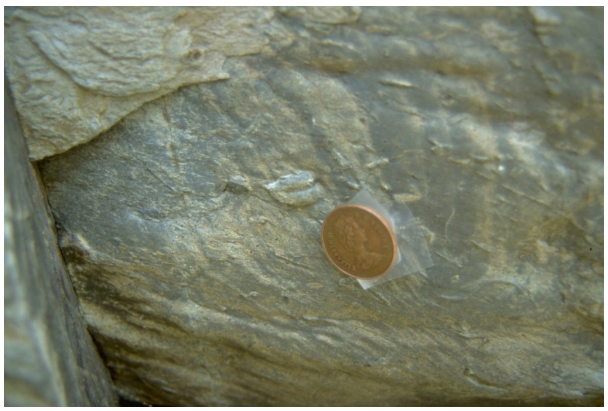

Figure 17. Bioturbation structures. Cambrian Goldenville Group, Nova Scotia.

Structures generated by soft-sediment deformation

Recently deposited sediment may be deformed while it is unlithified. Soft-sediment deformation structures can be challenging for the structural geologist as they are difficult to distinguish from tectonic structures, formed after the sediment was lithified. There are a number of categories.

- **Mudcracks:** these are formed by shrinkage of mud as it dries out. Mudcracks are most visible when they are filled by overlying sediment that is different. They thin downwards to a point and therefore can be good way-up indicators.
- **Load structures**: bulges in the bottom of a sandstone bed formed when denser sand sinks into less dense wet mud. Load structures also fall into the category of **sole markings.** Corresponding narrow tongues of mud penetrating upward between load structures are called **flame structures.**
- **Convolute lamination:** sand that is deposited under water is often initially very loosely packed. Subsequently, the grains may settle into a denser packing, and the water between the grains escapes upward. As this occurs, the water may **liquidize** the sand. Any lamination may become deformed into complex chaotic folds. Convolute lamination is only a good way-up indicator if it is truncated by younger laminae.
- **Slump structures:** sediments that are deposited on a slope may undergo catastrophic slope failure, and start to move under the influence of gravity. Beds may become tightly folded as a result of this type of process. Slump folds can be difficult to distinguish from tectonic folds, and are not particularly effective as way-up indicators. However, if the way-up is known from other structures, slump folds can be used in sedimentology and basin analysis as indicators of **paleoslope.**

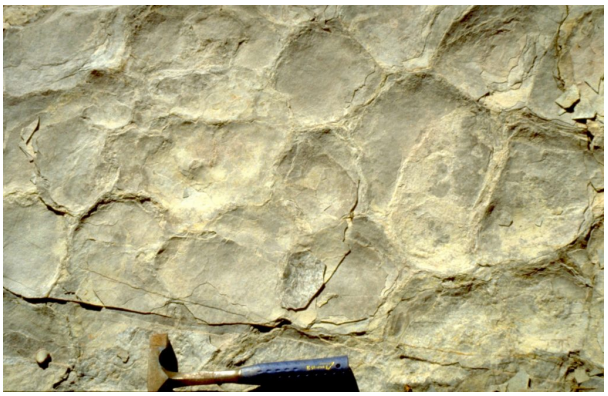

Figure 18. Mudcracks (top view). Ordovician Aguathuna Formation, Port au Port Peninsula, Newfoundland.

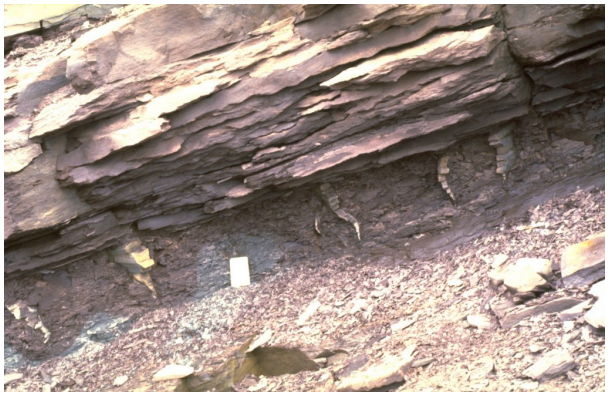

Figure 19. Mudcracks (side view). Carboniferous Mabou Group, Lismore, Nova Scotia.

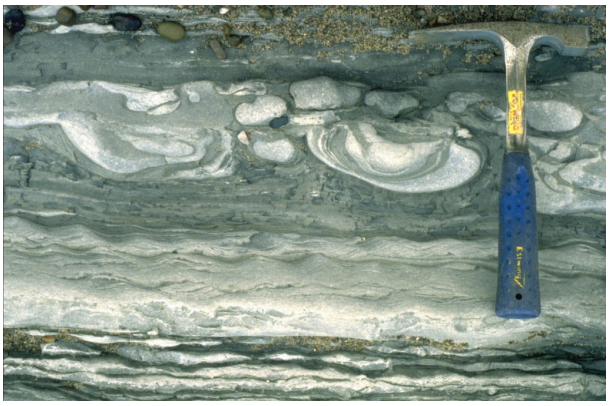

Figure 20. Load structures. Ordovician Lower Head Formation, Newfoundland.

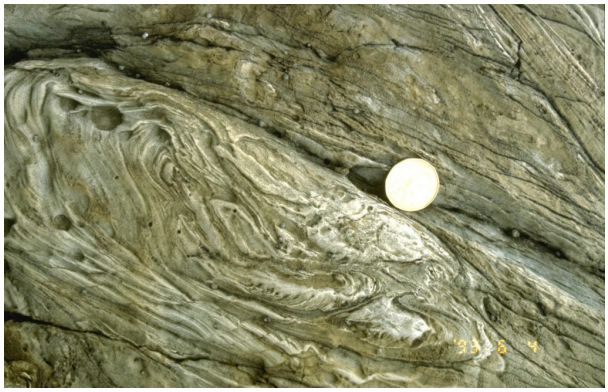

Figure 21. Convolute lamination. Ordovician Eagle Island Sandstone, Newfoundland.

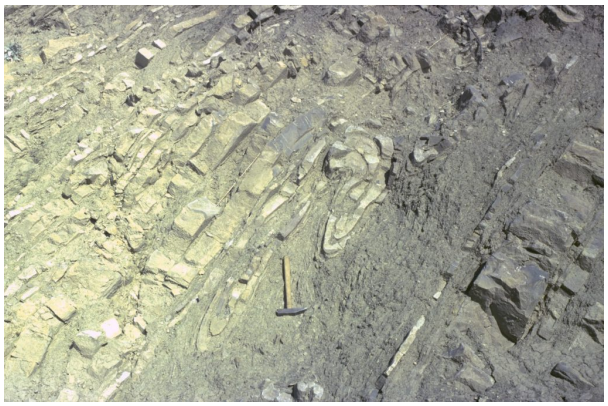

Figure 22. Slump folds. Isparta province, Turkey.

Primary structures in igneous rocks

Intrusions

Intrusions by their nature do not typically show stratification, and cannot usually be used to determine tilting or way-up. However, in unravelling the structural history of a complex region, it is important to know the relative timing of intrusions, and this is where contact relationships are all-important.

Exocontact features are formed in the **host rock** (also known as **country rock)** by the effect of an intrusion. A metamorphic **aureole** (baked zone) is often recognizable from changes in texture or mineralogy. There may be minor intrusions where magma has filled cracks branching off the main intrusion. These are called **dykes** (dikes in the US) unless they are parallel to strata in the host rock, in which case they are **sills**.

Endocontact features are formed within an intrusion, where it comes in contact with the host rock. A **chill zone** is typically finer-grained than the bulk of the intrusion. **Xenoliths** are pieces of host rock that broke off and are surrounded by the intrusion.

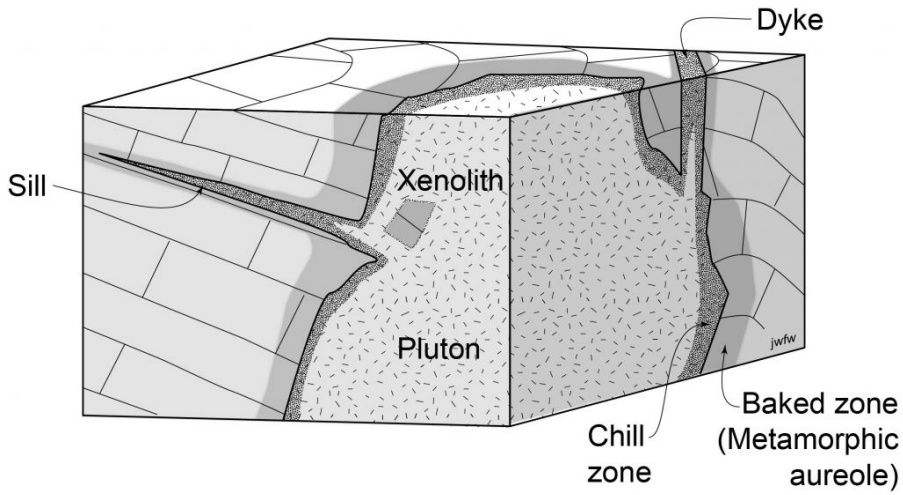

Figure 23. Block diagram showing features of igneous intrusive contacts.

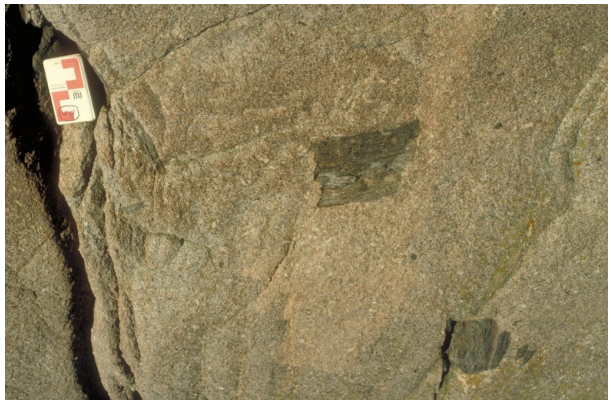

Figure 25. Xenoliths of Cambrian Halifax Group in Devonian Granite, Portuguese Cove, Nova Scotia.

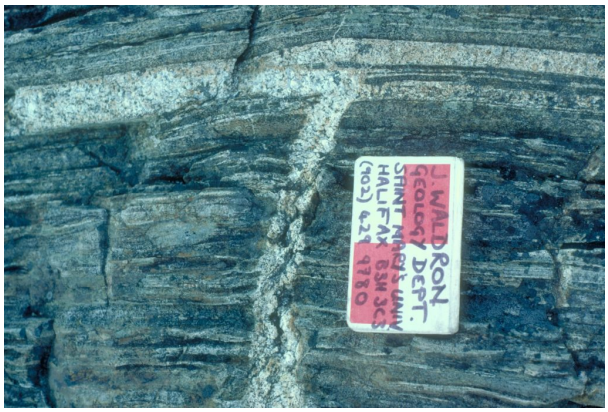

Figure 24. Dyke and sill of Devonian granite intruded into Cambrian Halifax Group, Nova Scotia.

Volcanic rocks

Volcanic rocks are typically stratified, but bedding is often much less clear than in sedimentary rocks. Sometimes the contacts between volcanic flows are conspicuous because they are weathered. Soil layers called 'bole', consisting of soft, clay-rich weathered lava are sometimes visible.

Lava erupted under water typically forms balloon-like **pillows** typically 0.5 – 2 m in diameter, formed by rapid chilling. Later pillows conform in shape to those beneath them in a flow, giving a general indication of way-up.

Thick lava flows may shrink and crack as they cool, producing **columnar joints**. These typically form perpendicular to the base and top of a flow. As a result, the columns are elongated in the direction of the *pole to stratification* and therefore can be used to estimate the orientation of strata where bedding cannot be observed directly.

Note that columnar joints are common in sills too. Sills can be distinguished from flows only by looking at their contacts: sills show intrusive contacts top and bottom, whereas flows typically show one weathered surface.

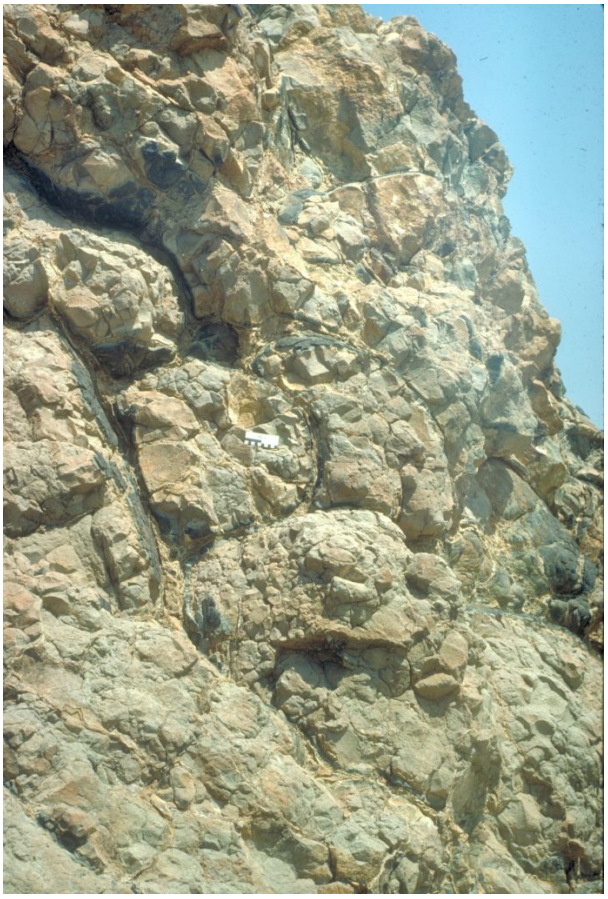

Figure 26. Pillow lavas. Cretaceous Troodos Massif, Cyprus.

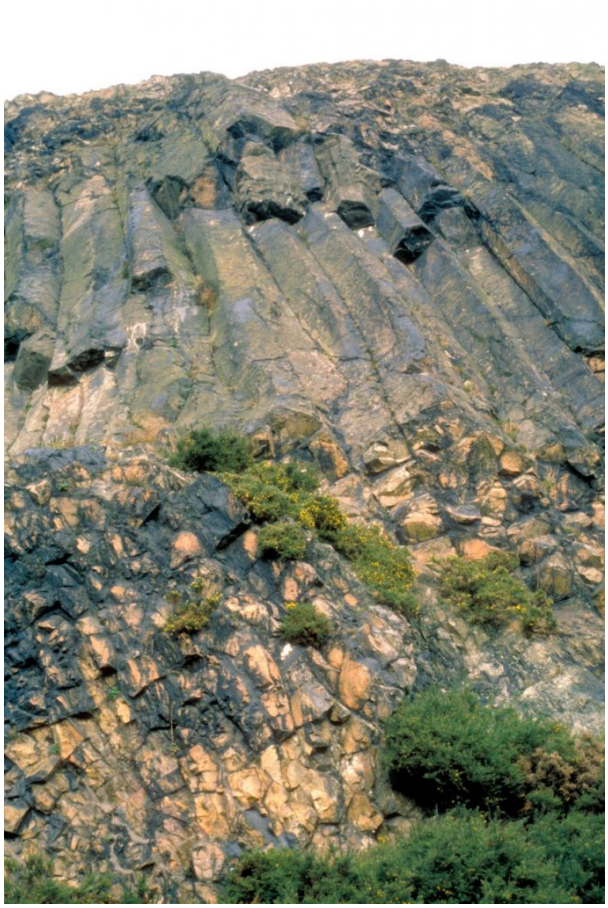

Figure 27. Columnar joints in sill. Salisbury Crags, Edinburgh, Scotland.

• Lab 2. Cross-sections and Three-point Problems

Topographic profiles and cross-sections

Topographic profiles show the shape of the Earth's surface in a view that simulates a vertical slice through the landscape. Topographic profiles may be constructed by noting where *topographic contours* cross the line of the profile.

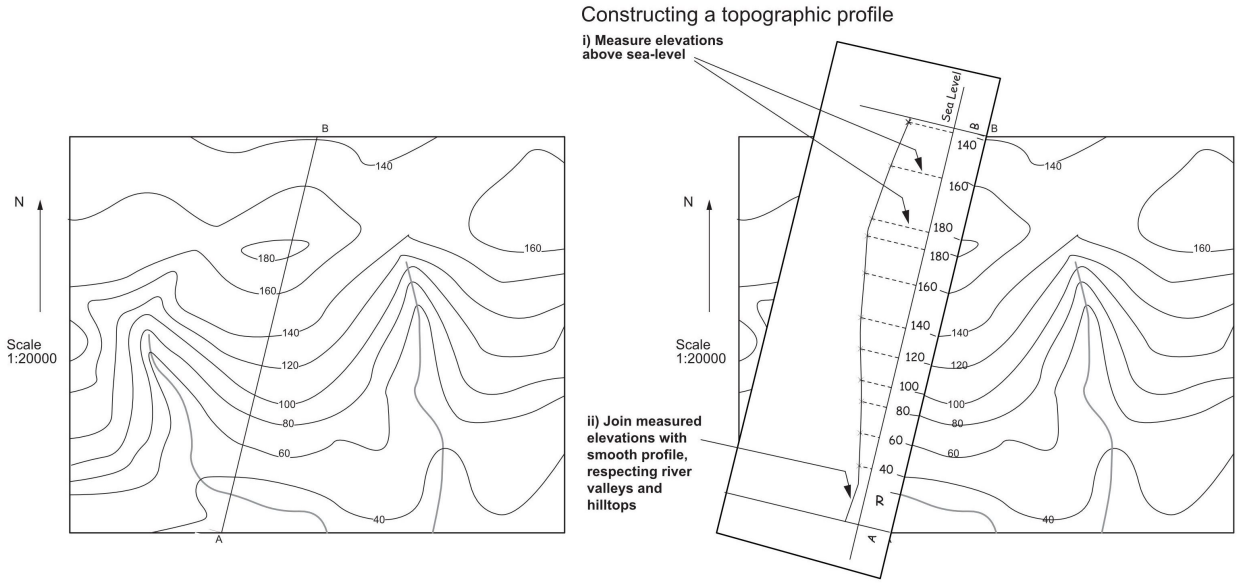

Figure 1. Topographic map, showing technique for drawing a topographic profile along line AB.

You may remember the technique for drawing a topographic profile from your introductory geology course (Fig. 1). On a profile or a cross-section, the ratio of the vertical scale to the horizontal scale, expressed as a fraction, is the **vertical exaggeration**. If the vertical and horizontal scales are equal the section is said to have a **natural scale**. Unless there is a good reason to use vertical exaggeration, *it is generally best in structural geology to draw sections at natural scale.*

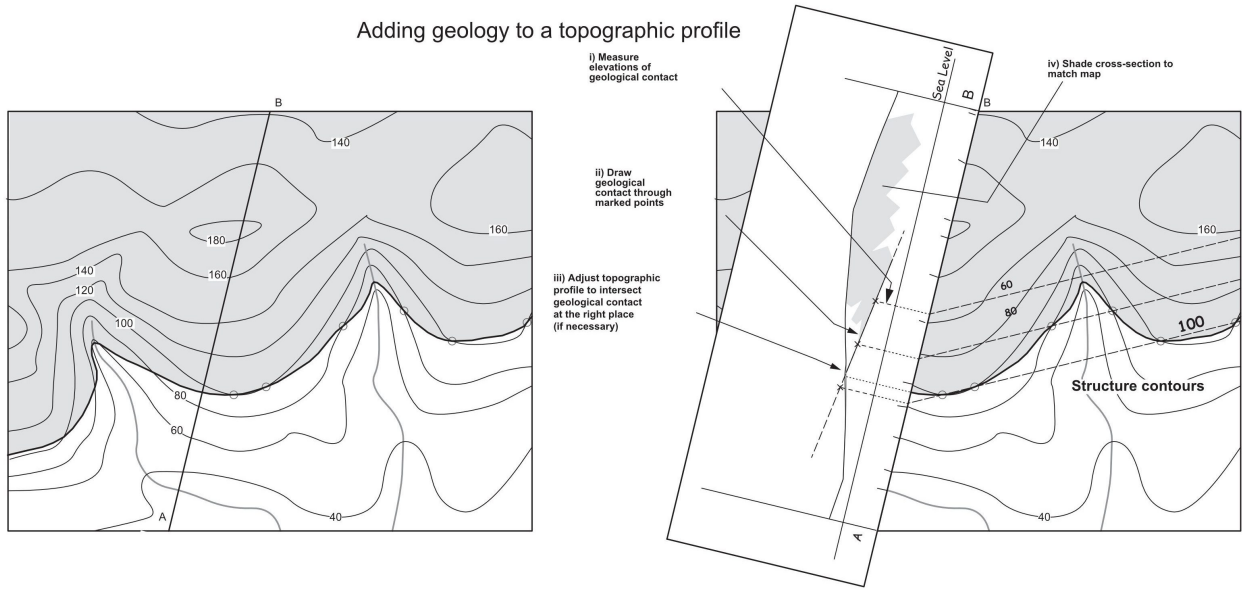

Figure 2. Geologic map, showing technique for adding geology, using structure contours, to make a geologic cross-section.

A vertical **cross-section** showing the trace of a geologic surface may be constructed in exactly the same way by noting where *structure contours* cross the line of section. Where a natural scale has been used and the line of section is perpendicular to the strike, the cross-section shows the true dip. On sections oblique to strike, the cross-section shows the **apparent dip.** It is possible to demonstrate that apparent dip is *always* less than true dip. Figure 3 shows apparent dip and true dip in different cross-sections.

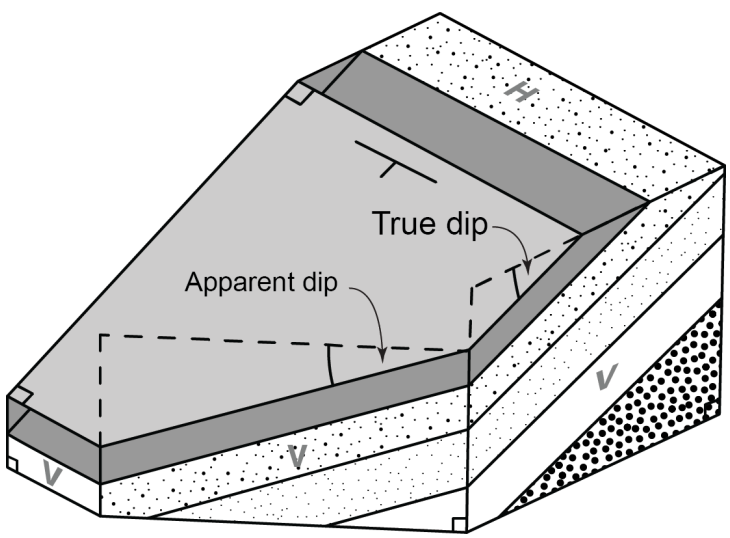

Figure 3. Block diagram illustrating the difference between the true (t) and apparent (a) dip of the stippled plane. Planes labelled H and V are horizontal and vertical respectively, and right angles are labelled in the usual way.

In a cross-section through a succession containing an angular unconformity, there is no possible orientation of the cross-section that will show true dip for both the underlying and overlying parts of the succession, unless they both have the same strike. Cross-sections with vertical exaggeration show neither true nor apparent dip.

Three-point problems

Structure contours may be drawn for a planar surface if we know its elevation at three points. This is known as a 'three point problem'.

You need three points of known location and elevation all plotted on a map (Fig. 4). One of these points must be the highest – it's labelled A in the diagram. One is the lowest, labelled C. The intermediate point is B. The elevations of the three points are represented in the following by lowercase letters *a*, *b*, *c*, from highest to lowest.

The first step in solving the problem is to connect the high and low points on the map with a line AC. Somewhere along this line there will be a point (call it B') with the same elevation as B. The distance of B' along line AC is proportional to the height differences.

In other words: (*Length* AB') / (*Length* AC) = (*a*-*b*) / (*a*-*c*)

so (*Length* AB') = (*Length* AC) × (*a*-*b*) / (*a*-*c*)

Use this relationship to locate B', and join B and B' with a line. This is your first structure contour.

Since we are assuming this is a planar surface, we can also draw two more contours at elevations *a* and *c*

It's unlikely that a, *b or c* is a 'round number' like 200 or 5000, comparable with the topographic contours on the map. There are several ways to find a contour with a round number value (call it *d*). Probably the easiest is to repeat the calculation above, to locate a point with elevation *d* that lies on line AC:

(*Length* AD) = (*Length* AC) × (*a*-*d*) / (*a*-*c*)

Note that in the example, point D lies beyond the end of line AC, but this is not necessarily the case; the same method can be used to find contours that pass between A and C.

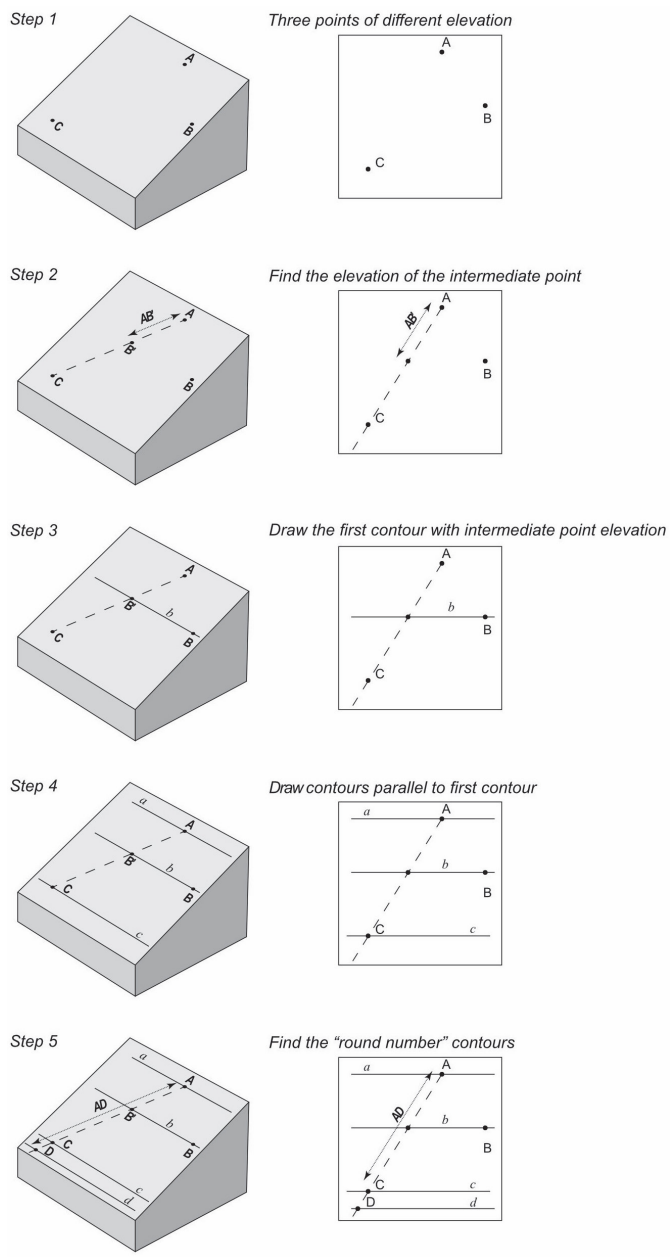

Figure 4. Map and block diagram illustrating solution of three-point problems. A, B, *and* C *are three points at different elevation on the surface. 3-D view on the left, map view on the right.*

Assignment

1.*

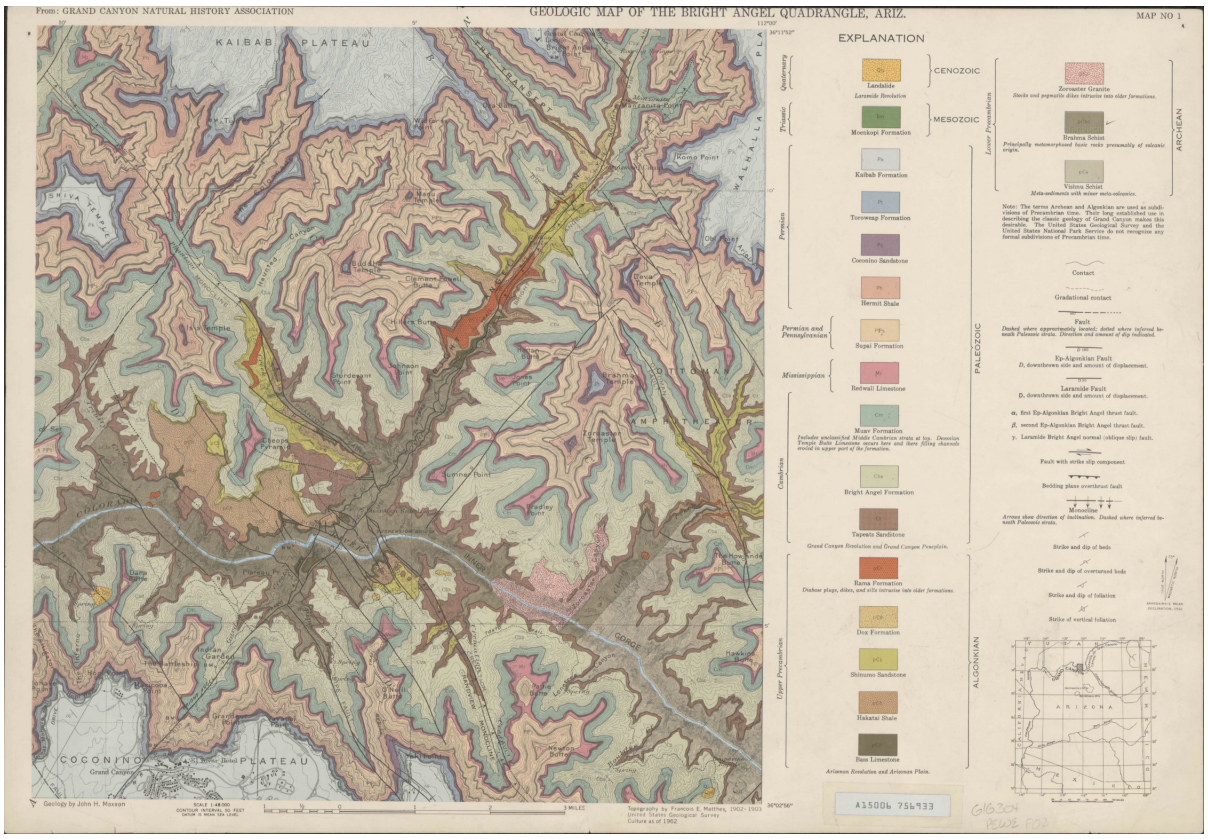

Examine the geological map of the Grand Canyon. Even without structure contours, we can make some inferences about the orientations of different geological units.

Lab 2 Question 1. Geological Map of the Grand Canyon (Maxson 1961, USGS, 1:48000).

[Link to larger version of map]

Look at the topographic contours and notice that their spacing varies dramatically. In some places they are widely spaced, whereas in others they are so close together that they merge together. The steepest slopes are typically found on particular geologic units of erosion-resistant rocks, known as 'cliff-forming' units.

a) Using the legend, identify and name one cliff-forming Paleozoic unit that outcrops in consistently steep topographic slopes.

In addition to information about erosion-resistance, the map pattern carries information about the dip of units. Based on the map pattern, what can you say about the dip of the following units? (In each case, your answer should be something like 'approximately horizontal', 'approximately vertical', 'dipping gently', etc.)

b) The Archean units

c) The Algonquian units

d) The Paleozoic units

e) The Bright Angel Fault

In addition, the map gives you information about geologic time, both by the principle of superposition (younger rocks on top of older) and by the principle of cross-cutting relationships (older structures are cut by younger). An angular unconformity is a type of cross-cutting relationship where a younger unit lies on the eroded surfaces of many different older units.

f) Look for unconformities that are visible in the map pattern and identify two. In each case, specify which unit lies immediately above the unconformity surface. (This is the best way to specify the location of an unconformity in a stratigraphic succession because typically a single upper unit lies on a variety of lower units). For each unconformity, say which units of rock are overstepped, and also mention any evidence for onlap at the unconformity surface.

g) There is at least one more unconformity on the map but it is a disconformity, so there is no cross-cutting relationship. Using the legend and your knowledge of the geologic timescale, identify its location in the stratigraphy.

2. Map 1 shows the trace of an unconformable contact between slate and an overlying conglomerate. Conformably overlying the conglomerate is sandstone and limestone.

Lab 2, Map 1: Stratified units overlying slate with veins

a. Draw structure contours on the unconformity surface.

b. Determine its orientation (strike and dip).

c. Draw structure contours on the remaining contacts. You may notice that some structure contours are shared between multiple surfaces. Draw the structure contours in pencil and label each surface with a different colour.

d. Draw two vertical topographic profiles with bearings of 099° and 000° through the point P. You may remember the technique for drawing a topographic profile from your introductory geology course. The scale of the map is 1:7500. Your topographic profiles should be drawn at **natural scale** (no vertical exaggeration).

e. Now add the unconformity to the topographic profile to make a cross section. To do this, use the intersections of structure contours with the profile in exactly the same way you used the intersections of topographic contours in the previous question! (Do not try to use the calculated dip to place the plane on the cross section; if the cross-section is at an angle to the dip it will show an apparent dip, not a true dip. By far the easiest and most accurate way to place surfaces on the section is by using the structure contours. Also, the contour technique always works even if you have to construct a vertically exaggerated section.) If you do not have enough contours to constrain the surface on the cross-section, interpolate contours at intermediate elevations (325, 350, 375 m etc.).

f. Complete the sections by adding in the remaining surfaces and shade the units with appropriate patterns.

*g. Which of the slopes of the traces of the unconformity on the above cross-sections equals the true dip and which an apparent dip?

*h. A copy of Map 1 is provided in next week's lab. Enter your answer from part b in the space provided above the map, as you will need to use these numbers.

3. Also on Map 1 is a dotted line representing the trace of a gold-bearing vein in slates exposed on the hillside at S. A planar gold-bearing vein was also intersected in borehole Q, 100 m below the topographic surface, and in borehole T, 300 m below the surface. Assuming all three observations are of the same gold vein, you have enough information to determine its orientation.

   Use the 3-point method to draw structure contours on the vein.

   a. Determine its strike and dip.

   b. Draw the subcrop line of the vein by finding the intersection of the two sets of structure contours.

   c. Determine the trend and plunge of this line.

   d. Complete the outcrop pattern of the vein on the map.

   e. Add the vein to both cross-sections.

   f. * A prospector suggests drilling through the outlier at Y to look for the gold vein below the unconformity. Explain why this suggestion would be a bad idea.

   g. * The prospector then suggests drilling through the inlier at X to look for the gold vein below the unconformity. Explain why this suggestion would also be a bad idea.

   h. * Enter your answers from parts b and d in the spaces provided above the map in next week's lab, as you will need to use these numbers.

Lab 2 Map 1 Copy orientations for Lab 3

D. Stereographic Projection

Introduction

Stereographic projection is a powerful method for solving geometric problems in structural geology. Unlike structure contouring and other map-based techniques, it preserves only the orientation of lines and planes with no ability to preserve position relationships. However, it is extremely useful, as orientation problems are very common in structural geology. Stereographic projection has been in use since the second century B.C. and is a popular method used by crystallographers as a tool for representing crystal form. However, there is one important difference. Whereas crystallographers use an ***upper hemisphere projectio***n, structural geologists always use the ***lower hemisphere***. There is a good reason for this: the lower hemisphere represents the region beneath the Earth's surface where the rocks have not yet been eroded away. However, if you have already met the stereographic projection in mineralogy, the lower hemisphere may take a little getting used to. Try to imagine that you are looking down into a bowl-shaped depression in the Earth's surface. The on-line visualization tool at https://app.visiblegeology.com/stereonet.html may also help.

Stereogram basics

There are two parts to any stereographic projection. The projection itself, or **stereogram,** is usually drawn on tracing paper, and represents a bowl-shaped surface embedded in the Earth. The **stereographic net** or **stereonet** is the 3-D equivalent of a protractor. It is used to measure angles on the projection. To measure angles, we need to rotate the net relative to the tracing paper. For practical reasons we usually turn the tracing paper and keep the net fixed, but it is important to remember that in reality, the projection has a fixed orientation and the net should be rotated to make measurements.

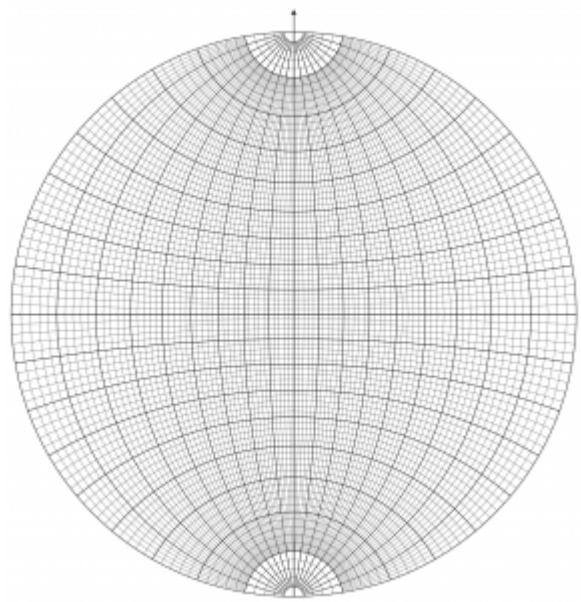

Figure 1. Wullf net for plotting and measuring features on a stereographic projection

To construct a stereogram, take a sheet of tracing paper and draw a circle, with the same radius as an available stereonet. This circle is known as the **primitive**. Mark the centre with a cross, and mark a north arrow on the primitive at the top of the page. Mark E, S and W (or 090, 180 and 270) points at 90° intervals around the primitive. It is sometimes helpful to reinforce the centre with adhesive tape on the back of the tracing paper.

The stereonet may be reinforced with card to extend its life. It is convenient to place an old-fashioned thumb tack through the centre of the net. Protect yourself and others from the thumb tack by keeping it embedded in an eraser while not in use. There are several varieties of stereonet available. We will start with a Wulff net, which is used for the construction of the true, or **equal-angle** stereographic projection. In later labs we will use a Schmidt net, which constructs an **equal-area** projection.

Principle of stereographic projection

For stereographic projection, a line or a plane is imagined to be surrounded by a **projection sphere** (Fig. 1a). A plane intersects the sphere in a trace that is a **great circle** that bisects the sphere precisely. A line intersects the sphere in a point. To image features on a sheet of paper, these traces and points are projected from a point at the summit or **zenith** of the sphere onto the equatorial plane. This is clearer in a diagram (Fig. 2b), which shows the method for stereographic projection of a dipping plane. A family of planes dipping at various increments is shown in Fig. 3a. Planes project as curves that are actually perfectly circular arcs called **cyclographic traces** or just **great circles.** Lines project as **points** also known as **poles.**

As a general principle, planes that dip at low angles are represented by great circles having significant curvature and lying closer to the primitive, whereas steeply dipping planes are characterized by straighter great circles passing close to the centre of the plot. All vertical planes will project as straight lines passing through the centre of the stereogram.

Sometimes we represent a plane by its **pole**. The pole to a plane is the plot of a line perpendicular to the plane. For a horizontal plane the pole is in the centre of the net. Gently dipping planes have poles near the centre; steeply dipping planes have poles near the edge. *The pole is always in the opposite quadrant to the great circle.* Poles are used when plotting numerous great circles would make the plot cluttered and confusing.

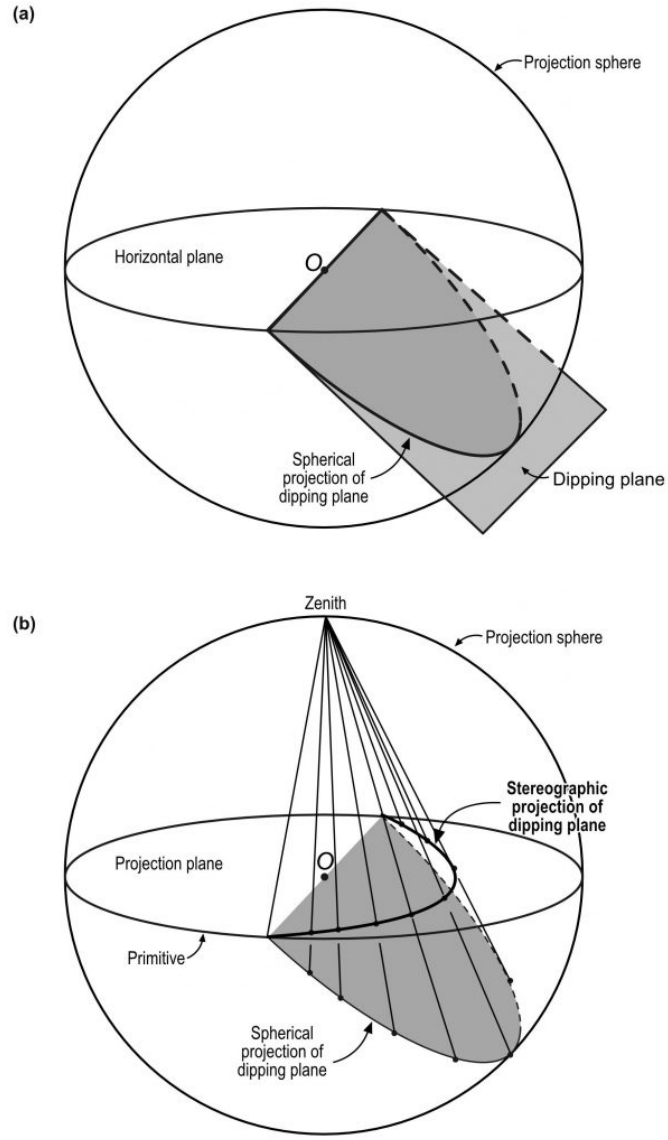

Figure 2. Principle of the stereographic projection.

Features of the net

The stereographic net assists in the construction of great circles and points. It contains a family of great circles intersecting at the top and bottom points of the net (Fig. 3a). Every fifth cyclographic trace is bolder so that ten degree increments can be easily counted. By rotating the net, a great circle can be maneuvered into any desired strike and dip orientation. The net also contains **small circles** (Fig. 3b) that are helpful in solving rotation problems, and act as a scale of pitch angles along each great circle.

One great circle on the net corresponds to a vertical plane and is straight. It runs from top to bottom of the net. One trace in the family of small circles is also straight, from left to right on the net; it is actually a great circle too. These two intersecting lines form four **straight radii** which are crucial for counting angles of dip and plunge.

When the plot is located so that its north arrow coincides with the top of the net, it is said to be in the **reference position.**

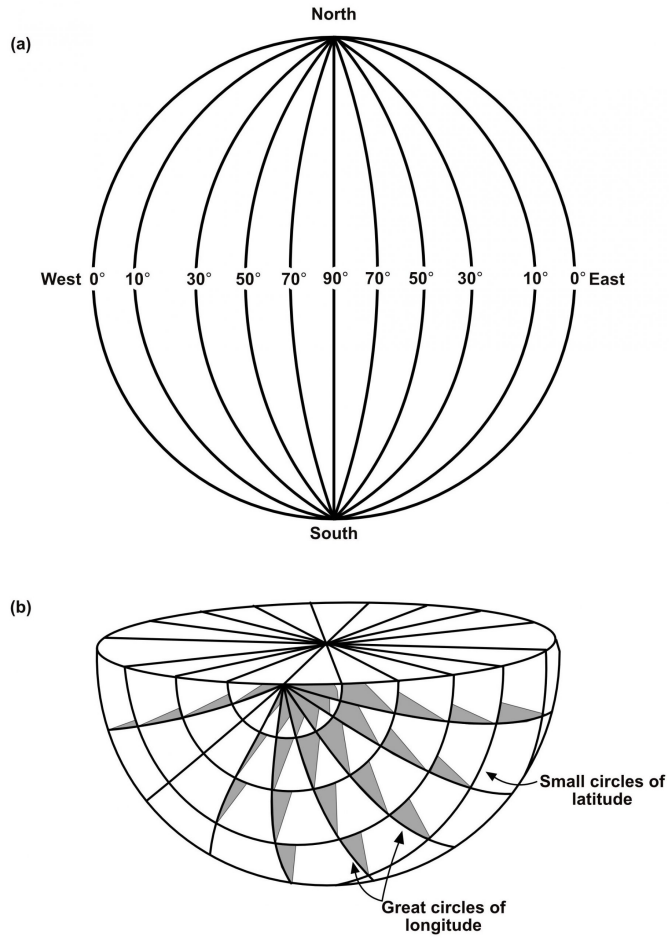

Figure 3. Great and small circles.

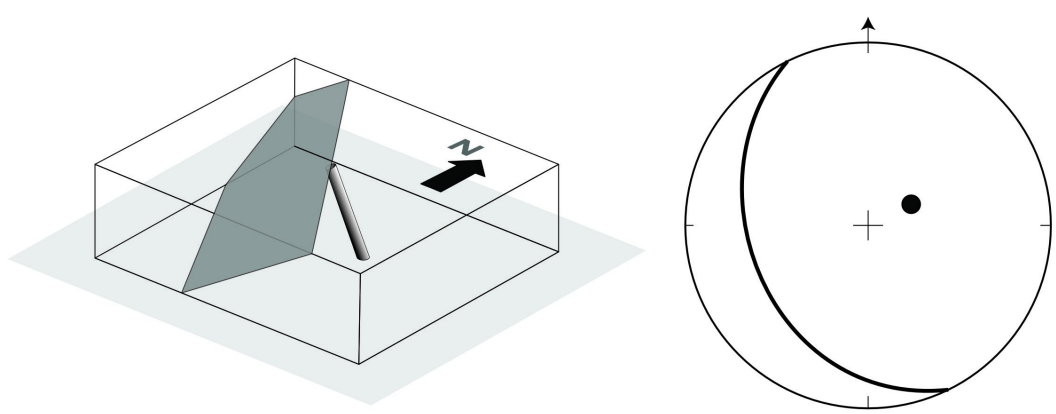

Figure 4. Block diagram and stereographic projection of a plane and its pole.

Two applications of the stereographic projection

True and apparent dip

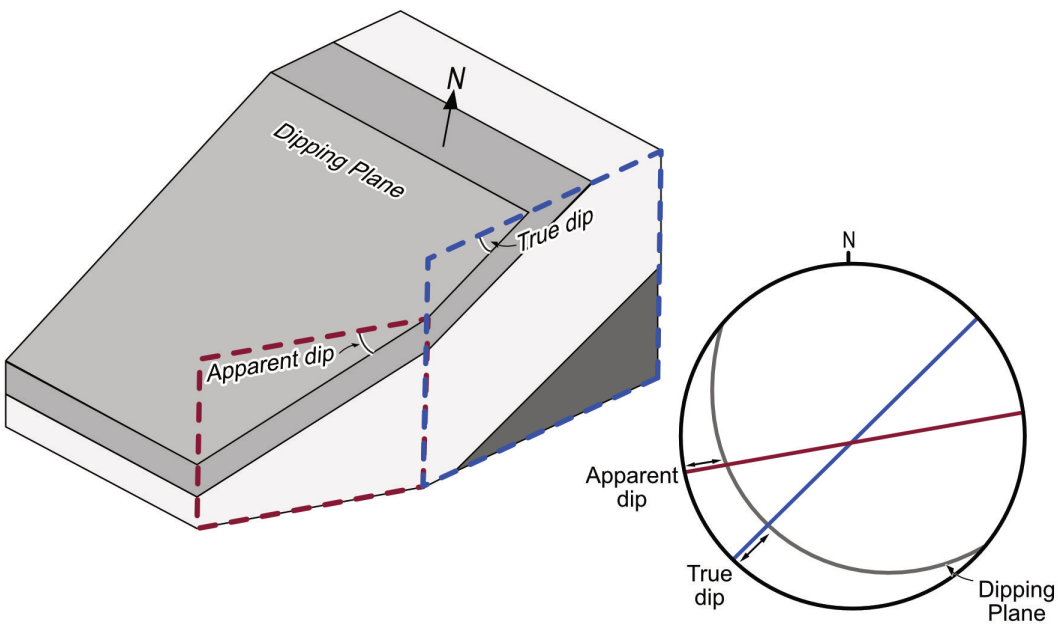

Figure 5. Converting between true and apparent dip with the stereographic projection.

In lab 2 you encountered the terms 'true dip' and 'apparent dip'. Refer back to lab 2 if you need to remind yourself of the difference. In principle, it's possible to make conversions between true and apparent dip by trigonometry. However, it's generally much easier to make the conversion using the stereographic projection. The construction is shown in Fig. 5.

True and apparent thickness

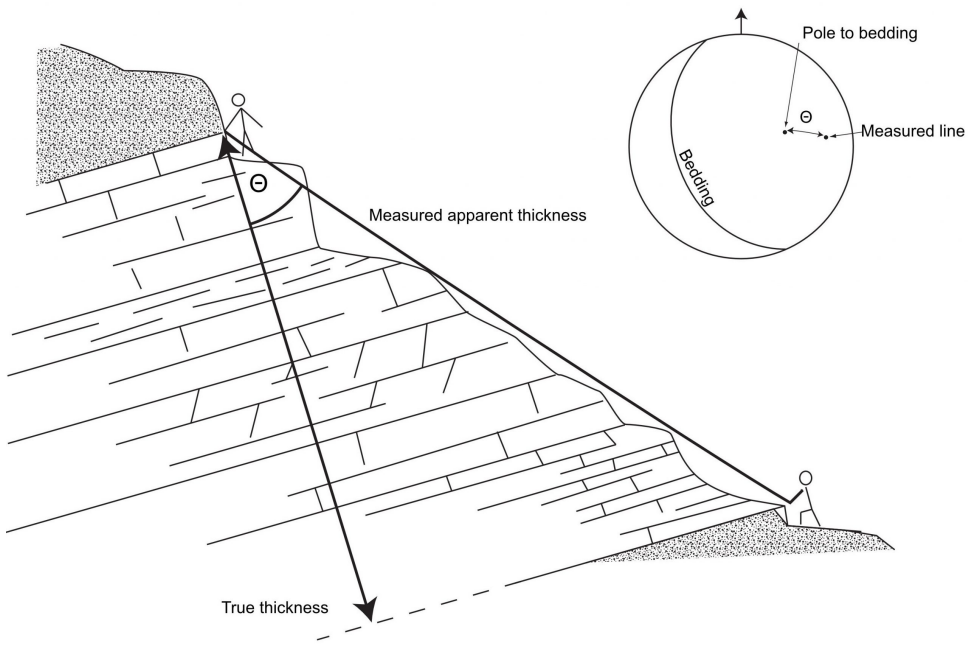

A common problem in stratigraphy is to determine the true thickness of a formation. True thickness is measured perpendicular to the plane of bedding. Often, in the field or in a subsurface well, an apparent thickness is measured – one that is oblique to bedding, and therefore overestimates the true thickness (Fig. 6). There are many trigonometric methods for calculating true thickness, depending on the exact circumstances of measurement. However, one method using the stereographic projection works every time: multiply the apparent thickness by the cosine of the angle (θ) between the pole to bedding and the line of measurement (the trend and plunge of the traverse, tape measure, or whatever measuring device was used).

$$\text{True thickness} = \text{Measured thickness} \times \cos(\theta)$$

Figure 6. Calculating the true thickness of a carbonate unit, using measured apparent thickness and the pole to bedding. True thickness = Measured thickness × cos(ϑ).

• Lab 3. Working with Stereographic Projections

Basic plotting operations

Setting up the projection

You will need a Wullf net. You can download one here: WULFF NET 15 cm.

For use in this course, your net must be 15 cm in diameter. If you download your own, print the Wullf net on a plain sheet of paper at ***at 100% scale.*** *(Many computers will automatically shrink the image to fit a smaller paper area by default. Use the options in the printer dialog on your computer to print at 100%.)*

Next, use an an old fashioned thumb tack to make a small hole through the ***exact centre*** of the net. Then insert the tack pointing upwards, through the hole.

Now, take a sheet of tracing paper, and press it over the net so that the thumb tack makes a neat hole in the centre.

Then, trace the circular outline, the edge of the net, known as the primitive, on the tracing paper. Mark the four cardinal points N, E, S, W, ***on the tracing paper***[1] You will sometimes see ***nets*** which have been labelled with N, S, E and W. We do not recommend this, as the net is rotated, during use, into a variety of orientions that are not N-S. Where necessary, we refer to the cardinal points of the net as 'top', 'left, 'bottom' and 'right'. with small 'ticks', and distinguish N with an arrow.

You should now be able to rotate your projection (on the tracing paper) over the net, and then return it to the *starting position* with N at the top.

Plotting the orientation of a line

The simplest geometric information one can display on a stereographic projection is the orientation of a vertical line. It projects as a point in the middle of the stereonet. The next easiest information to portray is the orientation of a line that has a trend due north or due south. With the overlay in the reference position, count the amount of plunge from either the north or south index mark (as appropriate) on the primitive towards the center of the net along the N-S line, and place a dot on the tracing paper at this position. Remember, a line is represented by a point on the stereogram.

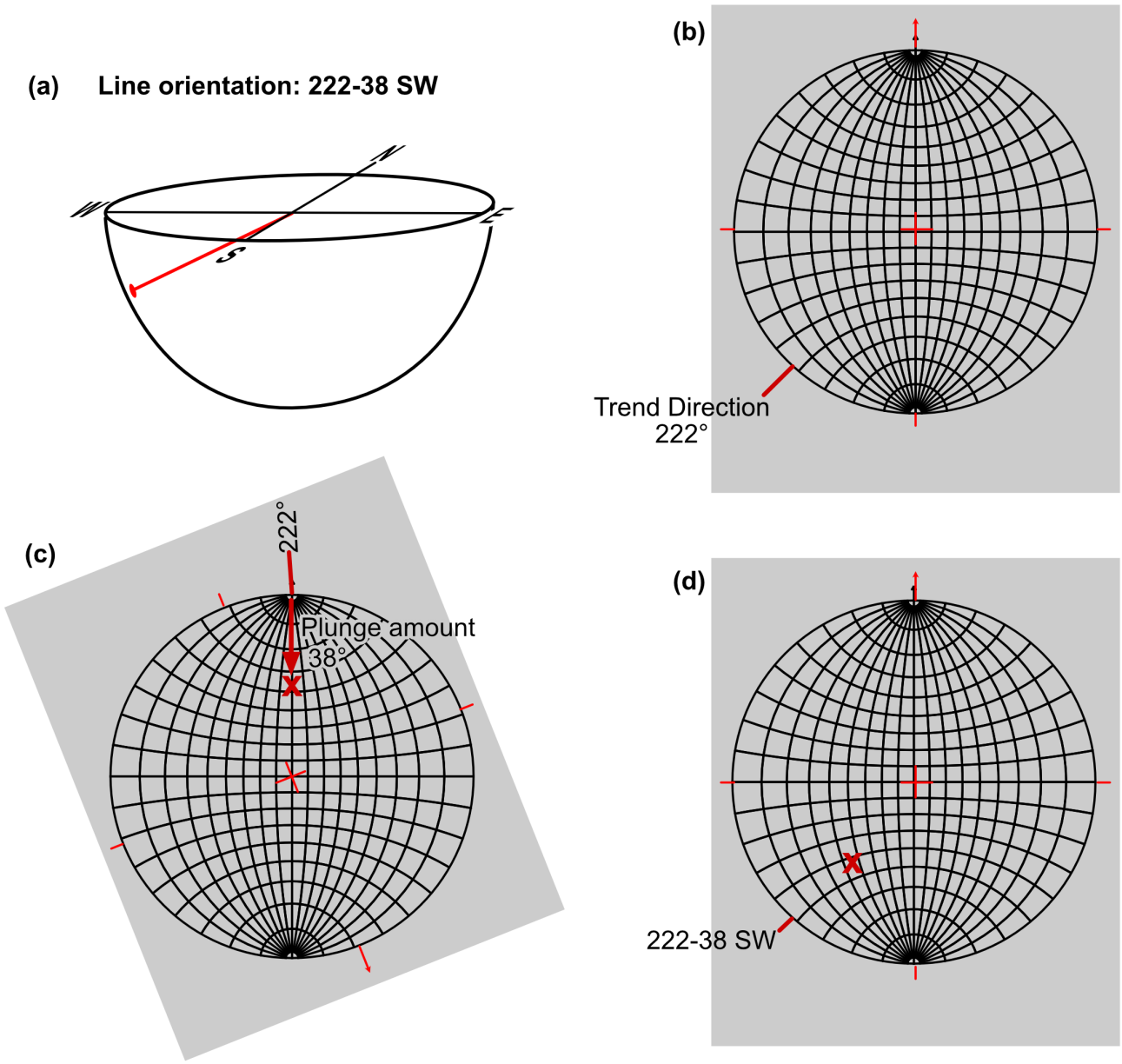

Figure 1. Procedure for plotting the stereographic projection of a plunging line. Plunge of 38 and trend of 222. Tracing paper shown grey.

Example problem: Plot the point L representing the line 300-50. On your projection label the angles corresponding to the trend and plunge.

The procedure for a line of general orientation is as follows:

a) Visualize the problem first, using a pencil. Imagine that the pencil originates at the centre of the net, and extends downward to intersect a "bowl" below the net. In which quadrant will it intersect the hemisphere, and whether it will be close to the primitive or far away?

b) With the overlay in the reference position, make a mark on the primitive that corresponds to the trend of the line.

1.

c) Rotate the overlay until the mark is aligned with a straight radius of the net; count the angle of plunge inwards from the primitive along the straight radius, and make a small cross.

d) Return the overlay to the reference position and check that the cross is in the expected general position.

Plotting a plane and its pole

Horizontal and vertical planes are straightforward to plot. A horizontal plane is represented by the primitive. N-S and E-W striking vertical planes are represented by the straight lines on the stereonet connecting the N-S poles and E-W positions, respectively. Other vertical planes are straight diameters oriented parallel to the strike.

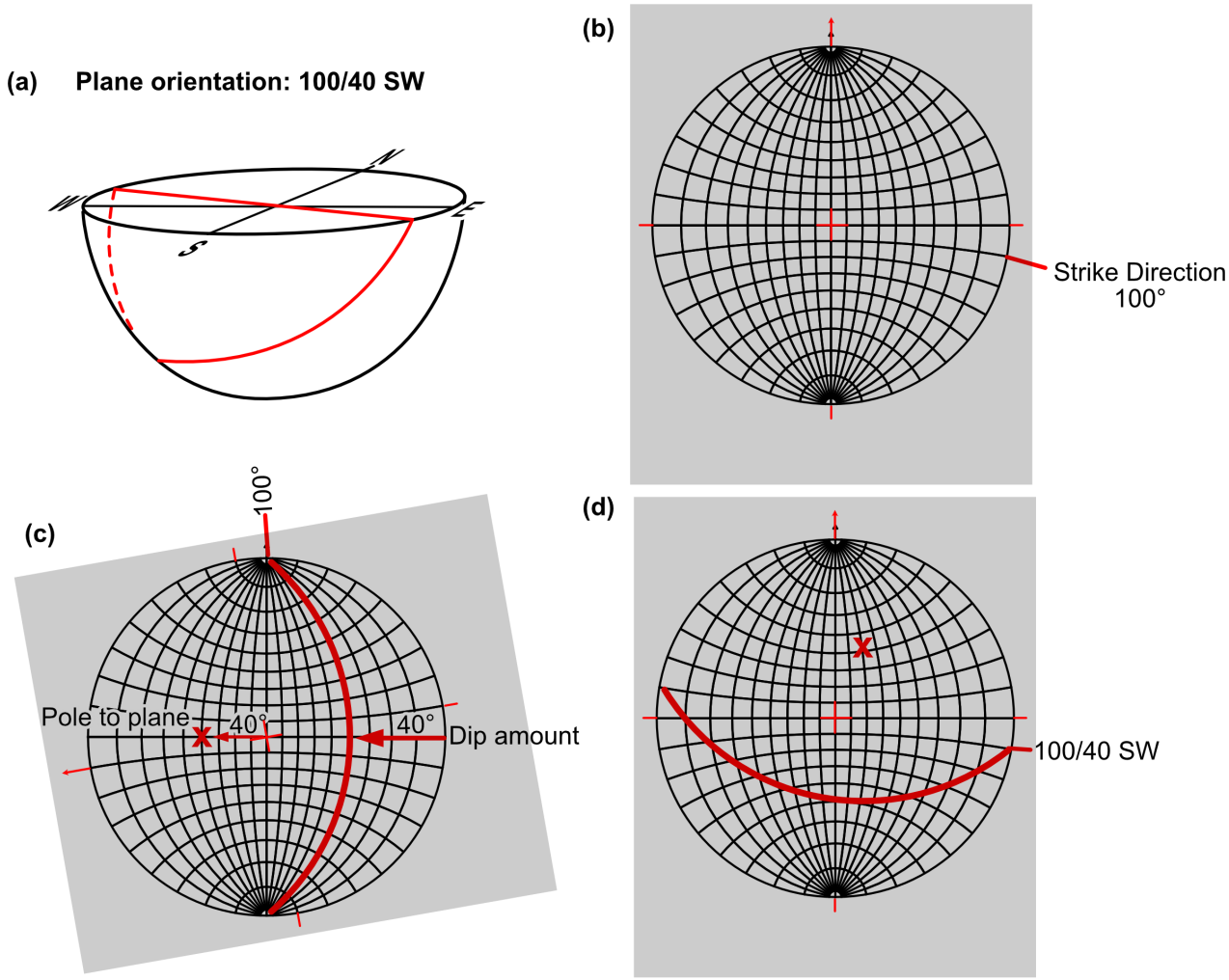

To plot an inclined plane follow these steps:

a) Visualize the problem using your hand or a piece of paper. Imagine that this plane object passes through the centre of the plot and intersects a hemisphere below the net. In which quadrants will the curved line of intersection lie, and how close to the primitive will that curve be? Where will its pole be? The pole should be on the opposite side of the net. If the great circle is near the primitive then the pole will be near the centre, and vice versa.

b) With the overlay in the reference position make a mark on the primitive that corresponds to the strike direction of the plane. As a matter of sound practice, you should always make this mark on the strike direction according to the right hand rule.

c) Rotate the stereonet until the mark is aligned with the top point on the net. **From the right hand side of the net**, count degrees inward along the straight radius, until you reach the amount of dip. Trace the great circle which passes through this point; optionally, to plot the pole to the plane, count the same number of degrees **outward from the centre along the straight radius towards the left side of the net** and mark a small 'x'.

d) Return the overlay to the reference position and check that the great circle corresponds with the anticipated orientation.

Figure 2. Procedure for plotting the stereographic projection of an inclined plane with a strike of 100, a dip of 40, and the pole to the plane. Tracing paper shown grey.

Example problem: Construct the great circle representing the plane 120/50, and its pole. On the projection label the angles corresponding to the plane's strike, dip and numerical dip direction.

Plotting a line in a plane by rake or pitch

A line that lies in a plane plots as a point on a great circle.

a) Plot the plane as a great circle following steps a-c of the previous procedure.

b) From the top point of the net, count degrees ***along the great circle you have just traced*** until you reach the desired angle of rake.

Measuring the orientation of a line from its pole

Finding the orientation of a line from its pole is just the reverse of the plotting procedure above.

a) Rotate the net to place the pole on any of the four straight radii. Mark a point on the primitive at the end of this straight radius.

b) Count degrees of plunge inward from the primitive until you come to the pole. Record the plunge.

c) Return the net to the reference position. Count degrees clockwise round the primitive until you come to the mark made in step a. This is the trend.

Example problem: measure the orientation of the line you plotted in the first example and see if you get the answer you started with!

Measuring the strike and dip of a plane from its great circle

Measuring the strike and dip represented by a great circle is just the reverse of the plotting procedure for a plane.

a) Rotate the net until the plane is on a great circle on the right hand half of the net. (This ensures an answer consistent with right-hand rule.)

b) Mark the end of the great circle that is at the top of the net.

c) Count degrees of dip inward from the right hand side along the straight radius until you come to the great circle.

d) Return to reference position and note the azimuth of the mark made in step b. This is the strike.

Measuring the strike and dip of a plane from its pole

A pole is perpendicular to the plane it represents, so steps a and c are done in a way that seems opposite to the procedure when working with a great circle, or trace!

a) Rotate the net until the pole is on the straight radius on the *left side* of the net.

b) Mark the end of the great circle that is at the top of the net.

c) Count degrees of dip *outward* from the centre along the straight radius toward the *left* hand side of the net until you come to the pole.

d) Return to reference position and note the azimuth of the mark made in b. This is the strike.

Example problem: measure the orientation of the plane you plotted in the first example by working backwards from its pole and see if you get the answer you started with!

Constructions on the stereographic projection

Finding the plane common to two lines

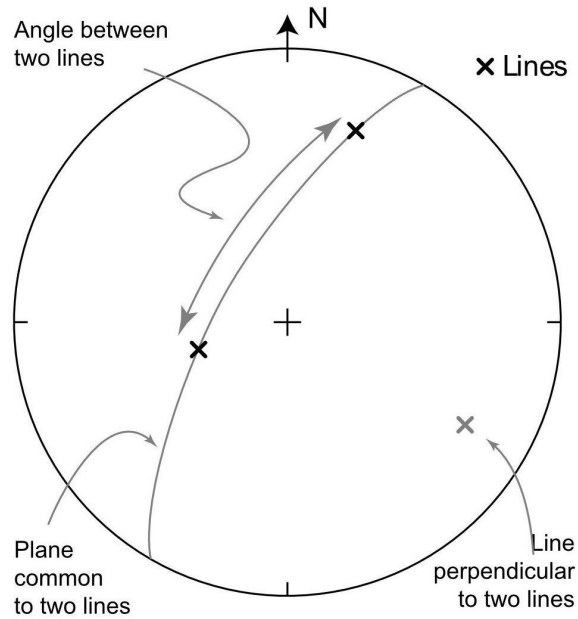

Figure 3. Calculations involving lines.

If you have two lines plotted as points on the stereographic projection, the plane common to the two lines plots as a great circle that passes through both points.

a) Plot both lines as points.

b) Rotate the net so that both poles lie on a single great circle.

c) Trace the great circle representing the plane.

Finding the line perpendicular to two other lines

For any two differently oriented lines, there will be a third line that is perpendicular to both of them.

a-c) Repeat steps a-c above.

d) Find the pole to the plane; it represents the perpendicular line.

Angle between two lines

It's possible to measure the angle between the two lines by counting 2-degree squares along the great circle that passes through both.

a-b) Repeat steps a-b above.

c) Count degrees along the great circle between the two lines.

Note that, unless the lines are at 90°, there will always be *two* answers: one greater than 90° and one less than 90°.

Example problem: Construct the plane common to the lines 318-34 and 206-78; determine the angle between them; also determine the strike and dip of the common plane.

Line of intersection of two planes

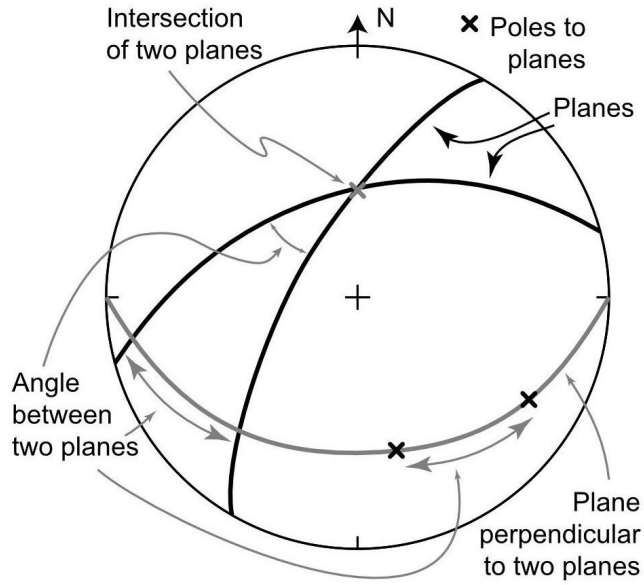

Figure 4. Calculations involving planes.

The line of intersection of two planes is represented by the point where their great circles cross.

a) Plot the two intersecting planes as great circles on the overlay.

b) The great circles intersect at a point on the overlay, which represents a line of intersection of the two planes. Determine the orientation of the line.

Plane perpendicular to two planes

To find the plane perpendicular to two other planes, we first find their line of intersection, and then use it as the pole to a third plane.

a) Repeat step a above

b) Repeat step b above, but instead of determining the trend and plunge, move the point of intersection to the straight radius on the left side of the net.

c) Count the number of degrees outward from the centre of the net, along the left straight radius to this point.

d) Count the same number of degrees inward from the primitive along the right straight radius, and trace the great circle that passes through this point.

Angle between two planes

There are several methods to find the angle between a pair of planes. It is possible to measure the angle between the two great circles with a protractor, but this is not very accurate. Two methods are recommended. The first method is easier to visualize, but the second method is quicker. Use whichever you prefer.

First method

a-d) Find the great circle perpendicular to the two planes as above.

e) Locate the point where each original plane intersects the new great circle.

f) Count the number of degrees along the new great circle between these points.

Second method

a) Plot both planes as poles.

b) Rotate the net so that both poles lie on a single great circle.

c) Count degrees between the two poles.

Important note: there are always two possible answers to the angle between two planes. The two angles will add up to 180°. The only way to figure out which one is the right answer to a given geological problem is to visualize the problem in 3D!

Example problem: Plot the line of intersection of the planes 132/22 and 074/68. Also plot a third plane perpendicular to both, and find the angle between the two planes. Determine the orientation of the line of intersection of the first two planes. Determine the orientation of the perpendicular plane.

Answers to the example problems

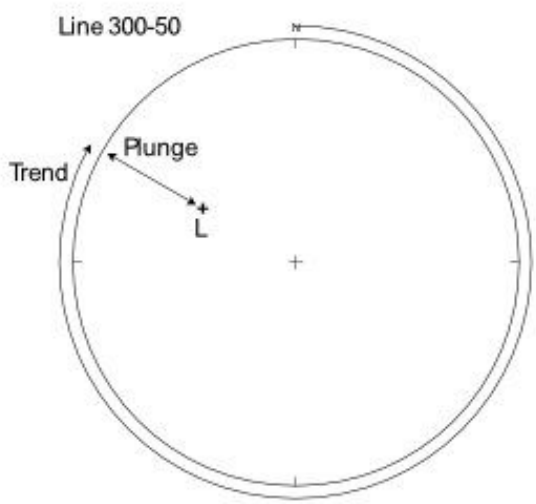

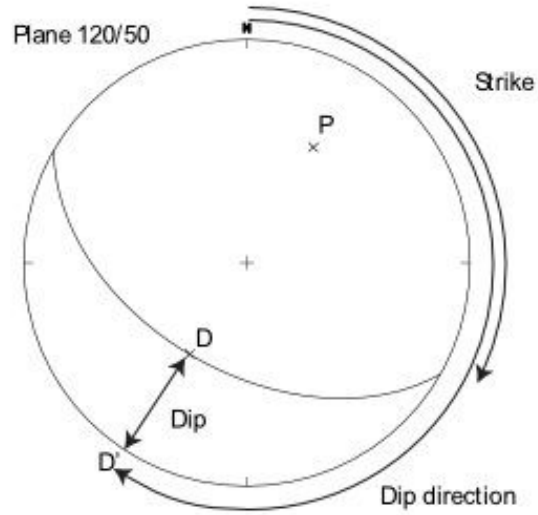

Intersection of the planes 132/22 and 074/68

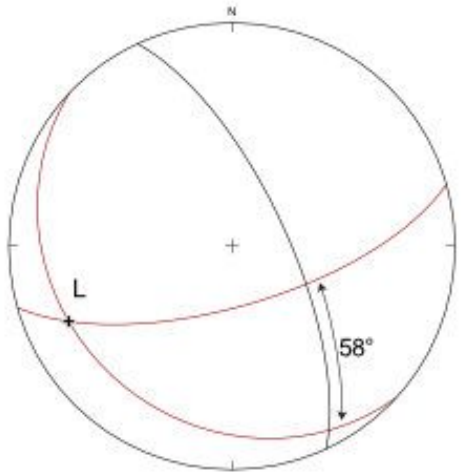

Intersection line 245-20
Perpendicular plane 335/70

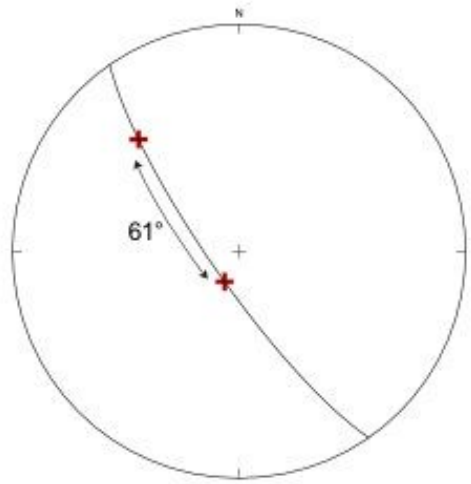

Plane common to the the lines 318-34 and 206-78

Common plane 145/79

The above plots represent the answers to the following problems:

1) *Plot the point L representing the line 300-50. On your projection label the angles corresponding to the trend and plunge.*

2) *Construct the great circle representing the plane 120/50, and its pole. On the projection label the angles corresponding to the plane's strike, dip and numerical dip direction.*

3) *Plot the line of intersection of the planes 132/22 and 074/68. Also plot a third plane perpendicular to both, and find the angle between the two planes. Determine the orientation of the line of intersection of the first two planes. Determine the orientation of the perpendicular plane.*

4) *Construct the plane common to the lines 318-34 and 206-78; determine the angle between them; also determine the strike and dip of the common plane.*

Assignment

1. *Plot and label the position of the following lineations on a stereographic projection:

   a) 020-50, b) 295-10, c) 110-80, d) 170-00, e) 210-90.

2. *On a separate sheet of tracing paper plot and label the position of the following inclined planes and their poles:

   a) 310/40, b) 025/85, c) 134/04, d) 265/00, e) 130/90.

3. *A slab of rock is set up in the lab. It shows a lineation and a foliation.

   (a) Measure the strike and dip of the foliation, and the plunge and trend of the lineation with a compass/clinometer.

   (b) Test your accuracy by plotting both on a stereographic projection. First, plot the foliation as a great circle on a stereographic projection. Next, plot the plunge and trend of the lineation as a point. If your lineation lies on the great circle exactly, your measurement is excellent! More likely, it will fall a little off, reflecting the difficulty of measuring with total precision.

   c) Measure the rake of the lineation with a protractor. Now plot the rake measurement, as a point that lies exactly on the great circle. Measure the angle between the two measurements of the lineation. This is an indication of the precision of your measurements.

   d) Use the result to rate your compass use. (Be honest – this is about assessing your own precision correctly, not the initial measurement!)

Error	Rating
<2°	Master of the clinometer
2-5°	Good
5°-10°	Satisfactory
10°-20°	Could use more practice
> 20°	Probably best to try again

4. Along a vertical railroad cutting, a bed shows an apparent dip of 20° in a direction 298°. On level ground outside the cutting a geologist can measure the strike of the beds as 067, but cannot tell which way they are dipping. Use stereographic projection to determine the true, right-hand-rule strike and dip of the bed.

5. On Ashman Ridge in British Columbia, two geologists measured the distance from the bottom to the top of the Quock Formation as 205 m. The measuring tape had a trend of 187° and a plunge of 20°. If the strike and dip of the Quock Formation was 247/63 N, calculate the true thickness of the formation.

6. The map you worked on last week contains a gold vein cut by an unconformity. Determine the orientation of the subcrop of the vein, by stereographic projection.

   (a) Plot the orientation of the gold vein as a great circle. Plot the unconformity as a second great circle. These values (from last week's lab) will be given to you by your instructors.

   (b) Mark the point where the two great circles intersect. This represents the orientation of the subcrop line. Determine the trend and plunge of this line.

   (c)* Does it agree with the answer you obtained last week by contouring?

   (d) Determine the angle between the vein and the unconformity.

Data from previous lab

Copy of Lab 2 Map 1

Orientation of unconformity: _____

Orientation of vein:_____

Orientation of subcrop line:_____

WULFF NET 15 cm

E. Folds

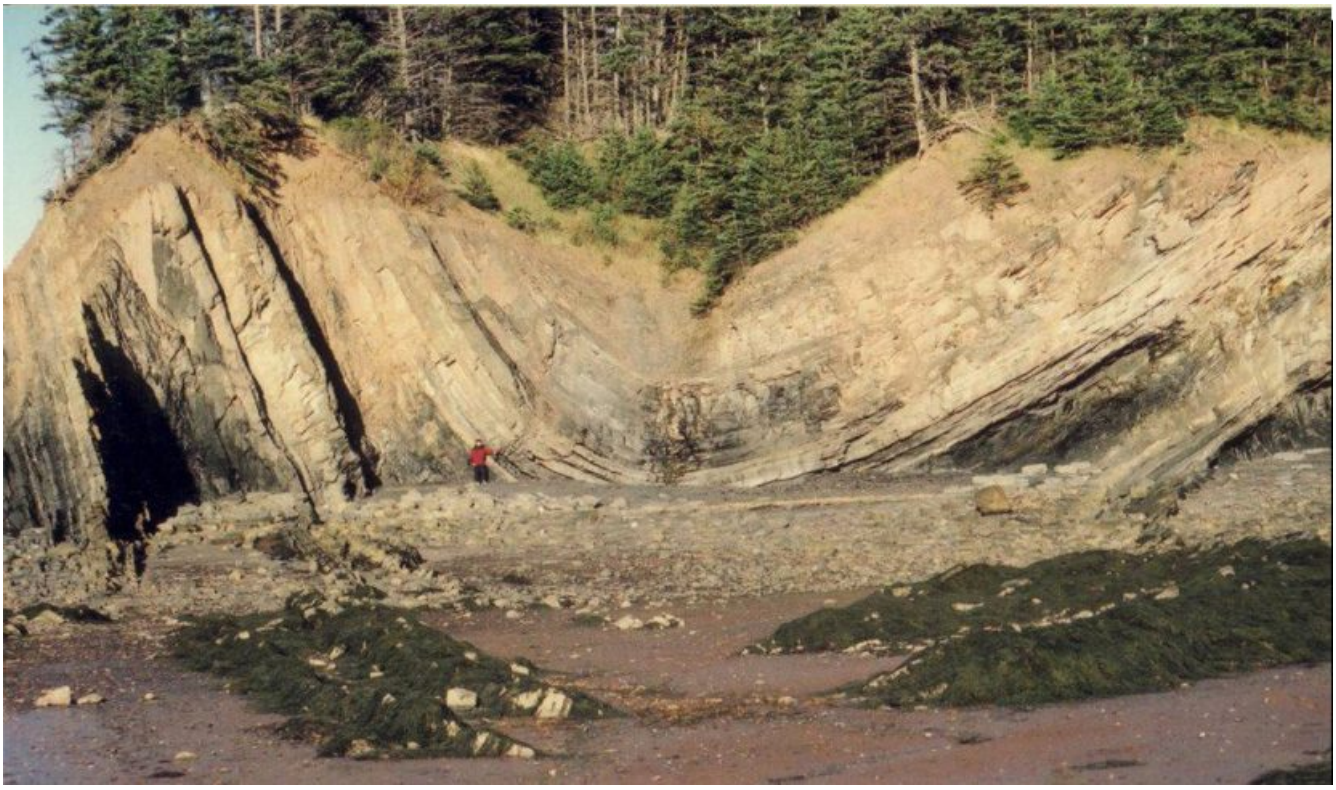

Introduction

Folds are some of the most striking and spectacular features of the Earth's crust. In most cases, folds form where layered rocks have been shortened. Folds are very common, therefore, in **orogenic belts** – regions where the Earth's lithosphere has undergone shortening as a result of plate movements. Orogenic belts often form mountain ranges.

Folds are important economically. Many petroleum traps are located in anticlines. Similarly, gold-bearing quartz veins in several major goldfields were emplaced in spaces (**saddle reefs**) that opened between layers during folding.

As with all structures, we will emphasize geometry first, and then venture into kinematics and dynamics once we have a firm descriptive framework.

Folds are very variable in style. Thus there are many features to describe and measure in typical folded rocks. In the sections that follow, we will distinguish between **variant** and **invariant** features of folds. Invariant features are independent of fold orientation, whereas variant features depend on the orientation of a fold. Invariant features are underlined when they are first introduced in the following sections.

All the terms in the following sections are equally applicable to folds at microscopic, outcrop, and map-scale.

Geometric description of single folded surfaces

The simplest drawing of a folded surface is in **profile** view: an 'end on' view of the fold. Technically, the profile view is a view projected onto a plane perpendicular to the fold hinge.

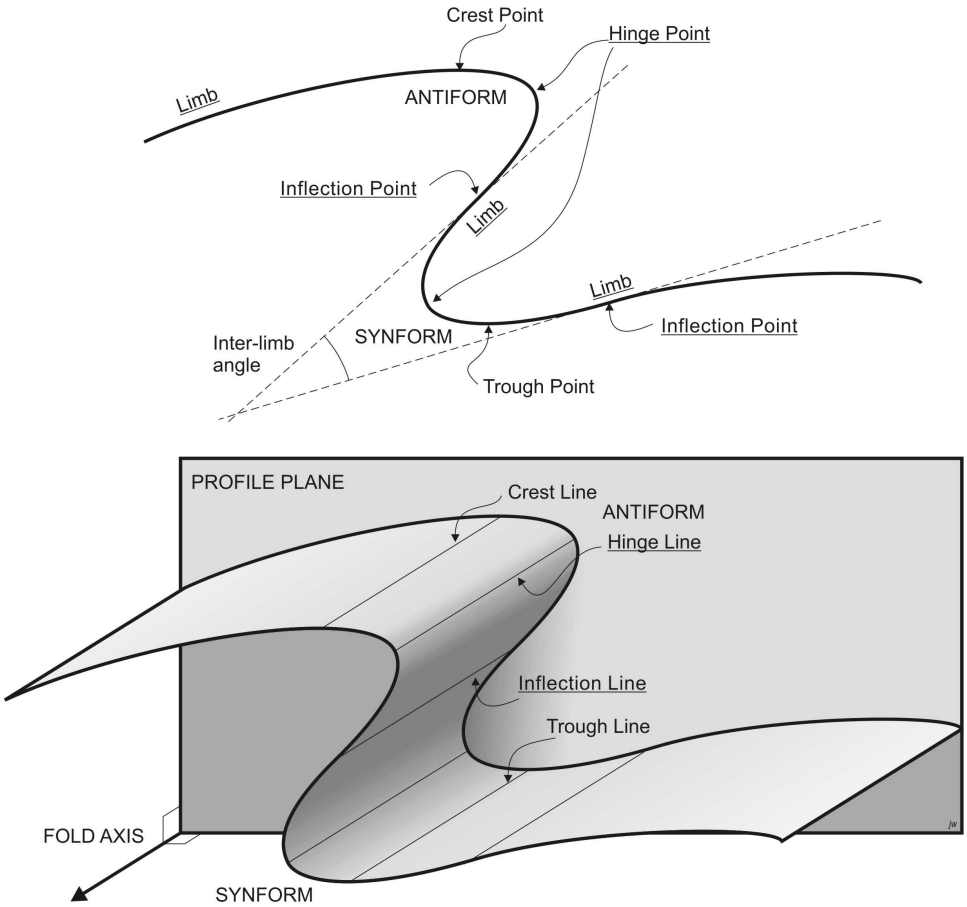

Figure 1. Features of single folded surfaces in 2 and 3 dimensions.

Single folded surfaces in profile

Invariant points

Points of tightest curvature are **hinges**, located in the **hinge region.** Points of minimum curvature are **inflection points** which are located on fold **limbs.** If a tangent is drawn at the inflection point on each limb of a fold, the tangents intersect at the **inter-limb angle.**

Inter-limb angle

Folds can be classified by inter-limb angle as:

Category	*Inter-limb angle*
Gentle	180 – 170°
Open	170 – 90°
Tight	90 – 10°
Isoclinal	10 – 0°
Ptygmatic or **Fan**	< 0°

Note that there are several different schemes for defining these categories. The above scheme is that given in the text by Davis et al. (2011).

Fold shape

Based on their shape, fold hinges can be classified as **angular** or **rounded**. (There are more sophisticated classifications but these will do for our purposes.)

Closing direction: synforms and antiforms

If the limbs dip away from the hinge, then the fold **closes upward;** we say the fold is an **antiform**. If the limbs dip towards the hinge, then the fold **closes downward**, and the fold is a **synform.**

Notice that if a fold closes 'sideways' so that one limb dips toward the hinge and the other dips away, it's not possible to define it as either an antiform or a synform. (We will meet the term 'recumbent' which is helpful in describing such folds, in a later subsection.)

Also in profile, we can identify the highest point on the trace of an antiform, called a **crest point**. The lowest point on the trace of a synform is called a **trough point**. Note that the crest and trough points do not necessarily coincide with the hinge points, except in perfectly angular, or perfectly upright folds.

Younging direction: synclines and anticlines

A folded surface in sedimentary rocks has a stratigraphic top side and a stratigraphic bottom side. These define the **younging direction**. If the younging direction is *towards the inside* of the fold, then the fold is a **syncline.** If the younging direction is *away from the inside* of the fold, then the fold is an **anticline**.

In areas of mild deformation like the Rocky Mountain foothills, where the rocks are regionally the right way up, anticlines are antiforms; the terms can be used more or less interchangeably. Similarly, in such areas synclines are also synforms.

However, in areas like the interior of the Cordillera, or the Alps of Europe, there are regions where the rocks are upside down over large areas. There, it's possible for antiforms to be synclines and synforms to be anticlines. Therefore it is important that *if you don't know the younging direction for sure, use only the terms antiform and synform to describe the fold geometry!*

Possible combinations of closing and younging direction:

	Antiform	*Synform*
Anticline	**Antiformal anticline**	**Synformal anticline**
Syncline	**Antiformal syncline**	**Synformal syncline**

Single folded surfaces in 3-D

In 3-D all the variant and invariant points can be extended into lines.

Hinge line: a line representing the locus of maximum curvature (i.e. joining all the hinge points.) The plane perpendicular to the fold hinge is called the **profile plane.** It's the plane on which we draw a profile view of a fold.

We also recognize **inflection lines**, **crest lines** and **trough lines.**

In very regular folds, all these lines are straight and parallel (they have the same trend and plunge). Indeed all planes measured on such folds are parallel to this unique **generating line**. We describe such folds as **cylindrical,** and the direction of the unique line is the **fold axis.**

Not all folds are cylindrical, however. In **non-cylindrical folds** the hinge lines, inflection lines, trough lines and crest lines may be curved and irregular. The highest point on a crest line is described as a **culmination point**; layers dip away from a culmination point in all directions. A culmination point is often an attractive target for petroleum drilling. The lowest point on a trough line is a **depression point**. Layers dip towards the depression point in all directions. If a culmination point is particularly symmetrical, such that the dip increases at about the same rate in all directions, then the fold is a **structural dome**. The opposite of a dome, a fold with a symmetrical trough point, is a **structural basin.** Structural domes and basins are sometimes described as **periclines.**

Fold attitude

All the lines in a fold have a trend and plunge; in cylindrical folds these are all the same – the fold axis orientation. In non-cylindrical folds, the easiest and most regularly measured feature is the hinge line. We can classify folds by hinge-line plunge as follows:

Plunge	*Classification by hinge-line plunge*
0-10°	**Subhorizontal**
10-30°	**Gently plunging**
30-60°	**Moderately plunging**
60-80°	**Steeply plunging**
80-90°	**Subvertical**

Trains of folds in profile and 3-D

The above terms apply to single folds. Commonly, multiple folds are observed in the same folded surface, in which case certain patterns are common.

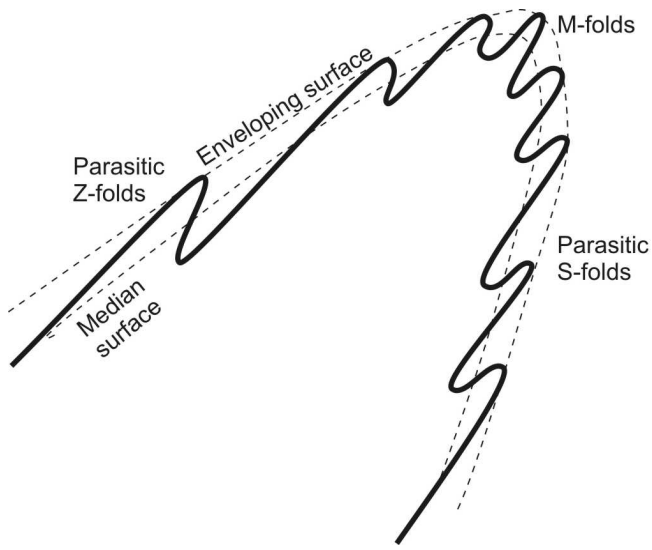

Figure 2. Parasitic folds.

If we draw a surface that is tangent to all the folds, it is called an **enveloping surface**. Similarly, the surface that passes through all the inflection lines is a **median surface**.

Many folded surfaces show alternating long limbs and short limbs, making the folds **asymmetric**. This asymmetry allows folds to be labelled as either S-folds or Z-folds. To determine whether a fold train has S or Z asymmetry look at three limbs with a long-short-long sequence. If the 3 limbs have the asymmetry of the letter Z then this is a **Z-fold**; if the limbs have the asymmetry of the letter S then the fold is an **S-fold**. *Note that this has nothing to do with the fact that the S is rounded and the Z is angular; it is the rotational symmetry that is important.*

A fold that has S-asymmetry when viewed from one end has Z asymmetry from the other. Therefore it is important that we say which way we are looking when we characterize a fold as S or Z. If the direction of viewing is unspecified, then the convention is to look in the *down-plunge* direction.

One common occurrence of S and Z folds is when folds occur at different scales in the same layer. Small folds developed on the limbs of larger folds, with the same orientation, are called **parasitic folds** (Fig. 2). Typically, parasitic folds on one limb have S asymmetry whereas those on the other limb have Z asymmetry. There is often a region on the hinge where parasitic folds have no clear asymmetry; they are described as **M (or W) folds**. Sometimes mapping the asymmetry of outcrop-scale parasitic folds is a good way to locate the hinges of less obvious map-scale major folds.

Features of successive surfaces

It is rare to see just a single folded surface in outcrop. Most layered rocks have multiple layers that are folded together, which enables us to define some additional variant and invariant features.

In profile

A line drawn through all the hinge points of a fold is called the **axial trace** of the fold. (It's also called the **hinge trace**, which is arguably a better term because the trace has little relation to the fold axis, but most structural geologists use axial trace.**)**

The other variant and invariant points also correspond to traces on the profile plane: **inflection trace, crest trace, trough trace**. (Because all these lines are the traces, on the profile plane, of surfaces in 3-D, the word 'surface' is sometimes added: inflection surface trace, crest surface trace, trough surface trace.)

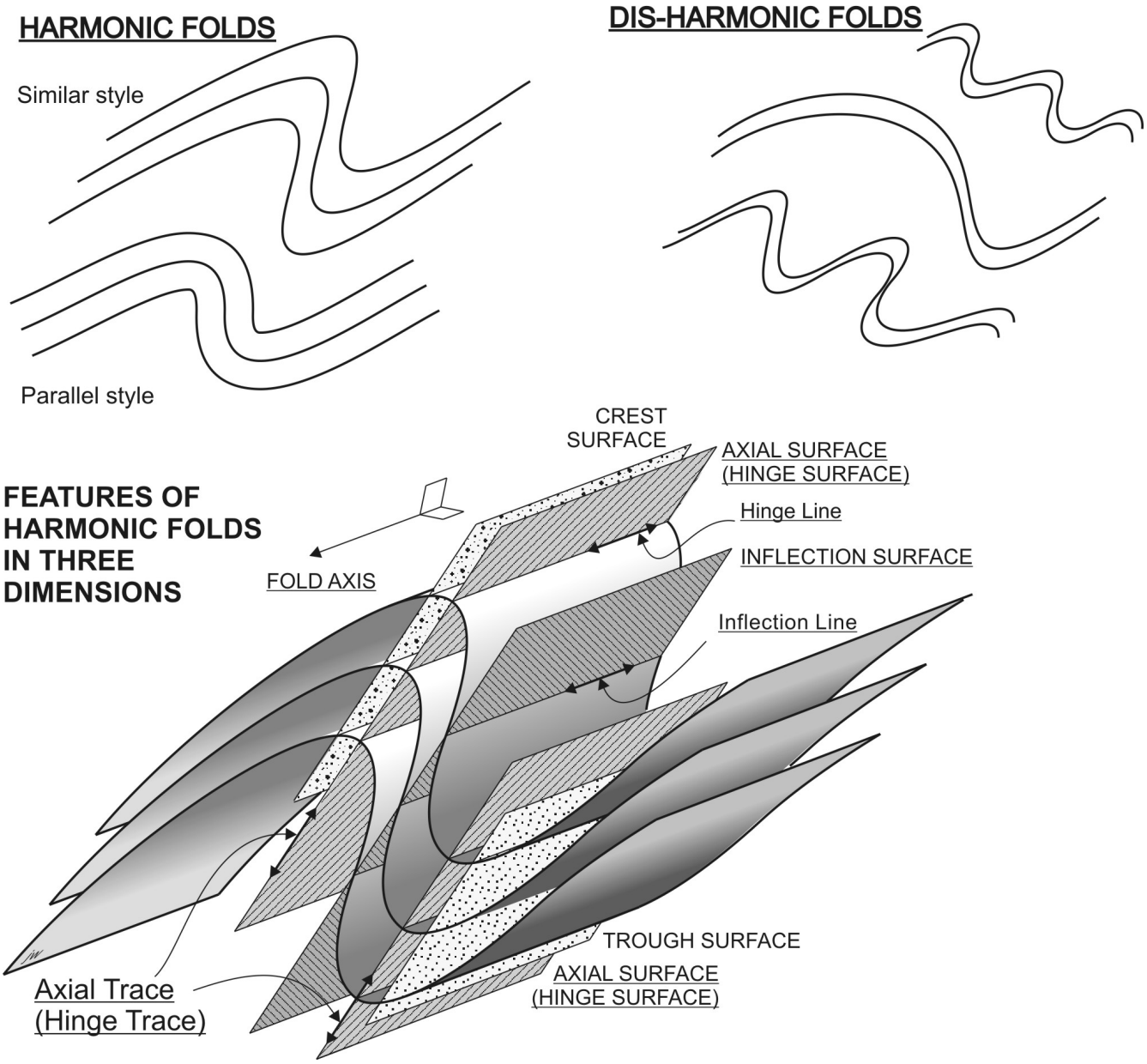

Figure 3. Features of multiple folded surfaces.

In 3-D

By now you can anticipate that in 3-D each of the lines that we identified on a single surface can be extrapolated into a surface in 3D.

The most important surface is the **axial surface** (or **hinge surface**). This surface is of great kinematic significance because *the pole to the axial surface is often the direction of maximum shortening*.

The other surfaces: **inflection surface, crest surface, and trough surface** are all parallel to the axial surface in a cylindrical fold.

The **facing direction** is the *direction of younging in the fold axial surface*. It is perpendicular to fold hinges but lies in the axial surface. Notice that folds may have overturned limbs but still face upward.

The relationship of facing direction to anticlines, synclines, antiforms, and synforms:

	ANTIFORM	SYNFORM
ANTICLINE	**Antiformal anticline**	**Synformal anticline**
	(Upward facing)	*(Downward facing)*
SYNCLINE	**Antiformal syncline**	**Synformal syncline**
	(Downward facing)	*(Upward facing)*

Notice that in upward facing folds the '-form' and the '-cline' are the same. In downward facing folds the '-form' and '-cline' are different.

Fold attitude

Because of its kinematic significance, the **strike and dip of the axial surface** are important features to measure in an outcrop of a fold. Folds can be classified by axial surface orientation:

Dip	*Classification by axial-surface dip*
0-10°	**Recumbent**
10-30°	**Gently inclined**
30-60°	**Moderately inclined**
60-80°	**Steeply inclined**
80-90°	**Upright**

Because of the way the axial surface is defined, *the hinge of a fold must be a line that lies in the axial surface*. This means that the plunge of the hinge cannot be steeper than the dip of the axial surface. It also means that the hinge line has a rake or pitch in the axial surface. There is a special term for folds in which the rake of the hinge in the axial surface is close to 90°: these are **reclined folds.**

Harmonic and disharmonic folds

All the above features are characteristic of folds where each layer is folded in step with the adjacent layers. These are called **harmonic** folds. Sometimes we find layered rocks in which the folds are not so aligned. These are **disharmonic** folds. It's not usually possible to define axial, inflection, trough, or crest surfaces in disharmonic folds, which therefore provide less information about regional deformation than harmonic folds.

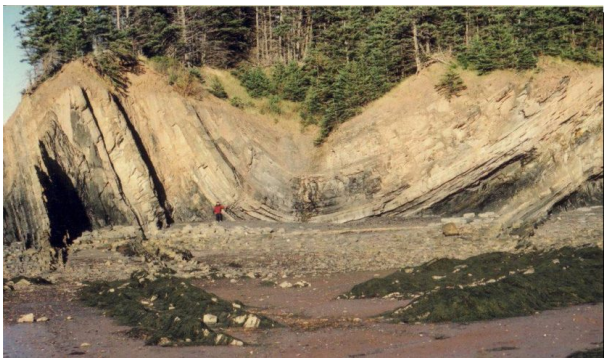

Figure 4. This is a rounded, upright, subhorizontal, open, upward facing, synformal syncline. Bramber, Nova Scotia.

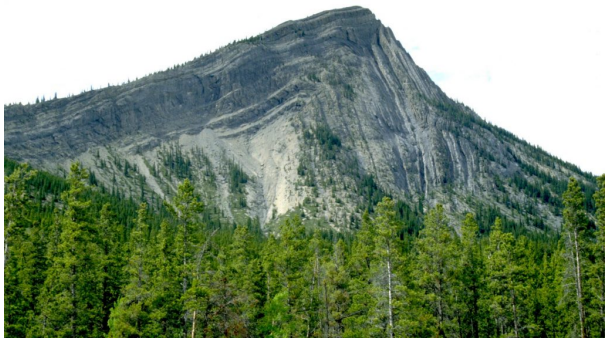

Figure 5. Moderately inclined, tight, antiformal anticline. David Thompson Highway, Alberta.

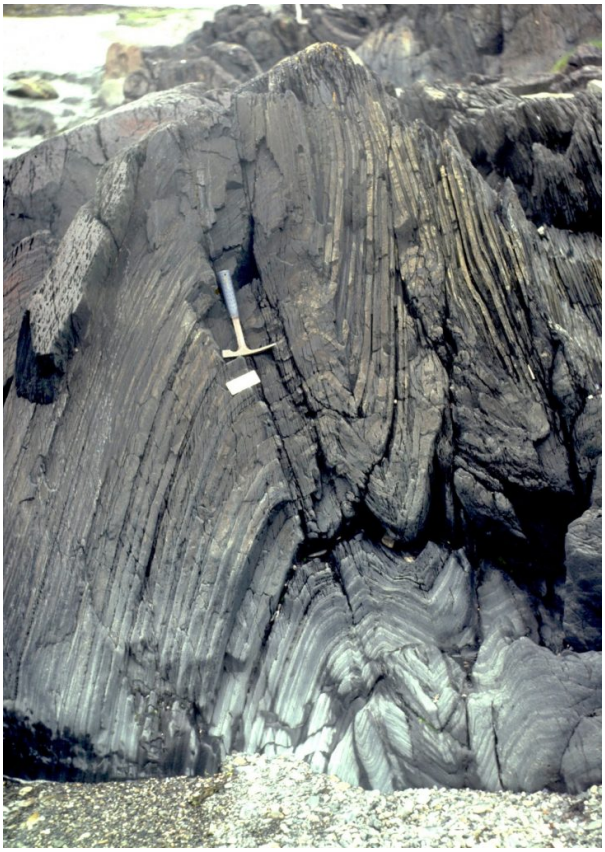

Figure 6. Steeply inclined folds with axial planar cleavage. Carmanville, Newfoundland.

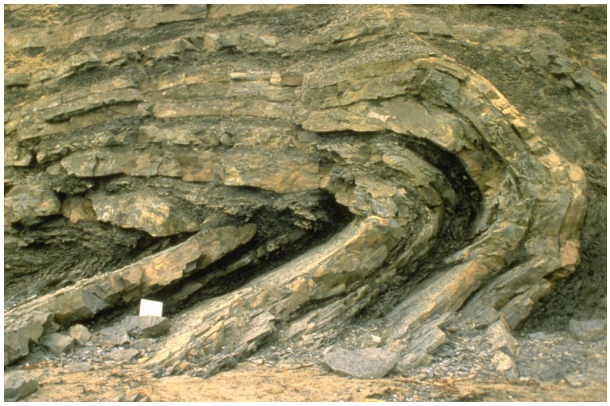

Figure 7. Recumbent fold. Picadilly, Newfoundland.

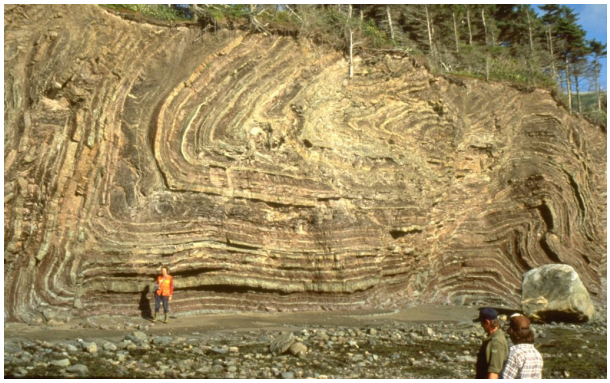

Figure 8. Variably inclined synform. Port au Port Peninsula, Newfoundland.

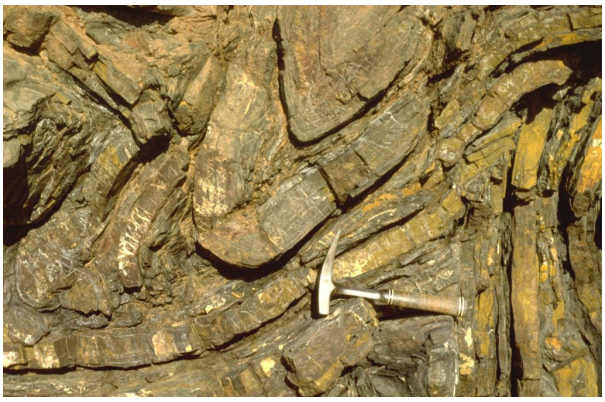

Figure 9. Buckle folds in sandstone. Rainy Cove, Nova Scotia.

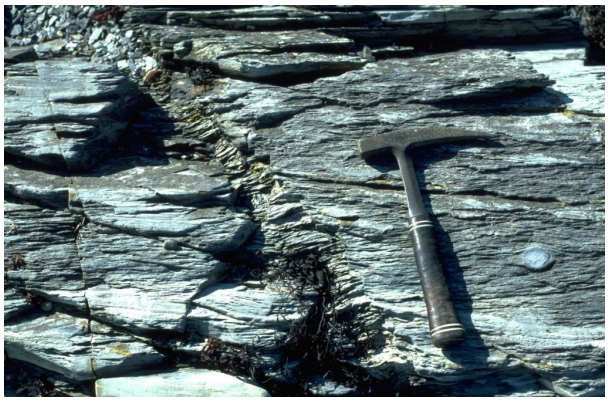

Figure 10. Kink band in slate. Tancook Island, Nova Scotia.

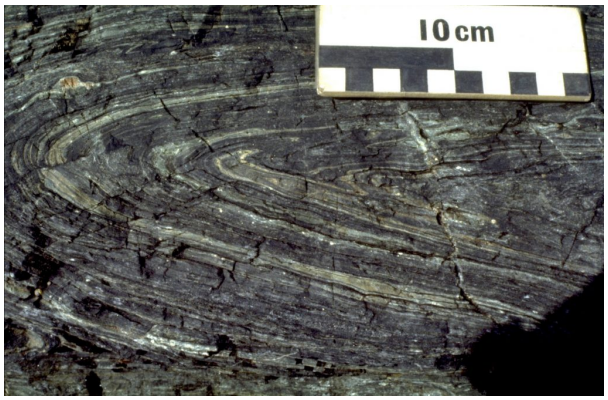

Figure 11. Refolded isoclinal folds, Pond Point, Bay of Islands, Newfoundland.

Some common fold styles

Some types of fold style occur in many circumstances, and can give clues as on the dynamics of folding.. Where layers of strong rock are interlayered with very weak rock, the strong layers may have nearly constant thickness around fold hinges, so that the inner and outer arcs are parallel. Such folds are called **parallel** or **concentric** folds. Distinctive styles of parallel folds occur when the strong layers are close together and can slide over each other easily. Under these conditions, very angular folds may develop. When these have inter-limb angles around 60° they are called **chevron** folds. Inter-limb angles around 120° define **kink** folds. Conversely, when all the layers are weak, for example in rocks near their melting point, folds may develop in which each folded surface is geometrically *similar* to the next; these are **similar** folds.

Figure 12. Styles of fold. (a) Parallel folds produced by buckling. (b) Similar folds. (c) Chevron folds. (d) Kink folds.

Folds in map view

Folded rocks are more complicated in map view than simple planar strata, because map patterns result from a combination of hills and valleys in the landscape, and antiforms and synforms in the strata.

The shape of folded strata can often be figured out with structure contours, but unlike those for simple planar strata, structure contours for folded strata are not straight. They show angles or curves. Some examples are shown in the following diagrams.

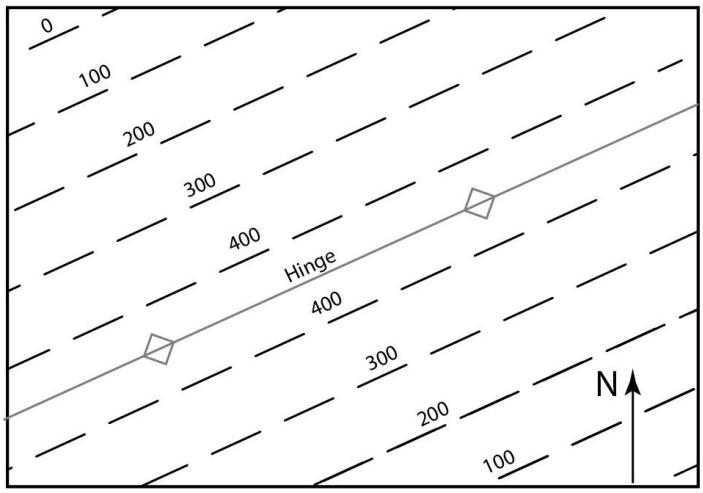

Figure 13. Structure contour pattern for a horizontal antiform.

If the fold hinges are perfectly horizontal, the structure contours will remain straight and parallel, but the numbers will show changes of dip:

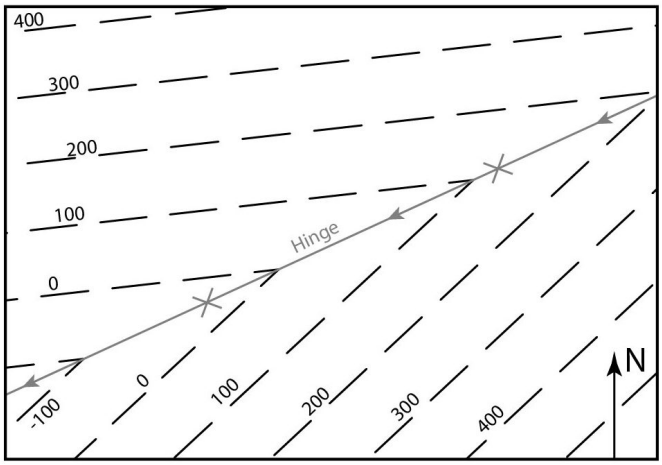

Figure 14. Structure contour pattern for a plunging angular synform.

However, if the fold plunges, the contours themselves will V-shaped, in the case of an angular fold:

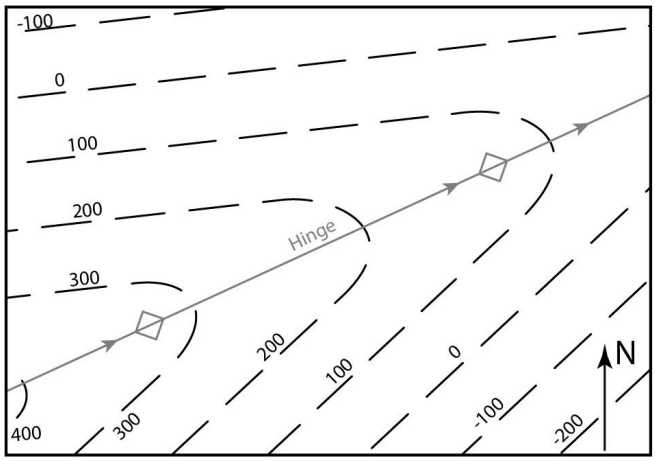

Figure 15. Structure contour pattern for a plunging rounded antiform.

If the fold is rounded, the structure contours will be curved, showing U-shapes:

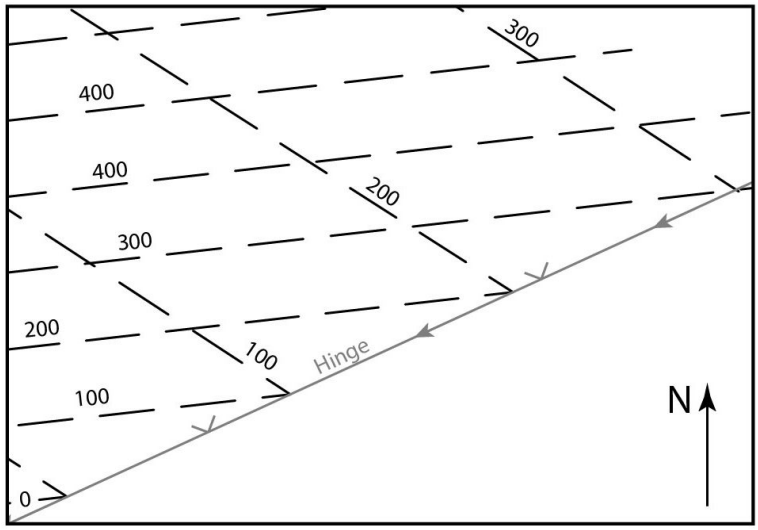

Figure 16. Structure contour pattern for an overturned plunging angular synform.

If the fold is overturned, the contours will again be V or U-shaped but contours for both limbs will occur on the same side of the fold hinge:

Fold overprinting

Areas affected by multiple episodes of folding may display **refolded folds** in a bewildering variety of orientations, producing a variety of **fold interference patterns**.

Classification of fold interference patterns

To make sense of these we use a classification (devised, like many other fundamental classifications of folds, by J. Ramsay, 1967). This classification relates to two generations of folds only – if we have 3 or more generations things get more complicated.

In each case we characterize a first generation of folds by

- an axial surface
- a fold hinge that lies in that axial surface

We examine the effect of the second generation of folds on those two structures.

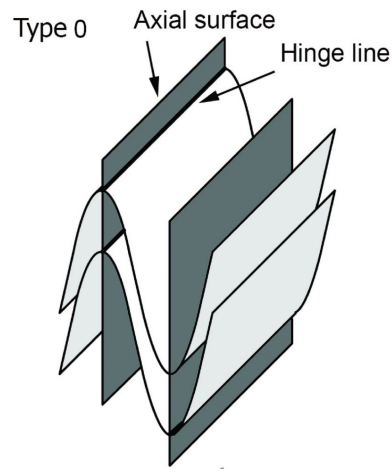

Figure 17. Type 0 fold interference pattern.

If later folding does not bend either the axial surfaces or the hinges of early folds, then the early folds are effectively just tightened during the second phase of deformation. The fold pattern is described as 'type 0', and generally it will not be apparent from geometry that there have been two phases of deformation.

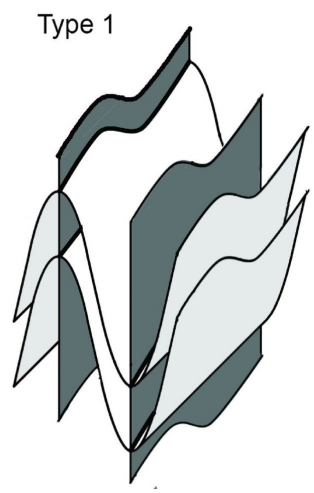

Figure 18. Type 1 fold interference pattern.

If later shortening is roughly parallel to the hinges of the early folds, and the extension direction also lies in the early fold axial surfaces, then later folding bends the hinges of the early folds but does not significantly bend the axial surfaces. This typically produces culminations and depressions on the early fold hinges, and leads to oval outcrop patterns of layer traces on outcrop surfaces. This is called a type 1 fold interference pattern, characterized by domes and basins.

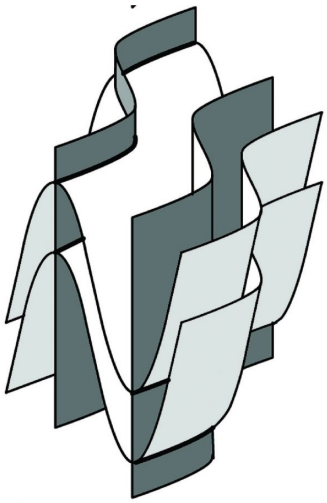

If on the other hand, the extension direction in the second deformation is at a high angle to the early axial surfaces, then those axial surfaces may be folded too. Under these circumstances outcrop patterns are characterized by complex shapes that resemble mushrooms and bananas. This is called a type 2 interference pattern.

Type 2

Figure 19. Type 2 fold interference pattern.

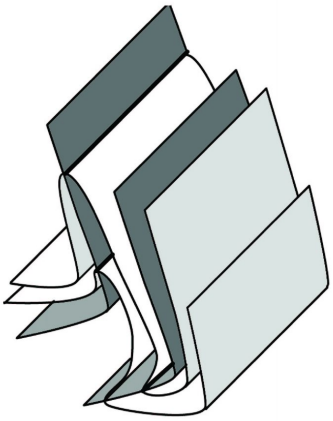

There is a third case, which occurs when the shortening direction is at a high angle to the early fold hinges and the extension direction is at a high angle to the early axial surfaces. Under these conditions the early hinges may remain more or less straight but the early axial surfaces are folded. The trace of layering typically follows a multiple zigzag shape described as a type 3 interference pattern.

Type 3

Figure 20. Type 3 fold interference pattern.

How to analyse an overprinted fold pattern

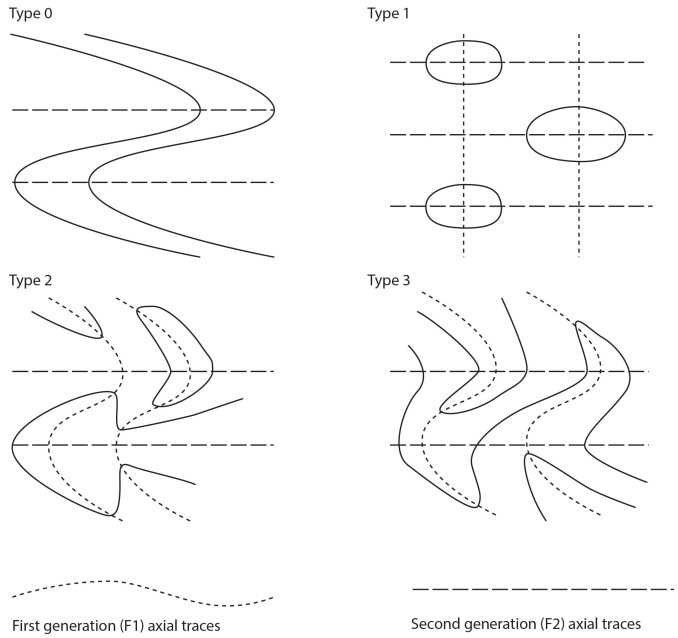

Figure 21. Interpretation of fold interference patterns.

When trying to understand an overprinted fold pattern, the most important first step is to draw axial traces. In general, the latest set of axial traces is likely to be approximately straight. Earlier axial traces may or may not be folded. (In general, type 1 interference patterns, where early axial surfaces are not folded, are the most difficult to analyze; it may not be possible to determine the order of folding.)

Facing directions may also be useful in the analysis of overprinted folds. For example, downward-facing folds (synformal anticlines and antiformal synclines) always indicate that there are at least two generations of folds.

References

Davis, G.H., Reynolds, S,J. and Kluth, C.F. (2011) Structural Geology of Rocks and Regions, 3rd Edition, Wiley, New York.
Ramsay, J.G. (1967) Folding and Fracturing of Rocks: San Francisco, McGraw Hill, 568 p.

Van der Pluijm, B.A. & Marshak, S. (2004) Earth Structure, Norton, New York.

• Lab 4. Introduction to Folds

Map techniques for folds

Both contouring and stereographic projection are powerful techniques for the analysis of folds. When contouring folded surfaces, you may have to try out more than one possible solution. Map patterns in folded rocks may show V-shapes that represent true fold hinges, and other V-shapes that represent the effect of valleys and ridges intersecting with planar surfaces. Try to identify any V-shapes that cannot be attributed to topography; these are likely to be outcrops of fold **hinges**. Fold hinge outcrops lie on fold **axial traces**. These are lines on the map that divide the map into different fold **limbs**. Try to work on one limb at a time when contouring. Remember, there may be more than one possible solution, but the simplest solution, geologically, is usually the best.

If a fold is cylindrical, then all the planes in the folded surface contain the same line. In principle, if we find the intersection of any two planes, we can define the fold axis. The plane perpendicular to the fold axis is the profile plane. We can also use the stereographic projection to find the inter-limb angle, if we have measurements of the orientation of the folded surface on the limbs at the inflection points.

Assignment

Do the questions in any order, so as to use the various materials when they are available. (Samples for question 1 may not be available outside the lab hours.)

1.* Look at the samples of folded rocks displayed in the lab. Choose one sample in each group, and make a labelled diagram of the fold in profile view. Make your diagram large (fill a whole page). Your diagram should be a scientific illustration, not a work of art! Use simple clear lines to show boundaries of layers within the sample. If there are too many layers to show precisely, use a dashed ornament to show the form for the layer traces. Label as many invariant features as you can.

2.* Why would you not label variant features of these folds?

3. Construct a topographic profile and cross-section through Map 1. Proceed as follows. Mark with colours the various surfaces that separate the units. Look for places where V-shapes in the traces cannot be explained by valleys and ridges in the topography, and lightly circle possible locations for fold hinge points. Draw structure contours for each surface, on each fold limb, using lead pencil. Use coloured numbers on the contours, to show which contour corresponds to which surface. Use these to construct the geology on the cross-section.

4. Describe the folds as completely as you can using the terms in the previous sections of this manual. (Note that the units are shown in their correct stratigraphic order in the legend.)

Lab 4 Map 1 Folded rocks

5. Examine the map of the Great Cavern Petroleum prospect.

    a) Draw structure contours on the fault surface.

b) Contour the top surface of the Great Cavern Limestone. In the southeast of the map, use the intersections of the outcrop trace with the contours. Elsewhere, use the elevations marked against each of the 26 dry oil wells. Make your contours as smooth as possible, consistent with the data provided. (Make the contours as smooth as possible in 3 dimensions too: this means that the spacing of contours should be as even as possible on each fold limb.) Mark the position of any fold hinges, and draw hinge lines. Remember that top limestone structure contours will be cut off by fault structure contours of the same elevation.

c) *Calculate the plunge and trend of the easternmost fold in the area. Keep a note of your answer as you will need it in lab 5.

d) *Construct cross-section A-B

e) Construct cross-section C-D

f) On the map, and on cross-section C-D, show the potential maximum size of an oil reservoir that might have been missed by the existing wells. (Note that in porous units like the Great Cavern Limestone, oil usually rises to the highest point in the reservoir rock; the base of an oil reservoir is typically a horizontal oil-water contact.) Draw the maximum extent of the potential reservoir on the map and the cross section. Suggest a spot for well 27 on the map and cross section which would maximize the chance for an oil discovery.

g) *Make an estimate of the maximum potential volume of the reservoir, if the Great Cavern Limestone has 10% porosity. To do this, estimate the maximum possible area of the reservoir in square metres. Also calculate its maximum vertical thickness. Then, by approximating the shape of the reservoir as a cone, use the equation for the volume of a cone (one third base area times height) to figure out the approximate volume of the reservoir, and from this, a rough estimate of the maximum volume of petroleum it might contain.

(For a more realistic estimate of the potential resource it would be necessary to take into account the potential presence of other fluids in the reservoir, the effects of pressure, and the proportion of the fluids that could be economically extracted.)

h) *Research: find out the conversion factor between cubic metres and barrels, and express your answer in barrels!

Lab 4 Map 2 Great Cavern Map

• Lab 5. More about Folds

Multiple planes on the stereographic projection

The techniques you used in the last lab work well for folds that are perfectly cylindrical, and where the orientations of the folded surfaces are known with great precision. However, in many cases, folded surfaces are not perfectly cylindrical, and small variations in dip, and measurement errors, mean that the geometry is not perfect. Under these circumstances, to determine the orientation of a mean fold axis, it is desirable to measure a large number of orientations, and to use a statistical approach.

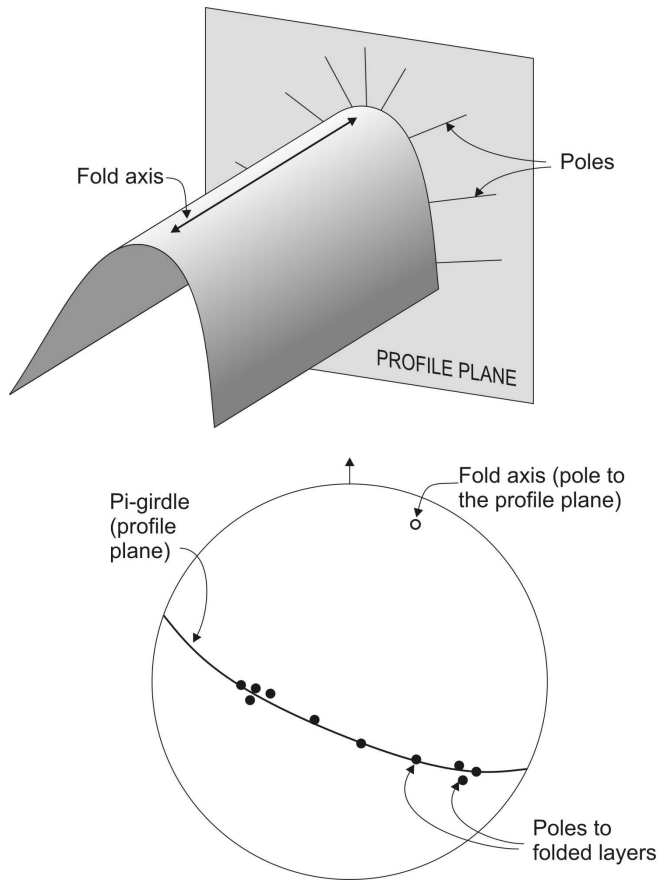

Figure 1. Principle of the pi-diagram, to find the fold axis of a cylindrical fold from measurements of folded surfaces.

Unfortunately, plotting large numbers of great circles rapidly produces a very cluttered projection. For this reason, it is much better to plot **poles** to the folded surfaces rather than great circles. In the ideal case the poles should all lie in the profile plane, and therefore they will plot as points on a single great circle. In real life, things are not so simple; the poles appear scattered in a band, or girdle, on either side of the profile plane, which has to be estimated as a 'best-fit' great circle through the densest band of points.

There is an additional problem, however. If you look at the Wulff net, you will see that the 2° and 10° squares project much larger near the primitive than they do at the centre of the net. This means that plots made with the Wulff net should never be used for statistical inferences based on density of points, bcause it artifically increases the density in the centre and decreases it on the primitive.

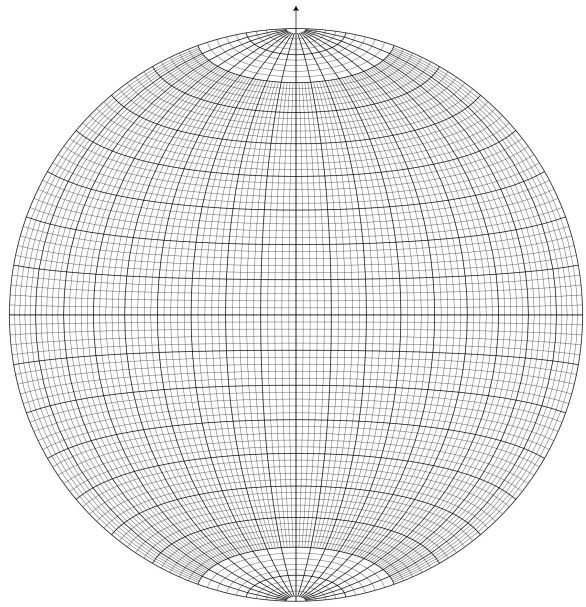

For this reason, a modified stereographic projection, called the **equal area projection** is used, based on the **Schmidt net**. All the operations you have met so far are the same on the two nets; the only difference is that the equal area projection does not preserve circular arcs – the great and small circles are complex curves and cannot be drawn with a compass. For this course ***make sure your net is printed so that its diameter is exactly 15 cm.***

Schmidt net, for plotting equal area projections

Pi diagram

The resulting plot of poles to planes on a equal area projection is called the pi-diagram, which is the most common method used to find the mean fold axis in an area of folded rocks where, as often happens, individual fold hinges are not exposed. The principle of the pi-diagram is illustrated in Figure 1. In a cylindrical fold, the poles to the folded layers are lines perpendicular to the fold axis. They therefore lie in the **profile plane**, the plane that is perpendicular to the fold axis. If the folds are not perfectly cylindrical, or if there are small errors in the measurements, the lines will not lie precisely in the profile plane, but will be close to it.

Contours on the axial surface

Maps of areas with folded rocks can be challenging because of the number of surfaces involved, and because of rapid changes of strike and dip. Often, even though layers may show complex folding, axial surfaces may be approximately planar. Under these circumstances it makes sense to separate the limbs of the fold by drawing axial traces, and even to draw contours on the fold axial surfaces. When doing this, it's important to remember that a single fold will have multiple hinges (one for each folded surface), but that these hinges lie in a single fold axial surface.

Assignment

1.* The area you contoured last week (Great Cavern petroleum prospect) shows strike and dip symbols representing measurements of bedding orientation.

    Plot poles to bedding for all the strike and dip measurements on an equal area projection, to make a pi-diagram. Find and draw the best-fit great circle through the poles; this represents the profile plane. Mark the best estimate of the fold axis (pole to the profile plane) and determine its trend and plunge. Is it similar to the value you obtained by contouring last week, and to the values obtained by your other team members?

Lab 4 Map 2 Great Cavern Map

2.*

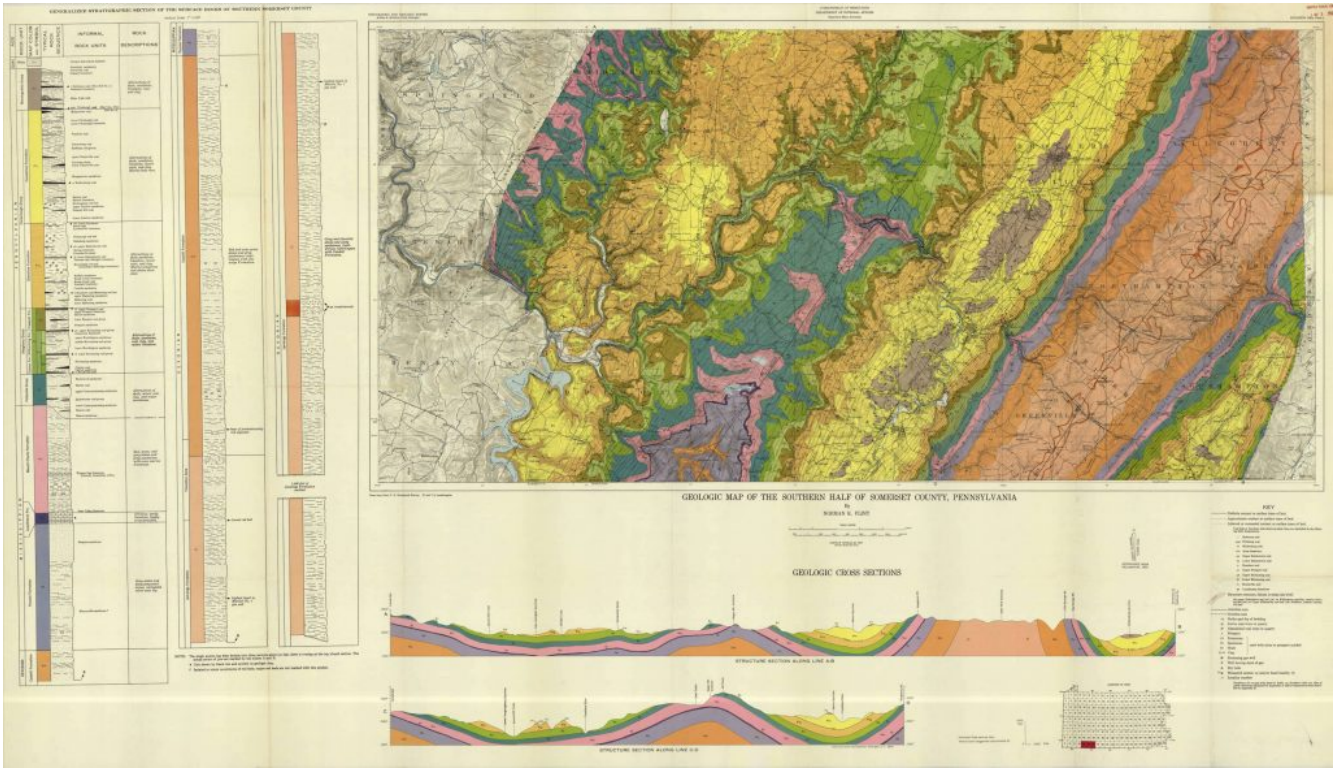

Look at the map of Somerset County in the Appalachians of Pennsylvania. The area has a long history of coal mining, and a number of coal seams are identified on the stratigraphic column that doubles as a legend.

a) The map has structure contours, shown in red, drawn on one surface. Which one surface? (Note: each formation on the map has a top and a bottom surface, so just a formation name is not a complete answer; your answer should be in the form 'the boundary between Formation x and Formation y'.)

b) Use the spacing of the structure contours to determine the strike and dip, at its steepest point, on each limb of the most conspicuous fold. Note that the contours are in feet, and the scale of the map is 1:62500 (about 1 inch to 1 mile). Make sure that in your dip calculation you use the same units vertically and horizontally. Use the points where the contours cross the fold hinge to determine the average trend and plunge of the fold hinge.

c) Plot both limbs of the fold from part 'b' on a stereographic projection. Using the intersection and the angle between the planes, estimate the plunge and trend of the fold axis, and the interlimb angle of the fold.

d) Based on these observations, describe the orientation (plunge, tightness, overall orientation) of the fold in words (e.g. 'tight, steeply plunging synformal anticline')

e) If the fold is cylindrical, the fold axis orientation determined stereographically should coincide with the hinge orientation determined by contours. How close are they (in degrees)?

To find out more, take a look at: Flint 1965 Geology and mineral resources of southern Somerset County, Pennsylvania

3. Map 1 contains an angular fold in a more general orientation than the perfectly horizontal folds you dealt with last week. In addition there are some unfolded rocks and an intrusion. An unconformity separates the more highly deformed folded rocks from the gently dipping younger rocks. To help you solve the map, note that in the west of the map, the bedding traces are somewhat parallel to the topographic contours. These regions correspond to a gentle fold limb. Elsewhere, the geological boundaries cut across the contours at a steeper angle; this is a steep fold limb. Fold hinges can also be identified on the map from sharp swings in the trace of bedding that are not obviously related to valleys and ridges. Before you begin, try to use these hinges to sketch where there might be fold axial traces; these

should separate regions of steeper and more gently dipping beds. Do this very lightly – it is likely you will change your mind as you proceed.

a) Identify the various surfaces on the map. First, mark the unconformity surface in green or yellow. Then mark the boundary between marble and amphibolite in blue or violet. Mark the boundary between amphibolite and schist in red or orange. (Note: the colour scheme is provided for convenience. If you choose different colours, you must use them consistently throughout this exercise.)

b) Draw structure contours on the green surface.

c) Draw structure contours on the red surface. You will find that there are two parts to this surface: a steep limb and a gentle limb. These have separate sets of contours. The two sets of red contours intersect in a fold hinge. Mark this on the map and trace over it with red.

d) Repeat for the blue surface and mark the blue hinge.

e) The red hinge and the blue hinge are both lines that lie in the axial surface of the fold. Join points of equivalent elevation on the red hinge and blue hinge with lines: these are structure contours on the axial surface. Number them in purple or violet.

f) Use the axial trace contours to predict the outcrop trace of the axial surface, and draw this trace on the map. The axial trace should separate the steep limb from the gentle limb of the fold.

g) Make a cross section along the line XY.

h) Plot both fold limbs, the axial surface, and the unconformity as great circles on an equal area projection. Mark the point corresponding to the orientation of the fold axis.

i) Describe the orientation of the fold in words as completely as you can

j) List the events in the geological history of the area for which you have evidence, starting with the oldest. In the case of the three folded units, where there is no direct evidence of age, you should assume that the fold is upward facing (i.e. synforms are also synclines; antiforms are also anticlines).

Lab 5 Map 1 Folded area

Schmidt Net 15 cm

F. Boudinage

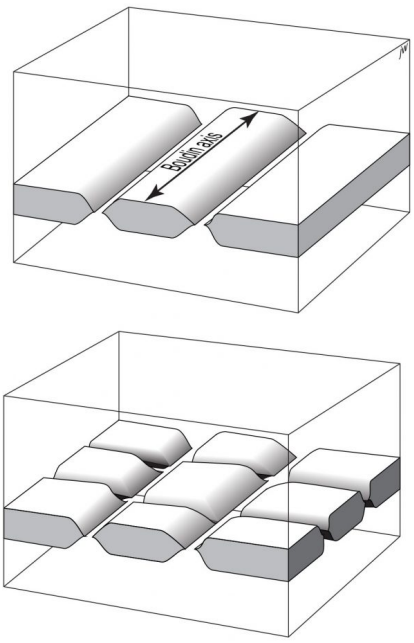

Figure 1. Boudinage. Top: boudins; bottom: chocolate tablet structure.

Buckle folds are formed when strong (or '**competent**') layers of rock are shortened. What happens when strong layers are extended? Typically the layers start to thin at points of weakness (a process known in engineering as **necking)** producing a structure called **pinch-and-swell.** As pinch and swell develops, the thin regions can separate, leaving a structure that looks like a string of sausages in cross-section. The remnants of the original layer are called **boudins** (a French word for a type of sausage), and the process is known as **boudinage.**

Although boudins are in many ways the extensional counterpart of folds, the terminology of boudinage is much less well developed that of folds. In part, this is because layers undergoing boudinage do not affect adjacent layers in the same way, so that boudins are less likely to be harmonic than folds. Thus, although boudins do have **axes**, it is rarely possible to define an equivalent of an axial surface for boudins.

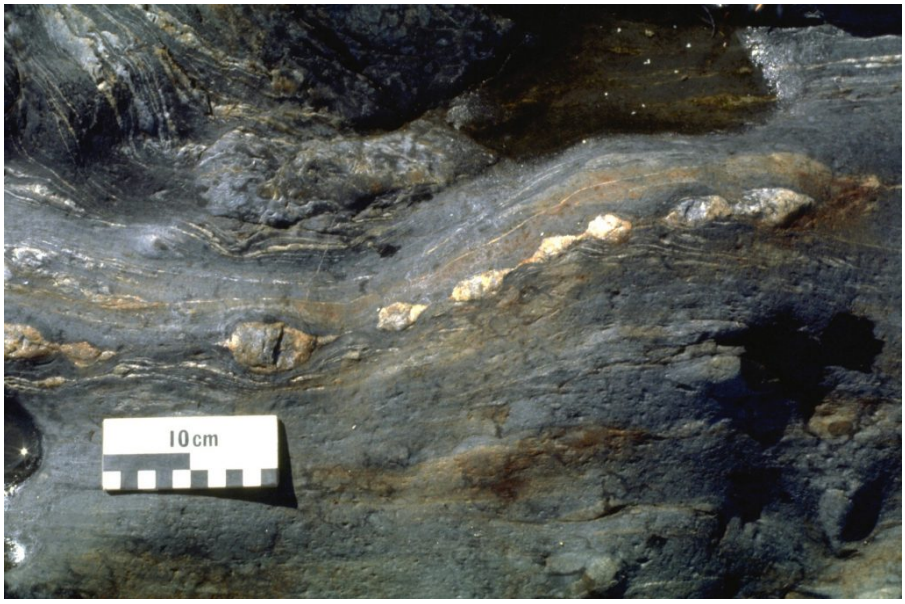

Figure 2. Boudins formed from quartz vein. Carmanville, Newfoundland.

Sometimes layers undergo extension in all directions simultaneously, producing a more three-dimensional boudinage structure described as **chocolate tablet structure.** It is also possible to find examples of layers that have undergone both folding and boudinage during progressive deformation.

G. Kinematic Analysis and Strain

Everything we have done so far in this course has been about describing the 'here and now' of structural geology: where are structures and how are they oriented in the Earth's crust at the present day.

To understand the origin of structures we need to know how things changed during the formation of those structures – how things moved. When we study how things moved over geologic time, we are studying **kinematics**.

The basic movements

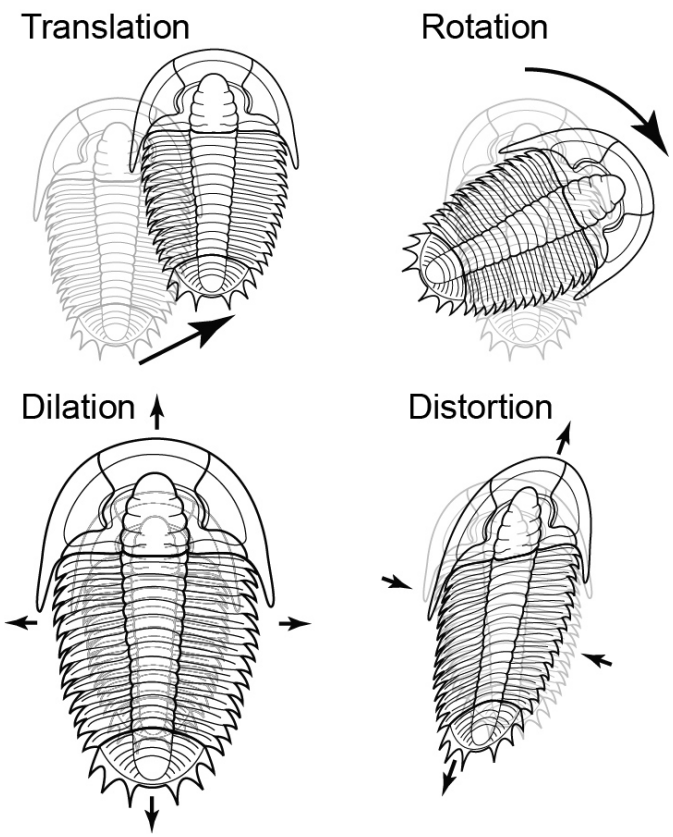

Figure 1. Four parts of deformation.

Deformation can involve 4 types of movement:

- Translation, or change in position
- Rotation or change in orientation
- Dilation or change in area or volume
- Distortion or change in shape.

The first two are **rigid body deformations.** The last two together constitute non-rigid deformation or **strain.**

Translation

Translation is measured as a ***displacement***. Any displacement has a ***distance*** and a ***direction.*** When we look at faults we will measure the displacement of one wall of a fault relative to another. Displacement is a **vector** quantity.

Rotation

Rotation, or change in orientation, is typically measured in degrees, about a particular axis of rotation. (A rotation is therefore also a **vector** quantity, because it has a magnitude and a direction.)

A common kinematic problem involving rotation is to remove the effects of folding from some structure. For example, a sedimentologist may measure the orientation of a paleocurrent structure in folded strata, and wants to know the original direction of current flow.

This type of problem is most easily solved on the stereographic projection. As beds are 'unfolded', the paleocurrent directions they contain rotate along small circles on the stereonet. The small circles are centred on the fold axis.

Dilation

Volume change is very difficult to measure in real rocks. However, under some circumstances it can be quantified. Most sedimentary rocks undergo some **compaction** as they are buried, because pore water is expelled. Compaction results in a negative dilation. Another common phenomenon involving negative dilation is **pressure solution** in which some minerals in a rock are dissolved in response to stress.

Dilation is a **scalar** quantity – it just has a magnitude.

Distortion

Distortion is by far the most complicated type of deformation to measure. When rocks are distorted they typically get longer in some directions and shorter in others. Also, angles change in distortion. Because of this, strain cannot be represented by a scalar or a vector. It is a more complicated quantity that is called a **tensor.**

Strain

In popular speech the word "strain" conjours up an impression of applying force; "straining" at something implies a dynamic process. The word "strain" has a different meaning in science and engineering – it describes something purely kinematic – a change in shape or volume, however caused. There are examples of strain in which no force is involved: A reflection in a distorting mirror, and the distorted image of a basketball on a widescreen TV are both images that have undergone strain, but they are made of light rays; no force is causing the distortion.

(The corresponding dynamic term is "stress", which we will study in a later section. Take care never to confuse stress with strain!)

All the structures we see in the Earth's crust are manifestations of strain. Strain is such a fundamental concept in structural geology that in more advanced courses, the mathematics of strain is often treated first. In this course we take a more practical approach and focus on describing structures first. However, by now, it should be clear that changes in the shape of rocks can be recognized in all the structures you have studied so far.

Heterogeneous strain and homogeneous strain

Strain can vary from place to place in rocks. We distinguish a special case:

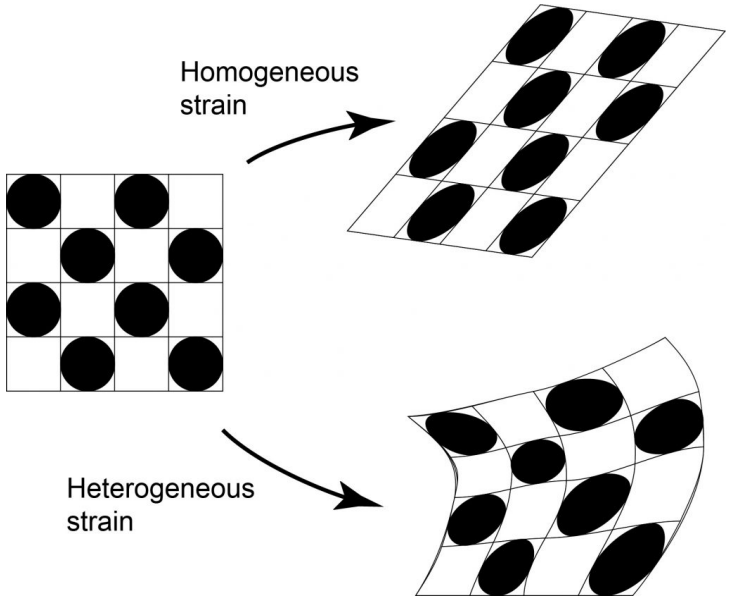

Figure 2. Homogeneous and heterogeneous strain.

Homogenous strain: strain that is the same everywhere within a body of rock. In homogeneous strain, straight lines remain straight, parallel lines remain parallel, circles are deformed into *ellipses*.

Strain that is not homogeneous is **heterogenous.** In heterogenous strain, straight lines can be bent, and lines that were initially parallel are rotated by different amounts, becoming non-parallel.

Heterogeneous strain is difficult to deal with mathematically. However, if we look at a very small region of a heterogeneously strained rock, it can often be treated in the same way as a homogeneous strain. The **strain at a point** in a heterogeneously strained rock follows the same mathematical rules as homogenous strain.

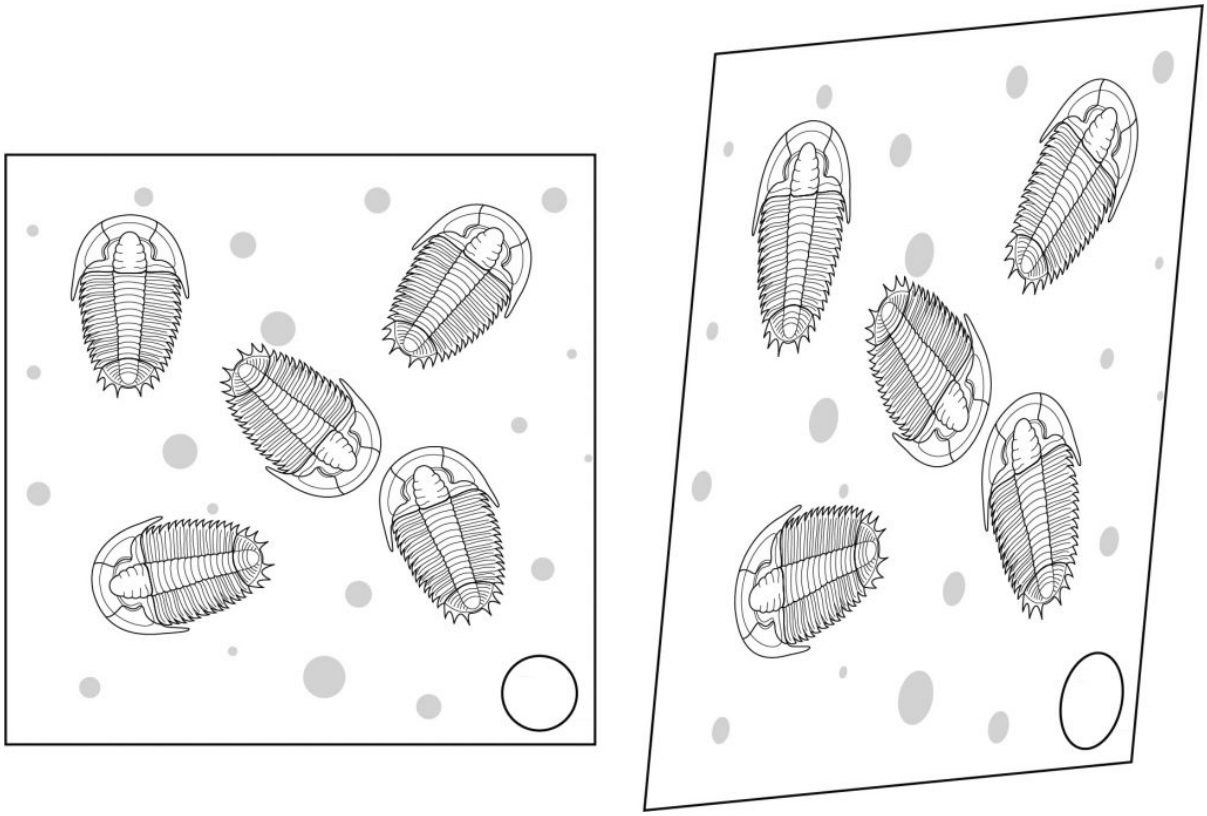

Figure 3. Strain affecting variably oriented trilobites. Note that each fossil is affected differently, depending on its initial orientation but the strain is nonetheless homogeneous. Trilobite image after Gon, S.; www.trilobites.info; Downloaded 2012 Dec 17.

Strain along lines

Even in a homogeneous strain, differently oriented lines experience different amounts of strain. In the diagram, each trilobite is affected differently by deformation, even though the overall strain is homogeneous.

Changes in length (longitudinal strain)

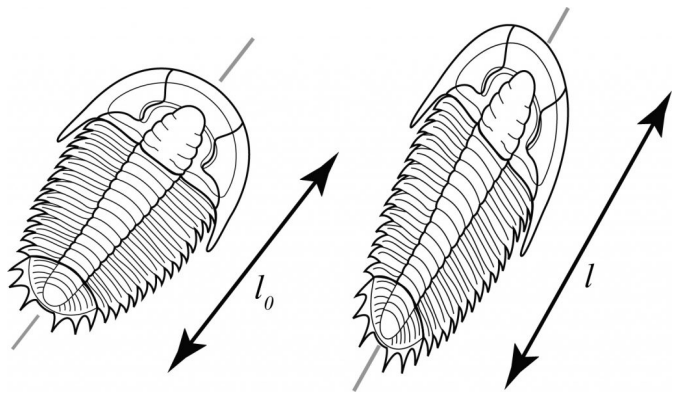

Figure 4. Longitudinal strain as it affects the mid-line of one trilobite in Figure 3.

There are two ways to measure change in length. If original length is l_0 and new length is l,

Extension (sometimes elongation) $e = (l-l_0)/l_0$

Extension is the ***fractional change in length.***

Stretch $s = l/l_0 = 1+e$

The important thing to remember is that in strained rocks the elongation varies with direction: typically some lines will have got longer and others will have got shorter.

Changes in angles (shear strain)

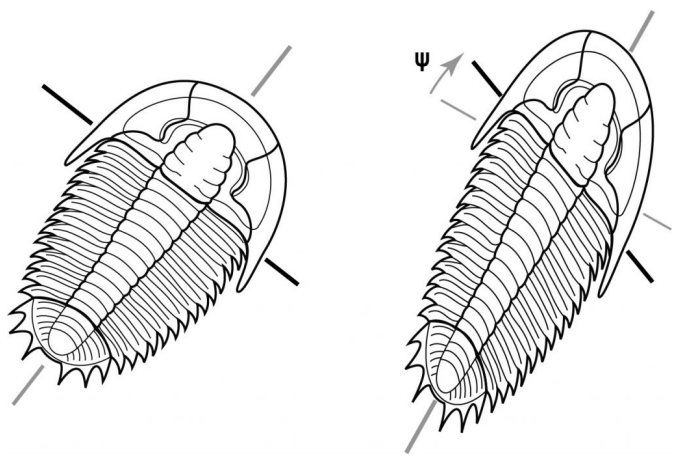

Figure 5. Shear strain as it affects the mid-line of one trilobite in Fig. 3.

To measure change in angles we look at two lines that were originally perpendicular.

If the change in angle is ψ (psi) then

Shear strain (gamma) $\gamma = \tan \psi$

There are other methods used to measure shear strain in advanced studies, so the above definition is sometimes qualified as **engineering shear strain** because it is the measure allegedly most used by engineers.

Shear strain also varies with direction – some lines undergo positive shear strain and some undergo negative shear strain.

In the diagram, the *long axis* of the trilobite has undergone *positive shear strain* because the line originally perpendicular to it has rotated *relatively clockwise*.

Strain ellipse

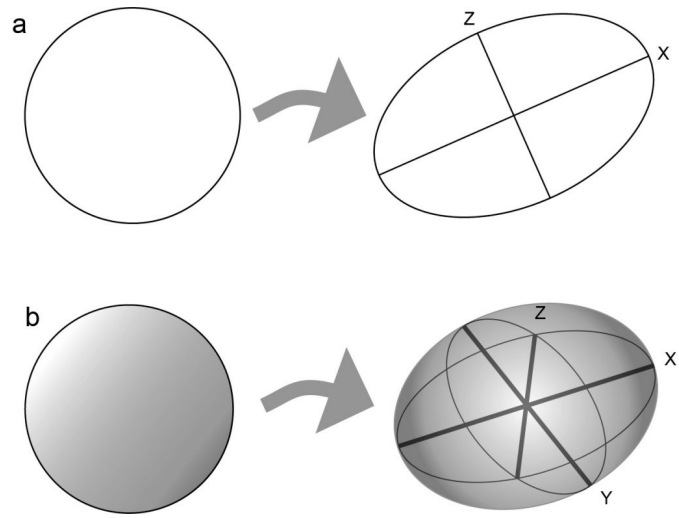

Figure 6. (a) Strain ellipse; (b) strain ellipsoid.

The **strain ellipse** is a convenient way to represent a state of homogenous strain, or the strain at a point, *on a two-dimensional surface.* The strain ellipse is the shape of a deformed circle that originally had unit radius.

The radius of the strain ellipse in any direction is equal to the *stretch s* in that direction. The strain ellipse is thus a good way to represent the variation of longitudinal strain with direction.

Strain axes

A strain ellipse has two lines that are special. They represent the maximum and minimum stretches. These lines are **strain axes**. (The strain axes are sometimes called X and Z. (Note: coordinate axes on a map or cross-section are sometimes x and z. Strain axes don't necessarily coincide with any special direction on a map.)

Strain axes have some other special properties. They are always at right angles to each other, and they also represent lines of *zero shear strain.* This means that they were perpendicular before deformation started too. (However, during deformation they may have diverged from this perpendicular relationship and then come back to it!). The strain axes are the only lines that have this property.

The **strain ratio** is a convenient measure of the amount of distortion in 2-D. The strain ratio is the ratio between the long axis and the short axis of the strain ellipse:

Strain ratio $R_S = s_X/s_Z$

Strain ellipsoid

The **strain ellipsoid** is a convenient way to represent a state of homogenous strain, or the strain at a point, *in three dimensions.* The strain ellipsoid is the shape of a deformed sphere that originally had unit radius.

The radius of the strain ellipsoid in any direction is equal to the *stretch s* in that direction. In 3-D, the strain ellipsoid is thus a good way to represent the variation of longitudinal strain with direction.

A strain ellipsoid has *three* lines X,Y and Z that are special. They represent the maximum and minimum stretches, called $\mathbf{s_X}$ and $\mathbf{s_Z}$ respectively, and a third, intermediate axis of intermediate stretch $\mathbf{s_Y}$, that is mutually perpendicular to the other two. These lines are **strain axes**.

They have some other special properties. They are at right angles to each other, and they also represent poles to planes of *zero shear strain.* This means that they were perpendicular before deformation started too. (However, during deformation they may have diverged from this perpendicular relationship and then come back to it!). The strain axes are the only lines that have this property.

In 3D the strain axes are poles to three **principal planes of strain.**

In 3D the shape of the strain ellipsoid can't be defined by a single strain ratio. Instead we recognize two strain ratios $a = s_X/s_Y$ and $b = s_Y/s_Z$. If a is large and b is small then the strain ellipsoid looks like a football or a cigar, and is described as **prolate.** Rocks with prolate strains often display strong linear fabrics (lineations). In contrast if a is small and b is large then the strain ellipsoid looks like a cushion or a pancake, and is described as **oblate.** Rocks with oblate strains often display strong planar fabrics (foliations).

The range of possible strain ellipsoid shapes can be illustrated on a graph of a against b known as a Flinn plot.

Deformation histories

Rotational and non-rotational deformation

All the above measures have concerned just strain. However, if we look at the whole deformation picture, we may see situations where rotation has gone on at the same time as strain. Under these circumstances it's helpful to look at the behaviour of the strain axes.

If the strain axes have the same orientation as they did before deformation started, then the deformation is **non-rotational** (sometimes **irrotational**). (Note that even in a non-rotational strain other lines will have been rotated, and will show shear strain, but it is the strain axes that are important for the terminology here.)

If the strain axes have rotated during deformation, then the deformation is described as **rotational.**

Finite deformation and deformation rate

Once we start looking at rotation, it's difficult to avoid discussing **strain history** too. When we look at a deformed rock what we see is the product of a whole history of deformation. That end product is called the **finite deformation** and the strain part of the deformation is the **finite strain**.

In more detailed analyses of strain, we may be interested in all the tiny **increments** of strain that have contributed to the final picture. Each one is called an **incremental strain.**

The **infinitesimal strain** is the end product of this type of thinking. The strain history is thought of as being made up of an infinite number of infinitesimal strain increments. (The general idea should be familiar if you have taken a class in calculus.) This idea of infinitesimal strain becomes important if we look at **strain rates.** Strain rates are typically measured in units of **strains per second** or s^{-1}. In geologically reasonable situations, the amount of strain that occurs in a second is almost infinitesimal. Typical ductile strain rates in the Earth's crust are thought to be between 10^{-12} and 10^{-15} s^{-1}.

Coaxial and noncoaxial deformation histories

If the strain increments are all non-rotational, then the strain axes maintain their same direction relative to the material of the rock. The deformation is called **coaxial**. This type of deformation is also called **pure strain**.

Any other type of strain history is a **noncoaxial.** There are many types of noncoaxial strain history, but one particular type is important in the study of shear zones. It is **simple shear**. In simple shear, all the particles of the rock move in the same direction, but the strain axes are progressively rotated. Sometimes, by looking in detail at the fabric of shear zones, we can distinguish the sense of rotation and figure out which way the rocks were moving.

H. Fabrics

Introduction: foliations and lineations

Any rock that has properties that vary with direction is said to have **fabric**. Like most structures, fabrics can be **primary** or **secondary**. Examples of primary fabric are **bedding** in sedimentary rocks and **flow banding** in igneous rocks. Secondary fabrics typically indicate that **strain** has occurred. Fabrics are common in folded rocks, and if fabrics develop at the same time as folding they often have a very specific relationship to folds.

Fabrics may be planar or linear. Planar fabrics are also called **foliations**. (Note that some textbooks restrict the term foliation to particular types of planar fabric, with coarse mineral grains as in a schist; we will use it in a more general sense to designate any planar fabric.) Rocks with a strong secondary planar fabric are sometimes called **S-tectonites** (the S is for schistosity). Linear fabrics are called **lineations**. Rocks with a strong secondary lineation are sometimes called **L-tectonites**.

It is common to find a lineation that lies parallel to (or in the plane of) a planar fabric. Rocks with a strong tectonic lineation that lies in the plane of a tectonic foliation are sometimes called **LS-tectonites**.

Fabric Elements

Fundamental to the description of fabrics is the concept of a **fabric element**. Fabric elements (Fig. 1, 2) are ***the things that are aligned to give a rock a fabric***. Fabric elements include things like layers and lenses of different composition, grains of minerals that are tabular (like mica) or acicular (like hornblende or sillimanite). Folds can also be fabric elements, if there are enough of them.

This leads to a second important concept: the idea of a **penetrative** fabric. A fabric is penetrative *if it is present everywhere in the rock*. For example, some slates can be split almost anywhere: there's effectively an infinite number of cleavage planes. In others, the cleavage planes are visibly spaced and are termed **non-penetrative**.

Penetrative fabrics

A fabric is **penetrative** if:

- It is present throughout the rock,
- It is not possible to count the number of fabric planes or lines,
- It is not possible to see spaces between the fabric planes or lines.

Non-penetrative fabrics

A fabric is **non-penetrative** if:

- The fabric planes or lines are spaced apart within the rock,
- It is possible to see spaces between the fabric planes or lines where no fabric is present,
- The fabric planes or lines can be counted.

Note that penetrative character is a scale-dependent concept; a fabric that is penetrative at map and outcrop scale may prove to be non-penetrative in thin section.

Fabric elements

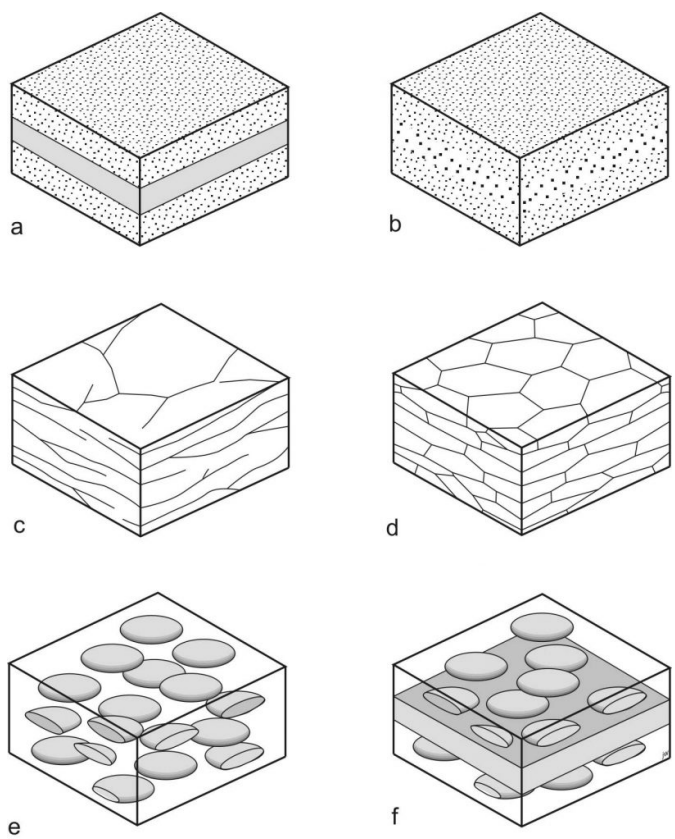

The following types of fabric elements can give a rock a fabric. Notice that it's common for a given fabric to be defined by a combination of fabric elements, as shown in Figures 1 and 4.

Tabular mineral grains:

Platy or flake-shaped mineral grains like mica are often aligned to produce a foliation.

Less obviously, tabular mineral grains may contribute to lineation if their orientations are scattered so that their planes all include a particular line.

Acicular mineral grains:

Needle-shaped, or acicular, mineral grains like amphibole and sillimanite are often aligned to produce a lineation.

Less obviously, needle-shaped mineral grains may contribute to foliation if they are distributed parallel to a plane.

Crystallographic preferred orientation (CPO):

Sometimes it is necessary to look at thin section under the microscope to see a fabric. If the crystallographic axes of a particular mineral are all parallel to a particular plane or line, then the rock has a fabric. Typically this will only become obvious when the microscope stage is rotated between crossed polars, especially when a 1-lambda plate is inserted; all the grains change colours 'in sync' as the stage is rotated.

Figure 1. Different types of foliation and their fabric elements. In each case the foliation is parallel to the top surface of the block. (a) Compositional layering; (b) grain size variation; (c) closely-spaced fractures; (d) preferred orientation of grain boundaries; (e) preferred orientation of domains of different composition; these domains could be mineral grains, groups of mineral grains, deformed pebbles, etc. These various types of fabric element can be combined. (f) A combination (a + e) that is common in sedimentary and metamorphic rocks. Based on Hobbs, B.E., Means, W.D., and Williams, P.F. 1976. An Outline of Structural Geology. Wiley.

Domains:

A domain is a region within a rock that has a distinctive composition or texture. Flattened clasts in a sedimentary rock can produce a foliation if they are all aligned to a plane. Stretched clasts in a sedimentary rock can produce a lineation if they are all aligned parallel to a line.

Layers:

Layers are really just domains that are very extensive and parallel-sided.

Rods:

Rods are really just domains that are very elongated and continuous.

Cracks and discontinuities:

Closely spaced fractures can produce a type of cleavage called **fracture cleavage**.

Fold hinges:

Numerous closely spaced fold hinges may produce a lineation in highly deformed rocks. This structure is called a **crenulation lineation**.

Fold axial surfaces:

Numerous closely spaced fold axial surfaces may be planes of weakness in highly deformed rocks. This structure is called **crenulation cleavage**.

Intersecting foliations:

Whenever two intersecting foliations are present, there is always an **intersection lineation** defined by their intersection. In the field, although it's possible to calculate the intersection lineation from strike-and-dip measurements of the two foliations, it's usually much more accurate to measure the lineation directly.

Common types of foliation, and their origins

Primary fabrics:

Sedimentary rocks are typically recognized by their primary fabrics. Actually, two types of fabric are common:

1.

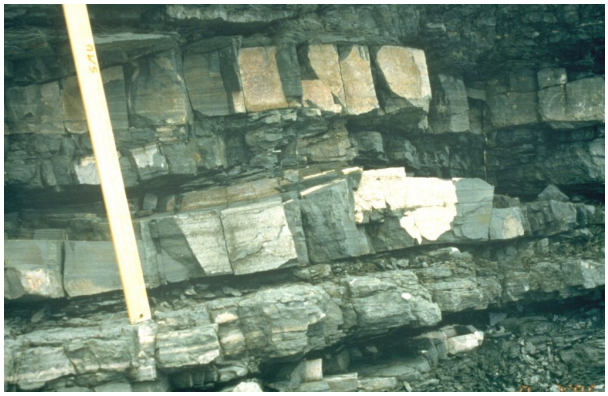

Figure 2. Sedimentary foliation: bedding and fissility, Arisaig, NL.

Slaty cleavage:

Bedding and **lamination** are defined by layers of different composition or texture, typically reflecting environmental change during deposition;
2. **Fissility** is a fabric characteristic of mudrocks, in which the sheet silicates have been aligned by **compaction** to produce a penetrative primary foliation.

Slaty cleavage is a penetrative fabric in which micas or other sheet silicates, below the limit of visibility with the naked eye, are aligned parallel to a plane, which becomes an easy plane of splitting. Strain studies have shown that slaty cleavage typically forms perpendicular to the direction of maximum shortening, the Z axis of the strain ellipsoid. In other words, cleavage forms parallel to the X-Y plane. Some slaty cleavages are penetrative down to the scale of individual mineral grains; others show domains under the microscope.

Cleavage is thought to develop by a combination of processes including:

1. Physical rotation (transposition) of mineral grains as a rock is deformed;
2. Solution of grains subjected to high stress (pressure solution);
3. Growth of new mineral grains during deformation.

Slaty cleavage is the defining characteristic of the rock-type **slate**.

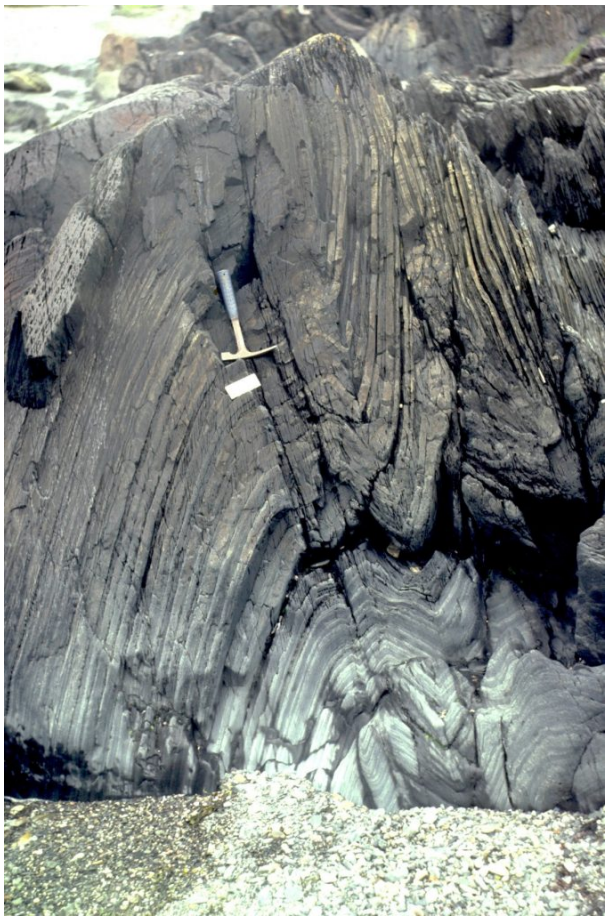

Figure 3. Axial planar slaty cleavage parallel to hammer handle, Carmanville NL.

Schistosity:

Schistosity is a coarser grained version of slaty cleavage, and is the term used for a more or less penetrative foliation defined by mineral grains coarser than about 1 mm. Many geologists actually recognize an intermediate feature **phyllitic foliation**, when the fabric-defining minerals are just visible. However, the boundaries between these categories have never been formally defined.

Schistosity involves the same types of process as slaty cleavage, but is typical of higher metamorphic grades and always involves significant new mineral growth.

Gneissic banding:

Gneissic banding is developed as a result of recrystallization during medium- to high-grade metamorphism. It is characterized by the preferred orientation of platy, tabular, or prismatic minerals, and by subparallel lenticular mineral grains and grain aggregates. Most gneisses also display compositional (mafic/felsic) banding.

Flattening fabric:

When a foliation is defined by domains that represent identifiable deformed objects in a rock, such as flattened pebbles in a deformed conglomerate, the fabric can be called a flattening fabric. (Most foliations are probably produced by flattening, but this term is used when the origin is obvious.)

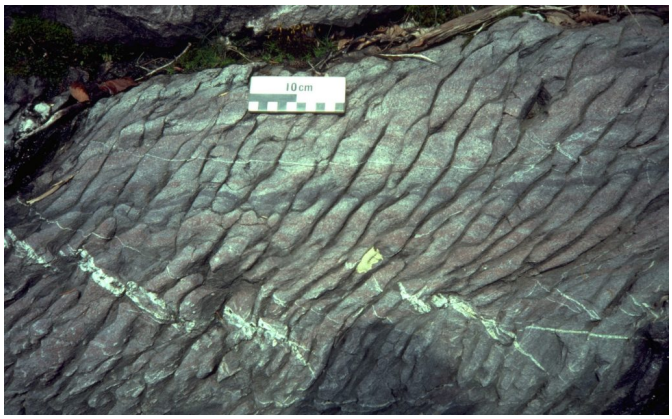

Figure 4. Pressure-solution cleavage, Bay of Islands NL.

Crenulation cleavage:

Pressure-solution cleavage:

Sometimes deformed rocks contain domains or layers of different composition that can be shown to have originated as a result of solution of particular minerals. For example, quartz may be preferentially dissolved from certain bands within a rock, producing mica-rich **seams** that separate quartz-rich **lithons**.

Crenulation cleavage is defined by closely spaced fold axial surfaces. It's almost always a second or later generation of fabric: an initial deformation produces a foliation and later deformation folds that foliation to produce a crenulation cleavage.

Sometimes crenulation cleavage is combined with pressure solution to produce **differentiated crenulation cleavage**.

Mylonitic foliation:

Extreme ductile shearing in shear zones tends to reduce the grain size of mineral grains, while stretching the original grains out into domains of extreme dimensions, and also producing strong crystallographic preferred orientation. This type of foliation is called **mylonitic** foliation. It's almost always accompanied by a lineation, producing an LS-fabric.

Relationships of foliations to folds

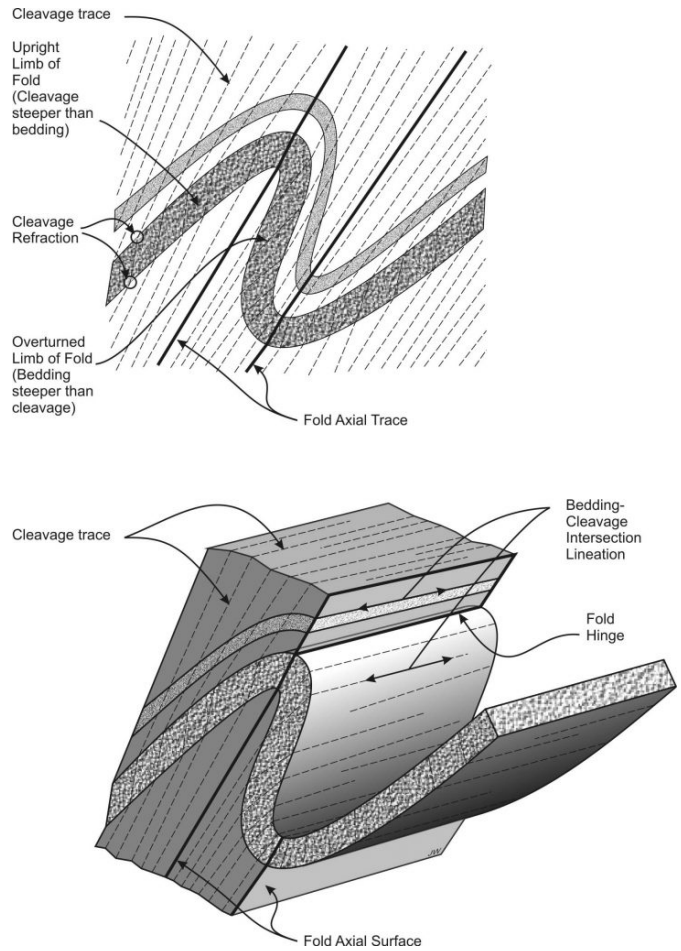

Figure 5. Common relationships between folds and fabrics.

Foliations are often developed parallel, or roughly parallel, to the axial surfaces of folds (Fig. 3). This relationship is common because both structures originate from the same strain. Fabric planes and fold axial surfaces are perpendicular to the shortening direction, the short axis of the strain ellipsoid (Z). Foliation of this type is called **axial planar foliation** (or axial planar cleavage, etc. depending on the type of foliation.)

In detail, axial planar foliations often depart from exact parallelism with the axial surface of a fold, because of local strain variation. One very common style is called **cleavage refraction** (Fig. 5) in which cleavage bends so that it is more perpendicular to competent layers, and more parallel to incompetent layers.

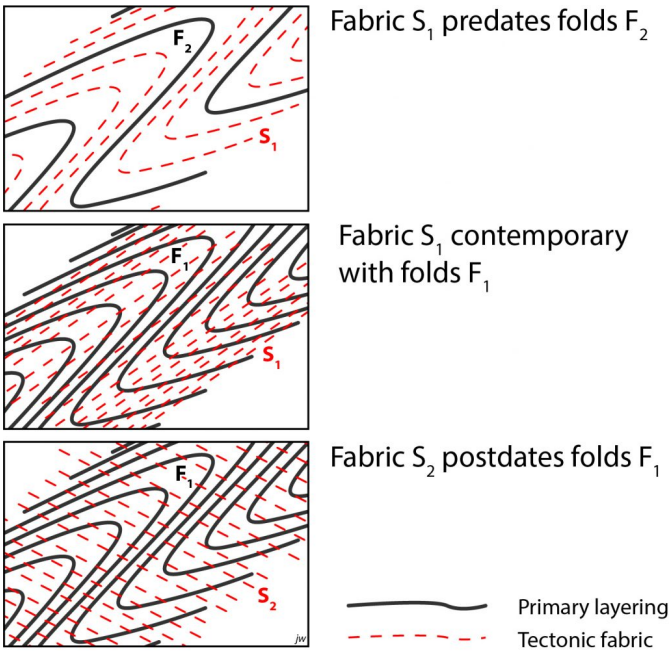

Figure 6. Timing relationship between folds and fabrics.

The axial planar relationship is very useful when disentangling superimposed folds. It's conventional to number fold generations, starting with the earliest, as F1, F2, F3 etc. The corresponding axial planar foliations are called S1, S2 etc., where S1 is axial planar to F1, but is folded by F2. Sometimes the numbering scheme is even extended to bedding, which is labelled S0.

Common types of lineation, and their origins

Primary lineations: Primary lineations are less common than primary foliations. Typically, primary lineations in sedimentary and igneous rocks both reflect flow direction.

Mineral lineations: Mineral lineations are the linear equivalent of slaty cleavage and schistosity. Strain studies suggest that mineral lineations typically form parallel to the direction of maximum extension, the S1, or X axis of the strain ellipsoid. Like their planar counterparts. they probably form by a combination of grain rotation, solution, and grain growth during deformation.

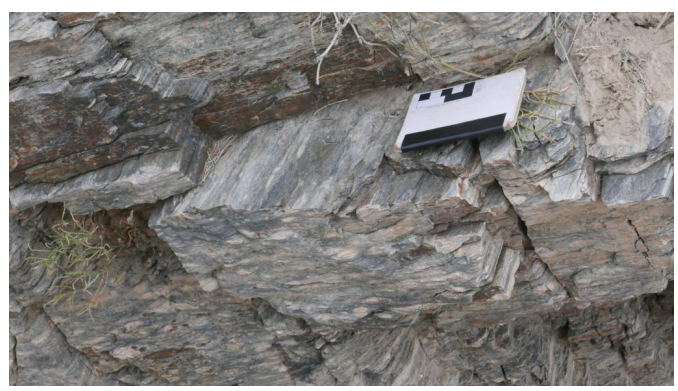

Figure 7. Stretching lineation and flattening foliation, deformed conglomerate, Gansu China.

Stretching lineation: When a lineation is defined by domains that represent identifiable deformed objects in a rock, such as stretched pebbles in a deformed conglomerate, the fabric can be called a stretching lineations.

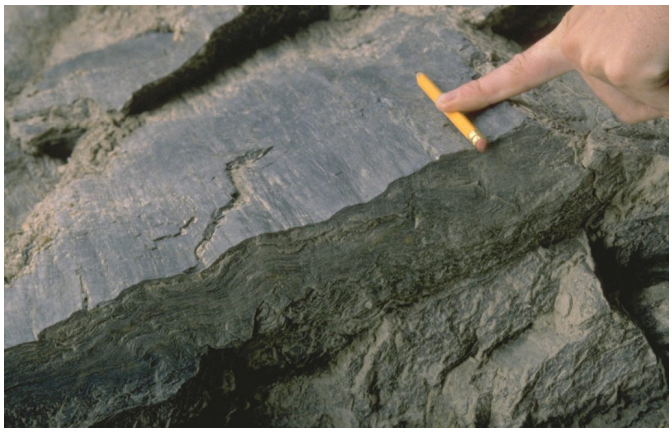

Figure 8. Crenulation lineation, BC.

Crenulation lineation: Crenulation cleavage is defined by closely spaced fold hinges. It's almost always a second or later generation of fabric: an initial deformation produces a foliation and later deformation folds that foliation to produce a crenulation lineation. Crenulation lineation is almost always visible when crenulation cleavage is present.

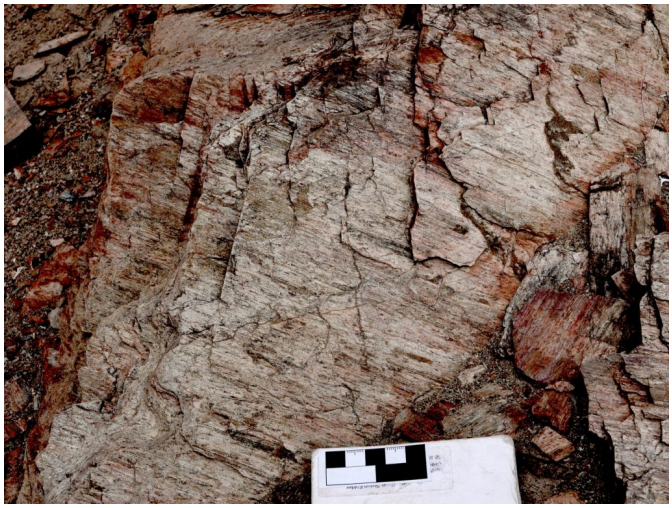

Figure. Mylonitic lineation, product of extreme shearing. Gansu China.

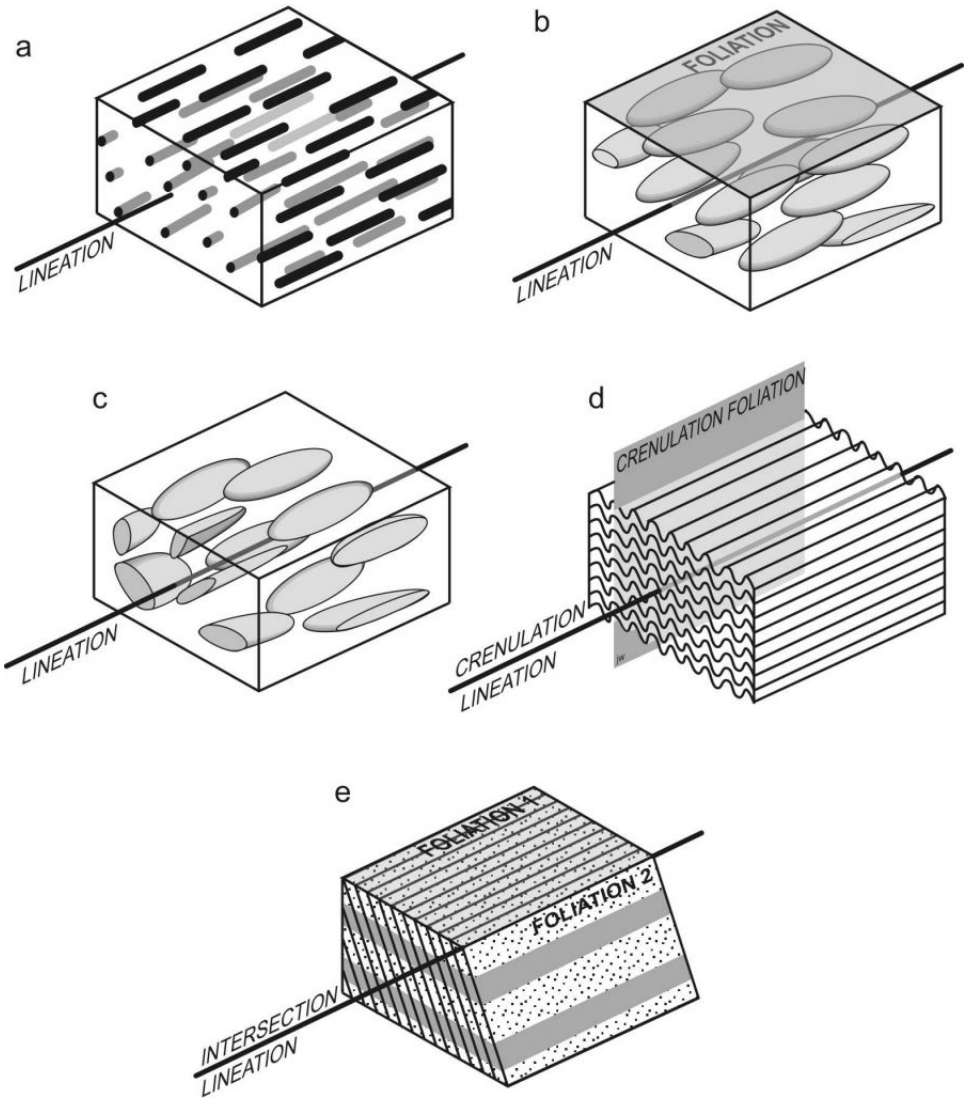

Mylonitic lineation: Extreme ductile shearing in shear zones tends to reduce the grain size of mineral grains, while stretching the original grains out into domains of extreme dimensions, and also producing strong crystallographic preferred orientation. This variety of stretching lineation is called **mylonitic** lineation. It's almost always accompanied by a foliation, producing an LS-fabric.

Intersection lineation: Whenever two intersecting foliations are present, there is always an **intersection lineation** defined by their intersection. In the field, although it's possible to calculate the intersection lineation from strike-and-dip measurements of the two foliations, it's usually much more accurate to measure the lineation directly.

Figure 7. Different types of lineation and their fabric elements. The idealized ellipsoidal shapes in a – c could be individual mineral grains, clumps of metamorphic minerals, deformed pebbles, etc. (a) Simple lineation defined by elongate mineral grains or boundaries. (b) Combined lineation and foliation defined by bodies that are both elongated and tabular. (c) Bodies that are both linear and tabular are arranged so that only a lineation is defined. (d) Crenulation lineation and foliation defined by the hinges and axial surfaces of small folds or crenulations. (e) Intersection lineation defined by two differently-oriented foliations. Based on Hobbs, B.E., Means, W.D., and Williams, P.F. 1976. An Outline of Structural Geology. Wiley.

Relationship of lineation to folds

In folds with axial planar foliations, an intersection lineation is formed where the cleavage planes cut through the folded surfaces. If the folds are reasonably cylindrical, *this intersection lineation is parallel to the fold axis*. Measuring the intersection lineation is therefore a valuable way of finding fold axis orientations in areas where fold hinges are not well exposed.

Sometimes a second lineation can be seen in folded rocks with axial planar slaty cleavage. This lineation takes the form of faint streaks on the cleavage surfaces at a high angle to the fold hinges. It's sometimes called a **down-dip lineation**

from its orientation in areas of gently plunging folds. It probably originates as a stretching lineation, and represents the long axis of the strain ellipsoid (X).

In higher grade rocks, sometimes stretching lineations (or mineral lineations thought to be formed by stretching) are found parallel to fold hinges. This is usually an indication that extreme shearing has occurred, with the generation of **sheath folds**. These will be considered in more detail when we deal with **mylonites** later in the course.

In areas with multiple generations of fabrics and folds, lineations are typically numbered L1, L2 etc., to correspond with fold and foliation generations.

• Lab 6. Fabrics and Folds

Introduction

A fabric is essentially any structure that gives a rock different properties in one direction from another. In other words, some things in the rock have a ***preferred orientation***. The 'somethings' in this case are the **fabric elements**. Although a fabric may be obvious, a close look may be necessary to determine what are the fabric elements.

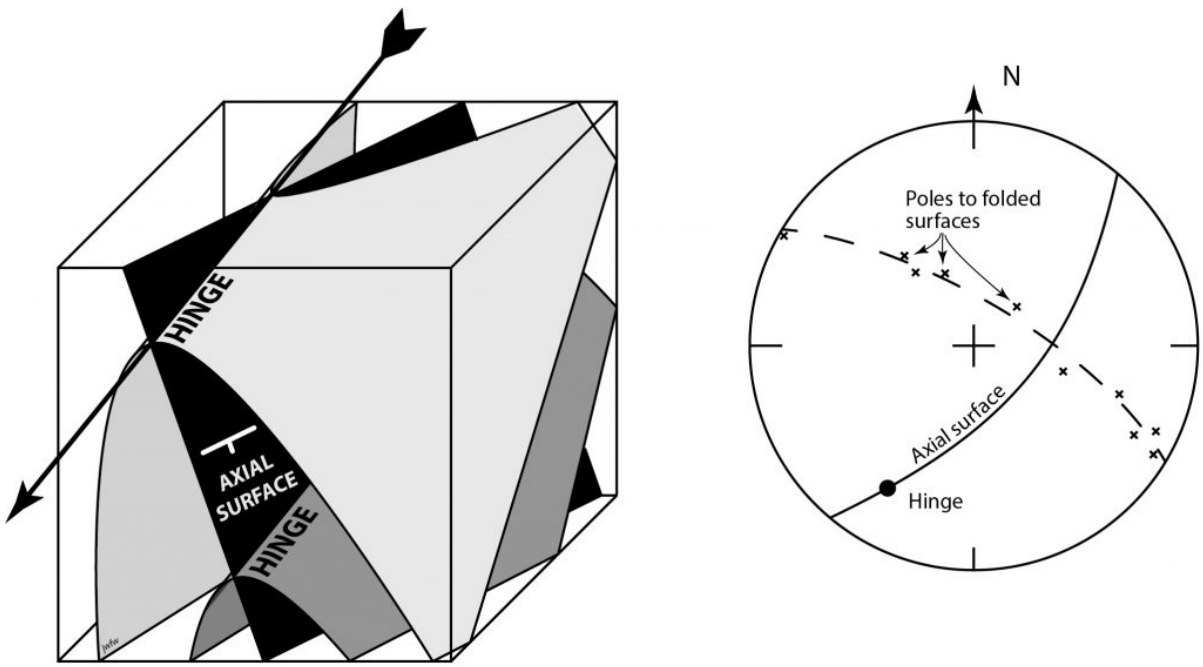

Figure 1. Relationship of fold hinge to axial surface. Left: block diagram. Right: stereographic projection.

Because fabrics and folds are both produced by **strain**, they commonly operate together. In the part of this lab that is map-based you are asked to unravel the structure of an area with both folds and fabrics.

Before you begin, make sure you are familiar with the earlier sections dealing with ***fold overprinting*** and with **fabrics**.

Note that the samples may only be available in the lab time.

Assignment.

1. *To illustrate the concept of fabric elements, you are provided with some everyday objects with simple fabric. For each fabric, determine:

    - Is the fabric a foliation or a lineation?
    - What are the fabric elements that define the fabric?
    - What shape are the fabric elements (tabular, acicular, some combination)?

2. *Look at one rock sample from each group. Note that some of the samples have more than one fabric. For each sample, record the following:

   - Identification of the sample;
   - How many differently oriented planar fabrics (foliations)?
   - How many differently oriented linear fabrics (lineations)?

   For each fabric:

   - Describe the elements that define the fabric;
   - Does the fabric have a common name (slaty cleavage, crenulation lineation, etc.)?
   - What is the relationship of the fabric to other fabrics in the rock? Where possible, number the fabrics S1, S2, L1, L2, etc….

3. You are provided a map of a group of glacially smoothed, low-lying islands showing metamorphic rock outcrops (Map 1). The structures are typically of the deeply eroded cores of many orogens. There are two generations of folds, with associated fabrics and asymmetric parasitic folds. A penetrative schistosity is present everywhere, together with a locally developed crenulation cleavage and crenulation lineation. In a few places, it is possible to see an intersection lineation between bedding and schistosity, though these two foliations are almost parallel in many outcrops, indicating that deformation has been intense.

   a. Using an equal area projection, plot the orientations of the schistosity as poles.

   b. Look at the folds on each island in turn. Notice that some of the folds deform the bedding but not the schistosity; these folds have axial planar schistosity, and therefore probably formed *at around the same time* as the schistosity. These folds are the first generation that can be identified in the area. Label them F1, in a distinctive colour (e.g. *red*). Other folds clearly formed *after* the schistosity because they fold the schistosity. Label these folds F2 in a contrasting colour (e.g. *blue*).

   c. Label each F2 fold as S or Z based on its asymmetry. Use the same colour that you used to identify F2 folds.

   d. Using your results from b and c, draw and label the principal *fold axial trace* for an F2 map-scale fold. Remember, a fold axial trace will separate S and Z senses of asymmetry. Label it using the F2 colour.

   e. From your equal area projection, estimate the orientation of the F2 fold axis. Both the fold axis and the axial trace are lines that lie in the axial surface. Use these two lines to draw the axial surface as a great circle on your projection and determine its orientation. Add the crenulation cleavage and crenulation lineation to your projection. What is their relationship to the folds?

   f. For each F1 fold, label it as S or Z based on its asymmetry, using the F1 colour. Draw the F1 axial traces on the map. (Remember, the F1 folds will probably have been refolded by F2, so you should not expect their traces to be straight!) Assuming the chlorite schist is the youngest unit, characterize the main F1 folds as either anticlines or synclines.

   g. Add labels S0, S1, S2, L1, etc. to the legend where indicated by '….'

   h. Complete the map as far as possible in the unexposed areas between the islands to show the overall structure (to help you visualize the structure, you may wish to sketch a cross-section AB, but this is not required).

Lab 6 Map 1

I. Dynamic Analysis: Stress

Introduction

Dynamics is the part of structural geology that involves energy, force, stress, and strength.

It's very important to distinguish dynamic concepts from kinematic ones. Many mistakes have been made in structural geology by people who have tried to do dynamic analysis without first understanding how things have moved (kinematics). Although words like **stress** and **strain** have very similar meanings in everyday life, their scientific meanings are very different. *Stress* is a dynamic term whereas *strain* is purely kinematic.

Even in everyday life, it's difficult to measure a force or stress directly. For example, when you stand on a bathroom scale, you are deforming a spring (that's strain!). It is only because the spring has very precisely known dynamic properties (stress and strain are proportional for the spring) that we can use that strain to infer something about your weight. In geology, our knowledge of the stress-strain relationship for rocks (especially when buried deep in the crust and deformed over millions of years) is quite patchy. Be careful, when using dynamic terms, that you really know what are you are talking about!

Force and stress

Units of force

Force is measure in Newtons where 1 N is the force necessary to accelerate a mass of 1 kg by 1 m/s^2.

Units of stress

In structural geology we are almost always interested in what a force does to some part of the Earth's crust, so we need a measure of *force concentration* or *force per unit area*. This is **stress**.

Note: some textbooks define two different quantities: **traction** is the force per unit area on a single plane, a **vector** quantity; **stress** is the total of forces acting on all possible planes that pass through a point in the Earth's crust, a **tensor** quantity. At this level we refer to both concepts as 'stress'; the sense is almost always clear from the context.

The unit of stress is 1 N/m^2 or 1 Pa (**Pascal**).

1 Pascal isn't enough to do detectable damage to any kind of rock. More useful units are:

1000 Pa = 1 kPa

10^6 Pa = 1 MPa

10^9 = 1 GPa

1 GPa is roughly the pressure at the base of the crust, about 30 km down.

An older unit of stress is the **bar**.

1 bar = 10^5 Pa or, more usefully 10 kbar = 1 GPa

There are other units out there. You may encounter the ***atmosphere*** (***atm***), and the ***pound per square inch*** (***psi***)

1 atm = 1.01 bar = 10100 Pa

1 psi = 690 Pa

All these units can be used to describe **pressure**. **Pressure** is the state of stress in a stationary fluid, like water. In fact, pressure is also known as **hydrostatic stress**. Hydrostatic stress is the type of stress experienced by a submerged submarine. Each 1 m^2 of the skin of the submarine experiences the same force, acting perpendicular to that surface.

Stress on a plane (a.k.a. traction)

In solids, the situation is more complex. Each surface of a mineral grain within the Earth experiences a different force concentration depending on its orientation. Also, some surfaces experience forces that are not perpendicular to the surface.

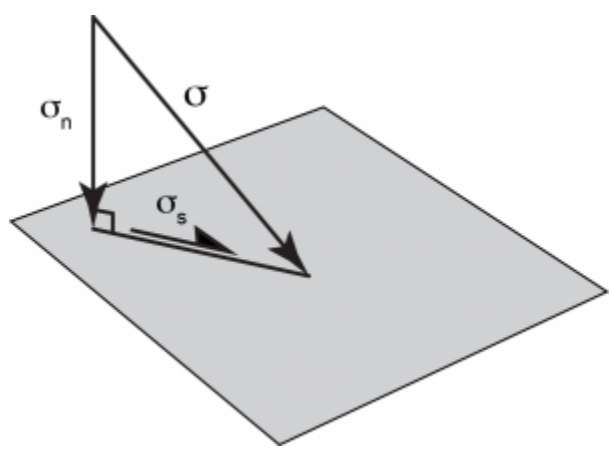

Figure 1. Stress, or traction, on a single plane.

In fact, we can resolve the force per unit area (a vector) on a surface into two components.

Normal stress, also known as normal traction σ_n is the part of that stress that acts *perpendicular* to the surface. **Shear stress** also known as shear traction σ_s is the part that acts *parallel* to the surface.

Because most normal stresses within the Earth act inward, geologists represent compressive normal stress as positive, and use negative numbers for tensile stresses. When we start talking about stress and strain, this can cause confusion, because *positive stress (inwards) tends to cause negative extension (ie shortening)* and vice versa. (Engineers often use the opposite convention, which is mathematically more logical, but requires pressure to be a negative quantity, which is less intuitive for most people).

State of stress at a point

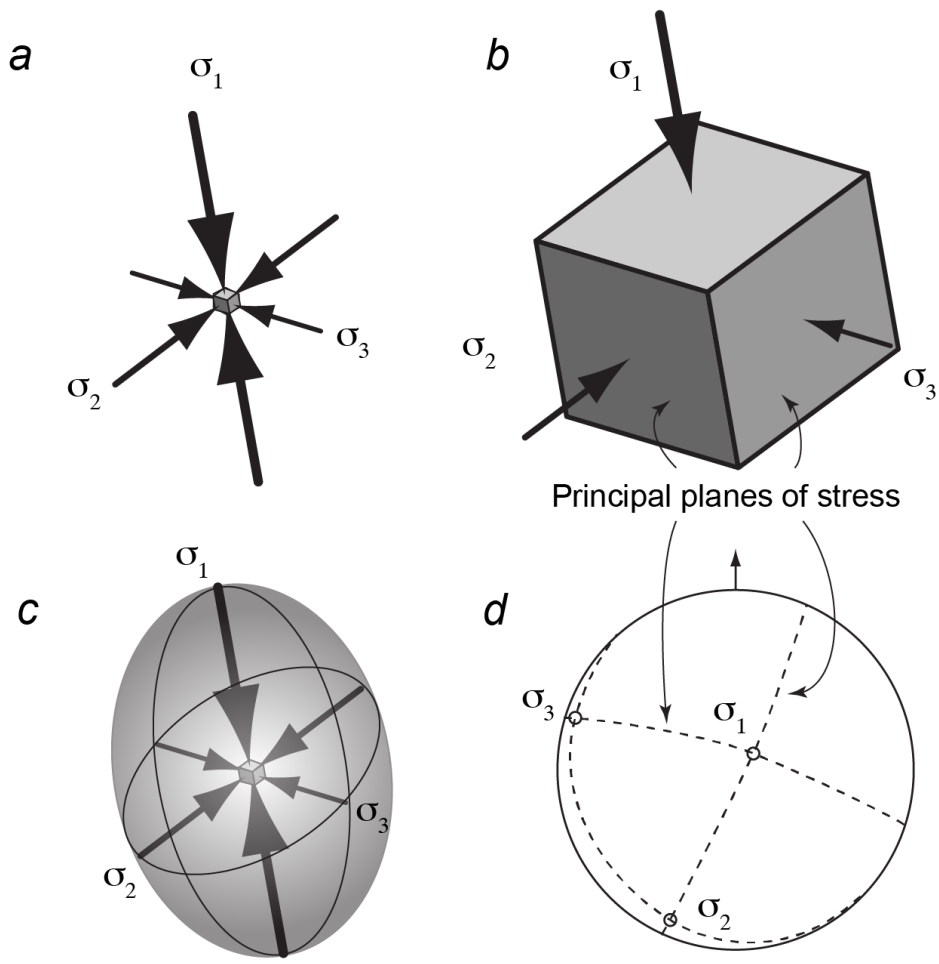

For any given orientation (strike and dip) of a surface passing through a given point in the crust, there is a different value of normal and shear stress. At first sight this is a bewildering mess of forces, all acting in different directions at the same point, but there are some relationships between the various forces that simplify things.

First, if we represent all the stresses acting on all the surfaces as vectors, drawn as arrows, the tails of those arrows make an ellipse (in 2-D) or an ellipsoid (in 3-D). The ellipsoid is called the **stress ellipsoid**.

Second, it's possible to prove that there are always three mutually perpendicular planes that experience *no shear stress*. These are **principal planes of stress**. The normal stresses they experience are the maximum, minimum, and an intermediate value of normal stress. We call them **principal stresses** and label them, in order:

$$\sigma_1 > \sigma_2 > \sigma_3$$

The directions of the principal stresses are called the **stress axes**.

You may have noticed that there are close analogies between stress and strain. Be careful not to confuse them! Stress is dynamic; strain is kinematic!

Figure 2. The state of stress at a point within the Earth can be represented in many different ways. (a) Stress axes and principal stresses. (b) Principal planes of stress; these planes experience zero shear stress. (c) Stress ellipsoid. (d) Stress axes and principal planes of stress on a stereographic projection.

Hydrostatic and lithostatic stress

Hydrostatic stress is the special case where $\sigma_1 = \sigma_2 = \sigma_3$ and is equivalent to 'pressure' in a fluid. Where the pressure is due to overlying rock, not fluid, the term **lithostatic stress** is sometimes used.

Non-hydrostatic and differential stress

In much of the Earth's crust, the state of stress is **non-hydrostatic**. However, pressure is still a useful concept. What we mean by pressure under those circumstances is **mean stress**. The mean stress is the average of the three principal stresses.

$$\sigma_m = (\sigma_1 > \sigma_2 > \sigma_3)/3$$

The mean stress is the part of the stress that *acts to change volume*. It's the most important type of stress for metamorphic petrologists, because high mean stress (high pressure) tends to produce dense minerals like garnet and glaucophane.

What about the rest of the stress? If we subtract the mean stress from each of the principal stresses, we get a "left over" stress system called the **deviatoric stress** defined by principal values.

$$\sigma_1 = \sigma_m, \quad \sigma_2 = \sigma_m, \quad \sigma_3 = \sigma_m$$

The deviatoric stress is the part of the stress that *acts to change shape*, and is the part of greatest interest to structural geologists.

A related concept is the **differential stress**. This is just the difference between the largest and the smallest principal stress: $\sigma_d = \sigma_1 - \sigma_3$.

Effective stress

A final concept to be aware of in dynamic analysis is that of **effective stress**. In porous rock, the pore spaces are typically filled with fluid, often water, but sometimes oil or natural gas. If that fluid is itself under pressure, it partially supports the mineral grains, and reduces the stresses between the solid parts of the rock, making them behave as if they were located at a shallower depth. The **effective stress** is the true stress minus the fluid pressure. It is the part of the stress that acts within the solid components of a porous rock.

Stress regimes

The Earth's surface is approximately a plane of zero shear stress (give or take a few ocean currents and wind storms). For this reason, ***near the Earth's surface, one of the principal stresses is approximately vertical***, and the other two are approximately horizontal.

This idea was first promoted by Scottish geologist William Masson Anderson in 1905, and has become known as the Andersonian theory of stress. Anderson distinguished three near-surface tectonic regimes depending on which stress axis was vertical.

σ_1 vertical: **Gravity regime**

σ_2 vertical: **Wrench regime**

σ_3 vertical: **Thrust regime**

In a general way, these three regimes correspond respectively to typical states of stress near the three types of plate boundary: spreading centres, transform faults, and subduction zones.

Stress-strain relationships

Experimental vs. geological strain rates

Experimental rigs are used to study the types of stress that are necessary to produce different kinds of strain in rocks. A great deal has been learned from such experiments. However, it's important to realize one major limitation: time. Geological strain rates are of the order of 10^{-12} – 10^{-15} strains per second. In the lab, if we don't want to run our experiments for hundreds of years, it's not feasible to achieve strain rates much below 10^{-8} strains per second. To get geologically meaningful results we have to *extrapolate* experiments to much slower strain rates.

Elastic

When rocks are subjected to small strains at low confining pressure (or mean stress) we find that the stress is proportional to the strain, and the strain is recoverable (i.e. it goes away when the stress is removed).

This type of stress-strain relationship is called **elastic**. The elastic behaviour or rocks allows them to store strain energy and to transmit seismic waves.

Brittle

As stress and strain are increased, eventually most rocks undergo a catastrophic loss of strength, with the release of stored strain energy. In an experiment this is called **brittle fracture** or **brittle failure**. In an experimental rig the result is a loud bang and the sample disintegrates. In the Earth's crust the result is an **earthquake.**

Plastic

If the confining pressure is higher still, or the temperature is raised, a different type of behaviour occurs. After an initial phase of elastic deformation, the sample starts to deform in a **ductile** manner: it flows without breaking. This deformation is also non-recoverable, but it occurs without complete loss of strength. The sample shortens in the σ_1 direction, and thickens parallel to σ_3.

In **ideal plastic** behaviour, a sample shows no deformation at all until a certain stress (***yield stress***) is reached. Thereafter, it deforms freely so that however much shortening is imposed by the rig, it's impossible to get the stress to go any higher.

Real rocks are a bit more complicated than the ideal. They typically show some elastic deformation below the yield stress, and with continuing plastic deformation the stress may rise a little or fall a little.

Viscous

At temperatures close to their melting point, some rocks show a much simpler type of flow behaviour without a yield stress. In viscous behaviour, any small amount of stress will cause strain to start. The **strain rate** is proportional to the stress. **Viscous** behaviour is sometimes also called **Newtonian.** Water, air, magmas, and rock salt may show approximately Newtonian behaviour.

Competence

What controls how a given rock will respond to stress? Several variables control the specific response in a given situation. Confining stress (or mean stress, roughly equivalent to the concept of 'pressure') is one of these variables; mean stress increases with depth within the Earth. Temperature exerts a tremendous influence on rock strength, and also typically increases with depth according to the geothermal gradient. The strain rate, which is the rate at which the rocks are being deformed, is a third variable. Finally, the rock composition exerts considerable influence as well.

For each of the above idealized types of behaviour, there is a parameter that measures a rock's strength, or resistance to stress. For elastic deformation it is called Young's modulus; for brittle behaviour it is the differential stress at failure; for plastic deformation it's the yield stress; and for viscous behaviour it's the viscosity.

Real rocks show complicated mixtures of these behaviour types, making these quantities very hard to measure. Nonetheless, in the field we can often recognize rock types that have undergone more strain, and those that have undergone less, side by side in the same outcrop (where they have presumably had very similar stress histories). Under these circumstances it's useful to have a general term for resistance for stress. That term is **competence.** For example, if we observe that layers of slate have undergone a lot more strain than interbedded quartzite layers, we might deduce that the quartzite was more **competent.**

J. Fractures

Introduction

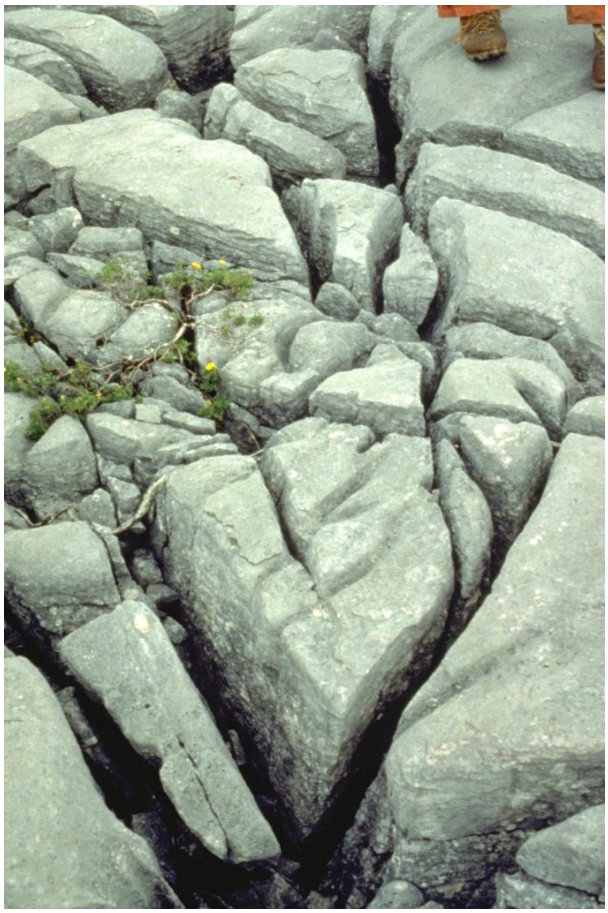

Most of the structures we have dealt with so far in the course are products of ductile deformation, which is favoured by high temperature, high confining stress, low strain rates, and low rock strength. In contrast, **fractures** represent brittle failure of rocks in response to an applied differential stress. In general terms, fracturing is favoured by low values of pressure or mean stress, low temperatures (at which rocks are strongest), high strain rates, and strong or competent rocks such as well-cemented sandstones, limestones, and igneous intrusive rocks.

Figure 1. Joints in limestone are often pathways for groundwater flow. Here the groundwater has dissolved the limestone surface to produce an irregular topography. Port au Port Peninsula, Newfoundland (boot for scale).

Fractures are planar or gently curved surfaces of failure produced by brittle failure of rocks. Where the rock masses on either side of a fracture have moved apart slightly, the fracture is called an **extension fracture.** If the two rock masses have slid past each other, the fractures are **shear fractures.** In the case of natural fractures, in the field, extension fractures are commonly called **joints**. Shear fractures are known as **faults** when the rocks on one side have been shifted significantly along the fracture surface. In this section we examine joints; later sections deal with faults.

Joints and veins in the Earth's crust are of enormous importance to humans. Joints are planes of weakness in natural and artificial outcrops; failure along joint surfaces has led to catastrophic landslides and rock falls. In the subsurface, joints are pathways for the migration of fluids, including water, oil, and natural gas. An understanding of flow through fractures is necessary for the use of groundwater, and for the extraction of oil and natural gas. The space between the rock masses along a joint surface may become filled with minerals, deposited from groundwater, in which case the joint is known as a **vein.** Many economically important minerals are mined from veins.

Geometry of joints and veins

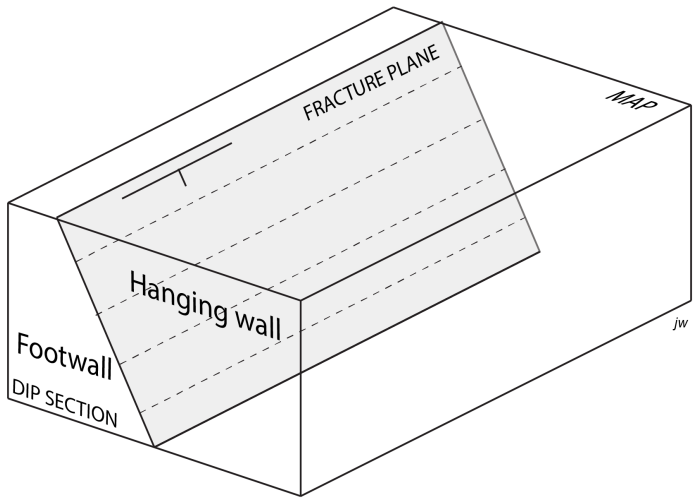

Figure 2. Block diagram of a dipping fracture, illustrating the hanging wall and the footwall.

The orientation of a fracture, like any planar surface, can be defined by its **strike** and **dip**. At map scale the location and orientation can be represented by structure contours. The rocks immediately above a fracture constitute the **hanging wall** and those immediately below, the **footwall** (Figure 2). Such being the case, by definition the plane dips in the

direction towards the hanging wall. Clearly, these terms have no meaning if the fracture is vertical, in which case the walls are better identified as 'north wall' or 'southeast wall', etc. depending on the strike.

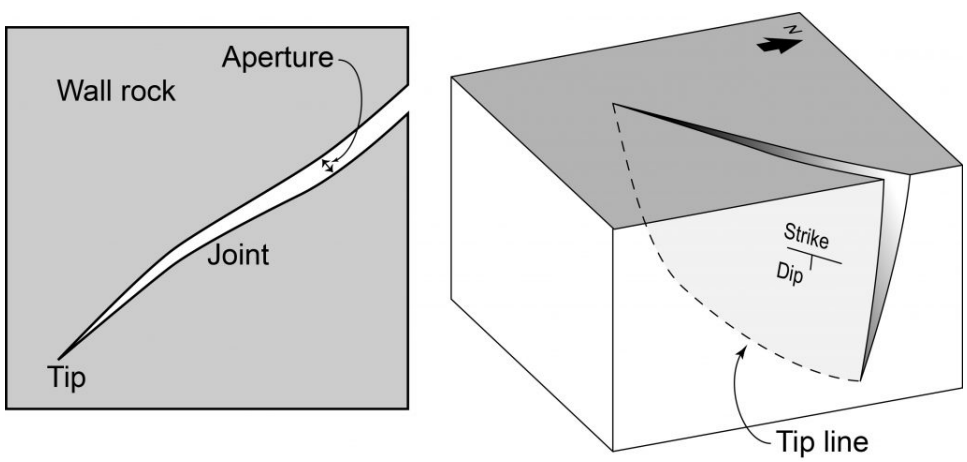

Figure 3. Geometry of a joint. Left: in plan view. Right: in 3-D.

If there is space between the two walls of a fracture its width is known as the fracture **aperture.** Some fractures show constant aperture over large distances, but in most there is some variation. Fractures do not extend forever through the Earth's crust. The point at which the trace of a fracture ends is known as a fracture **tip.** In three dimensions, the tip of a fracture is a linear feature, known as a **tip line.**

Joints are very common in many outcrops, but their orientations are typically not random. It is common to observe many joints in approximately the same orientation. These are known as a **joint set**.

A combination of joint sets, cross-cutting each other in a regular way, is known as a **joint system**.

Features of joint surfaces

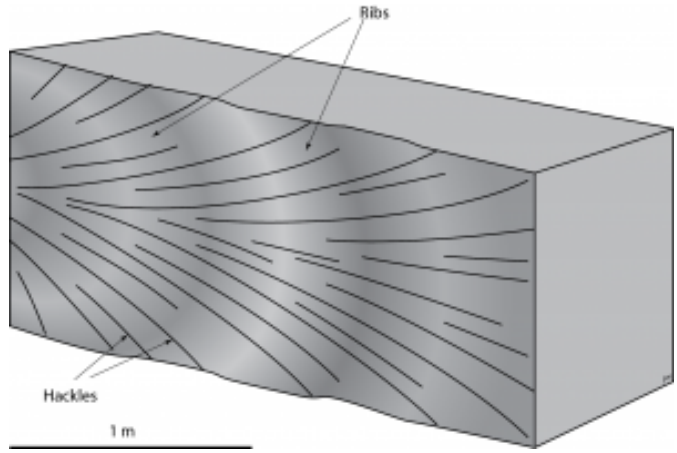

Figure 4. Geometry of plume structures on a joint surface.

Joint surfaces may be perfectly planar, but in many cases they show feather-like markings known as **plumose** or **plume structure.**

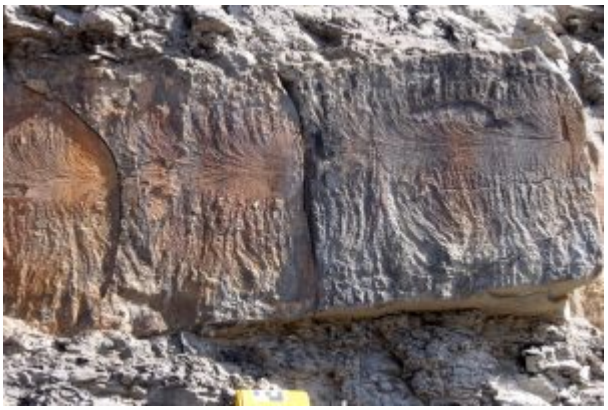

Figure 5. Plumose markings including hackle marks, Blairmore Group, Bow River Valley, Alberta.

Typical plume structure consists of two parts. A pattern of feather-like striations, called **hackles** radiates from a central point or line, while a bolder series of concentric bands, known as **ribs** is approximately perpendicular to the hackles. Towards the tip of a joint, in what is known as the **fringe area**, it is common to see that the surface splits into a number of smaller surfaces arranged like the blades of a fan. Each of the blades may have its own plume structure.

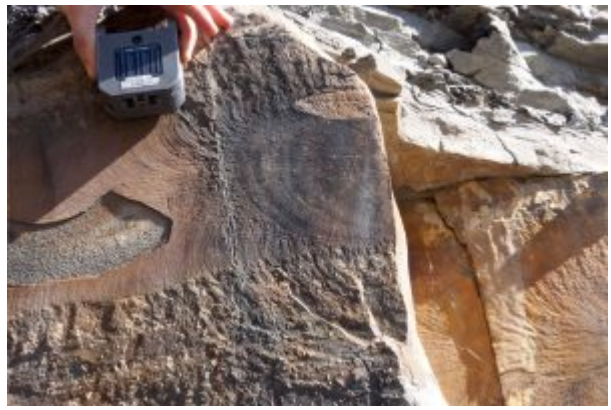

Figure 6. Plumose markings: hackles and ribs, Blairmore Group, Bow River Valley, Alberta.

Plume structure can be simulated in laboratory experiments. It records the process of fracture **propagation**, and the dynamics of the fracture tip.

Fracture propagation is the process whereby a fracture grows within a rock, and involves the outward migration of the fracture tip. Fracture propagation may be very fast: speeds up to those typical of seismic waves (a few kilometres per second) are possible.

Because the fracture tip at any moment is the boundary between unfractured rock and rock that has been weakened by fracturing, the orientations of the stress axes are modified in the vicinity of the tip. This in turn causes the variations in fracture orientation as the fracture propagates.

The kinematics of fracture propagation may be interpreted from plume structure. Hackles diverge in the direction of propagation, while concentric ribs mark successive pauses in the position of the fracture tip.

Features of vein fills

Two contrasting types of vein fills are common.

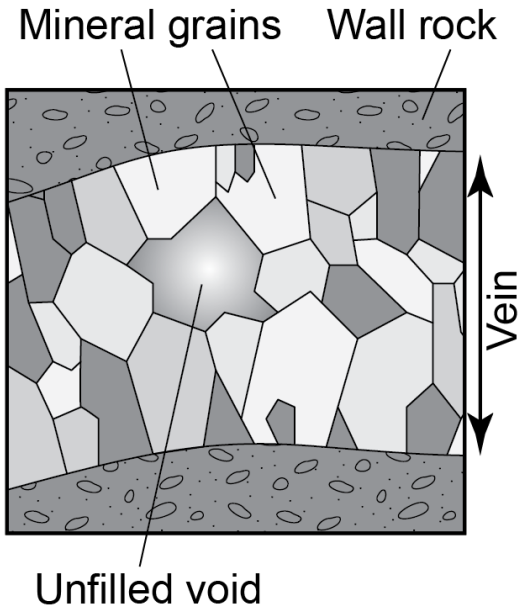

Figure 7. Vein with non-fibrous fill and remaining unfilled void space

When a joint aperture has been held open by fluid pressure during hydrothermal activity, mineral crystals may be deposited on the walls, producing a vein. Crystals that grow into the fluid-filled spaces may be **euhedral** (showing clear crystal surfaces) but more typically the crystals run into one another producing **compromise boundaries** that are also approximately planar. There is often a tendency for crystals to get larger towards the centre of a vein.

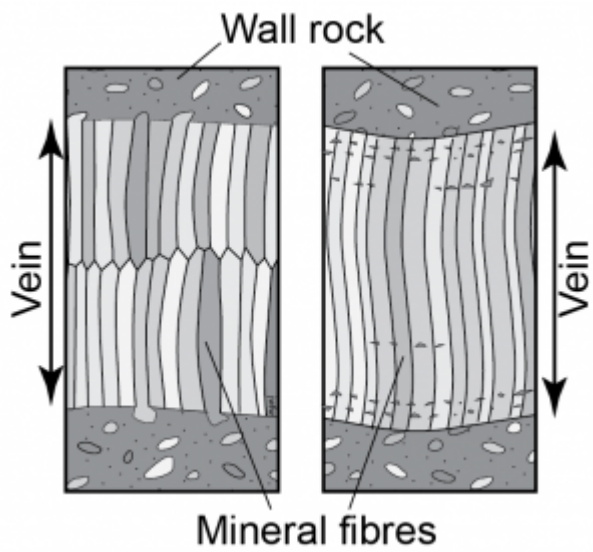

Figure 8. Fibre-filled veins, illustrating features of syntaxial (left) and antitaxial (right) fibre fills.

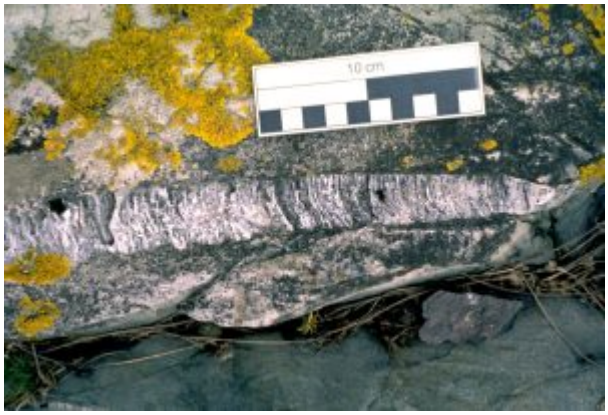

Alternatively, when a joint has been filled by minerals deposited as the fracture opened, **fibrous fills** may be produced. Typically a very narrow crack is filled by a first layer of crystals. This is followed by renewed opening, and deposition of more mineral material and so on. This process is known as **crack-seal.** The result is that a series of fibres crosses the vein. The fibres track the kinematic process of vein opening.

Figure 9. Fibrous quartz filling a vein. The quartz fibres grew simultaneously with vein opening, and track the relative movement of the two walls. SE Ireland.

There are actually two different styles of fibre fills that can be found in veins. If the repeated cracking occurs in the *centre* of the vein, the fibres are typically in crystallographic continuity with the grains in the wall. Such veins are described as **syntaxial.** Sometimes in cross-sections of syntaxial veins it's possible to pick out the line of separation running along the centre. In contrast, if the repeated cracking occurs at the *edge*, then the vein is **antitaxial.** In antitaxial veins there is typically no single centre line, but there may be multiple strands of wall-rock inclusions parallel to the walls of the vein, marking successive cracks.

Dynamic interpretation of fractures

There are some characteristic relationships between the orientation of fractures and the stress axes that give us useful information.

Extension fractures

Where rocks have been fractured at low mean stress (or 'confining pressure'), it is likely to be broken along fractures perpendicular to σ_3. If we examine the fractures, we find that they are **extension fractures**: the two sides of the fracture have been pulled apart.

Conjugate shear fractures

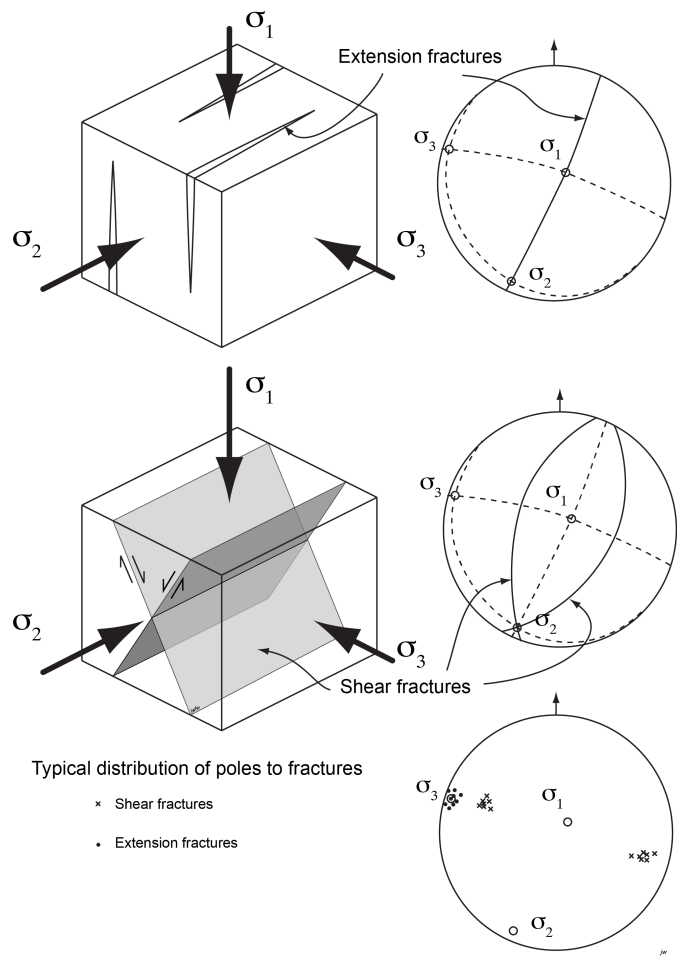

At higher pressure, failure typically occurs along two families of planes, breaking rocks into wedge-shaped fragments. The angle between the two families is about 60°. The planes intersect each other in a line parallel to σ_2. The maximum principal stress σ_1 bisects the acute angle between the planes, and the minimum stress σ_3 bisects the obtuse angle.

If we examine the fractures, we find that they are **shear fractures**: the two sides of the fracture have slid past each other. The sense of shear is such that the acute angles at the edges of the fragments have been pushed inward. Movement is inwards along the σ_1 direction and outward along σ_3.

Figure 10. Typical relationships between stress and fractures in block diagram and stereographic projection. These examples show fractures formed in the gravity regime (σ_1 vertical), but the same angular relationships between the structures and stresses apply in other stress regimes. Top: extension fractures. Middle: conjugate shear fractures. Bottom: distribution of poles to extension and shear fractures on a stereographic projection.

Common types of joint and vein systems

Primary joints in igneous rocks

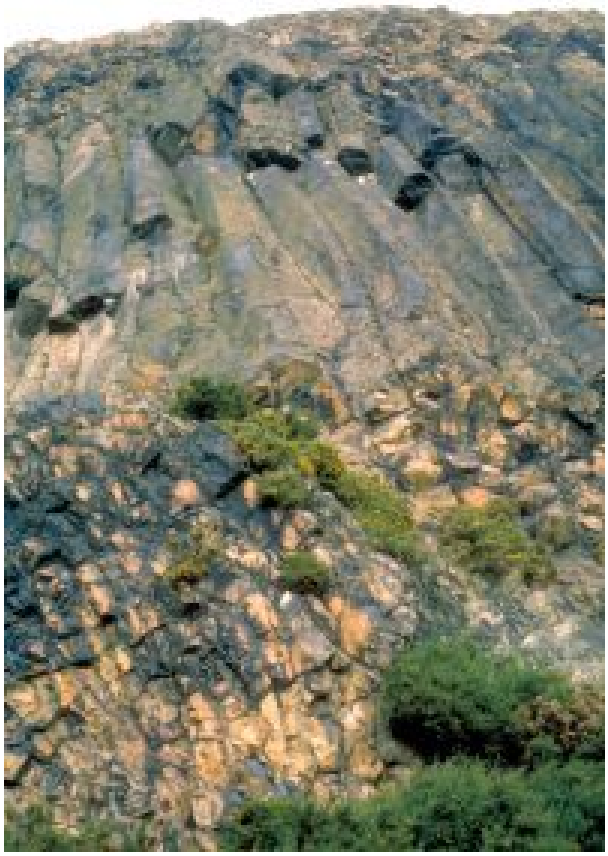

Figure 11. Columnar joints in sill. Salisbury Crags, Edinburgh, Scotland.

Primary joints in igneous rocks are typically the result of contraction during cooling from magmatic temperatures. Most such joints form perpendicular to the surfaces of lava flows or to the contacts of intrusions. In tabular igneous bodies such as lava flows, sills, and dykes, the joints may have a columnar appearance and may show a strikingly regular pattern of polygons, mainly hexagons, in cross-section. It has been shown that for a given amount of contraction, a hexagonal pattern minimizes the work in forming new surfaces.

Joints in the host rock of intrusions

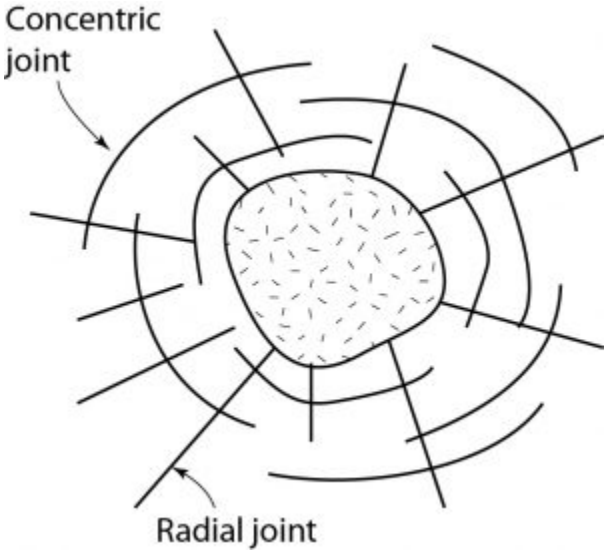

Figure 12. Radial and concentric joints around an intrusion.

Joints are also common *outside* igneous intrusions. Two types are common: **radial** joints and **concentric** joints. These joints are typically the result of extension either during the forceful intrusion of magma or during the subsequent differential cooling of the intrusion.

Joints related to erosion and exhumation

It's common for joint sets to form parallel to the topographic surface in areas that have undergone rapid erosion. These are known as **sheeting** or **sheet joints,** and the process is known as **exfoliation.** These joints are most conspicuous in intrusive igneous rocks like granite, which are otherwise typically isotropic. In extreme cases, granite with many sheet joints may be confused with a bedded sedimentary rock when viewed from a distance!

There are several possible causes of exfoliation.

- In regions where the crust is in horizontal compression, σ_3 is vertical. As overburden is removed by erosion, and the mean stress is reduced, σ_3 becomes negative (tensile). The rock tends to expand upward and does so by forming roughly horizontal joints.
- Secondly, residual stresses may be locked into rocks at the time of formation, particularly during the cooling of intrusions. If tensile stresses are perpendicular to contacts, these may lead to the formation of joints parallel to the contacts when erosion reduces the overall pressure.
- Finally, weathering of igneous rocks leads to significant volume changes, as water is absorbed, and clay minerals form. These volume changes may set up stresses that encourage exfoliation behaviour.

Joints related to faults and shear zones

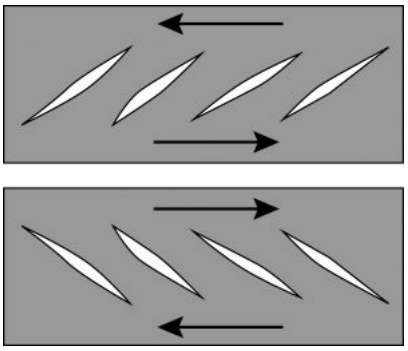

Figure 13. En-echelon joints and veins related to sinistral shear (top) and dextral shear (bottom).

Faults and shear zones are typically associated with high densities of joints and other fractures. One common geometry reflects the distribution of stress in a developing fault zone. Repeated joints or veins are oriented at an angle of about 45° to a developing fault in a configuration called *en echelon* (derived from a diagonal military formation). The joints or veins are formed by extension, and are oriented perpendicular to σ_3.

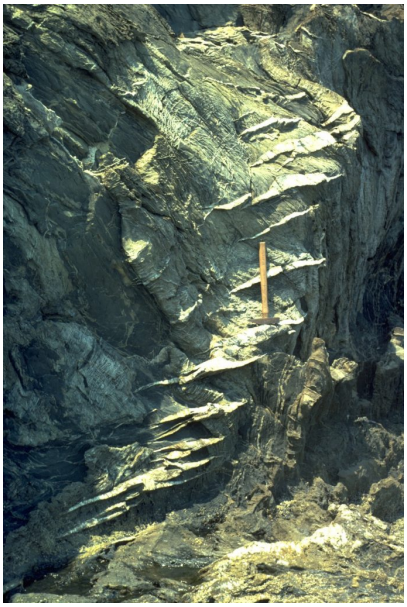

Figure 14. En-echelon quartz veins in schist. Amaliapolis, Greece.

Joints related to folds

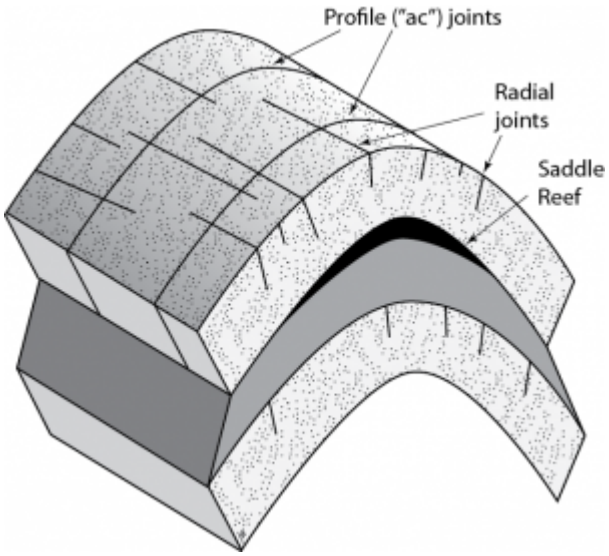

Figure 15. Common configurations of joints and veins related to folds.

In folded layered rocks, particularly sedimentary rocks that were close to the brittle-ductile transition when they were folded, complex joint patterns may be present. Most common are **radial joints** that are parallel to fold hinges and roughly perpendicular to layers. They are most common on the *outside* parts of buckled competent layers, and probably form in response to stretching of the outer arc of the layer during folding.

A second set of joints is sometimes found parallel to the folded layers, occurring particularly at the *inner* surfaces of buckled competent layers. These probably result where the incompetent layers are insufficiently ductile to fill the space in the hinges between competent layers. Veins in this position have been particularly prominent sources of gold in several goldfields, notably in Australia and in Nova Scotia, where they are known as **saddle reef veins.**

A third type of fold-related veins occurs parallel to the **profile plane** of folds. Logically these are called **profile veins** but they are also often called **ac-veins**, from an older terminology for folds, involving three "axes" a, b and c. (What we now call the *fold axis* was axis *b* in this system). Profile joints and veins indicate that a component of extension occurred along the length of the fold hinges.

• Lab 7. Fractures

In this lab, you will meet two new techniques on the stereographic projection that are particularly useful for the analysis of joints and veins. Both involve small circles.

Orientation of veins from multiple boreholes

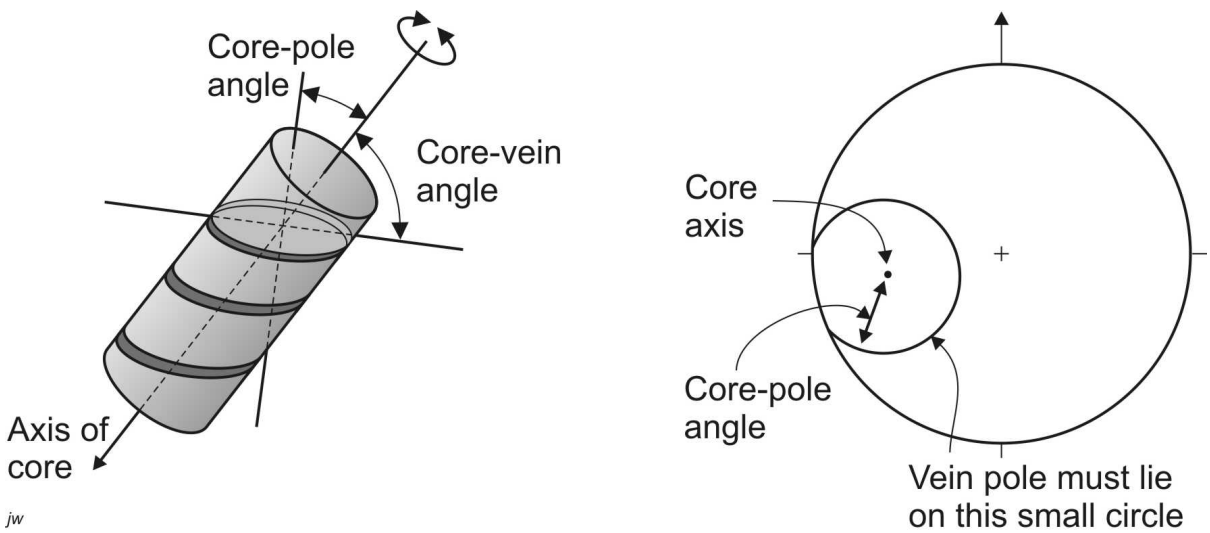

Figure 1. Un-oriented core showing orientations of veins (left) and locus of possible vein poles (right).

Many exploration programs are carried out to determine the location and orientation of buried mineralized veins. Typically, diamond-drill holes will be drilled at various angles into the ground and cores will be recovered, showing the orientation of the veins. Unfortunately, the drilling operation does not allow core to be recovered without rotating it in the drill hole, so a single core does not provide a unique indication of the strike and dip of a vein. All we can determine from a single core is that the pole to a vein must lie on a **small circle** on the stereographic projection (Fig. 1). It turns out that intersecting small circles from 3 cores are necessary to uniquely determine the orientaiton.

Constructing small circles can be complicated. If the cores are horizontal, it is easy, because the Wulff and Schmidt nets have small circles centred on the primitive. However, if the cores are plunging (the more usual case), constructing small circles is more involved. There are two methods. ***Method 1*** depends on a property of the Wulff net, on which all small circles plot as true circles (as shown in Fig. 1) so it is possible to construct them with a plotting compass; however, the centre of the projected circle does not match the axis of the small circle in 3-D, so the centre of the point has to be found first. The process is simple if the small circles do not cross the primitive, but a little more involved if they do, as shown in Figure 2. ***Method 2*** depends on **rotating** the orientations of the two cores to the primitive to construct the small circles there. Once the intersections are found, the rotation is reversed to find the true orientation of the intersections. The second procedure works on either the Wulff or Schmidt net and is explained in detail in Figure 3.

Orientation of a plane from three core intersections: compass method

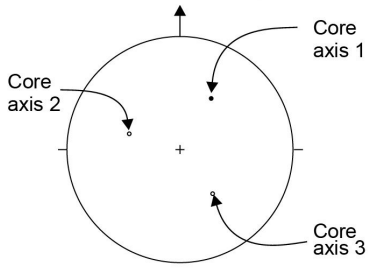

Step 1: Plot 3 core axes

The procedure shown on this page depends on the properties of the true stereographic projection, and must therefore be carried out on the Wullf net

The procedure is simplest when the core-pole angle is less than the plunge of the core axis, as shown on the left, in steps 2-5. If the core-pole angle is larger than the plunge of the core axis, a more complex process is required, as shown in steps 2a-4a.

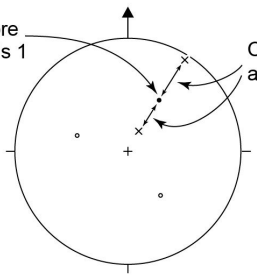

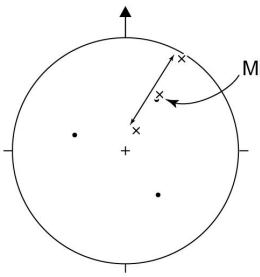

Step 2: Choose one of the core axes. Place it over a straight radius of the net, and measure inwards and outwards an angle *r* equal to the core-pole angle for that core. Mark two points

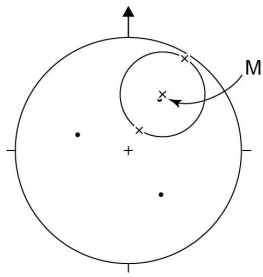

Step 3: Remove the projection from the net and find a point exactly mid-way between the two points marked in step 2. Note that this point will not coincide with the core axis.

Step 4. Using a compass, draw a perfect circle, centred on the mid-point, and passing through the two points marked in step 2

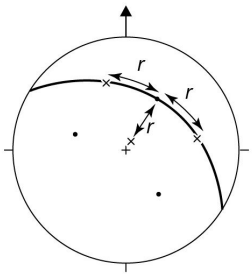

Step 2a. If the plunge of the core axis is less than the core-pole angle *r*, a different strategy is required. Measure inwards from the core axis an angle equal to *r*. Then turn the projection 90° on the net. Count *r* degrees in both directions along this great circle to place two more points.

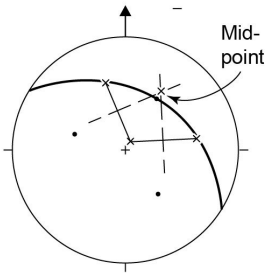

Step 3a. Next, you need to fit a circle through the three points. To do this, connect each of the two side points to the middle one with a line. Then create a perfect bisector to those lines. Mark the mid-point for your circle where the bisectors intersect.

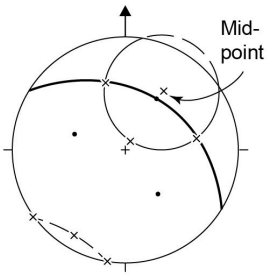

Step 4a. Using a compass, draw a perfect circle, centred on the mid-point, and passing through the three points marked in step 2a. If necessary you can construct the portion of the small circle on the other side of the net using a similar method

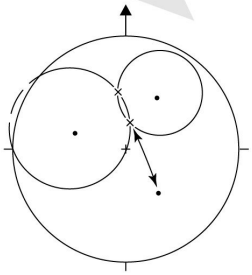

Step 5: Repeat for a second core. The intersections between the two small circles mark mark possible positions for the pole to the vein. In general, only one will make the correct core-pole angle with the third core axis. Find which one is the correct pole by measuring angles along great circles.

jw

Figure 2. Method 1 for orienting a planar surface intersected by three differently-oriented drill holes.

Orientation of a plane from three core intersections: rotation method

Step 1: Plot 3 core axes

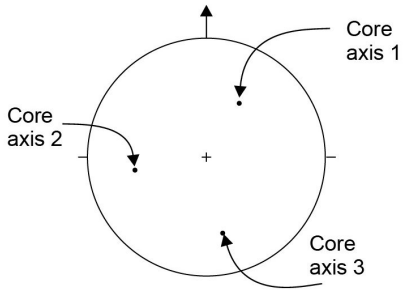

Step 2: Choose 2 axes and draw a great circle through them.

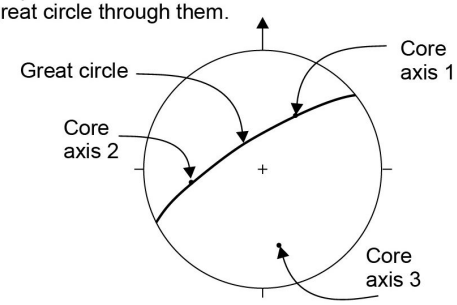

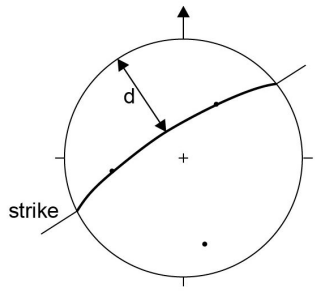

Step 3: Note the dip d of the great circle. This is the angle through which the core axes will have to be rotated to place them on the primitive. Note the strike of the great circle. This will be the rotation axis

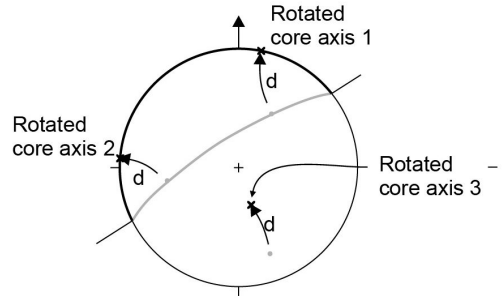

Step 4: 'Rotate' all the core axes until the great circle is horizontal and two of the rotated core axes lie on the primitive. All 3 core axes move d degrees along small circles.

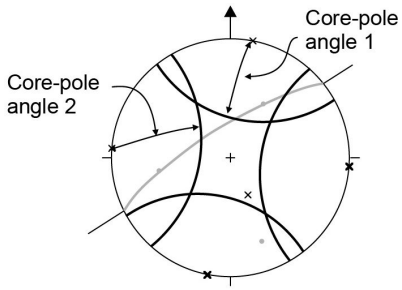

Step 5: Using the net, draw small circles, centred on the two core axes that are on the primitive. The radius of each small circle is the core-pole angle for that core.

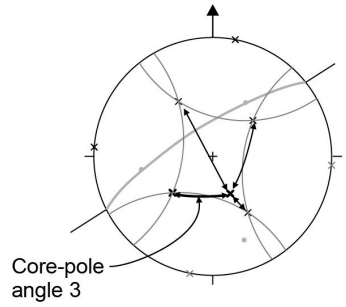

Step 6: The intersections between the small circles mark possible positions for the pole to the vein. In general, only one will make the correct core-pole angle with the third core axis. Find which one is the correct pole by measuring angles along great circles.

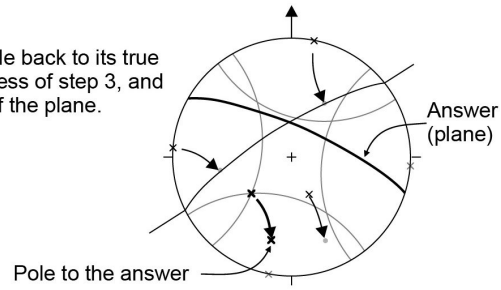

Step 7: 'Rotate' the correct pole back to its true location by reversing the process of step 3, and convert to the strike and dip of the plane.

jw

Figure 3. Method 2 for orienting a planar surface using three differently-oriented drill holes.

Density plots of poles

Sometimes large numbers of joints are measured in a particular area. Geologists may want to know the mean orientation of the joints, or to make statements about the variation in their orientation. Normal arithmetic methods for calculating averages don't work for orientation data, because orientations are vector quantities. (To understand the problem, try finding the average of two trends close to north, 359° and 001°. The arithmetic average, 180° or due south, is obviously nonsense!)

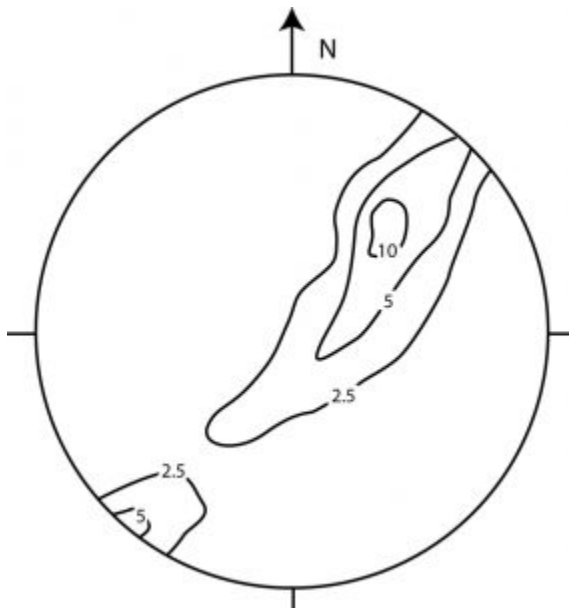

Figure 4. Example of a contoured equal area projection (contours show density of data per 1% area of projection).

It's usually more helpful to start with a contoured plot showing the density of poles on a stereographic projection. Because we are analysing densities of poles, ***it is important to use an* equal-area projection (*Schmidt net*)** for this process.

The first step in any contouring process is to superimpose the data on a grid. For this purpose you can either tape the projection down onto a piece of graph paper or you can draw a grid directly on the projection. For the example in the assignment, a grid has been drawn on a plot of poles.

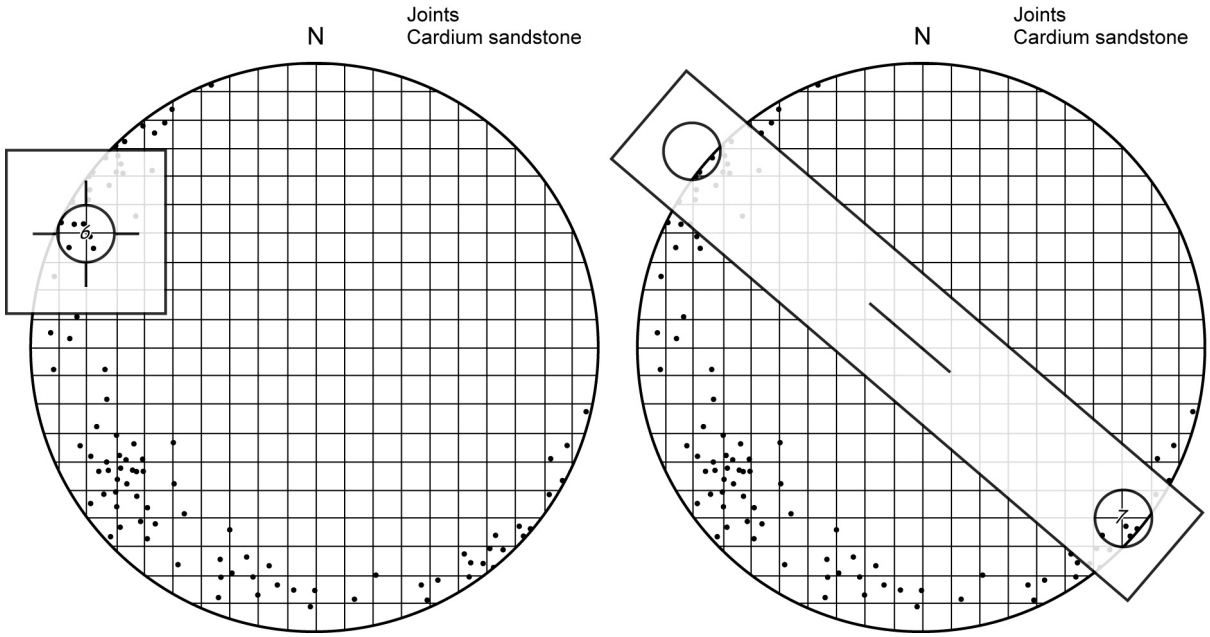

Figure 5. Procedure for counting pole density using a counting circle (left) and a peripheral counter (right).

Next, we need to find how many data points lie in each 1% of the net. To do this, a device called a ***counting circle*** is helpful. It can be a piece of paper with a circular hole, or a piece of tracing paper with a circle drawn on it.

In either case, the diameter of the circle must be exactly one tenth of the diameter of the equal-area net; its area will then be 1% of the net area.

Place the counting circle directly over a grid intersection on the equal area plot. Count the number of poles that fall within the circle. Write this number on the grid intersection. Repeat with all the intersections in the plot.

For intersections that fall near the edge of the plot, part of the counting circle will fall outside the primitive. The points that 'should' be in this part of the counting circle will appear on the opposite side of the net. We therefore use a second device, called a ***peripheral counter***, which has two counting circles, their centres spaced apart by the same distance as the diameter of the net. A slot in the centre of the peripheral counter fits over the thumb tack in the middle of the plot, so as to keep the counter correctly aligned. When one hole is centred over a grid intersection near the primitive, the circle on the opposite side contains the extra points that should be counted.

Finally, make a smooth contour map of the results. As in all contouring, make sure that higher numbers all appear on one side of a contour, and lower numbers on the other. Contours should never branch. In contouring, remember that contour lines that disappear over the primitive should reappear on the opposite side of the net. Number the contour lines in percent, meaning "percent of the data occurring in each 1 % of the plot area".

Assignment

1. A mineral exploration company drilled three diamond drill holes to intersect a vein set in the subsurface. The angles between the axes of the cores and the veins are shown in the following table.

Drill hole #	Trend & plunge of hole	Core-vein angle	Core-pole angle
1	340-70 NW	40	50
2	080-76 NE	65	25
3	210-68 SW	54	36

Calculate the strike and dip of the vein set.

2. You are provided with an equal area projection of 100 poles to conjugate **shear fractures** in the Cadomin Formation from the Alberta foothills. To find the maximum densities of points, it is helpful to construct a contoured plot. A grid has been constructed across the projection to assist with contouring.

   a) First, cut out the centre counter and peripheral counting circles precisely. The counting circles have a diameter exactly 10% of the plot, which means that their area covers 1% of the plot. Use the counting circles to mark densities at the each grid intersection. Contour the resulting densities on the grid. Remember the principles of contouring that you used in the first lab: each contour should separate higher from lower values; make the contours as smooth as possible while honouring the data; contours should never branch. In addition, remember you are really contouring on the surface of a sphere, and the pattern is symmetrical on the lower and upper hemispheres. Therefore, if a contour disappears over the primitive, it should reappear on the opposite side of the projection. When you are done, make a clean copy with selected contours on a separate tracing sheet.

   b) Mark estimated centres, or ***modes***, of the two density clusters. These are *poles* to the typical conjugate shear planes. From these poles, determine the strike and dip of the two planes, and draw the planes as great circles on your plot.

   The maximum principal stress is predicted to bisect the acute angle between the two planes. The minimum principal stress bisects the obtuse angle, and the intermediate stress is parallel to their intersection.

   c) Mark the principal stresses on your contoured projection and determine the plunge and trend of each.

   d) An oil company is interested in flow through extension joints in the Brazeau formation. Predict the orientation of these joints based on your estimates of the directions of the principal stresses.

Lab 7. Question 2. Plot of poles to 100 shear fractures in Cardium Sandstone, Alberta Foothills.

Lab 7. Question 2. Counting Tool

3. *Look at the geological map of Canmore (east half) which shows numerous faults. Notice the band of dark blue Palliser Formation in the region north of Exshaw.

   a) Without using the cross-section, what is the evidence that the Palliser Formation dips to the SW in this area?

   b) Now look at the Palliser Formation on cross-section 1, which extends into the sheet Canmore (west half). Place two sheets of tracing paper so as to cover the cross-section, and trace only the base of the Palliser Formation (DPa) and the faults that offset it. For each of the *named* thrust faults, answer the following questions:

   c) Does the fault place older over younger or younger over older strata?

   d) Estimate the the dip separation of the base of the Palliser formation. Note – if the fault is curved, you can approximate the separation with a series of straight-line measurements with a ruler.

   e) Estimate the throw and the heave. (These are straight line measurements even if the fault is curved.)

4. *Strictly speaking, you have no evidence for the direction of movement on the faults: – it could be exactly parallel to the cross-section or there could be a component of strike-slip movement, in and out of the page. However, it is clear that there has been substantial overall shortening of the rocks in the hanging wall of the lowest, McConnell Thrust. Estimate this shortening in the line of the cross-section, as follows:

a) Measure the total original length l_0 of the segments of the base of the Palliser Formation in the cross-section.

b) Measure the present-day distance l between the easternmost outcrop of the base of the Palliser, and the western edge of the section.

c) Calculate the ***shortening*** in kilometres: $l_0 - l$.

d) Calculate the longitudinal strain as a value of **stretch: s** = l / l_0.

e) Calculate the longitudinal strain as a fractional change in length or **extension**: $e = (l - l_0) / l$

Map. Geology of Canmore (East Half)

Cross-sections. Geology of Canmore (East Half)

K. Faults

Introduction

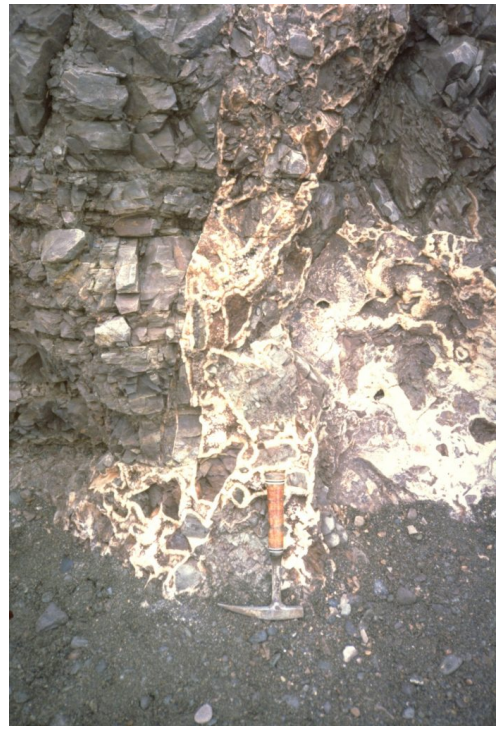

Fractures are known as **faults** if there has been significant displacement of one side relative to the other, parallel to the fracture plane. Faults have had enormous economic impact in the exploration for natural resources. Faults affect the flow of fluids in the Earth's crust, and thereby control the distribution of water, oil and natural gas. Fractured material along a fault plane may form a porous **breccia** (pronounced "bretchya"). Fluid passing through breccia may deposit valuable minerals. Faults are also important to humans because they generate earthquakes.

An extensive terminology has developed around faults, their geometry, and movement (kinematics). It is important to distinguish between **descriptive (geometric)** terms, which tell us about the orientation of a fault and the offset of layers on either side, and **kinematic** terms, which describe the distance and direction of fault movement.

Faults, fault zones, and shear zones

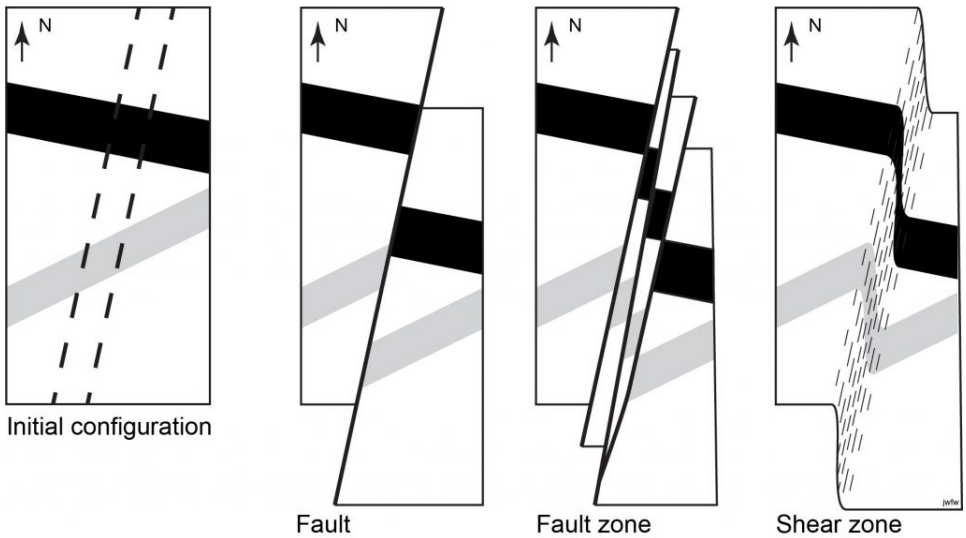

Figure 1. Fault, fault zone, shear zone.

Strictly speaking, a **fault** is a single fracture surface. However, many mapped faults turn out to have multiple fault strands, all roughly parallel, but branching and joining ("anastomosing") along their strike. This type of fault array is

called a **fault zone**. The total offset of the fault zone is distributed across the zone. Each fault in the zone offsets the rocks on either side by a small amount. These add up across the fault zone to a much larger offset.

A related structure is a **shear zone.** A shear zone is the ductile equivalent of a fault zone – a belt of rock across which movement has caused a significant amount of offset between the two sides. However, a shear zone is a **ductile** structure, typically formed at depth where the deformation of the mineral grains is plastic, not brittle. The movement in a shear zone is distributed across the zone, rather than being restricted to discrete brittle faults. It is likely that most faults that deform the upper crust pass at depth into shear zones in the lower crust.

At ***[pb_glossary id="779?]map scale[/pb_glossary]***, faults and shear zones look the same – a line across which older structures are offset. At ***outcrop (mesoscopic)*** or ***microscopic scale*** they look rather different.

The orientation of natural faults often varies and they eventually disappear along strike; however, they do tend to have surfaces that are more planar than other types of geological surfaces, at least over distances of a few kilometres. Faults can be recognized at a variety of scales from centimetre-scale offsets in an individual outcrop to faults that can be traced on the ground for tens to hundreds of kilometres such as the San Andreas Fault.

Fault geometry

Strike and dip

A fault is a planar geologic structure. Like any planar structure, it has an orientation that may be characterized by **strike** and **dip.** For small faults, it may be possible to walk up to an outcrop and measure the orientation with a clinometer. Large faults tend to be poorly exposed, because rocks close to the fault plane are fractured and broken, and therefore are easily weathered. For large faults, the orientation may be more easily determined by drawing structure contours. If the fault is planar, the strike and dip will be constant, and the structure contours will be parallel, straight, and equally spaced. If the fault is curved, then structure contours may show changes in orientation and spacing.

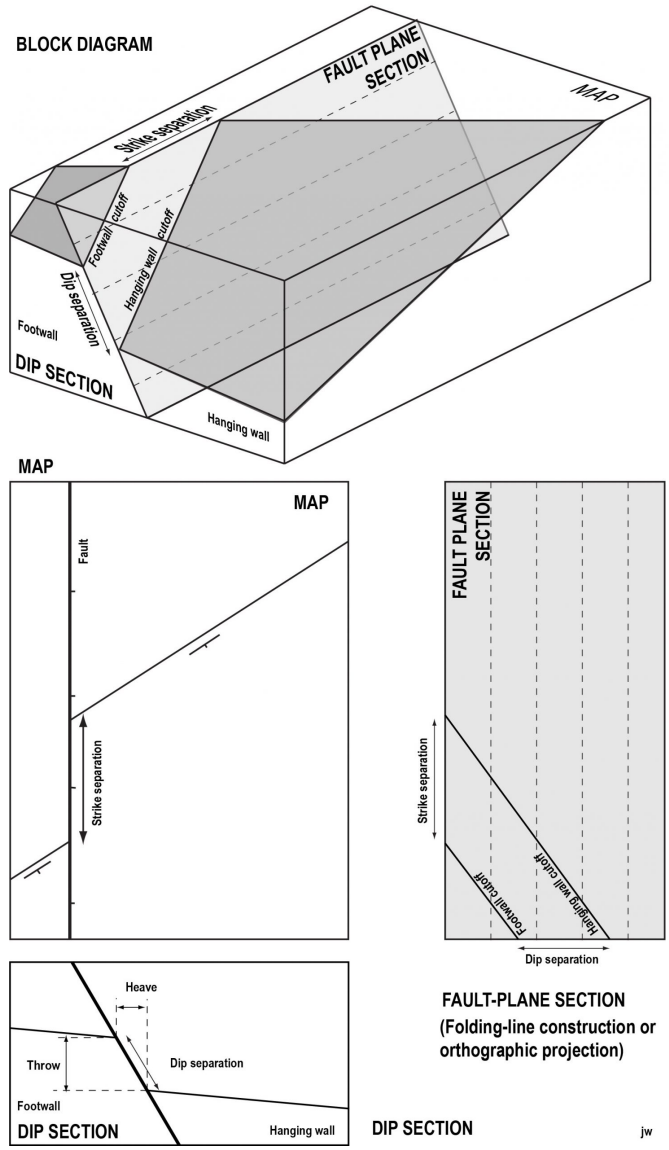

The blocks of rock on either side of a fault plane are the ***walls*** of the fault. If a fault has a dip (other than 90°) then one wall overhangs the other. For example, if a fault dips east, then the east wall must overhang the west wall. The wall located on the down-dip side of the fault is called the **hanging wall.** The wall located to the up-dip side of the fault is called the **footwall**.

If these are not clear, think of a geologist standing in a small cave exactly on a fault plane that dips moderately. The geologist's *feet* will rest naturally on the *footwall*, while the *hanging wall* will *overhang* the geologist's head.

If a fault is vertical, it is not possible to characterize a footwall and a hanging wall. Under those circumstances it is better to use compass directions to identify the walls: e.g. "east wall".

Figure 2. Block diagram of a simple fault offsetting a single surface (dark grey). Below, the same fault is shown as it might appear on a map and in a cross-section parallel to the dip-direction (a dip section). The grey diagram shows a map of the fault plane, known as a fault plane section.

Offset and separation

If a fracture is a fault, there will also be **offsets** of beds or other older surfaces that are cut. On a map or cross-section, the points where the trace of a fault cuts the trace of an older surface are called **cutoff points** (or cut-off points). In three dimensions, the lines where a fault intersects an older surface are called **cutoff lines** (Fig. 3). The distance between the two cutoff lines, for a given surface, is called the **separation** of the surface. In plan view, as seen on a map of a horizontal surface, the distance of offset measured parallel to the strike of the fault is called the **strike separation.** The strike separation can be **sinistral** (also known as **left-lateral**) or it can be **dextral** (also known as **right-lateral).** In cross-section view, parallel to the dip of the fault, the separation is called **dip separation**. If the beds in the hanging wall are

offset below those in the footwall the separation is **normal.** If the beds in the hanging wall are offset above those in the footwall then the separation is **reverse.** The vertical and horizontal components of dip separation were very important in old mining operations, and are known as **throw** and **heave** respectively.

It's important to realize that these measurements of separation are geometric. They tell you little about kinematics. In the diagram below, the arrows on the fault plane show that an infinite number of slip directions is compatible with a given fault separation.

One feature that may be recognized in the field and is a common result of relatively recent fault activity is the development of a **fault scarp**, which is that part of the failure surface exposed by movement of the rock masses. In studies of recent faults (**neotectonics)** the fault scarp may give an indication of separation.

However, over time the high-standing block tends to be levelled by erosion. The surface expression of the scarp is subdued or eliminated and may be of little help in locating ancient faults. Where fault scarps do occur along ancient faults, the direction of slope tends to be determined by which side has the more erosion-resistant rocks, not by the sense of separation on the fault. In fact, locating faults in Precambrian terrains may be quite difficult because rocks affected by faulting tend to be easily eroded. Such faults often occur in low-lying regions occupied by swamps, streams or heavy vegetation.

Fault kinematics: measuring slip

Slip

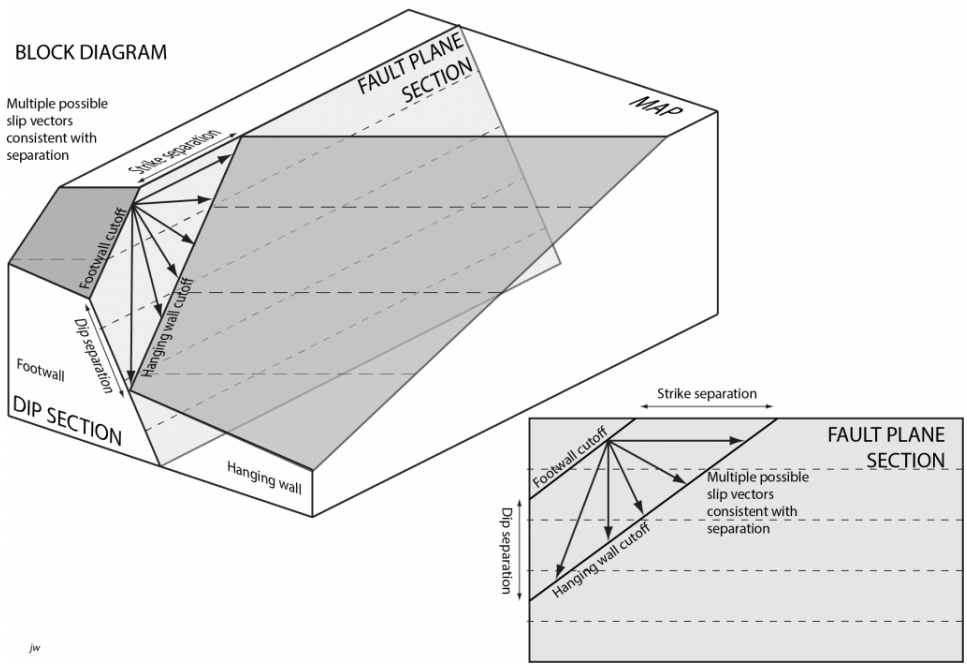

The **slip** is ***a line that lies in the fault plane***; slip represents the distance and direction of movement between the two blocks of rock on either side of the fault. The slip is a **vector** – it has a ***distance*** and ***direction***. The direction of slip may be specified by **trend and plunge**, or by **rake** within the fault plane. When the rake of the slip is close to the *strike* of the fault, the fault is called a **strike-slip fault**. When the rake is near 90°, close to the *dip* of the fault, the fault is a **dip slip fault**.

Figure 3. Fault plane intersecting a bedding surface, producing cutoff lines in the hanging wall and footwall. Multiple possible slip vectors are compatible with the same geometry.

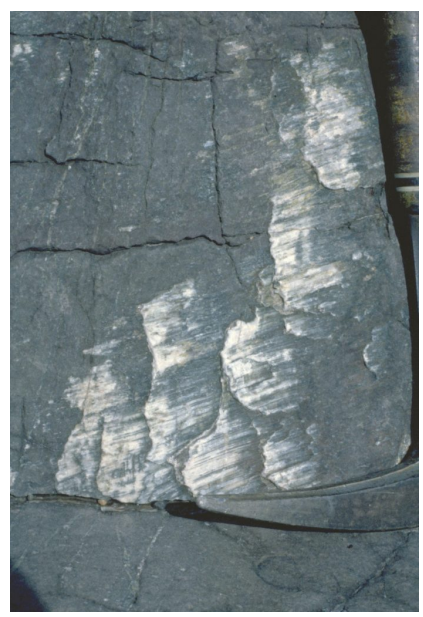

Figure 4. Slickenlines on a fault surface, Arisaig, Nova Scotia.

It is important to understand that ***slip cannot be determined from the separation of a single offset surface***; we need additional information such as **slickenlines** (scratches or fibres on the fault surface) to give us the direction of the slip. Figure 3 illustrates the problem: multiple slip vectors would be consistent with the separations shown by the fault.

Piercing points

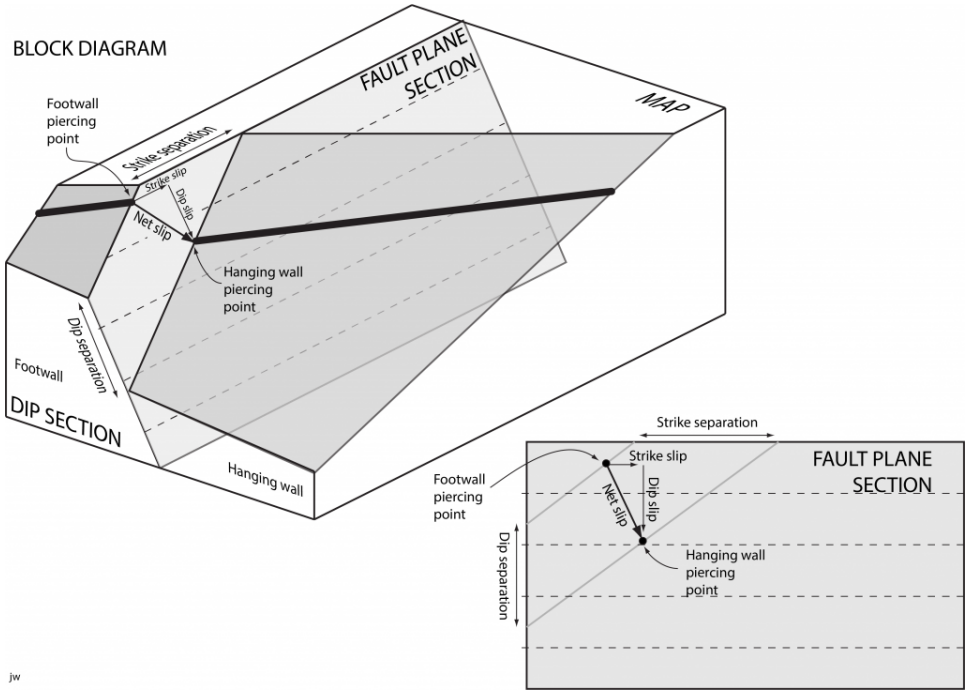

Figure 5. Piercing points on a linear feature uniquely define slip.

If we have a line that is cut and displaced by the fault, we can solve uniquely for the slip vector. The intersection of a line with a fault plane produces a point, called a piercing point. If we can locate the piercing points for the blocks on either side of the fault then we will be able to determine the displacement vector as shown in Figure 5.

The **slip** is *a line that lies in the fault plane*, that represents the distance and direction of movement between the two blocks of rock on either side of the fault. The slip is a **vector** – it has a **distance** and **direction**. The direction of slip may be specified by **trend and plunge**, or by **rake** within the fault plane. When the rake of the slip is close to the *strike* of the fault, the fault is called a **strike-slip fault**. When the rake is near 90°, close to the *dip* of the fault, the fault is a **dip-slip fault**.

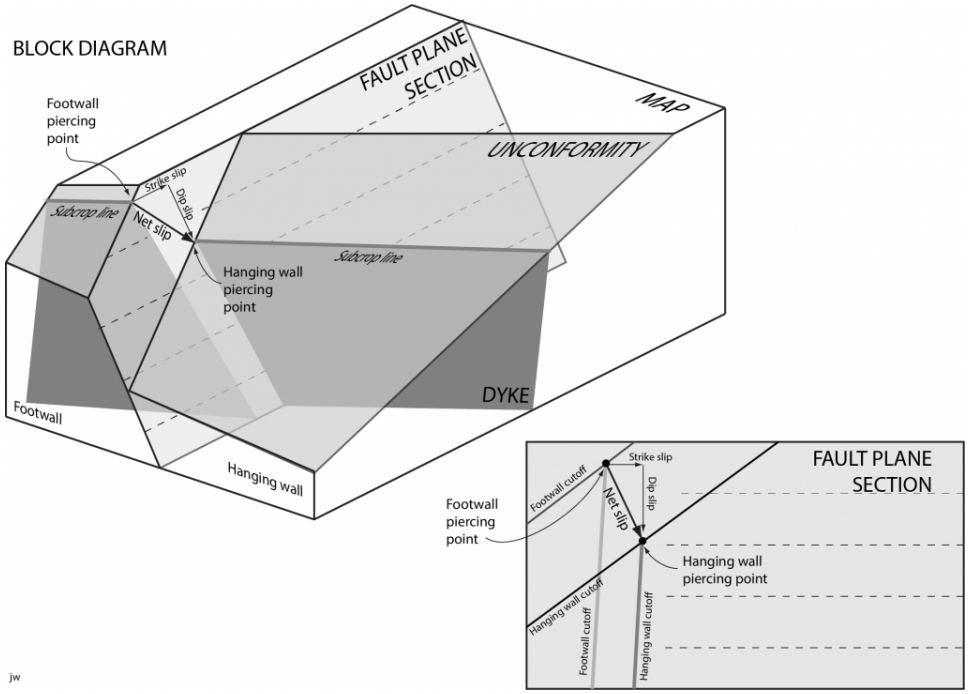

Figure 6. Subcrop line defining slip of a fault.

The question is, what will we use for a line cut by the fault? Recall that two non-parallel planes intersect along a line, and you have your clue. If two planar features (such as veins, unconformities, formation boundaries, or igneous dykes) intersect each other, then their line of intersection may in turn pierce the fault plane. Figure 6 shows an example where an igneous intrusion is truncated by an unconformity at a subcrop line. Displacement along the fault offsets the subcrop line producing piercing points for hanging wall and footwall. A unique vector joins the piercing points, characterizing the fault displacement.

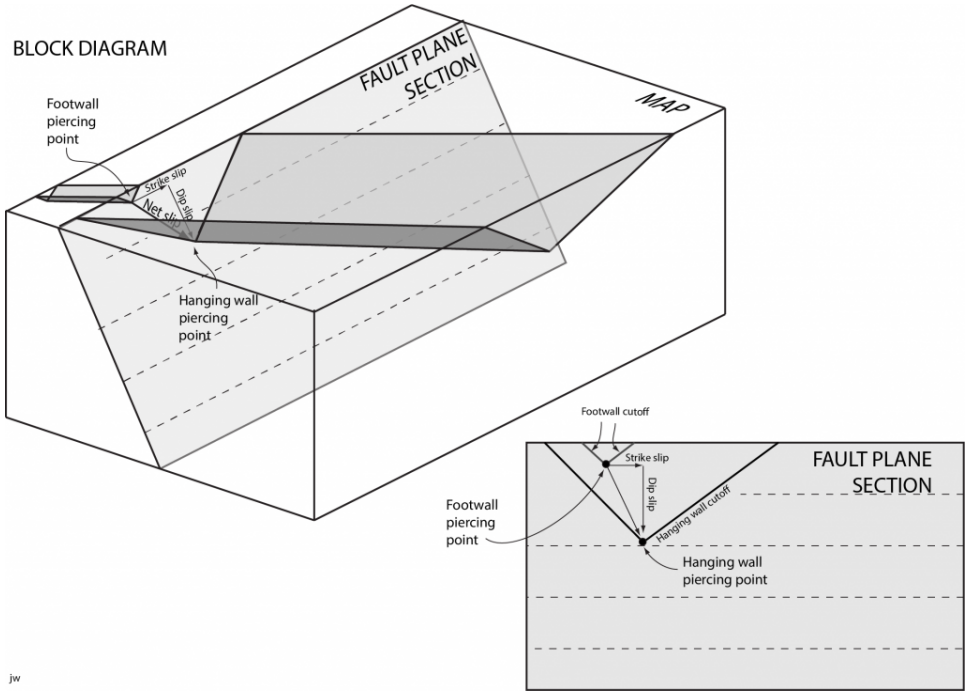

Figure 7. Fold defining slip of a fault.

Fold hinges also make excellent piercing points. Figure 7 shows an example.

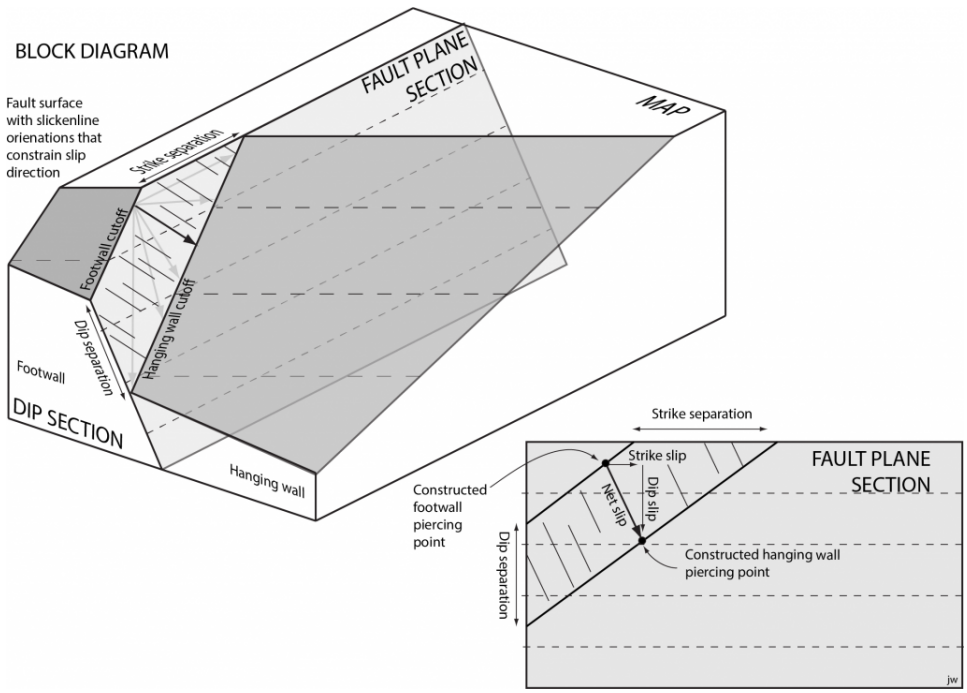

Figure 8 Slickenlines defining slip of a fault.

Figure 8 shows a second circumstance in which the net slip can be calculated. In this example, striations on the fault surface (known as slickenlines) allow the direction of slip to be determined. It is then possible to construct artificial piercing points on cutoff lines at opposite ends of a single slickenline. The amount of slip can be measured between the constructed piercing points.

Components of slip

Once the net slip vector is known, it can be broken down into components. The component of slip parallel to the strike of the fault is the **strike slip.** The strike slip may be characterized as **sinistral** (or **left-lateral**) or **dextral (right-lateral).** The component parallel to the dip of the fault is called the **dip slip.** The dip slip may be characterized as **normal** or **reverse,** depending on whether the hanging wall moved up or down relative to the footwall. If the dip slip is much larger than the strike slip, then the fault is a **dip-slip fault**; the rake of the slip in the fault plane is close to 90°. If the strike slip is much greater, then the fault is a **strike-slip fault;** the rake of the slip is close to zero or 180°. If the dip slip and strike slip are of comparable magnitudes, then the fault is an **oblique-slip fault**.

Fault-plane sections

Most calculations involving fault slip are best carried out on a cross-section that lies in the fault plane. Figures 3, 5, 6, and 7 are each illustrated with a diagram showing a fault-plane cross-section. Most of the significant measurements of separation and slip can be made directly on the fault-plane cross-section. Of course, in general such a cross-section will not be vertical. Special techniques are necessary for the construction of non-vertical cross-sections. A plan view of a dipping geological surface is sometimes called an **orthographic projection** (because features are projected

perpendicular to the surface onto a plane sheet of paper) and sometimes called a **folding line construction** (because we treat the sloping fault plane as if we have folded it around one of its structure contours until it is in the horizontal plane of a table top.) Typically, we begin by placing a sheet of paper with its edge along one of the structure contours on the fault plane. This line becomes the **folding line**. Next, we use a stereographic projection or contours to determine the **rake** of various lines on the fault surface and draw them in.

Sometimes it also helps to draw the projected structure contours as horizontal lines on a fault-plane section, to show elevations above sea level (see fault-plane sections in Figures 3, 5, 6, and 7). The lines are not spaced as they would be on a vertical cross section. If the contour interval is i and the fault plane has dip d, the spacing of the contours on the fault plane section will be:

$$i' = i \,/\, \sin(d)$$

Features of faults in the field

In the description of individual faults, it is generally possible to distinguish a **core zone** from a surrounding **damage zone.**

In the **core**, the rock has been broken up and moved around by fault movement so that the original pieces are separated from their neighbours. In the core zone it is no longer possible to see how the original pieces for faulted rock were fitted together.

In the **damage zone**, the rocks are fractured and may show other deformation features such as folds. However, the movement is not so great as to obliterate earlier structures, and it is at least possible to see how the pieces of damaged rock can be fitted back together.

Fault rocks: fault core

Several names are given to fragmented and other rocks of the fault core.

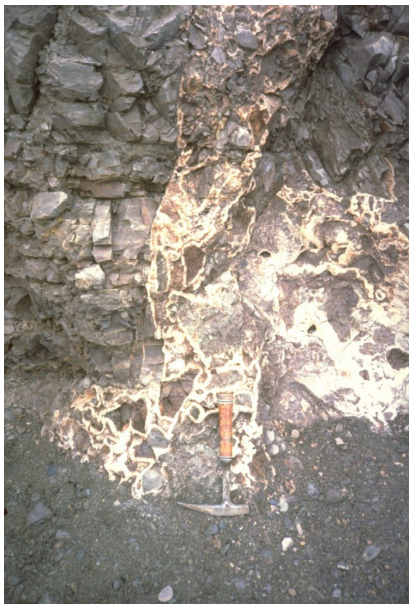

Figure 8. Fault breccia, Guysborough County, Nova Scotia

Breccia is a rock composed of typically angular fragments of the walls of the fault that have been rotated and moved out of their original positions. The fragments in a fault breccia may be huge, or may range down to about 2 mm. The term **microbreccia** may be used for a fine-grained breccia. Although the grain-size limits for breccia and microbreccia are not precisely standardized, it is reasonable to use microbreccia for fragments that are 2-4 mm in diameter (by analogy with the grain size of microconglomerate in sedimentary petrology).

Cataclasite is fragmented material that is sand-size or smaller. Note that neither breccia nor cataclasite typically has a fabric – the fragments are randomly oriented.

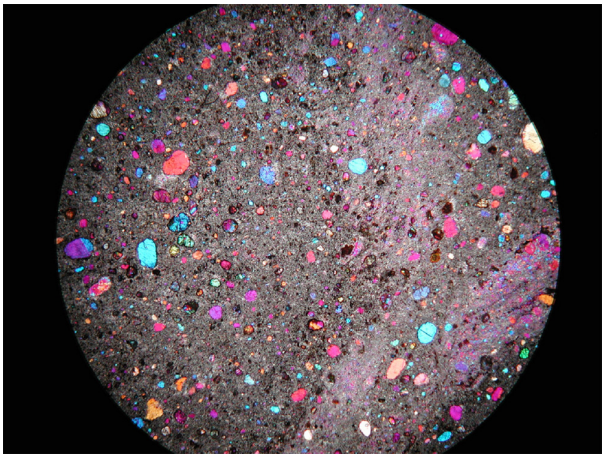

Figure 9. Microscope thin section of cataclasite. Field of view ~1 cm.

Gouge is the name given to clay-rich fault material, typically produced from faulting of fine-grained sediments. Because clay can behave in a ductile manner even under near-surface conditions, gouge can develop some fabric, because the clay particles become smeared into an orientation parallel to the fault plane. Gouge is typically very soft in outcrop. In the subsurface, gouge is very important, as a thick gouge layer may make a fault plane impermeable to fluids, whereas breccia and cataclasite are typically permeable.

[Note on **mylonite:** Mylonite is a name given to fine-grained rock that has formed through ductile shearing and recrystallization in a **shear zone.** Mylonite is distinguished from breccia and cataclasite because it has a strong metamorphic fabric and often shows spectacular crystallographic preferred orientation – CPO – when viewed under the microscope in thin section. Confusion arises because when mylonite was first described in the 19th century, it was thought that the fine grain size resulted from **brittle** fracturing – the word 'mylonite' is derived from a Greek word for milling flour. In the 20th century the study of metals in industrial processes showed that **ductile** deformation could lead to the grain-size reduction seen in mylonites]

Pseudotachylite is material that was melted by heating during fault movement. Pseudotachylite is typically dark and very fine-grained or glassy. It may occur in small dykelets that penetrate the wall rock of the fault. Pseudotachylite takes its name from an old term for a very fluid igneous lava, tachylite. *Pseudo*-tachylite looked the same but had a very different origin.

Deformation adjacent to faults

Riedel shears are small shears that develop in response to stresses in the fault walls during fault propagation and movement. **Synthetic Riedel shears,** or **R-shears,** have an orientation at about 15° to the main fault plane, and display

the same sense of shear as the main fault, as shown in Fig. 10. Less commonly, **antithetic Riedel shears,** or **R'-shears,** are also developed, at about 75° to the fault plane. These have a sense of shear opposite to that of the main fault. The synthetic and antithetic shears form a conjugate set, and therefore can be used to indicate the orientation of the stress axes when they formed.

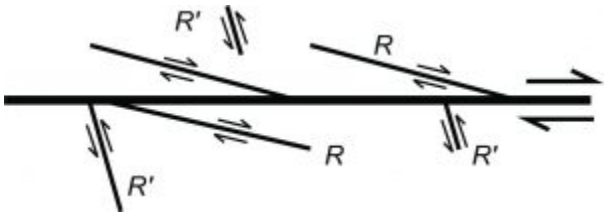

Figure 10. Riedel shears associated with a dextral fault.

Fault-bend folds. If a fault is curved, movement of the fault inevitably causes bending of either the hanging wall or the footwall or both. (If this did not happen, caverns would open up within the Earth as faults moved; lithostatic pressure prevents this from happening.) Fault-bend folds are particularly common in thrust belts like the Canadian Rocky Mountains.

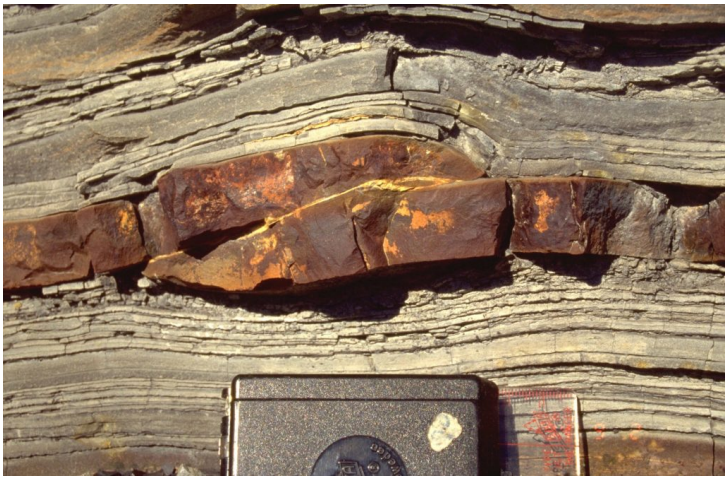

Figure 11. Fault-bend folds above thrust fault in siderite bed, Stellarton, Nova Scotia.

Detachment folds. Sometimes, the amount of slip on a fault varies across the fault surface. Some sections have moved more than others. At the boundary between the sections, deformation in the wall rocks becomes intense, sometimes leading to the formation of **detachment folds.**

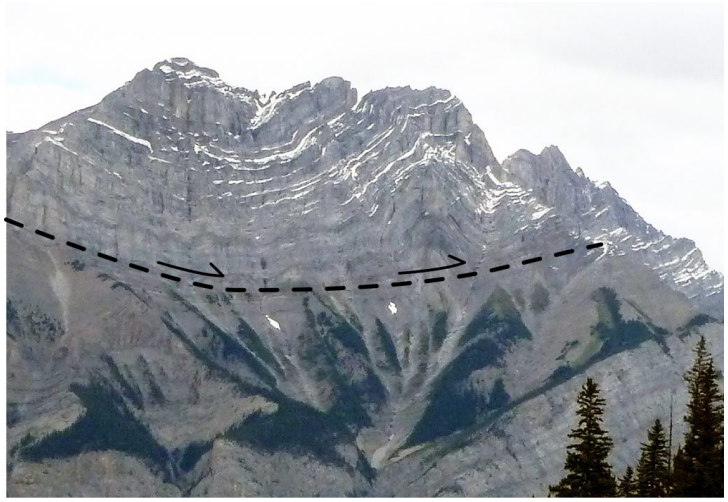

Figure 12. Detachment fold, Mount Rundle.

Drag folds. Sometimes, a fault will 'lock' during its development, and if this happens deformation may be spread through the wall rocks. If conditions are right, this deformation may be ductile and features in the wall rocks may be bent so that they become folded. Such folds are called **drag folds**. Drag folds can closely mimic fault propagation folds (below) that are formed at the tip of a fault as it develops. Many folds formerly categorized as drag folds are now interpreted as fault-propagation folds.

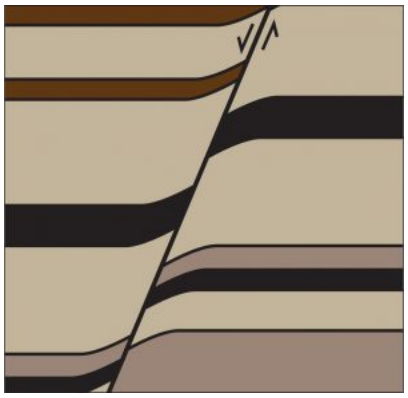

Figure 13. Drag fold.

Fault-propagation folds form as faults develop, and combine some of the features of fault-bend and detachment folds. As a fault develops there will be a **fault tip** at the point separating slipped rock from rock that has not yet slipped. Fault-propagation folds form at this fault tip, and shorten one wall of the fault relative to the other. They are also common in thrust belts like the Rockies.

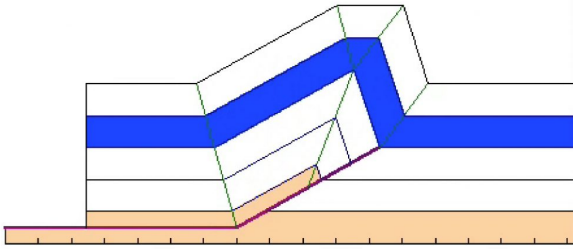

Figure 14. Fault propagation fold (based on a computer simulation by H. Charlesworth).

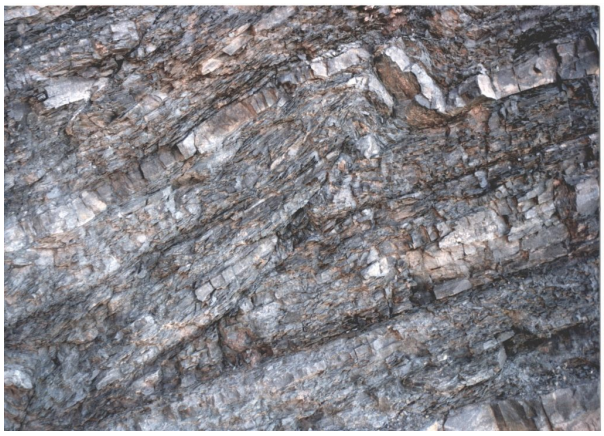

Figure 15. Fault propagation fold, Arisaig, Nova Scotia.

Lab 8. Measuring Fault Slip

In Lab 7 you dealt with fault constructions that involved the separation of surfaces, but not with fault slip. This is because cut-offs for a single plane surface are inadequate to determine the **displacement vector**, or **slip** of a fault. In this lab you will analyse areas where **piercing points** can be located in both the footwall and hanging wall of a fault, allowing the true slip to be determined.

Assignment

1.* Map 1 shows a simple map of a level landscape 500 m above sea level, in which a fault offsets a mafic dyke with a strike separation of 450 m. Slickenlines on the fault trend toward the south and have rake of 060°. Determine the slip of the fault.

   a) *Plot the fault and the dyke as great circles on a stereographic projection. Also plot the slickenline lineation, and the intersection line, where the fault and dyke intersect. Use a small '×' for the linear data.

   b) *Now draw a fault-plane cross-section, viewed from the southwest. This section will show what you would see if you were able to remove the hanging wall block completely, and look directly at the fault face on the footwall. The land surface should be a horizontal line at the top of the section. The cutoff-line of the dyke in the footwall should be shown with its correct rake. Draw a few of the slickenlines, also with their correct rake.

   c) *Now mark, using a dashed line, the cutoff of the dyke in the hanging wall (450 m across strike from its position in the footwall). Draw a line between the two cutoffs, parallel to the slickenline orientation. This is the net slip. Measure the distance of net slip and determine its trend and plunge from the stereographic projection. Say whether the dip-slip component is normal or reverse. Say whether the strike-slip component is sinistral or dextral.

2. Map 2 shows an area in which a thick sequence of conglomerate (circles) unconformably overlies mudstone (white) and coal (black). The area is cut by a major fault running NE-SW approximately. To the east of the fault the coal is not exposed, but three boreholes at A, B, and D encountered the coal at depth. Borehole C did not encounter coal. Your objective is to determine the subsurface structure, so as to show the extent of coal in the subsurface. In addition, you are to define the slip of the fault, using the subcrop of the coal below the unconformity.

Borehole	Elevation of Ground	Depth to Unconformity	Depth to Coal
A	480	180	280
B	513	213	433
C	650	350	absent
D	580	280	310

   a) ***Fault plane***

      i) Draw structure contours on the fault surface itself. Extrapolate contours down to sea level (0 m).

      ii) Determine the strike and dip of the fault.

   b) ***West of the fault*** the coal is exposed

i) Identify the unconformity by labelling it on the map.

ii) What is its orientation?

iii) Draw structure contours on the coal seam (assume that the coal seam is thin relative to the scale of the map, and therefore treat it as a single surface). Terminate the contours where they intersect the fault.

iv) What is the orientation of the coal?

v) Mark the **subcrop** line on the map where the unconformity surface cuts the coal seam.

c) ***East of the fault*** the coal is not visible

i) Identify the unconformity by labelling it on the map.

ii) What is the orientation of the unconformity?

iii) The borehole data allow the elevation of the coal seam to be calculated at three points (A, B & D). Use this information to construct structure contours on the coal seam.

iv) From your contours, determine the strike and dip of the coal east of the fault.

v) Mark the **subcrop** line where the unconformity surface cuts the coal seam.

d) ***Separation:*** Next, investigate the separation of the surfaces that are cut by the fault.

i) Using intersecting contours, mark and label the **cutoff lines** where the fault intersects the coal seam in the footwall and in the hanging wall. Between these two lines is a region where a drillhole would encounter no coal.

ii) Find the difference in elevation between the unconformity in the west and the same unconformity in the east. This is the **vertical separation** of the unconformity at the fault – the vertical distance between a surface and its projected counterpart from the other side of the fault. Because the surface is horizontal, it is also the **throw** (vertical distance between the hanging wall and footwall cutoffs, measured down the dip of the fault plane).

iii) Find the difference in elevation for the coal seam on either side of the fault (the **vertical separation)**. (Note: Because the coal seam is gently dipping, its separation measurements – vertical separation, throw, and heave are all slightly different from the corresponding measurements made on the unconformity, which is horizontal.)

iv) Find the distance measured along the strike of the fault, between equivalent structure contours on the coal seam on either side of the fault. For example you might find the point where the east side 300 contour hits the fault plane, and the point where the 300 contour on the west side hits the fault plane. This is the **strike separation** of the fault. It corresponds to the distance that would appear between the two halves of the coal seam if the land were eroded down to a horizontal surface.

v) Measure the **heave** of the fault at the coal seam, the width of the zone (measured perpendicular to the strike of the fault) between the two cutoff lines.

vi) Superimpose a sheet of tracing paper on the map; on it, shade the area where the coal seam is present below ground level. (*Hint:* To do this, the best argument is as follows. Originally the coal was present under the whole area. Since deposition, coal has been 'removed' in three ways. First, some coal was removed by erosion prior to deposition of the conglomerate, at the unconformity surface; second, coal is missing from the fault heave between the two cutoff lines; third, more coal has been removed by erosion to the present-day topography. Once you have removed all these areas, whatever is left is the area underlain by coal.)

e) ***Fault slip*:** So far, all the measurements you have made concern the separation of various surfaces. Although they would be very useful to an exploration project seeking the location of the coal seam, they do not tell us the actual movement on the fault, the net slip. To determine the net slip, it is necessary to find a unique line which has been offset. There is an identifiable line that has been severed by the fault. This is the line where the unconformity intersects the coal seam, the **subcrop** of the coal seam. This line has been split into two parts by the fault, creating **piercing points** on both walls. It can be used to pin down the true slip.

i) Set up a fault-plane cross-section.

- Use a piece of graph paper to make a fault plane cross-section, using the sea-level contour as a folding line. The trace of the fault on the map is somewhat longer than a normal letter-size sheet of tracing paper, but you will be able to show all the important intersections on a cross-section 25 cm (6.25 km) long, starting at the southern boundary of the map. First, find the point where the sea-level (0 m) contour on the fault plane intersects the south border of the map. Call this point X. Measure 25 cm NE along the contour and mark point Y. Now take a sheet of graph paper and draw a horizontal line 25 cm long, about 5 cm up from the base of the paper, and mark the ends X and Y.
- Next calculate the spacing of contours on the fault plane. If the fault has dip d, the contour spacing on the section will be: $i' = i / \sin(d)$

ii) Add the footwall and hanging wall intersections.

- Place your graph paper with its top edge along the line XY on the map, and mark the places where the footwall and hanging wall cutoff lines have known elevation. Project these points to their correct elevations on the fault-plane section.
- Complete the cross-section by drawing the hanging wall and footwall traces of the unconformity and the coal. Use solid lines to represent the footwall cutoff and dashed lines to represent the hanging wall cutoffs.

iii) Determine the fault slip:

- Identify the piercing points where the subcrop line intersects the fault, in both the hanging wall and footwall. Join the two points with a ***dash-dot*** line representing the **net slip**.
- Measure and record the distance of net slip.
- The component of net slip parallel to the fault strike is the **strike slip**. Draw and label the strike slip on the fault-plane section, and record the distance of strike slip.
- The component down the dip of the fault is the **dip slip**. Draw the dip slip, and label it. Record the amount of dip slip.
- Characterize the fault in words overall, as mainly strike-slip, intermediate (oblique-slip), or dip-slip. Say whether the strike-slip component is sinistral or dextral. Say whether the dip-slip component is normal or reverse.

f) Check the results on a stereographic projection

i) Find the rake of the net slip in the fault plane, by measuring it with a protractor on the fault-plane section.

ii) Plot the fault plane, the orientation of the coal, the cutoff lines, and the net slip on a stereographic projection, and determine the plunge and trend of the net slip.

Answer table for fault measurements, Question 2

Strike and dip of the fault:	
Orientation of the unconformity west of the fault:	
Orientation of the coal seam west of the fault:	
Orientation of the unconformity east of the fault:	
Orientation of the coal seam east of the fault:	
Vertical separation of the unconformity at the fault:	
Vertical separation of the coal seam at the fault:	
Strike separation of the coal seam at the fault:	
Heave of the fault at the coal seam:	
Net slip:	
Characterize the fault slip:	

Lab 8. Map 1.

Lab 8. Map 2.

L. Tectonic Environments of Faulting

Dynamics of faulting

Unlike ductile structures, the formation of fractures can be simulated experimentally using real rock samples subjected to stresses in presses. Figure 1 shows the common relationship between shear fractures and stress. Such fractures are known as **conjugate** shear fractures. Conjugate shear fractures provide one of the few circumstances where structural geologists can make confident dynamic interpretations based on simple field evidence.

Anderson's (1905) theory of faulting starts from some basic facts about stress, and leads to a classification of tectonic environments into **fault regimes.** Anderson noted that the Earth's surface is effectively a plane of zero shear stress – at least as far as structural geologists are concerned. (We can neglect the relatively tiny shear stresses due to the wind and the flow of water.) This means that the Earth's surface closely approximates a **principal plane of stress**, and the pole, or normal, to the Earth's surface must be one of the **principal stresses**. Because the Earth's surface is regionally close to horizontal, this means that over large areas of the Earth's surface, *one of the principal stresses is vertical, and the other two are horizontal.*

Note that this argument strictly applies only at the Earth's surface. Once we descend to lower levels in the lithosphere, the principal stresses can, and do, wander away from their vertical and horizontal orientations.

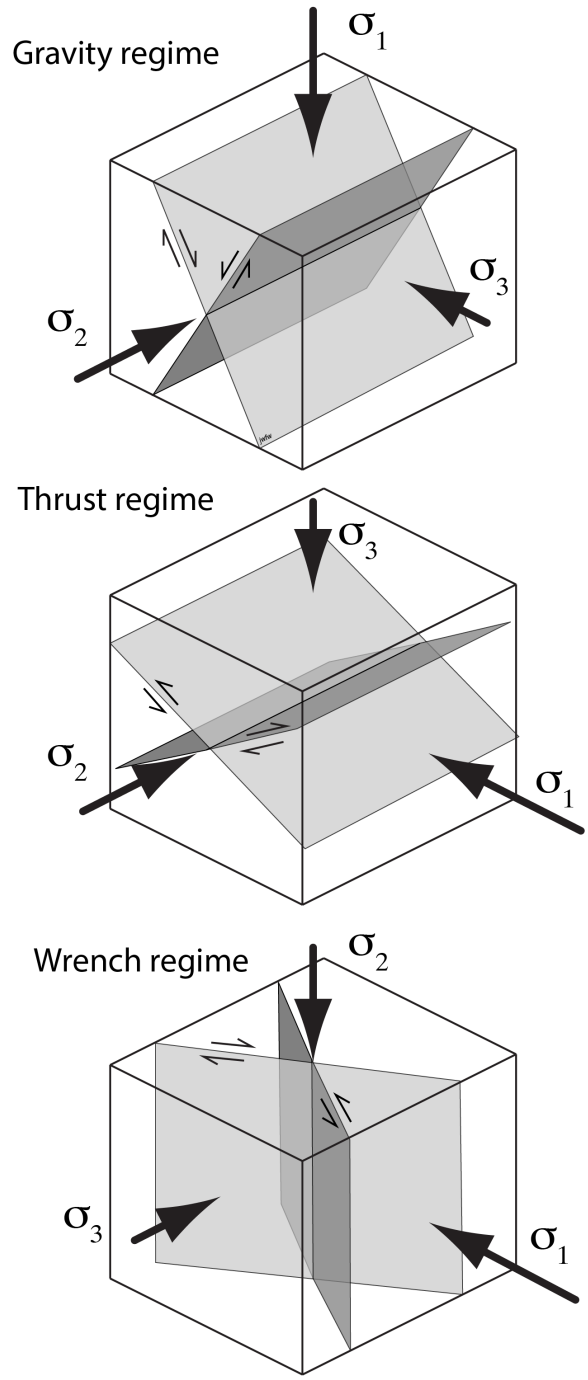

Figure 1. Typical relationships between stress and faults based on Anderson's (1960) analysis of near-surface states of stress.

Based on which principal stress is near-vertical we can classify environments in the Earth's upper crust into the following three categories.

Gravity régime: σ_1 vertical: structure dominated by normal faults.

Thrust régime: σ_3 vertical: structure dominated by thrust faults.

Wrench régime: σ_2 vertical: structure dominated by strike-slip faults.

Rifts and extensional zones: normal faults

Occurrence

Several parts of the Earth's crust are undergoing horizontal extension and crustal thinning at the present day. The best studied examples are probably the Basin and Range province of the western USA, and the East African Rift valley, which extends several thousand kilometres through Africa.

We can find ancient examples too. They are particularly well studied underneath **passive continental margins**, continental margins which are currently not located at a plate boundary. Passive margins mostly evolved from rift valleys similar to the East African Rift, as continents stretched and separated in the past. For this reason we find rift structures buried beneath passive continental margins in many parts of the world. Many of these contain significant petroleum reservoirs. The **Hibernia structure** on Canada's east coast, formed in a rift that developed as the Atlantic opened. Many of the oilfields in the European **North Sea** occupy structures related to the **Viking-Central Graben**, buried beneath younger sedimentary rocks in the North Sea.

Features of normal faults in rifts

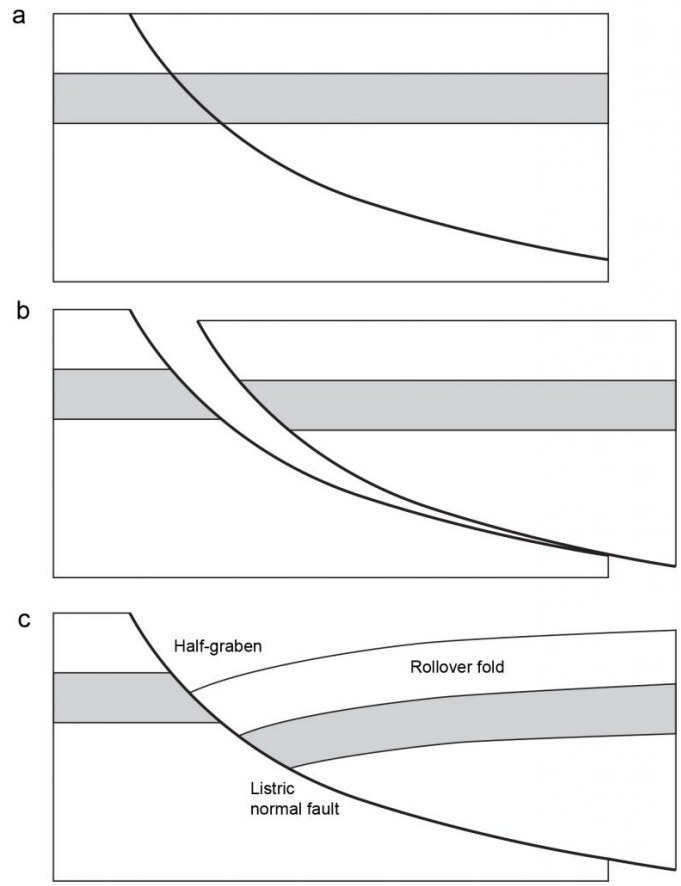

These regions are dominated by normal faults, and in many rifts they have a roughly conjugate geometry: faults dipping towards and away from each other with dips around 60°, at least near the surface. In many cases faults can be shown to flatten at depth, giving them **listric** geometry, though in some cases this is controversial. Some cross-sections of rifts show faults dipping at a constant angle down to a subhorizontal shear zone in the brittle crust at depth.

Listric shape has consequences for the geometry of the walls of faults: one or both walls must distort to maintain *strain compatibility*. Typically, the hanging wall distorts more (because it has a free surface at the top), and displays a characteristic type of fault-bend fold called a **rollover anticline**. Rollover anticlines form important petroleum traps in many passive continental margins.

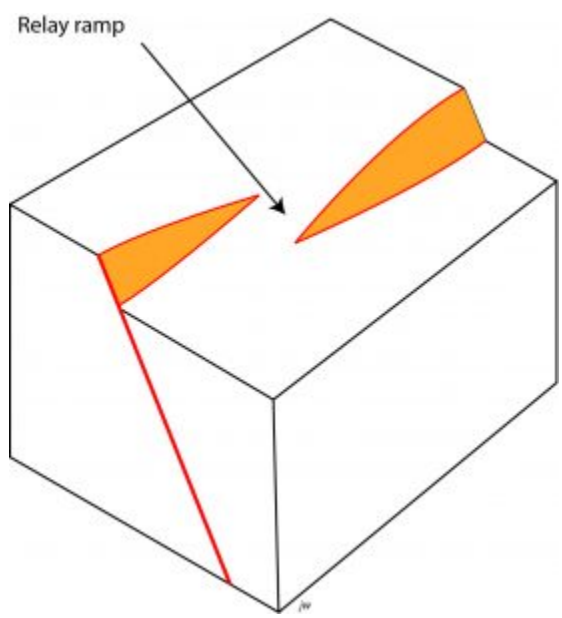

Figure 3. Relay ramp between the tips of two normal faults.

Other factors may lead to folding of the wall rocks. It is common in sedimentary basins for slip to vary across the surface of a fault, so that slip declines at the edges of a mapped fault, to a point where there is no slip at all, called the **tip** of the fault. How is this accommodated in the wall rocks? Typically, slip is transferred to another fault, but if the two faults are not connected, distortion of the wall rocks may produce a **relay ramp** linking the two.

Figure 2. (a) Listric normal fault. (b) Displacement of hanging wall without folding would lead to a large open space. (c) Hanging wall deforms by fault-bed folding to produce a rollover anticline.

Arrays of normal faults

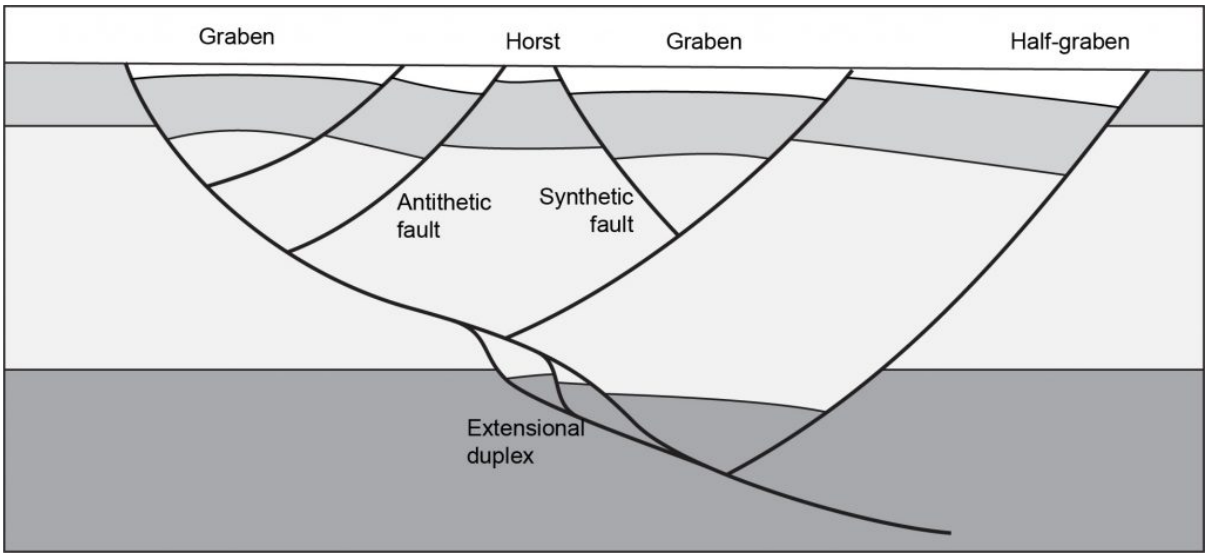

Figure 4. An array of normal faults in a rift.

Normal faults in rifts do not occur in isolation. Often a cross-section through a rift will show dozens or hundreds of normal faults. Special terms are given to features of normal fault arrays.

A **horst** is a block between two normal faults that dip away from each other, in opposite directions. The rocks in a horst stand higher than the rocks on either side.

A **graben** is a block between two normal faults that dip towards each other. The rocks in a graben stand lower than the rocks on either side.

A **half-graben** is a tilted block in a rift zone, that is also dropped down relative to the rocks on either side, but it only has a fault on one side; the other side is typically gently folded.

In many rifts there are a few dominant normal faults with very large offsets. Faults that dip in the same direction are described as **synthetic** to the main faults; faults that dip in the opposite direction are **antithetic**.

Thrust belts

Occurrence

Areas of crustal shortening, dominated by reverse faults, are active at the present day at convergent plate boundaries (*subduction zones*), and in areas of *continental collision*: such as the Himalayas, and Taiwan.

Ancient examples occur in the Rocky Mountains formed in the late Mesozoic and early Cenozoic eras, and the Appalachian Mountains of eastern North America, formed in the Paleozoic era.

In most of these examples folds are intimately associated with thrusts.

In many cases, there is a sedimentary basin, called a **foreland basin**, adjacent to the thrust belt, and it is thought that the weight of the thrust belt has depressed the lithosphere as it formed by *isostasy*. In western Canada, most of the Cretaceous rocks formed in such a basin, including those that we see in the river valley in Edmonton.

Features of single thrust faults

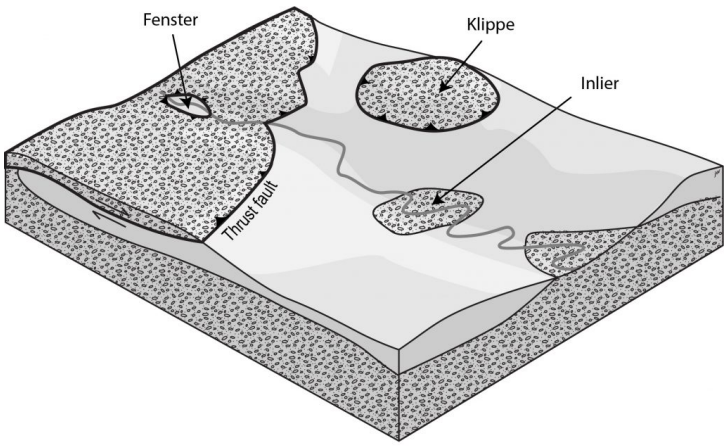

Figure 5. Features of thrust faults in thrust belts.

Geometry: A thrust is any low-angle reverse fault, where low-angle is rather loosely defined. In fact, some thrust faults are sufficiently curved so that portions would technically be normal faults!

Because of their low angle character, thrusts may look like stratigraphic contacts on maps. There may be closed outlines of thrusts at hills and valleys.

- An area of hanging wall entirely surrounded by footwall is called a **klippe.**
- An area of footwall entirely surrounded by hanging wall is called a **fenster** or **tectonic window.**

Thrusts are influenced by stratigraphy. In many instances, the dip is steeper in *competent* rocks like limestone and sandstone, and shallower in *incompetent* rocks like shale and evaporites (rock salt, gypsum, anhydrite).

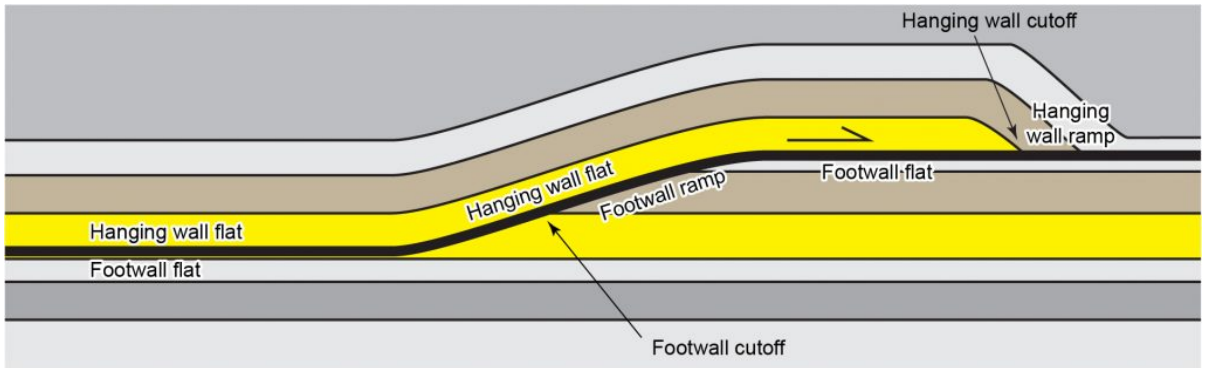

Figure 6. Single thrust fault, showing fault-bend folds developed over ramps and flats.

The steeper portions are **ramps.** They can be recognized on maps and cross-sections because the fault cuts stratigraphic boundaries at a relatively high angle. On ramps we can find cutoff points. Understanding the kinematics of a thrust belt often involves matching footwall and hanging wall cutoffs on the same fault. This process is an important part of checking cross-sections through thrust belts, known as **section balancing**.

The gentler portions are **flats.** They can be recognized on maps and cross-sections because the fault surfaces are almost parallel to the stratigraphic boundaries.

Notice that once a fault has moved, there will be *separation* between the **hanging wall ramps** and the **footwall ramps,** and between the **hanging wall flats** and the **footwall flats.** If fault-bend folding occurs, then the hanging wall flats may acquire steeper dip and the hanging wall ramps may flatten, so this terminology may seem strange! They can still be recognized by the characteristic *cutoff angles* of the strata.

A very extensive flat, where there has been a large amount of movement, is called a **décollement** surface, from a French word meaning 'unstick'. If the hanging wall has moved a long way relative to the footwall (tens of kilometres or more), far enough that the hanging wall rocks were formed in a completely different environment from the footwall, then the hanging wall is described as an **allochthon** (from two Greek words, meaning "other place") and is said to be **allochthonous**. The footwall of such a thrust is called the **autochthon**, and is said to be **authochtonous.**

For example, in Newfoundland there is a complex of thrust sheets known as the **Humber Arm Allochthon** that is composed of Cambrian and Ordovician deep-water sedimentary rocks and ophiolites from the floor of the Iapetus Ocean. It was thrust on top of sedimentary rocks of more or less the same age range that were formed on a continental shelf, and therefore represent a very different environment.

Folds associated with thrust faults

Folds may form in association with thrust faults. A wide variety of fold styles are recognized but we will recognize just three types:

Fault-bend folds: formed where the dip of the fault changes;

Detachment folds: formed where the slip changes, and distortion is accommodated in the hanging wall;

Fault-propagation folds: formed where the dip and the slip change, typically where a fault tip climbs up a ramp during fault-propagation.

In reality there are many variations on these themes. In particular, there is probably a continuous variation between the idealized detachment and fault propagation folds.

Arrays of thrust faults

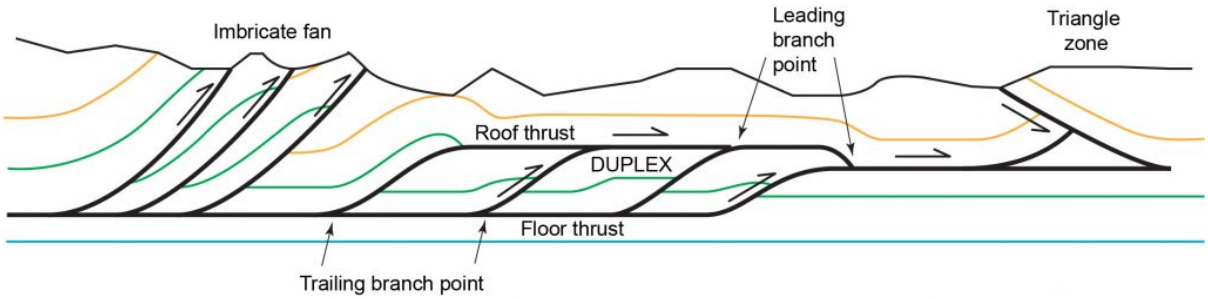

Figure 7. An array of thrust faults in a thrust belt.

Vergence is a useful concept in dealing with arrays of thrusts. The vergence of a structure is the direction in which rocks near the surface have moved relative to rocks deeper down. In some thrust arrays, all the thrusts have the same vergence: that is to say the hanging walls have all been displaced the same way relative to the footwall. Large parts of the Rocky Mountain thrust belt show eastward vergence, for example. The **foreland** is the area towards which most of the thrusts verge: in the Rockies, that is the plains of Alberta. The opposite side of the thrust belt, the side from which most of the thrust sheets appear to come, is called the **hinterland.**

Thrust arrays with similar vergence

Once we start looking at multiple thrusts things can get quite complicated. It is common for multiple listric thrust faults to branch upward from a single flat. This configuration is called an **imbricate fan**. The point where one thrust fault branches from another is called **a branch point.** In an imbricate fan the branch points mark places where one fault branches into two as you follow it towards the foreland. This type of branch point is a **trailing branch point.**

Sometimes imbricate thrust faults merge into flats both upward and downward. Such a configuration is called a **duplex.** The upper flat is a **roof thrust** while the lower flat is the **floor thrust** of the duplex. Like an imbricate fan, the thrusts in a duplex join downwards at trailing branch points. However, they also join upwards at **leading branch points.**

Thrusts with opposing vergence: wedges and triangle zones

Sometimes faults in thrust belts have opposing vergence. A pair of opposed thrusts that meet in the subsurface is called a **tectonic wedge**. If a third thrust cuts off a triangular section of rock, the wedge is called a **triangle zone**. The earliest oil discoveries in the foothills of the Canadian Rockies were found in a triangle zone in the Turner Valley area of southern Alberta.

Strike-slip zones

Occurrence

Some of the Earth's best-known faults are strike-slip faults: the San Andreas in California is one of the best-known and best studied. Other strike-slip faults that have histories of damaging earthquakes include the North Anatolian Fault in Turkey and the Alpine Fault in New Zealand. Strike-slip faults that are also plate boundaries are called **transform faults**.

Characteristics of strike-slip faults and fault zones

Anderson's theory of faulting predicts that strike-slip faults should be characteristic of the **wrench regime**, and that those faults should be near-vertical. Most major strike-slip faults are found to dip steeply, confirming Anderson's prediction. As a result, their traces tend to be very straight lines on geological maps.

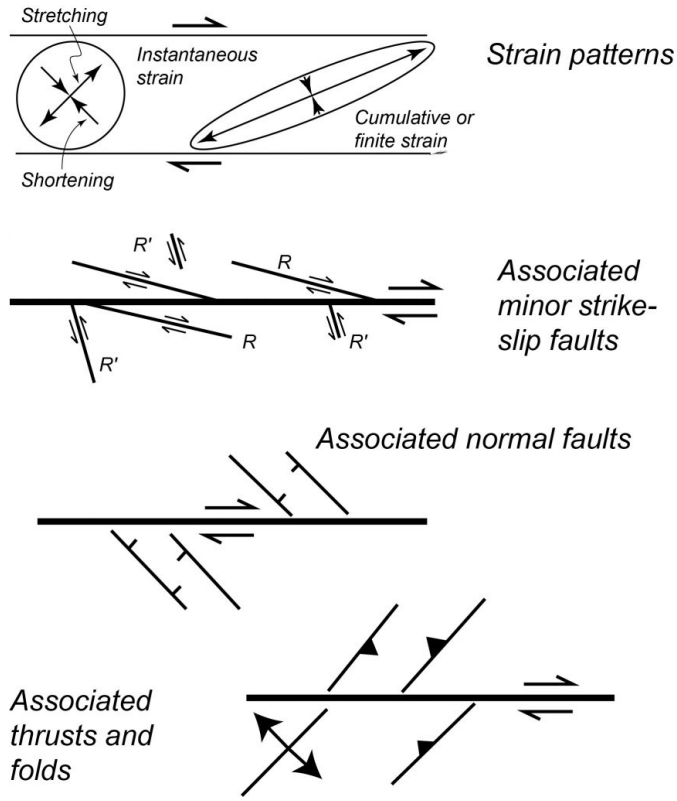

Figure 8. Structures associated with strike-slip faults.

The damage zones around strike-slip faults tend to contain a mixture of structures that we normally associate either with horizontal shortening (as in thrust belts) or with horizontal extension (as in rifts). Cross-sections through strike slip faults tend to be quite confusing, for this reason. The best way to show what's going on in a strike-slip zone is in map view.

In map view, a strike-slip fault zone may be idealized as a zone of simple shear. For the sake of argument we will draw a dextral strike-slip zone. (For a sinistral strike-slip zone everything would be in mirror image.) In a dextral strike-slip a zone, it's possible to show that the most rapid shortening takes place along a line 45° clockwise from the shear-zone boundary, and the most rapid extension takes place along a line 45° counter-clockwise from the shear-zone boundary. For a sinistral strike-slip zone, the opposite senses of rotation apply.

This idealized pattern of strain rates leads to some predictions of how structures will form. We predict that extensional structures like joints, veins, and normal faults, will form perpendicular to the extension direction, and shortening structures like folds, thrust faults, and cleavage planes will develop perpendicular to the shortening direction.

It is also quite common to see subsidiary strike-slip faults, which may include Riedel shears. Dextral **synthetic Riedel shears** would be predicted at about 15° clockwise from our overall dextral strike-slip zone, while sinistral **antithetic Riedel shears** would be about 75° clockwise from the overall direction of dextral strike slip. (Reverse everything for a sinistral zone.)

All these orientations work for fault zones where the overall amount of strain is small. Strike-slip deformation includes a strong component of rotation, so as deformation continues, all the structures will be rotated. One of the challenges in interpreting strike-slip motion is that structures may have rotated out of the orientations in which they formed.

Transtension

The above predictions apply to ideal strike-slip motion. However, many of the most interesting structures in strike-slip zones are formed where there are departures from ideal strike-slip.

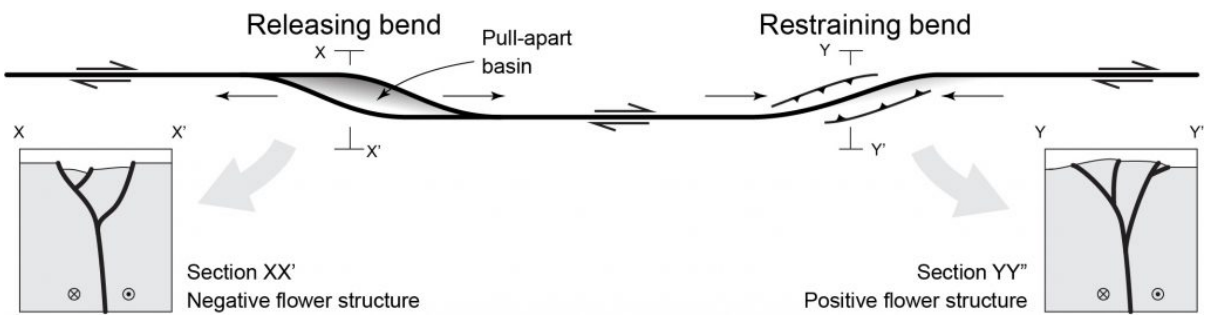

Figure 9. Transtension and transpression at releasing and restraining bends on a dextral strike-slip fault.

For example, a combination of strike-slip motion with extension is called **transtension**. In transtension there is a component of crustal thinning, along with strike slip, so transtension zones tend to subside and form sedimentary basins.

One common environment of transtension is at a **releasing bend** (also known as a r**eleasing stepover)** on a strike-slip fault. If a dextral fault steps to the right, or a sinistral fault steps to the left, the resulting bend is said to be **releasing**, and the rocks adjacent to the fault are affected by transtension.

A releasing bend typically develops a localized, parallelogram-shaped subsiding area called a **pull-apart basin.** In the Los Angeles area, pull-apart basins associated with the San Andreas system host important natural resources of oil and natural gas. In Nova Scotia, the Stellarton Basin, also a pull-apart basin on a dextral strike-slip fault system, was a prolific producer of coal in the 20th century.

In cross-section, pull-apart basins tend to be bounded by families of faults that steepen downwards and merge into a single fault or shear zone at depth. Individual faults may have normal, strike slip, or oblique slip. This type of fault array is called a **negative flower structure**.

Transpression

A combination of strike-slip motion with shortening is called **transpression**. In transpression there is a component of crustal thickening, along with strike slip, so transpression zones tend to form narrow uplifts, ranges of hills or mountains.

One common environment of transpression is at a **restraining bend** (also known as a restraining stepover**)** on a strike-slip fault. If a dextral fault steps to the left, or a sinistral fault steps to the right, the resulting bend is said to be ***restraining***, and the rocks adjacent to the fault are affected by **transpression**.

A restraining bend typically develops a localized uplift**.** Parts of the transverse ranges of California, and the Southern Alps of New Zealand, are associated with transpression at restraining bends along major transform faults.

In cross-section, transpressional ranges tend to be bounded by families of faults that steepen downwards and merge into a single fault or shear zone at depth. Individual faults may have reverse, strike slip, or oblique slip. This type of fault array is called a **positive flower structure**.

Anderson, E. W. 1905. The dynamics of faulting. *Transactions of the Edinburgh Geological Society* **8**, 387-402.

• Lab 9. Field Mapping

Introduction

Geologists in the field often need to be able to record the relationships between a set of outcrops so as to collect the most useful information for geological map construction in the shortest time. Mapping geologists always carry some kind of base map on which to record their observations. For mapping large areas this might be a topographic map at any scale between 1:10,000 and 1:50,000. For a small area it may be a sheet of gridded paper on which the geologist records both geologic and topographic information. ***Recording information directly on the map while in the field is essential***; that way, cross-cutting relationships such as faults, intrusions, and unconformities can be swiftly and directly portrayed on the map. Also, ***you will find out whether you need to collect more evidence for a critical relationship before you leave the field***. Modern methods of surveying, particularly the use of the Global Positioning System (GPS), have greatly assisted map-making at large scale. However, portable GPS units often give errors of 5 m or more in location. Detailed field relationships may still need to be surveyed using tape-and-compass or pace-and-compass methods.

This exercise will take place at a location where you can practise mapping techniques with a variety of rock types and structures. Your instructors or teaching assistants will show you the area to be covered. For this exercise you will need a notebook, a clipboard and a sheet of graph paper, coloured and lead pencils, a compass-clinometer, and your legs! You will also need to be appropriately dressed and equipped for working outdoors. For all geological fieldwork, it is important to carry clothing and equipment appropriate to the range of possible conditions you may encounter.

At the University of Alberta, this lab will take place in the Geoscience Garden, a facility that is set up to enable you to practise mapping techniques with a variety of rock types and structures without leaving campus. Despite its nearby location, you will still need to be prepared for work outdoors. The weather in Edmonton can be unpredictable. You will probably need gloves and you may also need a waterproof coat and footwear. Alternatively, if it is sunny you may need sunscreen and a hat.

Make sure that your compass-clinometer is correctly set for magnetic declination at your location.

The Geological Survey of Canada has a useful declination calculator at:

Magnetic declination calculator: https://geomag.nrcan.gc.ca/calc/mdcal-en.php

For example, in Edmonton AB, Canada, at the beginning of 2020, the declination was 13.8° East

Assignment

The mapping area is large and contains a wide variety of rocks. Your teaching assistants will designate an area for the mapping exercise.

Measure your pace

1. * When mapping, it is helpful to be able to estimate short distances by pacing. A tape measure will set up on to extend 50 m or more through the mapping area. Pace along the tape at least three times to establish the approximate length of your pace. The most convenient method is to count one for each double pace (one-and-two-and-three...). In other words count a pace each time your left foot hits the ground. Pace naturally as you would while walking. Don't stretch or try to pace extra long steps.

   Divide 50 by the average number of paces to get the length of your pace. Round it to a convenient number like $1\frac{1}{2}, 1\frac{1}{3}, 1\frac{2}{3}$, etc., so that you can approximately convert paces to metres in your head (measurements approximated to the nearest 1 m are quite good enough).

   Also, measure the trend of the tape, and if your basemap has topographic features, locate the tape by pacing from one end of it to a topographic feature.

2. * Using the scale of your map, draw a line on the graph paper to represent the tape.

Detailed description of first outcrop

3. Choose one outcrop of sedimentary rock and make a detailed description of the rock type(s) as an entry in your notebook. Give the entry a number. Your description should include grain size, grain shape (if visible), composition (if you can tell), primary structures (bedding, lamination, cross-lamination, etc.), and secondary structures (folds, fractures, fabrics). Points to remember in making good field notes:

   - ***Print your notes so that anyone can read them***;
   - An outcrop may contain more than one type of rock. Make sure that your notes capture the ***variation*** from one lithology to another;
   - The degree of detail will depend on the rock-type. For example, in a conglomerate it's possible to make a very full description of the clasts, whereas in a mudstone you probably won't be able to directly observe the grain shape, sorting, and composition. Don't claim to observe features you can't see!

4. Measure the orientation of any layering you see, and identify the type of layering (lamination, bedding, gneissic banding, etc.
5. Make a diagram of a any evidence that tells you whether the beds are upright or overturned. Points to remember in making a good field diagram:

   - Draw what you actually observe: it's better to draw a small part of the rock well rather than a large part showing what you think you should see;
   - Your diagram does not have to be artistic. In the field you can take a photo to supplement your diagram, but..
   - Your diagram must have labels to indicate what is represented. (You can't include these on a photo, so even if you have a camera, making a labelled diagram is still important.)
   - Make sure you include an approximate scale bar;
   - Include an indication of the orientation of the view, that shows whether you are looking at a plan or a cross-section.

6. Locate the outcrop on the map; if necessary, draw its outline at approximately the right size and shape. Lightly

shade the outcrop with a colour. Mark a strike-and-dip symbol in ***approximately*** the right orientation beside the outcrop. Try to place the symbol ***along strike*** from the outcrop it describes.

Map observations

7. Locate and describe the other outcrops in the designated area of the garden. Number your notebook entries and mark the locations on the map. When the rock types are similar, your descriptions can be brief; you need only describe major differences. However, you should try to measure at least one strike and dip at each outcrop. In the course of mapping you may encounter folds or faults; measure the orientations of these structures.
8. You will encounter a variety of rock types. Make sure you make a full description of each new rock type in your notebook. Try to group the rocks you observe into *formations*. Give each new formation a distinct colour, and build a legend to the colours on a spare part of the map or in your notes.

Interpreting boundaries

9. As you encounter differences between rock types, try to mark where boundaries might be using dashed lines. Remember, boundaries between sedimentary rock units tend to be parallel to the strike. After you have decided where boundaries are, very lightly shade the area where you think each formation is present between the observable outcrops.

   Do not leave the field area until your map shows an interpretation of the geology throughout the are, with clear interpreted boundaries between units. ***You can judge the effect of topography much better in the field than in the lab, so complete the map in the field***.

   Your map must be approved by an instructor or teaching assistant ***before you leave the field***.

After leaving the field

10. On your return to the lab, make a good copy on tracing paper. Mark symbols for the strike and dip of bedding, and any other structures, this time by measuring them accurately. If you cannot place the symbol exactly on the outcrop without making the map confusing, offset it slightly to the side, shifting it in the direction of its own strike or trend.
11. If you encountered a fault or faults, use your observations at a fault to determine the approximate **slip**, using the same method you used in Lab 8. If you think the area contains a fold, determine the orientation of the **fold axis** and **axial surface**, using the same method you used in Lab 6.

Lab 9. Base map

• Lab 10. Fold and Thrust Belts

Introduction

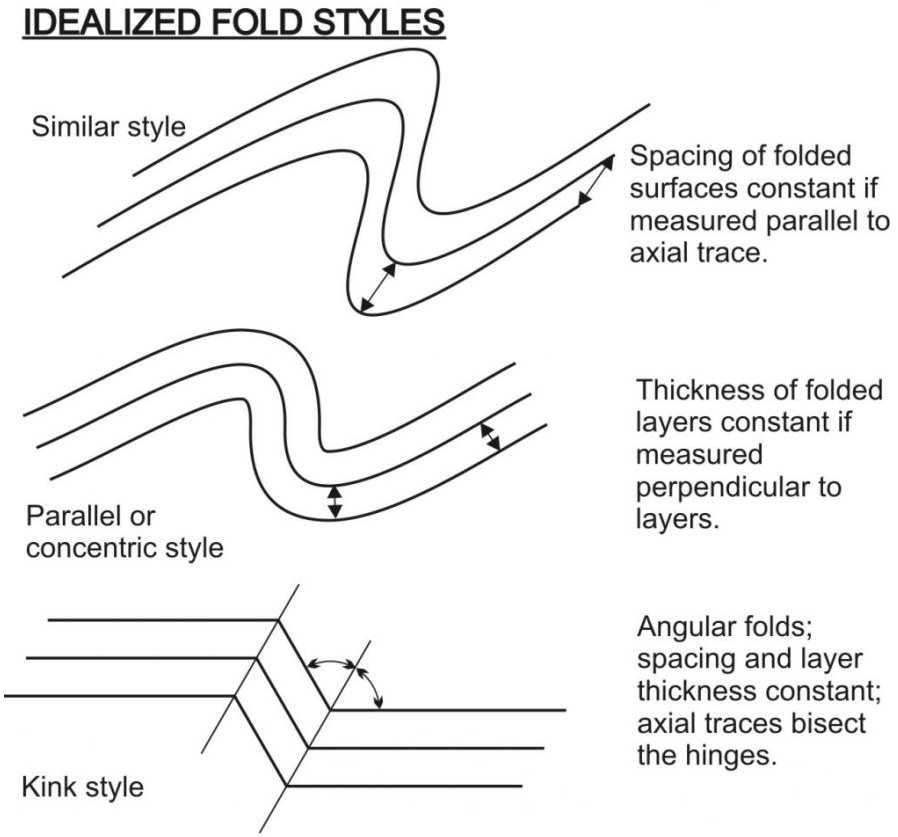

Figure 1. Diagrams illustrating idealized characteristics of some common fold styles.

The Foothills, Front Ranges and Main Ranges of the Canadian Cordillera are one of the world's best described fold and thrust belts, in which sedimentary strata have been shortened by hundreds of kilometres while remaining at low temperature and showing, at most, low grade metamorphism. Other examples of fold and thrust belts include the Appalachian Valley and Ridge province the eastern U.S., the Jura Mountains in the Swiss Alps, and the Moine Thrust zone in NW Scotland. Many of these belts contain substantial reservoirs of oil and natural gas in structural traps, and therefore considerable effort has gone into understanding their geometry and kinematics.

Because of the relatively low temperatures at which the rocks were deformed, there are strong contrasts between competent lithologies (typically limestones and sandstones) and incompetent lithologies (typically shales and evaporites). As a result, faults tend to follow **ramp–flat** trajectories through the stratigraphy, and most folds are related to variations in the slip or dip of faults (or both). Also, competent lithologies tend to be translated large distances without large amounts of internal distortion, except at the hinges of folds. Therefore, fold and thrust belts often show layers that maintain their original thicknesses; folds of this style are called **parallel** folds (Fig. 1). These properties are helpful in the construction of cross-sections, especially in areas where the sheer number of faults and folds make conventional structure contouring difficult.

Techniques for folds in profile

In the first part of this lab, you will explore two techniques for constructing cross-sections through subhorizontal folds that are useful in preliminary work on thrust-related folds.

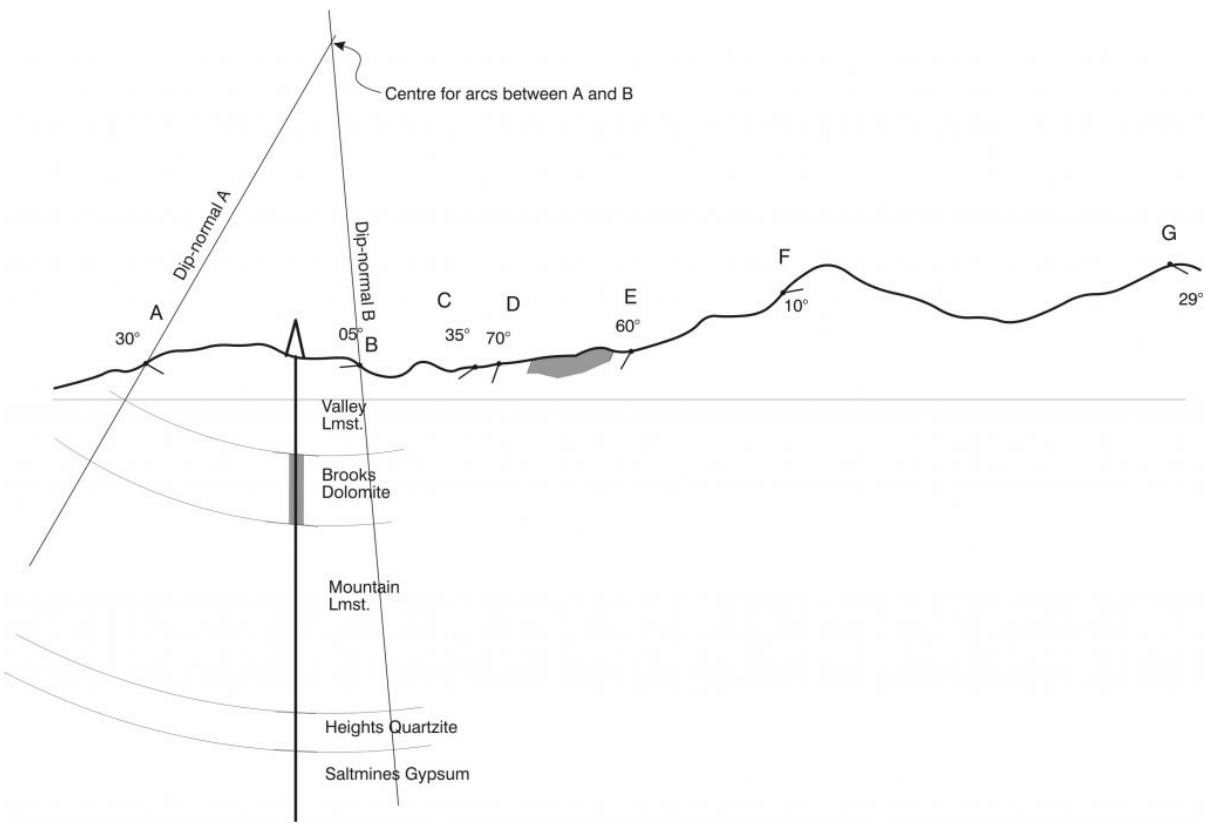

Figure 2. Busk construction, step 1.

Parallel folds are also sometimes called concentric folds, because the curved arcs are parallel, and are centred on common centres. When a stack of layers exhibits this special geometry, it is possible to make predictions of the continuation of structures at depth that assist with cross-section construction. We will use the **Busk** or **Arc**construction to reconstruct the folds. This construction assumes folds are cylindrical and horizontal folds and the layers have ***concentric*** geometry. The first few steps in this technique are illustrated in Figures 2 and 3. There is also a helpful tutorial on the worldwide web at the website of Steven Dutch (University of Wisconsin):

- Arc method: https://stevedutch.net/Structge/SL161ArcMethod.htm

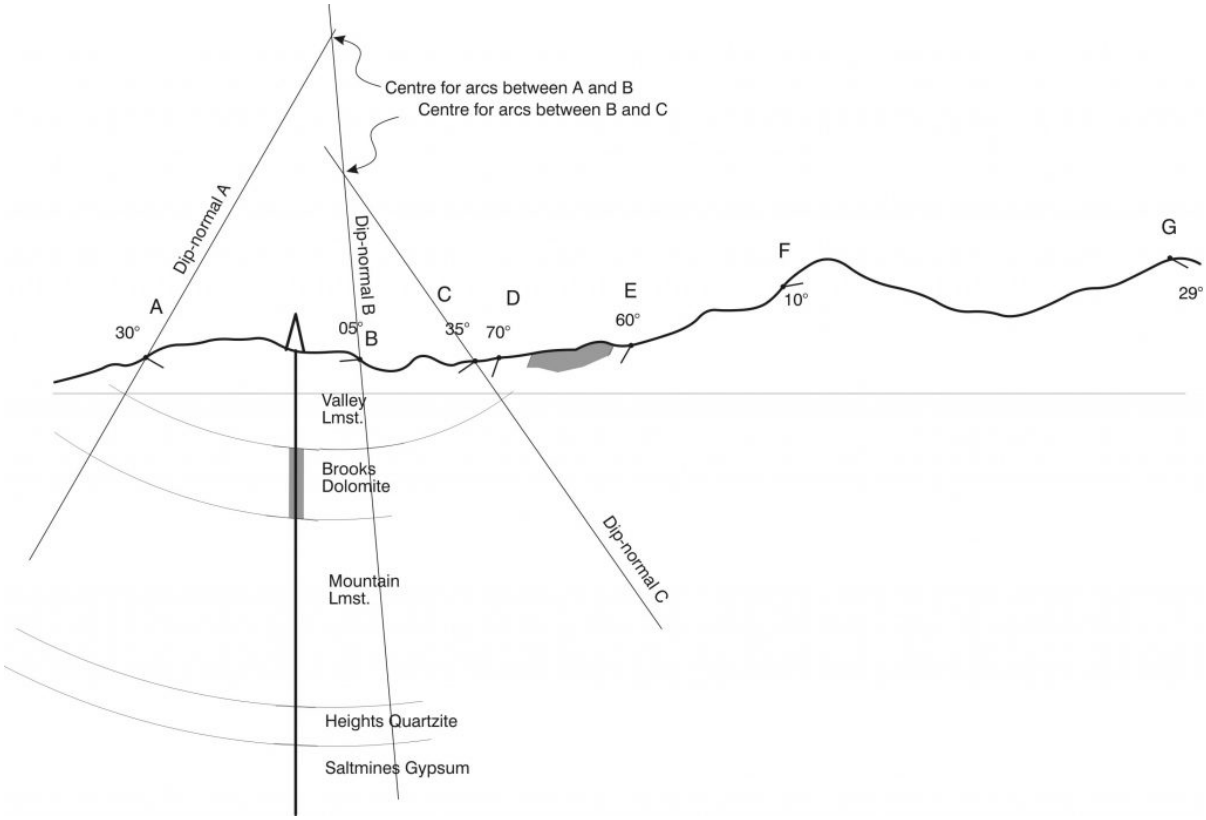

Figure 3. Busk construction, step 2.

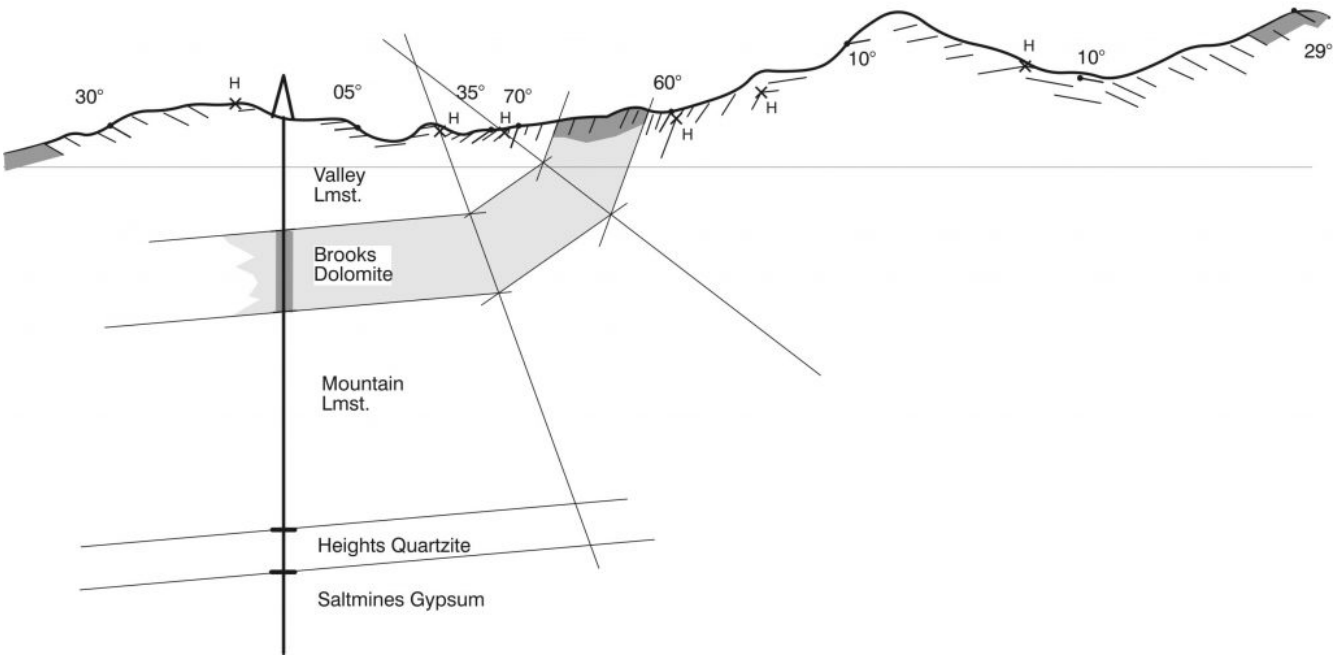

Figure 5. Kink construction, step 2.

In some fold and thrust belts, it has been shown that instead of displaying smooth arcs like those postulated in the Busk construction, folds display straight limbs and angular hinges, like kink folds. This observation leads to the **kink construction**, in which folds are assumed to have straight limbs and angular hinges. Because beds have the same thickness on opposite limbs of each fold, the ***axial surfaces exactly bisect the inter-limb angles***. In the kink construction, rounded fold hinges are approximated by multiple angular folds. Although kink folds depart from parallel geometry at the hinges, these hinge regions are very narrow; as a result, sometimes the kink and Busk constructions give rather similar results. First steps in the construction are illustrated in Figures 4 and 5. There is also a helpful tutorial on the worldwide web at the website of Steven Dutch (University of Wisconsin). Note, however, that the tutorial makes different assumptions about the locations of fold hinges, compared with the exercise in the assignment, where fold hinges are explicitly located.

- Kink Method: stevedutch.net/...uctge/SL162KinkMethod.htm

Assignment

1. *Busk construction for parallel folds in profile cross-section

   You are provided with a cross-section through an area of horizontal cylindrical folds, with subsurface information from a single borehole. The scale is 1:10,000, without vertical exaggeration. Dip measurements are shown at intervals at ground level. Make a cross-section using the Busk, or arc construction.

   - To execute the Busk construction, draw a line perpendicular to the dip at each point where the dip was measured. (Use a protractor and the numerical value of dip from the section.) These lines are called dip normals. Give them letters A, B, C, etc.
   - Find a place where there is stratigraphic information located between two adjacent dip normals e.g. between A and B. Use a compass with its point placed on the intersection of the bedding normals to extend the stratigraphic boundaries as far as those normals.
   - Continue with the next pair of dip normals, using a compass to extend the boundaries, until the section is complete. You may assume that the strata beyond the right-hand end of the section dip at a constant 29°.
   - The borehole is extended and encounters the base of the Saltmines Gypsum, which is 450 m thick. Add the base of the Gypsum to the cross section. Notice how the assumption of parallel folding breaks down at depth. (You may find it easiest to start at both ends of the section, measuring the 450 m of gypsum perpendicular to bedding in each case, and working toward the 'difficult' part in the centre.) Why would you expect the gypsum to behave differently?

Lab 10. Question 1. Busk Construction

2. *Kink construction for angular folds in profile cross-section

You are provided a second cross section that shows some additional information in the area of the previous exercise. A reconnaissance traverse has shown that dip domains are separated by angular folds. The hinges of these folds are marked 'H' with a small x symbol. The new traverse also detected the presence of Brooks Dolomite at both extreme ends of the section.

- At each fold hinge, construct an axial trace that bisects the bedding dips on either side. the easiest way to do this is to add the two dips, and divide by 2; this gives the angle *from vertical* of the bisector. (Be careful if the dips are in opposite directions; you will need to count one as negative and the other as positive.)
- Then draw the stratigraphic boundaries on either side of the axial trace; you should find that the thickness of each unit is unchanged as it crosses the fold. Complete the cross-section as before. Make sure you add the base of the Gypsum as before.

Lab 10. Question 2. Kink Construction

3. Thrust belt cross-section

Map 1 represents a faulted and folded area in a thrust belt. Using the relationships between outcrop shape and topography, structure contours, and fault-bedding intersection lines (cut-off lines), your objective is to determine the structure of the area and construct an accurate cross-section along the marked line.

a) Preliminary examination of the map

Look at the outcrop pattern. Both the stratigraphic units and the faults generally have sinuous outcrop patterns that roughly follow contours in parts of the map, suggesting that in these areas both the faults and the stratigraphic units mostly have gentle dips. The repetition of stratigraphic units suggest a dipping fault has caused repetition of stratigraphy. The patterns of faults and outcrops on either side of the main valleys are rough mirror images of each other, suggesting that the valleys have been eroded through structures that are now exposed in both valley sides. Any thrust belt map has a lot of surfaces. Identify the major stratigraphic boundaries and faults with colours as you have done in previous maps. Use red for faults, blues, greens and browns for stratigraphic surfaces.

b) Cut-off lines

A useful first step is to identify cut-off points, where faults intersect stratigraphic units, and connect them, where possible, to draw cut-off lines. Remember that for each surface cut by a fault, there will be a hanging wall cut-off line and a footwall cut-off line. You may notice that corresponding cut-off points have similar elevations on each side of the main valleys. This suggests that the cut-off lines are almost horizontal. Draw possible cut-off lines on the map.

c) Structure contours

Now try to draw structure contours on the dipping surfaces. Note that, because we are in a thrust belt, that surfaces may be repeated, so you may have more than one set of contours on the same surface.

Try to use the minimum number of lines to build the cross-section; however if your map becomes cluttered and difficult to understand, you may wish to use tracing paper for some of the contour sets. Make sure you record the position of the corners of the base map on your tracing paper so that it can easily be located, but *do not attempt to trace all the detail from the map onto your tracing paper*.

d) Cross-section

Project all these lines onto the cross section and complete the most reasonable hypothesis you can for the overall structure on the cross section. Except where you have direct evidence to the contrary, assume a geometry in which layers maintain constant thickness (either a 'Busk' or a 'kink' geometry will do, or a freehand compromise between the two. Your layers should not visibly change thickness across the section.)

Lab 10. Map 1. Fold and thrust belt

M. Shear Zones

Definition and geometry

Shear zones and faults

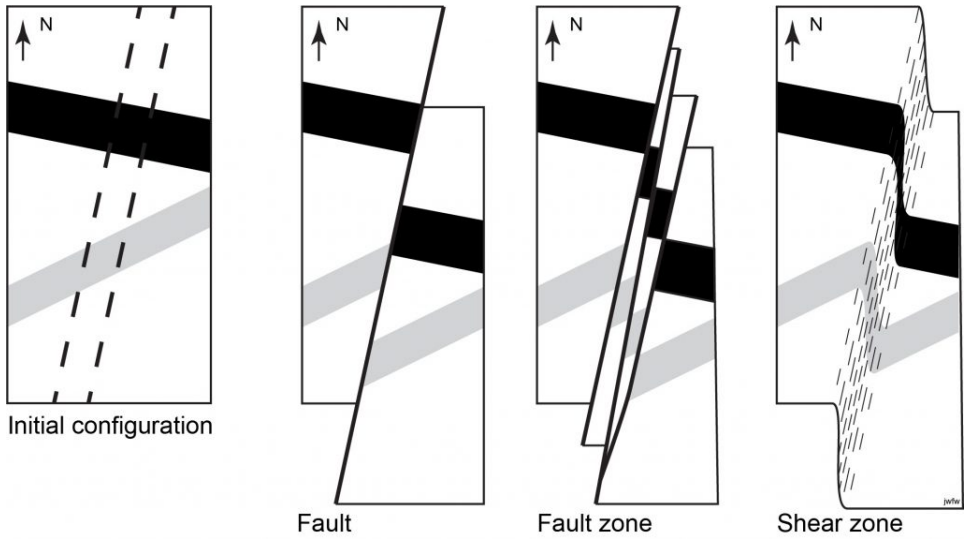

Figure 1. Fault, fault zone, shear zone.

Shear zones are zones of intense ductile deformation that are thin relative their lateral extent. Shear zones, like faults, typically show offsets of older structures, but unlike faults, they lack through-going brittle fractures.

In practice, faults and shear zones are closely related. Many major structures that are faults at the Earth's surface probably connect with ductile shear zones at depth, and in the transition it is common to find composite zones that display combinations of brittle fracture and ductile flow.

At map scale, shear zones can look just like faults, and they display all the same types of geometric relationships (offset, separation, throw, heave, etc.). We will not repeat those definitions in this section.

At outcrop and microscopic scale, though, ductile shear zones are characterized by planar and linear **fabrics**. Grain-size reduction is also common. When it was originally described, the metamorphic rock-type produced by this grain-size reduction was thought to be a product of brittle grinding (cataclasis) and the rock was named **mylonite** from a Greek word for milling flour. We now know better – the fine grain-size is the product of **dynamic recrystallization** – the breakdown of the original mineral grains, and growth of new, resulting from the accumulation of defects that result from extreme plastic deformation.

Shear zone kinematics

Where the kinematics of shear zones can be determined, most show a large component of **rotational deformation** and many turn out to have undergone **progressive simple shear.** However, the strain is often heterogeneous, and different parts of the shear zone show different parts of the strain history, a phenomenon known as **strain partitioning**.

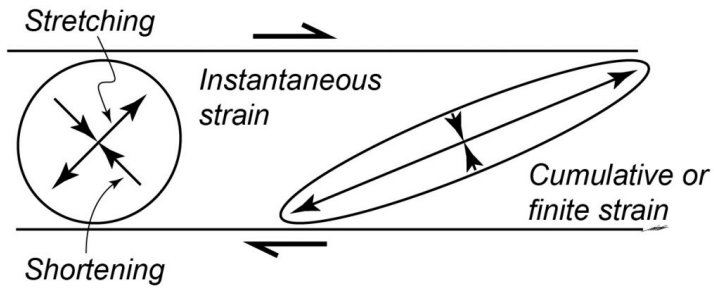

Figure 2. Incremental and cumulative strain in a homogeneous simple shear zone.

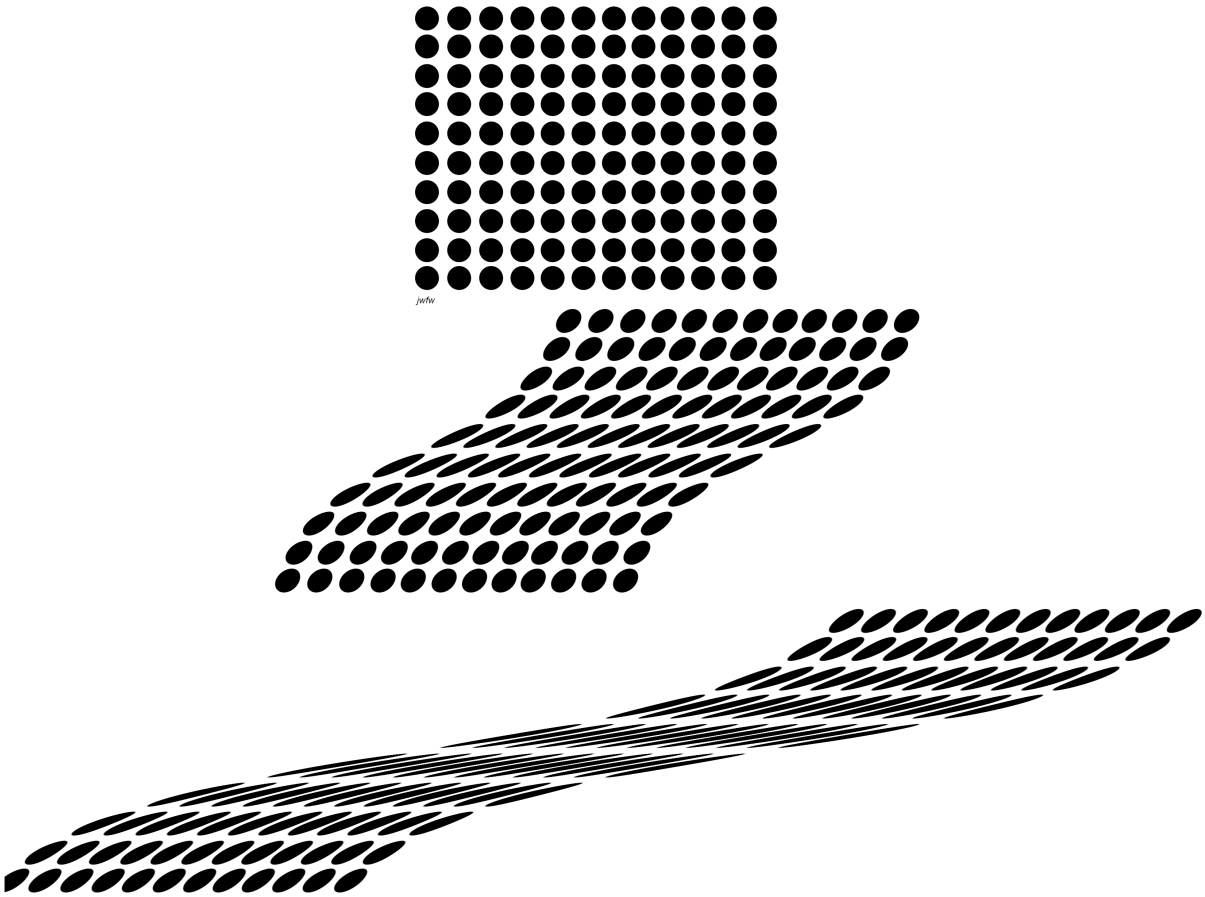

The typical geometry of a shear zone is therefore a band of **heterogeneous simple shear**, across which previous structures are offset.

The overall strain inside a zone of ideal simple shear varies. The *incremental strain* typically shows strain axes at about 45° to the shear zone boundary, but the *finite strain* shows the effects of rotation: with increasing deformation the shape of the strain ellipse becomes more and more extreme and the extension direction (X or S_1) rotates closer and closer to the shear zone boundary. Although the extension direction never quite becomes parallel to the shear zone boundary, in cases of extreme deformation, the difference in direction may be almost imperceptible.

Figure 3. Simulation of heterogeneous simple shear applied to a grid of markers. Fabric produced as strain becomes more intense as it curves toward the centre of the shear zone.

Fabrics

Simple sigmoidal foliation patterns

The most basic pattern of foliation in a shear zone is known as **sigmoidal oblique foliation**. Thisis the fabric that is produced by the flattening of particles or domains (clasts, mineral grains, etc.)in the **protolith** (the original rock), when heterogeneous simple shear takes place.

In the least deformed, marginal parts of the shear zone, the foliation is weak, and oriented ataround 45° to the shear zone. Towards the centre of the shear zone the foliation intensifies with increasing strain, and it curves so that it is near-parallel to the overall shear zone. The sense of rotation of the foliation with increasing strain (whether clockwise or counter-clockwise) shows thesense of shear on the zone.

Lineations

Associated with sigmoidal foliation, the stretched particles of the protolith typically are extended and define a **stretching lineation** which gives a streaky appearance to the foliation surface. The orientation of this lineation, when visible, and its rake in the foliation surface, are important quantities to measure in the field description of a shear zone.

C-S fabrics

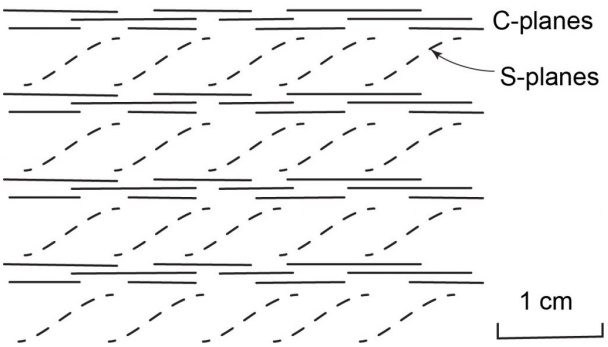

Figure 4. C-S fabric.

In some shear zones, strain is obviously *partitioned* such that zones of intense shear, and grain size reduction, alternate with zones of less intense strain, where the foliation is more oblique and the grain size is coarser. This configuration is called **C-S foliation** (sometimes S-C). The **C-planes** (where 'C' stands for "cisaillement" in French, meaning shearing) are the surfaces that are closer to the shear zone boundary and represent the most deformed bands. The **S-planes** (for "schistosité") represent the less-deformed zones and may be oriented up to 45° from the C-planes and the shear zone boundary. The sense of rotation from S to C shows the sense of shear on the overall shear zone.

Shear bands

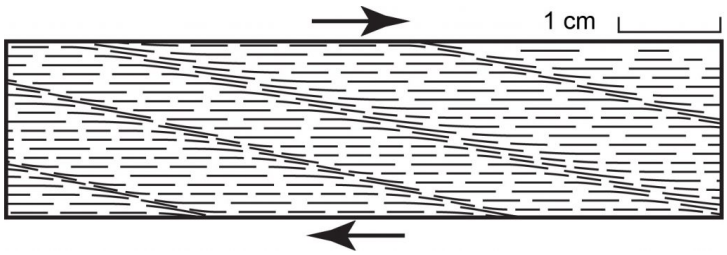

Figure 5. Diagram of shear-band foliation.

Shear band foliations are geometrically very similar to C-S foliations. They form later in the history of a shear zone, typically after a strong foliation has been developed throughout. Shear bands take the form of a new set of smaller shear zones that offset the original foliation. In a dextral shear zone they are clockwise from the original C-planes; in a sinistral shear zone the orientation is counter-clockwise. Shear bands are also known by the names **"extensional crenulation cleavage"** and **"C-prime (C') foliation"**.

Mineral structure of shear zones

It's possible to learn what goes on in mylonite formation by looking at microscopic thin sections from shear zones. In this type of work it's important to collect oriented rock samples. Typically this is done by marking a strike and dip symbol on a surface of the rock, *before the sample is removed* with a hammer. Any surface can be marked: a foliation surface or an arbitrary weathering surface. It's important to note whether the marked surface is a top surface or an overhanging

surface. As an additional check it's useful to flag the right-hand-rule strike direction with an arrow. On a top surface, the dip direction will be clockwise from the RHR strike direction; on an overhanging surface, looking up, the dip direction will appear counter-clockwise from the RHR strike direction.

Undulose (undulatory) extinction

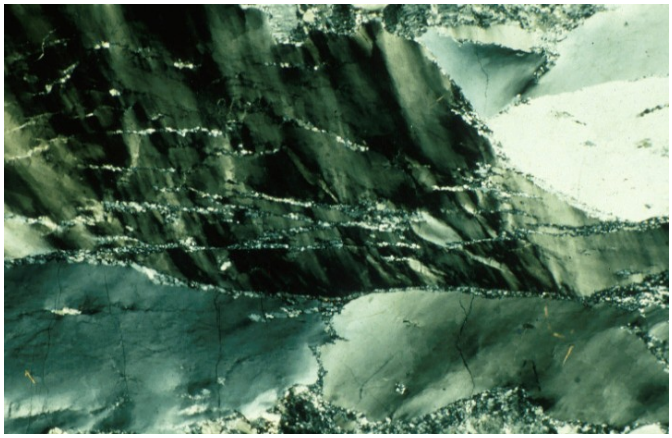

On approaching a shear zone, the first thing that is noted is an increase in the intensity of undulose (undulatory) extinction when the thin section is viewed between crossed polars. This is caused by an accumulation of defects (**dislocations**) in the crystal lattice.

Figure 6. Undulose extinction and mortar structure, sheared quartz vein, Cape Chignecto, Nova Scotia. In this view, polarizing plates are above and below the microscope stage (cross polars) so that the orientation of quartz crystals can be distinguished in different shades of grey. In this example, dynamic recrystallization has started to occur at grain boundaries, but the grain cores show strongly undulose extinction when viewed between crossed polars. Field of view is approximately 1 cm.

Mortar structure

With increasing deformation, new tiny crystals appear along the grain boundaries. These are believed to form because the accumulation of dislocations makes the original crystal unstable, so solid-state recrystallization occurs producing new undeformed crystal lattices. This process is called **dynamic recrystallization.**

Eventually the recrystallized material surrounds the original crystals, producing what is known as **mortar structure** (because it looks like bricks and mortar) or **core and mantle structure.**

Mylonitic rocks

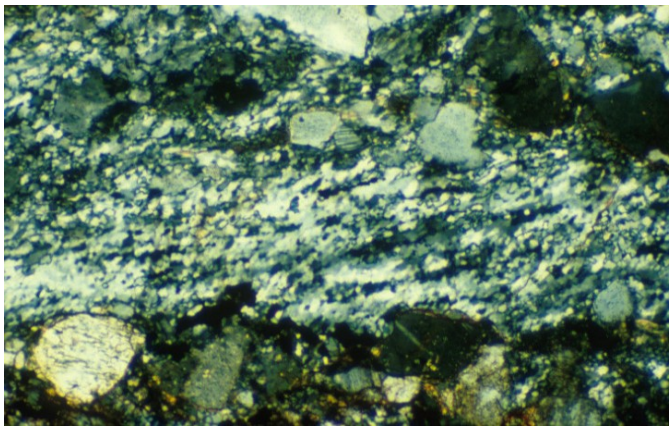

Rocks which contain significant amounts of dynamically crystallized fine-grained material are **mylonitic**. Mylonitic rocks are classified based on the proportion of this fine-grained material relative to remaining fragments of the original rock, known as **porphyroclasts**. (Don't confuse porphyroclasts and porphyroblasts. *Porphyroclasts* are large grains in a metamorphic rock that are left over when the rest of the rock has had its grain size reduced by dynamic recrystallization. *Porphyroblasts* are large grains in a metamorphic rock that have grown in a fine-grained matrix, typically as a result of high temperature.)

Figure 7. Mylonite, Cape Chignecto, Nova Scotia. In the central part of the slide, the original quartz grains have been reduced to fine-grained mylonite. Field of view is approximately 0.3 cm.

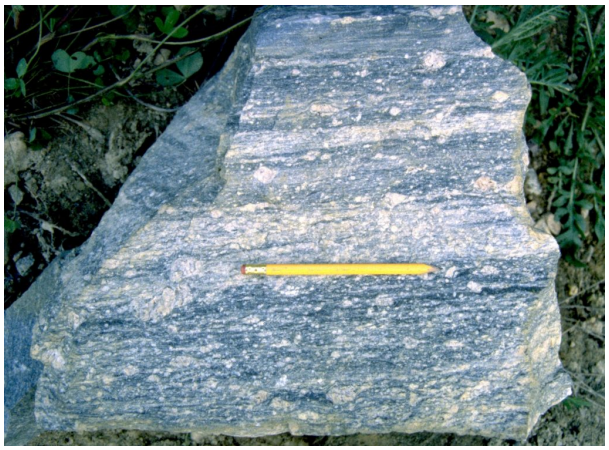

Figure 8. Mylonite with porphyroclasts, British Columbia.

- **Protomylonite**

If the porphyroblasts still make up more than 50% of the rock, then the rock is called a **protomylonite**.

- **Mylonite**

  True **mylonite** has from 50% to 10% porphyroclasts.

- **Ultramylonite**

  A rock which is almost entirely dynamically recrystallized, such that there are less than 10% porphyroclasts remaining, is an **ultramylonite**.

Matrix – porphyroclast relations

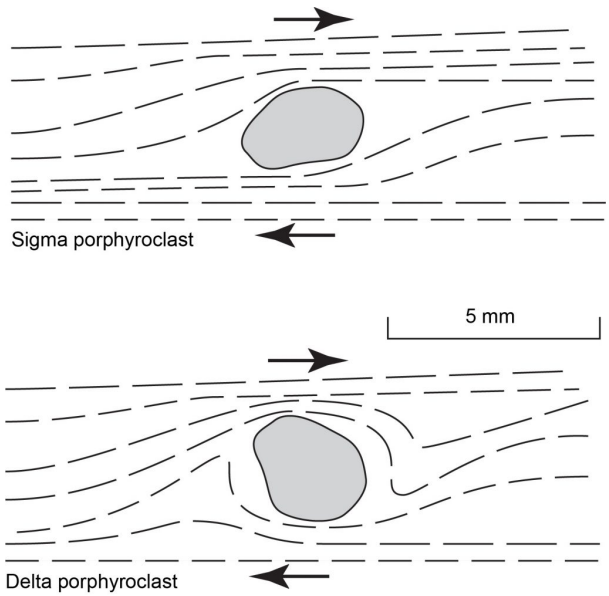

Figure 9. Sigma and delta structures.

Because they are less deformed than the surrounding material, porphyroclasts represent sites of strain partitioning, and sometimes give away the sense of shear in a mylonite. There are two distinctive styles.

- Sigma structure

  The foliation sweeps around a **sigma porphyroclast** in a somewhat rhombic shape, rather like a "small island of S-plane" in a sea of C-plane. Just like C-S fabric it can therefore indicate sense of shear. It is named after the shape of the Greek lowercase letter sigma: σ.

- Delta structure

  If the porphyroclast is affected more by the rotation component of deformation, it, together with the foliation in the adjoining matrix, may be rolled together into a **delta porphyroclast** named for the Greek letter delta: δ.

Folds in shear zones

Asymmetric folds

Folds in shear zones tend to form as small irregularities in the foliation are amplified by extreme strains. At first, newly developed folds show clear S or Z asymmetry, depending on whether the sense of rotation in the shear zone is counter-clockwise or clockwise from the point of view of the observer of the folds. However, the high strain typical of a well developed shear zone means that folds may easily become isoclinal, and the limbs are transposed parallel to the overall foliation, at which point the original asymmetry may be difficult to follow.

Refolded folds

Folds in shear zones tend to form as small irregularities in the foliation are amplified by extreme strains. At first, newly developed folds show clear S or Z asymmetry, depending on whether the sense of rotation in the shear zone is counter-clockwise or clockwise from the point of view of the observer of the folds. However, the high strain typical of a well developed shear zone means that folds may easily become isoclinal, and the limbs are transposed parallel to the overall foliation, at which point the original asymmetry may be difficult to follow.

Sheath folds

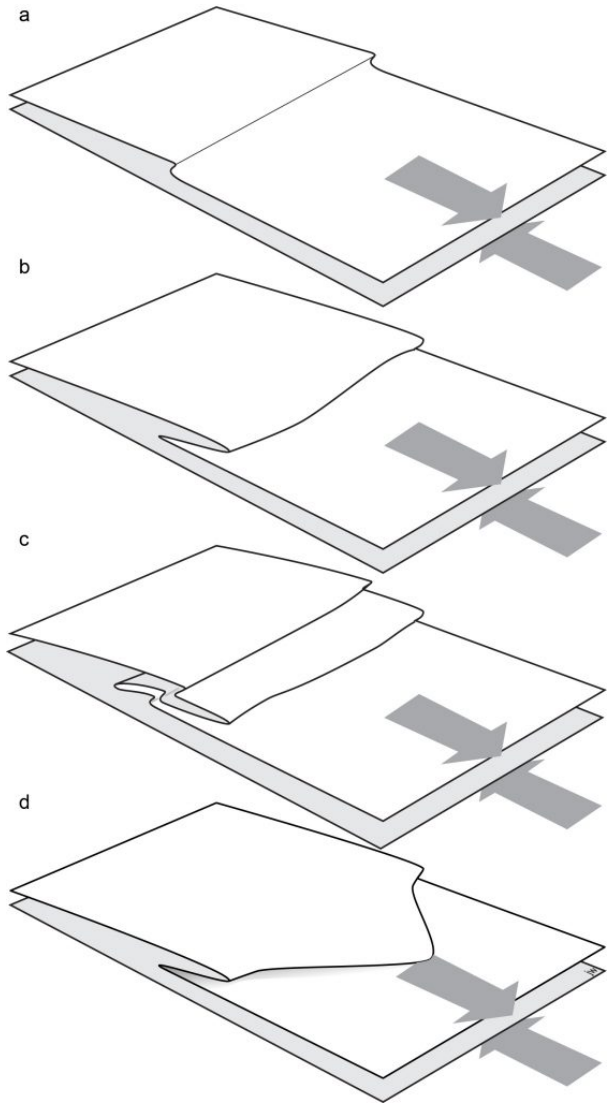

Figure 10. Development of folds in shear zones. In (a), an asymmetric fold is developed, which tightens in (b). In (c), a second asymmetric fold re-folds the first. Alternatively, in (d) the asymmetric fold develops a strongly curved hinge, becoming a sheath fold.

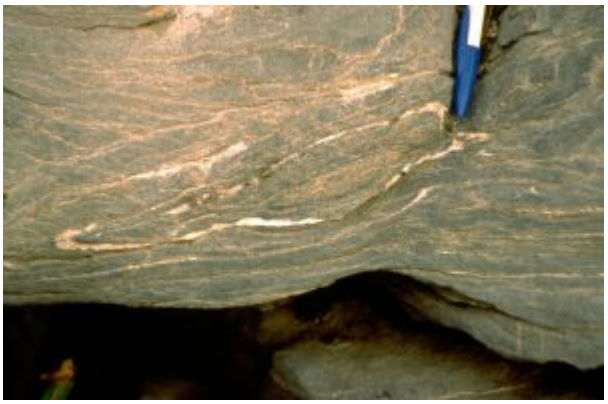

Figure 11. Sheath fold in mylonitic limestone. Old Man's Pond, Newfoundland.

As folds in shear zones tighten, small irregularities on their hinges are also amplified, with the result that fold hinges may become strongly curved into geometries that resemble the finger of a glove. These are known as **sheath folds**, and are characteristic of highly noncoaxial deformation.

N. Extraterrestrial Impact Structures

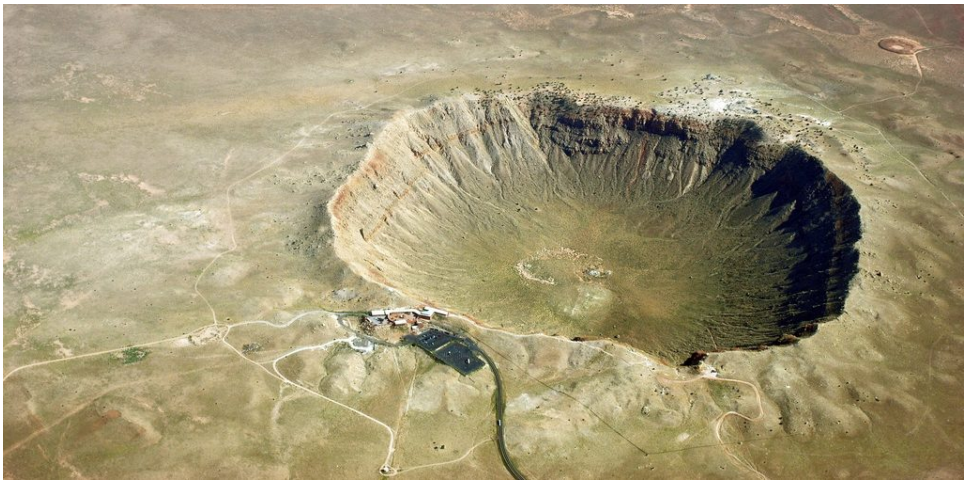

Meteor Crater, Arizona. By Shane.torgerson – Own work, CC BY 3.0, https://commons.wikimedia.org/w/index.php?curid=12188092. This version has been slightly cropped.

Occurrence of impacts

Extra-terrestrial objects impact the Earth sporadically. There is an inverse relationship between size of object and recurrence interval, although the exact numbers vary depending on whether one considers objects entering the atmosphere or only those that make it to the surface.

Recurrence intervals for extra-terrestrial impacts of various sizes:

- 10 m diameter: approx. 1 yr
- 50 m diameter: approx. 1000 yr
- 1 km diameter: approx. 500,000 yr
- 5 km diameter: approx. every 10 M yr
- 10 km diameter: 65 Ma event was probably most recent

The object that exploded in the atmosphere over Russia in February 2013 is estimated to have been ~17 m in diameter.

Objects approaching the Earth may vary in speed between about 11 km s^{-1} and 72 km s^{-1}, though smaller objects are slowed by drag from the atmosphere.

Meteorite impacts produce some of the highest strain rates on Earth. Typical values of strain rate in the first few microseconds of an impact may be of the order of 10^8 s^{-1}. (Contrast the strain rates during an earthquake, typically 0.1 to 10 s^{-1}. By comparison, time-averaged strain rates in orogens due to plate movement are typically 10^{-15} to 10^{-12} per second.)

One of the most obvious results of an impact is a roughly circular depression called a **crater**. Major craters have been described from many parts of the Earth. The three largest confirmed examples are:

1. Vredefort Crater in South Africa, diameter ~300 km, formed at 2020 Ma, and now deeply eroded;
2. Sudbury Basin, 250 km diameter, formed at 1849 Ma and subsequently deformed;

3. Chixulub crater, 180 km diameter, 65 Ma.

Impact craters

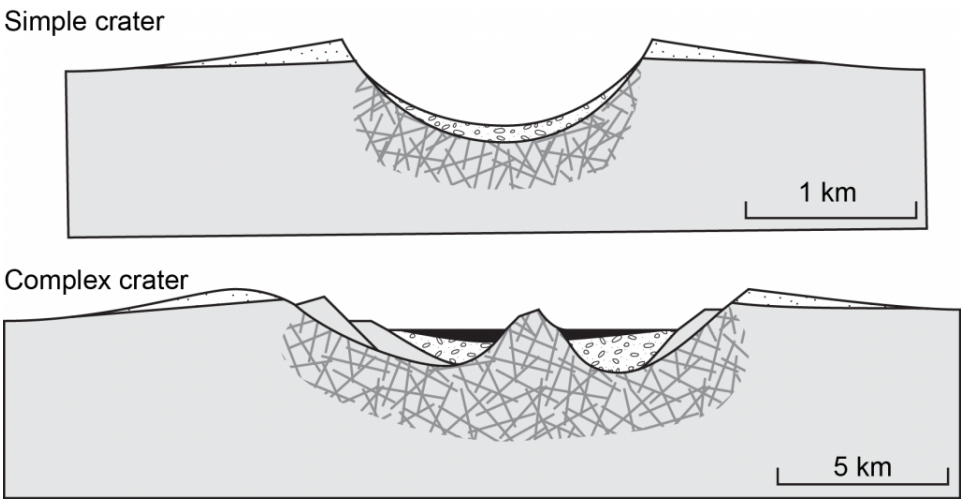

Figure 1. Simple and complex craters.

Larger impacts form craters, which have two types of geometry (Fig. 1).

Simple craters

Simple craters are up to about 4.5 km in diameter. They tend to have simple bowl shapes with a raised rim. (On the moon, where gravity is less, simple craters are up to 15 km diameter.)

Complex craters

Larger craters show complex geometry. The most distinctive feature of complex craters is a central uplift. The inside of the rim of a complex crater typically shows a series of internal terraces, and the outside of the rim may also have concentric ridges and valleys. Between the central uplift and the terraces, the floor of a complex crater is often somewhat flat. These differences may be explained by considering the processes of crater formation, and particularly the "modification stage" (see below).

Impact processes

Contact and compression

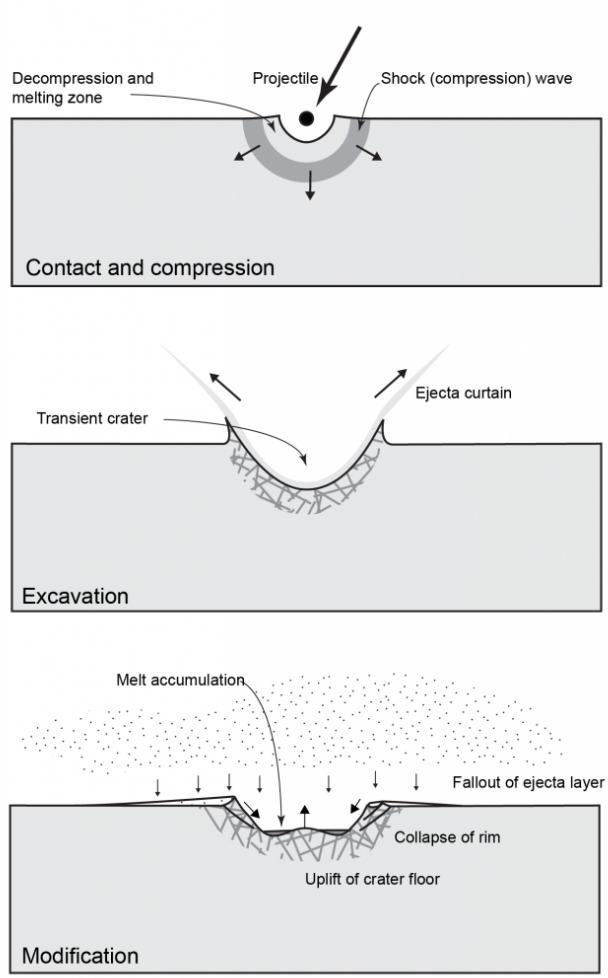

Figure 2. Three stages of crater development.

The first stage in the development of an impact crater is the **contact and compression** stage, beginning when the object first touches the surface. In this stage, the impacting object and the underlying rock are subject to extremely high strain rates of 10^8 per second or higher. These strain rates may produce enormous stresses above 1 TPa (10^{12} Pa), and very high temperatures, sufficient to melt or even vaporize large parts of the impacting body and the rocks in front of it. Rock that remains solid is compressed in a shock wave that initially propagates at a speed comparable to that of the incoming body, typically much faster than normal seismic waves.

As the shock wave passes, rock is highly compressed, which depresses the Earth's surface, starting the process of crater formation. Behind the compressional shock wave, there is a wave of expansion, where the release of elastic energy produces very high temperatures, that melt or vaporize the expanding rock material.

Contact and compression lasts only a few tenths of a second even for a very large impact.

Eventually the speed of the advancing shockwave slows down to seismic velocities (3-7 km s^{-1}) and continues to propagate through the Earth as a seismic wave, during the next stage.

Excavation stage

Initially the compressional wave moves rock downward and outward but as the wave expands material is pushed upwards at the edges of the expanding crater, creating a raised rim. In addition, as the decompression wave passes, material that was formerly compressed downwards expands upward, and its momentum causes it to be thrown up into the atmosphere. These processes result in the excavation of material (ejecta), into the air and onto the surrounding surface. The resulting depression is known as the **transient crater**.

The maximum size of the transient crater marks the end of the excavation phase. The excavation stage lasts several minutes in a large crater.

Modification stage

The end of the excavation is followed by crater modification. For small craters the modification process is relatively simple. The floor of the deep transient crater rebounds as the rock decompresses, to produce a shallower, bowl-shaped depression.

In larger impacts, the process is more complex. Rebound of material that has been compressed vertically downward is more complete and produces a central uplift. Surrounding it is a region where rebound takes material upwards and outwards, contributing to the rim. In addition, the rims of these larger craters tend to be unstable, and during the modification stage, large normal faults form, allowing pieces of the rim to subside as terraces.

Ejecta tend to fall back into the crater, and material may remain molten for long enough to pond on the crater floor. Large complex craters tend to have flat floors between the central uplift and the terraced rim.

Rock products of impact

There are a number of products of impacts that can be recognized in the ancient record.

Shatter cones

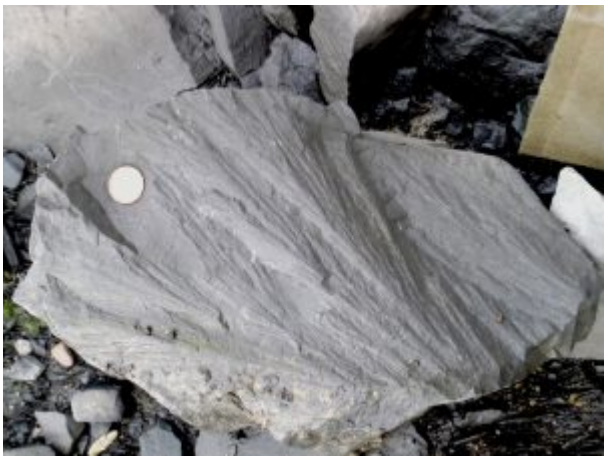

Figure 3. Shatter cones, Charlevoix, Quebec.

Shatter cones are conical joint surfaces that are typically decorated with plumose markings. Poles to the surfaces of the cones typically fall on small circles when plotted on a stereographic projection. The axes of the cones point toward the point of impact and can help to locate this point if their orientations are carefully measured.

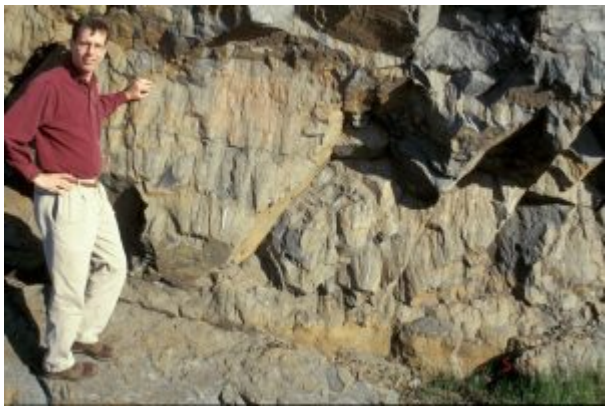

Figure 4. Shatter cones, Sudbury, Ontario.

Impact breccia and suevite

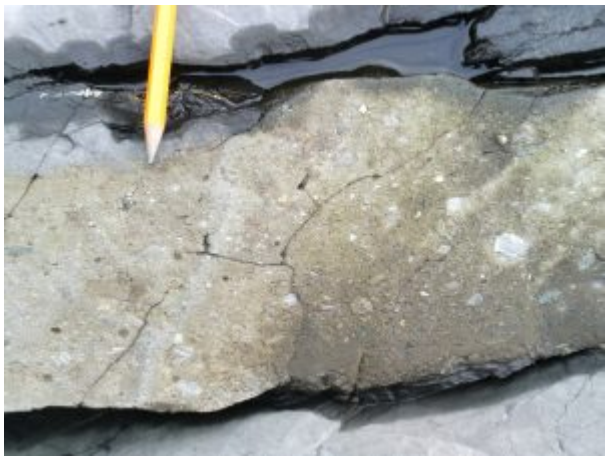

Figure 5. Sill of impact breccia, Charlevoix, Quebec.

In areas of greater compression, and therefore greater subsequent expansion, **impact breccia** is produced. Impact breccia may have open spaces between the fragments (which may be filled by later vein minerals if hydrothermal fluids flow through), or the spaces may be filled by melt or by a matrix of small fragments. A fine-grained rock with a breccia texture, consisting of a mixture of rock fragments, glass, and melt, is known as **suevite**.

Impact melt: pseudotachylite

Substantial melting may occur behind the initial shockwave, producing **pseudotachylite**, similar to the pseudotachylites produced by frictional melting along certain faults. However, much larger volumes of pseudotachylite may be found in impact structures than are common along faults.

Pseudotachylites have a much wider range of compositions than those of normal igneous rocks, because they are produced by more or less complete melting of their parent rocks, rather than the progressive and partial melting in most igneous processes.

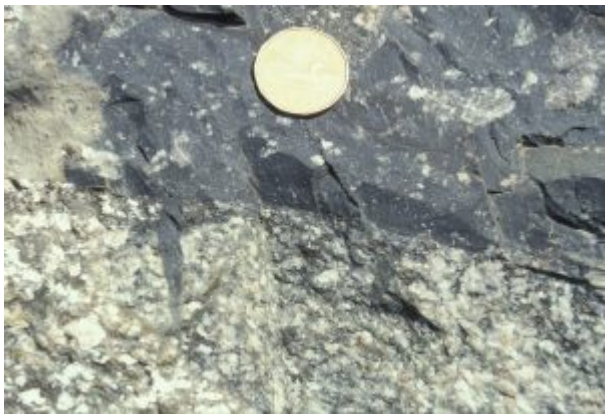

Figure 6. Impact melt (above) intruding granitoid rock (below), Sudbury, Ontario.

In the Sudbury structure a thick layer of impact melt underwent fractional crystallization to yield a thick ore body of massive sulphide.

New minerals

The very high pressures encountered in the contact and compression stage may cause new, high pressure minerals to form. The most notable are two high-pressure polymorphs of silica SiO_2. **Coesite** is a monoclinic form of silica in which the silica tetrahedra are linked in a manner similar to feldspars. It requires pressures above 2 GPa to form. **Stishovite** is a very dense phase in which the silicon is in octahedral coordination, surrounded by six oxygen atoms in a tetragonal structure. Stishovite requires pressures above 8 GPa.

Diaplectic glass

Mineral grains that are subject to extreme and rapid compression may lose their mineral structure, as bonds between the atoms are broken. On decompression, depending on the temperature, the atoms may be unable to diffuse back

into a crystal lattice, with the result that they appear isotropic in thin section, like volcanic glass. However, unlike true pseudotachylite, this glassy material may still display the outlines and compositions of the original crystals, showing that it was never truly molten. This material is known as **diaplectic glass.**

Glossary of terms

Acicular

Needle shaped (of mineral grains)

Acive continental margin

A transition or boundary between continental and oceanic lithosphere that coincides with a plate boundary (ridge, trench or transform fault).

Allochthon

A body of rock that has been moved from its original position, usually in the hanging wall of a thrust fault

Allochthonous

Moved from its original position, usually in the hanging wall of a thrust fault

Angular unconformity

An unconformity characterised by an angular discordance (a difference of strike or dip or both) between older strata below and younger strata above.

Anticline

A fold in which the younging direction is away from the inside of the fold.

Antiform

A fold where the limbs dip away from the hinge so that the fold closes upward.

Antitaxial vein

A vein filled with mineral fibres, in which the fibres have grown outwards, toward the walls.

Antithetic Riedel shears (R' shears)

Subsidiary fractures that form at about 75° to a fault, with sense of displacement opposite to that of the fault.

Apparent dip

The apparent dip of a surface is its dip measured on a cross-section that is not perpendicular to the strike of the surface. Apparent dip is always less than true dip.

Arc construction

Busk construction

Attitude

Orientation

Autochthon (autochthonous)

A body of rock that has not been moved from its original position, usually in the footwall of a thrust fault

Axial planar foliation

Planar fabric that is approximately parallel to the axial surface of a fold.

Axial surface (hinge surface)

Imaginary surface that passes through all the hinge lines of a fold

Azimuth

A bearing measured clockwise from north from 0 - 360°.

Bar

A force concentration of one million dynes per square centimetre, or 100,000 Pa

Bathymetric contour

Contours that show the depth of the sea floor below sea level .

Bearing

A direction relative to north.

Beds

Sedimentary layers thicker than 1 cm.

Bioturbation structures (trace fossils)

Structures produced by organisms that have disturbed sediment.

Boudin

A structure formed by a layer that has separated into pieces, typically as a result of extension.

Boudinage (pinch-and-swell structure)

The process of formation of boudins.

Branch point

A point where one fault meets and joins another.

Breccia

A rock composed of typically angular fragments, typically from a fault. (The term breccia is also sometimes used in sedimentary geology for an angular conglomerate.)

Brittle fracture (brittle failure)

Non-recoverable deformation characterized by loss of strength across a surface.

Busk construction

A construction for folds in profile view in which the traces of surfaces are assumed to be concentric arcs of circles. Also known as the arc construction.

C-plane

A surface within a shear zone that is characteristically parallel to the zone boundaries and which shows the most intense deformation; from the French word "cisaillement" meaning shearing.

C-prime (C') foliation

Shear bands that form later in a history of a shear zone after a strong foliation has been developed throughout. They are typically oriented oblique to the shear zone boundaries, with the same sense of rotation (clockwise or counterclockwise) as the overall shear zone.

C-S foliation

Foliation in a shear zone characterized by intensely strained zones roughly parallel to the shear zone (C planes) and less strained zones where the foliation is oblique (S-planes).

Cataclasite

Fragmented material in a fault zone that is sand-sized or smaller.

Chill zone

Typically finer-grained material found near the edge of an igneous intrusion, typically formed by rapid coolling

Chocolate tablet structure

Boudins that are roughly equant in plan view, produced by extension of a layer in all directions

Cleavage refraction

A change in the orientation of cleavage caused by differences in the mechanical properties of layers. Cleavage typically bends so that it is more perpendicular to competent layers, and more parallel to incompetent layers.

Clinometer (inclinometer)

A device that measures inclinations.

Coaxial deformation

Deformation in which the strain axes remain fixed to the rock material throughout deformation

Coesite

A monoclinic form of silica in which the silica tetrahedra are linked in a manner similar to feldspars. It requires pressures above 2 GPa to form.

Columnar joints

Joints that separate elongated bodies of rock that are typically polygonal (roughly hexagonal) in cross-section. These typically form perpendicular to the base and top of an igneous flow or sill.

Compaction

Volume loss due to the expulsion of water as rocks are buried.

Compass

A tool which uses the Earth's magnetic field to measure directions parallel to the Earth's surface.

Competence

A general term for resistance to stress.

Complex crater

A crater that show a central uplift and a terraced outer wall.

Compromise boundaries

Approximately planar boundaries produced when mineral grains grow against one another. Compromise boundaries are not controlled by the crystal structure of either mineral grain.

Concentric joints

Joints parallel to the surfaces of an intrusion.

Conjugate shear fractures

Fractures formed when when rocks fail simultaneously along two families of planes approximately 60° apart in orientation.

Contour

A curving line on a map that separates higher values of some quantity from lower values.

Contour interval .

The numerical difference in value between contours on a map

Contour spacing

The horizontal distance between contours recorded on a map.

Convolute lamination

A soft-sediment deformation structure in which laminae are deformed into complex chaotic folds.

Core zone

The central part of a fault, in which brittle deformation has destroyed the continuity of older structures.

Crater

A roughly circular depression formed by a meteorite impact or volcanic activity.

Crenulation cleavage

Planar fabric represented by closely spaced fold axial surfaces. Almost always a second or later generation of fabric.

Crenulation lineation

Linear fabric represented by closely spaced fold hinges.

Crest point

The highest point on the cross-section of an antiform.

Crest surface

A surface containing multiple fold crest lines.

Cross bedding

Cross stratification caused by dunes.

Cross lamination

Cross stratification produced by ripples.

Cross stratification

A configuration of laminae produced by migration of bedforms during sedimentation, in which laminae are oriented at an angle to the depositional horizontal.

Culmination point

The highest point on the crest line of a fold.

Cutoff line

The line where a fault intersects an older surface.

Cutoff point

The point on a cross-section where the trace of a fault cuts the trace of an older surface.

Cylindrical fold

A fold with a well defined axis that is everywhere parallel to the folded surface. Parallel cross-sections cut in multiple positions through the fold appear identical to each other.

Damage zone

The outer part of a fault, in which remnants of pre-existing structures can still be traced.

Décollement

A very extensive flat in on a thrust fault, where there has been a large amount of movement.

Deformation

The movements of parts of the Earth's crust relative to each other.

Delta pyroclast

A prophyroclast around which foliation curves in a tightly curved shape, formed as the porphyroclast and adjacent foliated rock are rotated in a shear zone.

Depression point

The lowest point on the trough line of a synform.

Descriptive (geometric) analysis

Analysis comprising records of the positions, orientations, sizes, and shapes of structures that exist in the Earth's crust at the present day.

Detachment fold

A fold produced when wall rocks accommodate variations in slip between different parts of a fault.

Deviatoric stress

The state of stress obtained when the mean stress is subtracted from each of the principal stresses. The deviatoric stress is the part of the stress system that acts to change shape.

Dextral

Right-lateral movement: relative to an observer looking toward a fault or shear zone, the far side appears to have moved right.

diaplectic glass

Glass generated by the action of a shockwave on common minerals.

Differential stress

The difference between the largest and smallest principal stress.

Differentiated crenulation cleavage

Crenulation cleavage combined with pressure solution cleavage, producing a foliation that is characterized both by folds and by parallel domains of different composition.

dike

Dyke (U.S. spelling)

Dilation

Change in size (area or volume)

Dip

The value of the inclination of a plane. Represents the inclination of steepest line that can be drawn on the plane.

Dip direction

The azimuth of the steepest inclined line that can be drawn on the plane.

Dip separation

The distance along a fault, measured in the direction of fault dip, between two cutoff lines of the same severed surface.

Dip-slip fault

A fault in which the component of slip parallel to the fault dip exceeds that parallel to the fault strike.

Disconformity

An unconformity between strata of different ages but identical orientation.

Discordance

A difference of orientation between planes: difference of strike or dip or both.

Disharmonic fold

A fold where the hinges and limbs do not match with those in adjacent layers..

Dislocations

A linear defect in the structure of a crystal where the atoms of the crystal structure are out of alignment.

Distortion

Change in shape

Domain

A region within a rock that has a distinctive composition or texture.

Drag fold

A fold adjacent to a fault in which layers are bent in the direction of movement of the opposite wall. Most 'drag' folds probably form during fault propagation and not by 'drag' after the fault has formed.

Ductile

Flow of material in the solid state, typically without fracture.

Duplex

A structure in which imbricate inclined thrust faults merge into flat faults both upward and downward.

Dyke

A minor intrusion where magma has filled a crack that is discordant to layers in the surrounding rocks. (Spelled 'Dike' in the U.S.A.)

Dynamic analysis

Structural methods that involve the determination of force, stress, strength, or energy involved in deformation.

Dynamic recrystallisation

Breakdown of original mineral grains and growth of new mineral grains as a result of extreme ductile deformation.

Earthquake

Rapid relative motion of parts of the solid Earth due to brittle failure on a fault.

Effective stress

Overall stress minus the fluid pressure.

Elastic

A stress-strain relationship in which stress and strain are proportional, and the strain is recoverable.

En echelon

An arrangement of linear or planar structures where each structure offset from adjacent structures in a consistent sense that is oblique to the structures themselves. (Literally: as a squadron of cavalry.)

Endocontact

The region within an intrusion where it is affected by contact with the host rock.

Enveloping surface

A surface tangent to multiple folds in a layer.

Equal angle projection

A spherical projection in which angles are preserved. Also known as a sterographic projection. Great and small circles project as circular arcs. Constructed using a Wulff net.

Equal area projection

A spherical projection in which area is preserved.Great and small circles project as complex, non-circular arcs. Constructed using a Schmidt net.

Exocontact

The region in the host rock (country rock) affected by contact with an intrusion.

Extension

A measure of longitudinal strain equal to the fractional change in length.

Extension fracture

A fracture where rock masses on either side of a fracture have moved apart slightly, without significant movement parallel to the fracture.

Extrapolation

The process of estimating values outside the range of a data set.

Fabric

Any penetrative structure that gives a rock different properties in one direction relative to another.

Fabric element

Features within a rock that are aligned to give the rock a fabric.

Facing direction

Direction of younging of strata in a fold axial surface.

Fault

A fracture showing significant displacement of one wall relative to the other, parallel to the fracture plane.

Fault bend fold

A fold produced by movement of a curved fault, in which movement of the fault caused bending of the hanging wall, footwall, or both.

Fault cutoff

Intersection line between a fault plane and an older planar rock unit.

Fault propagation fold

A fold that forms at the propagating tip of a fault, marking a region where there are rapid changes in both the dip and the slip of the fault.

Fault regime

A tectonic environment in the Earth's upper crust characterized by the orientation of the principal stresses.

Fault scarp

A steep topographic slope marking a fault, where one wall of the fault forms higher ground than the other.

Fault tip

The linear boundary at the edge of a fault surface, separating faulted from unfaulted rock.

fault zone

A set of sub-parallel faults that may branch and joint along strike or down dip.

Fenster (tectonic window)

An area of footwall on a geologic map that is entirely surrounded by hanging wall.

Fibrous vein fill

Mineral grains within a vein that are strongly elongated, typically tracking the direction of movement as the fracture opened.

Finite deformation

The total deformation that a part of the Earth has undergone, between its original configuration and the present-day state.

Finite strain

The total strain that a part of the Earth has undergone, between its original configuration and the present-day state.

Fissility

The property of splitting easily parallel to a plane, usually the result of sedimentary compaction.

Flame structure

A narrow, pointed soft-sediment deformation structure consisting of mud forced up into overlying sand.

Flat

In fault terminology, a region where a fault is parallel to layers in the wall rocks.

Flattening foliation

A foliation defined by tabular domains, produced by shortening.

Floor thrust

The lower flat of a thrust duplex structure.

Fluidise (Fluidize)

A process whereby previously stable sediment is behaves as a fluid when upward-flowing water passes through it from below.

Flute

A scoop-like depression in mud that becomes less distinct in a down-current direction.

Flute cast (Flute mold)

A sedimentary structure formed when a flute is filled by sand and preserved in relief on the base of a sandstone bed.

Fold axis

The orientation of a line that is everywhere parallel to a folded surface. The fold axis is the direction of the hinge, crest, trough, and inflection lines.

Fold hinge

A line of maximum (tightest) curvature on a folded surface.

Fold interference pattern

A pattern formed by layers that have been folded twice during their deformation history.

Folding line construction

A construction in which differently dipping surfaces are rotated about their line of intersection in order to represent them on a plane sheet of paper.

Foliation

Planar fabric

Footwall

The body of rock directly below a fracture.

Foreland basin

A sedimentary basin that forms adjacent to an orogen, and which deepens toward the orogen, typically formed by bending of the lithosphere in response to the weight of the growing orogen.

Formation

The primary unit of mapping in stratified rock; must be mappable, defined by lithological characteristics, have a type section, and be named for a place or geographical feature.

Fracture

A surface produced by brittle failure at some point in the history of a rock.

Fracture tip

The linear boundary at the edge of a fracture surface, separating fractured from unfractured rock.

Geologic map

A map showing the extent of, and boundaries between, different units of rock.

Geological boundary

A surface in 3D space, or a line on a 2D map, where one type of rock contacts another.

Glacial striae

Lineation on the Earth's surface formed by abrasion during flow of ice, which reveals the direction of ice movement.

Gneissic banding

Foliation characterised by layered domains of different composition, and the parallel preferred orientation of minerals, typicall of high-grade metamorphic rocks.

Gouge

Clay-rich fault material, typically produced by faulting of fine-grained sedimentary rocks.

Graben

A block between two normal faults that dip towards each other. The rocks in a graben are offset downward relative to the rocks on either side.

Graded bed

A bed, usually with a sharp base, in which grain-size becomes finer toward the top.

Gravity regime

A state of stress in which the maximum principal stress is vertical. Normal faults are common.

Great circle

A circular line that divides a sphere into two precisely equal parts.

Groove

A sedimentary structure formed when an object is dragged by a current across a sediment surface.

Groove cast (Groove mold)

A sedimentary structure formed when a groove is filled by sand and preserved as a mold on the base a bed.

Group

A lithostratigraphic unit consisting of several formations.

Hackles

Feather-like striae radiating from a central point or line on a fracture. Part of plume structure.

Half-graben

A tilted block bounded by a normal fault on one side, along which the block is offset downward.

Hanging wall

The body of rock immediately above a fracture.

Harmonic folds

Folds in which each layer is folded in step with the adjacent layers, so that hinge points can be matched between layers

Heave

The horizontal component of dip separation.

Heterogeneous strain

Strain that is not the same everywhere within a rock. Straight lines may become bent and parallel lines may becomeg non-parallel.

Hinge

A line or point of maximum (tightest) curvature on a folded surface.

Hinterland

The region adjacent to a thrust belt away from which the thrust sheets appear to have moved.

Homogeneous strain

Strain that is the same everywhere within a rock. Straight lines remains straight, parallel lines remain parallel.

Horst

A block between two normal faults that dip away from each other. The rocks in a graben are offset upward relative to the rocks on either side.

Ideal plastic deformation

A ductile behaviour in which a material shows no deformation a certain stress (yield stress) is reached, and then deforms rapidly so as to prevent the stress from rising futher.

Imbricate fan

A configuration of multiple listric faults that branch upward from a single flat.

Impact breccia

Breccia resulting from a meteorite striking the Earth.

Inclination

An angle of slope measured downward relative to horizontal.

Incremental strain

The strain that occurred during a small interval in the history of deformation.

Infinitesimal strain

The strain that was occurring a single instant during the history of deformation. (The limit of incremental deformation as the time interval tends to zero.)

Inflection line

A line on a folded surface where the curvature is zero, typically marking a change from convex-up to convex-down, or from antiform to synform.

Inflection surface

A surface containing multiple inflection lines.

Inlier

A region on a geologuc map where older strata are surrounded by younger strata.

Interpolation

The process of estimating intermediate values between the points in a sparse set of data.

Intersection lineation

A lineation defined by the intersection of two differently-oriented foliations.

Invariant feature

A feature that is independent of fold orientation.

Inverse grading

Grain-size variation within a bed in which coarser grains are concentrated at the top.

Isobar

A contour line separating higher pressures from lower; a line joining points of equal pressure.

Isopach

A contour line based on the thickness of a stratified rock unit, separating a thicker from a thiner part of a layer; a line joining points of equal thickness.

Joint

A fracture where the movement parallel to the failure surface is minimal.

Joint set

Many joints in approximately the same orientation.

Joint system

A combination of joint sets, cross-cutting each other in a regular way.

Kinematics

The study of how parts of the Earth moved over geologic time. Include changes in position, orientation, size, and shape that occurred between the formation of the rocks and their present day configuration.

Kink construction

A construction for folds in profile view, in which fold limbs are assumed to be perfectly planar, parallel surfaces, and hinges are perfectly angular

Klippe

A region on a geologic map where the hanging wall of a fault is completely surrounded by footwall.

Lamina (laminae)

A layer thinner than 1 cm; plural "laminae".

Layers

Domains that are very extensive and parallel-sided.

Lineation

Linear fabric; fabric defined by elements that are parallel to a line in space.

Liquidize, liquidise

A process whereby previously deposited sediment behaves as a liquid, when the sand grains become separated by fluid

Listric

Describes a fault with dip that decreases with depth.

Lithosphere

The rigid outer part of the Earth that is divided into plates. Comprises the crust and the uppermost part of the mantle.

Lithostatic stress

A state of stress in which all principal stresses are equal, due to the weight of overlying rock.

Lithostratigraphic unit

A named rock layer recognized on the base of its lithological characteristics.

Load structure (load cast)

A soft-sediment deformation structure caracterized by rounded bulges, typically on the base of a sandstone bed.

LS tectonites

Rocks with a strong tectonic lineation that lies in the plane of a strong tectonic foliation.

Macroscopic (map-scale) structures

Structures that are too big to see in one view. Must be mapped, or imaged from an aircraft or satellite.

Magnetic contour

A contour line based on characteristics of the Earth's magnetic field; a line that separates stronger magnetic fields from weaker.

Magnetic declination

The azimuth of the Earth's magnetic field.

Map-scale (macroscopic) structures

Structures that are too big to see in one view. Must be mapped, or imaged from an aircraft or satellite.

Mapping

The process of recording and interpreting data on a two-dimensional plan view such as a topographic base map.

Mean stress

The average of the three principal stresses.

Member

A smaller mappable unit recognized within a formation.

Mesoscopic (outcrop-scale) structure

Structures visible in one view at the Earth's surface without optical assistance.

Metamorphic aureole

Baked zone around an intrusion that is often recognizable from changes in texture or mineralogy.

Microbreccia

Fine-grained breccia; breccia with particles 2-4 mm in diameter.

Microscopic structure

Structure that requires optical assistance to be visible.

Mineral lineation

Linear fabric defined by parallel alignment of acicular mineral grains; linear equivalent of slaty cleavage and schistosity.

Mortar structure

Microscopic structure characterized by rims of fine-grained recrystallised material surrounding remnants of original crystals.

Mudcracks

Thin fractures on the surface of beds that thin downward, form by shrinkage of mud as it dries.

Mylonite

Fine-grained rock formed through ductile shearing and dynamic recrystallisation in a shear zone.

Mylonitic lineation

Stretching lineation formed during extreme ductile shearing.

Natural scale

The geometry of a cross-section when the vertical and horizontal scales are equal.

Necking

Process whereby layers start to thin at points of weakness during extension.

Negative flower structure

A zone of faults that steeped downwards and merge into a single fault or shear zone at depth, in which central blocks are offset downwards; typical of transtensional and strike-slip faults.

Neotectonics

The study of recent fault movements.

Newtonian (viscous) deformation

Deformation in which the strain rate is proportional to the stress.

Non-coaxial deformation

Deformation in which the strain axes vary in orientation relative to the rock material over time.

Non-cylindrical fold

A fold in which there is no line that lies parallel to all parts of the surface, so there is no fold axis. Cross-sections intersecting the fold at different points show contrasting geometries.

Non-penetrative fabric

A fabric that is not present everywhere in the rock, when observed at a given scale. Individual fabric planes or lines can be counted and the spaces between them can be discerned.

Non-rigid deformation

Dilation and distortion

Nonconformity

An unconformity formed by the contact between younger sedimentary strata deposited upon an eroded surface of older crystalline rock.

Normal stress

The part of the stress (or traction) on a plane that acts perpendicular to the plane.

Oblate

The shape of an ellipsoid with one axis much shorter than the other two. Informally, a "pancake".

Oblique-slip fault

A fault that shows both significant dip slip and significant strike-slip.

Offset

Difference in the cutoff location of a surface on either side of a fault; an informal term for separation.

Onlap

The relationship of successively younger beds that extend farther geographically onto an unconformity surface, generally produced by progressive burial of topography during transgression.

Orientation

The angles between a structure and a frame of reference (typically defined by the north and vertical directions)

Orogenic belt

Regions where the Earth's lithosphere has undergone shortening as a result of plate movements; usually mountainous, or mountainous in the past.

Orthographic projection

A projection method in which structures are projected perpendicularly onto a sheet of paper, often accompanied by folding line constructions.

Outcrop

A region of exposed rock at the present-day erosion surface.

Outcrop map

A map on which observations of exposed rock types and structures are recorded.

Outcrop-scale (Mesoscopic) structure

Structure visible in one view at the Earth's surface without optical assistance.

Outlier

A region on a geologic map where younger strata are completely surrounded by older strata.

Overstep

A relationship involving strata below an unconformity, that describes the way the younger succession rests on a variety of units in the lower succession.

Paleogeologic map

A map of subcrop units below and unconformity; the geologic map that would be produced if all rocks above an unconformity were stripped away.

Paraconformity

A disconformity where the only evidence for a time-gap is from detailed paleontological investigation.

Parallel fold

A fold in which the thickness of a layer (measured perpendicular to the layer boundaries) is constant.

Pascal

A force concentration of 1 Newton per square metre

Passive continental margin

A transition or boundary between continental and oceanic lithosphere that does not coincide with a plate boundary.

Penetrative fabric

A fabric that is present everywhere in the rock, as far as can be observed at a given scale. Individual fabric planes or lines cannot be counted.

Phyllitic foliation

Penetrative foliation intermediate between slaty cleavage and schistosity. There is no universal agreement on the definition, but typically defined by mineral grains between 0.1 and 1 mm diameter.

Piercing point

The point where an older linear feature intersects a fault.

Pillows

Balloon-like structures formed by rapid chilling of lava erupted under water.

Pitch (rake)

Orientation of a line that lies in a plane, measured from the strike direction, within the plane.

Planar surface

A surface with constant orientation (strike and dip); contours are equally spaced, parallel, straight lines.

Plate tectonics

A theory describing the large-scale movements of the the lithosphere using simple mathematical and geometrical methods to describe the movement of rigid plates.

Plume (Plumose) structure

Feather-like and concentric markings on joint surfaces produced during fracture propagation.

Plunge

Value of inclination of a line, measured downward relative to horizontal.

Pole to plane

A line that is perpendicular to a given plane.

Porphyroblast

A large mineral grain in a metamorphic rock that has grown during metamorphism to be larger than the surrounding material.

Porphyroclast

A large mineral grain in a metamorphic rock that is surrounded by finer-grained material produced by grain-size reduction during deformation.

Positive flower structure

An array of downward-steepening faults with similar strike, in which central blocks are offset upwards relative to the surrounding area, typical of transpressional and strike-slip faults.

Pressure

The state of stress in a stationary fluid, or the mean stress.

Pressure solution

A phenomenon whereby minerals in a rock are selectively dissolved in response to stress.

Pressure solution cleavage

A fabric defined by planar domains that originated as a result of pressure solution.

Primary fabric

A fabric that originated as the rock is formed.

Primary structure

A geologic structure formed at the same time as the rock in whichit is found.

Primitive

The outer circle on a stereographic projection. Represents a horizontal plane.

Principal planes of stress

Three mutually perpendicular planes that experience no shear stress.

Principal stresses

Three normal stresses acting along the poles to the principal planes of stress

Principle of Original Horizontality

The principle that most stratified rocks were deposited in layers approximately parallel to the Earth's surface.

Principle of Superposition

The principle that stratified rocks form with the oldest layers at the bottom, and youngest at the top.

Profile plane

The plane perpendicular to a fold axis.

Progressive simple shear

A type of noncoaxial flow in which a single plane (the shear plane) undergoes no rotation, dilation, or distortion; typical of shear zones.

prolate

The shape of an ellipsoid with one axis much longer than the other two. Informally, a "cigar".

Protolith

The original rock from which a metamorphic rock was formed by the action of heat, pressure, and deformation.

Pseudotachylite

Material melted by heating during fault movement. Is typically dark and very fine grained or glassy.

Pull apart basin

A localised subsiding area formed at a releasing bend on a strike-slip fault.

Pure shear

A special type of coaxial deformation in which there is no dilation and in which the intermediate strain axis stays the same length.

pure strain

Coaxial deformation: deformation in which the rock material is not rotated relative to the strain axes.

Quadrants

A method of measuring bearings, popular in the United States, where angles are specified clockwise or counterclockwise from N or S, towards either E or W. E.g. S37E

R'-shears

Antithetic Riedel shears.

R-shears

Synthetic Riedel shears.

Radial joint

Joint formed in outside an igneous intrusion. Orientation is approximately perpendicular to the boundary of the intrusion.

Rake (pitch)

Orientation of a line that lies in a plane, measured from the strike direction, within the plane.

Ramp

In fault terminology, a region where a fault cuts across layers in the wall rocks.

Refolded folds

Folds that have been subject to a second folding event, producing a fold interference pattern.

Regression

The retreat of the sea from the land surface.

Relay ramp

A region of distortion between the tips of two faults, where slip is transferred from one fault tip to another.

Releasing bend

A bend in a strike-slip fault that produces a component of extension.

Representative fraction

The scale of a map stated as a ratio of the length of a feature on the map to the length of the same feature in the real world.

Restraining bend

A bend in a strike-slip fault that produces a component of shortening.

Reverse drag fold

An obsolete term for a rollover fold or fault bend fold formed in the hanging wall of a listric normal fault.

Ribs

Concentric ridges, approximately perpendicular to hackles on a joint surface. Part of plumose structure.

Riedel fracture (Riedel shear)

Small fractures that develop in response to stresses in fault walls during fault propagation and movement. Rieldel shears are typically oriented at ~15 and ~75° to the main fault.

Right-hand rule

An orientation-measuring convention for planes. When facing the strike direction, the plane dips your right. (Or, dip direction is 90° clockwise from the right-hand-rule strike direction.)

Rods

Linear fabric elements that are elongated, continuous domains.

Rollover anticline

A fault bend fold formed in the hanging wall of a listric normal fault.

Roof thrust

The upper flat of a thrust duplex structure.

Rotation

Change in orientation, typically measured in degrees, about a particular axis of rotation.

Rotational deformation

Deformation during which the strain axes have rotated.

S-plane

Foliation in a shear zone, oriented oblique to the shear zone boundary, representing less deformed regions; from the French word "schistosité".

S-tectonites

A strong secondary planar fabric or foliation. (The S is for 'schistosity'.)

Scalar

A physical quantity that can be represented by a single number.

Schistosity

Penetrative foliation defined by mineral grains coarser than ~1 mm. Coarser-grained version of slaty cleavage.

Secondary structure

A structure formed well after the rock in which it is occurs.

Section balancing

Preparation of two consistent cross-sections showing the geometry before and after deformation. An important part of checking cross-sections through thrust belts.

Separation

The distance between two fault cutoff lines, measured in a specified direction on a fault surface.

Sequence

A package of strata bounded above and below by unconformities.

Shatter cone

A conical joint surface diagnostic of impact structures, often decorated with plumose markings.

Shear fracture

A fracture where the two walls have slid past each other. (More or less synonomous with a fault, but typically used for small-scale features of the Earth and of experimentally deformed rocks.)

Shear stress

The part of the stress (or traction) on a plane that acts parallel to the plane.

Shear zone

The ductile equivalent of a fault zone. A belt of ductile deformation across which movement has caused significant offset between the two sides. Shear zones are typically formed at depths greater than brittle faults.

Sheath fold

A fold having a strongly curved hinge, so that the geometry resembles a finger of a glove. (Sometimes called condom folds.)

Sigma porphyroclast

A structure formed by foliation that sweeps around a porphyroclast forming curved, rhombic shape, indicating the sense of shear.

Sill

A tabular igneous intrusion where magma has intruded parallel to strata in the host rock.

Simple crater

A crater with with simple bowl shape and raised rims. Usually less than 5 km in diameter.

Simple shear

A type of non-coaxial deformation in which particles move along lines parallel to a single plane

Sinistral

Left-lateral movement: relative to an observer looking toward a fault or shear zone, the far side appears to have moved left.

Slickenlines

Scratches (striae) or fibres on the fault surface. Indicate direction of net slip.

Slip

The displacement vector of a fault.

Slump structure

A soft sediment structure formed in sediments deposited on a slope that undergo catastrophic slope failure, and move under the influence of gravity. Beds may be tightly folded, boudinaged, or both.

Small circle

lines on a stereonet that reach from east to west, like lines of latitude.

Sole markings

Sedimentary structures, such as flute and groove casts, preserved when coarse sediment is deposited rapidly on a muddy substrate.

Stereogram

A stereographic projection of a geologic structure or structures. A powerful tool for solving geometric problems in structural geology.

Stereonet

A grid of curves, the 3-D equivalent of a protractor. Used to measure angles on a stereographic projection.

stishovite

A high pressure tetragonal polymorph of quartz, in which silicon is in octahedral coordination, surrounded by six oxygen atoms.

Strain

Change in size and shape (dilation and distortion).

Strain axes

Three mutually perpendicular lines in a strain ellipsoid representing the maximum, minimum, and intermediate stretches; also, the poles to three planes of zero shear strain.

Strain ellipse

The shape of a deformed circle that originally had unit radius.

Strain ellipsoid

The shape of a deformed sphere that originally had unit radius.

Strain partitioning

Deformation in which strain is heterogeneous and different parts of the rock show different parts of the strain history.

Strain rate

Strain per unit time.

Strain ratio

The ratio between the long and short axis of the strain ellipse, a convenient measure of the amount of distortion in two dimensions.

Stratified

Organised in layer (strata) that were originally horizontal.

Stratigraphy

The study of the organization and history of stratified rocks.

Stress

Force concentration or force per unit area; also, the concentration of all the forces acting at a point within the Earth.

Stress axes

The directions of the principal stresses; also, the directions of the poles to the principal planes of stress.

Stress ellipse

The envelope in a plane of all the stresses (tractions) acting at a point. Also, the ellipse having the principal stresses as its axes.

Stress ellipse (2-D) or Stress ellipsoid (3-D)

The envelope in 3D of all stresses (tractions) acting at a point. Also, the ellipsoid having the principal stresses as its axes.

Stretch

A measure of longitudinal strain equal to the deformed length divided by the original length.

Stretching lineation

Linear fabric defined by elongated domains, produced by extension.

Strike

Azimuth of a horizontal line that lies in a plane.

Strike separation

The distance along a fault, measured in the direction of fault strike, between two cutoff lines of the same severed surface.

Strike-slip fault

A fault in which the component of slip parallel to the fault strike exceeds that parallel to the fault dip.

Structural geology

The study of structures within the Earth and their origin; in practice, structural geology mainly focusses on secondary structures and the deformation processes that formed them.

Structure contour

A contour based on the elevation of a geological surface, separating higher and lower parts of the surface; a line joining points of equal elevation on a geological surface.

Subcrop

A feature on an unconformity surface formed where the unconformity cuts off (intersects) a older rock unit or surface.

Subcrop limit

A line on an angular unconformity surface making the boundary of an older unit that was partially removed by erosion at the unconformity surface.

Subsurface

The region below the Earth's topographic surface.

Suevite

A fine-grained rock with a breccia texture, consisting of a mixture of rock fragments, glass, and melt, produced during impacts of extra-terrestrial objects.

Surface trace

The line along which a geological surface intersects the topographic surface.

Surface trace (outcrop trace)

The intersection of a geological surface with the topographic surface.

Syncline

A fold where the younging direction is towards the centre of the fold.

Synform

A fold where the limbs dip towards the hinge and the fold closes downward.

Syntaxial vein

A vein where repeated cracking has occurred in the centre of the vein and mineral fibres are typically in crystallographic continuity with the grains in the wall rock.

Synthetic Riedel shears (R-shears)

Fractures that form at 15° to a fault, with the same sense of displacement as the fault.

Tabular mineral grains

Platy or flake-shaped mineral grains (e.g. mica) that are often aligned to produce a fabric.

Tectonic wedge

A pair of oppositely vergent thrusts that meet in the subsurface.

Tectonic window (Fenster)

On a geologic map, an area of footwall that is entirely surrounded by hanging wall.

Tectonics

The mathematical study of structures; commonly applied to large-scale movements of the lithosphere and the structures that these have produced (plate tectonics).

Tensor

A physical quantity that varies in magnitude with orientation, and can be represented by an ellipse or ellipsoid, or by a square matrix of numbers. (Strictly speaking this definition describes a 2nd-order tensor; 1st-order tensors are here referred to as vectors.)

Threading contours

The process of drawing contours separating higher and lower values.

Throw

The vertical component of dip separation.

Thrust regime

A stress regime in which the minimum principal stress is vertical. Reverse faults are common.

Tip line

The linear boundary at the edge of a fracture surface, separating fractured from unfractured rock.

Topographic contours

Contours that show the elevation and shape of the land surface. Contours that separate points of higher and lower elevation.

Topographic surface

The land surface of the Earth.

Trace

The line formed by the intersection of a geologic surface with the topographic surface or a cross-section.

Traction

Force per unit area; also known as stress.

Transform fault

A strike-slip fault that is also a plate boundary.

Transgression

The advance of the sea over the land surface.

Translation

Change in position

Transpression

A combination of strike-slip and shortening.

Transtension

A combination of strike-slip and extension.

Trend

The azimuth of a line, measured in the direction of downward plunge.

Trough point

The lowest point on the trace of a synform.

Trough surface

A surface containing multiple fold trough lines.

Unconformity

An ancient surface of erosion and/or non-deposition that indicates a gap in the stratigraphic record.

Variant feature

A feature in a fold that changes with orientation.

vector

A physical quantity that has magnitude and direction, and can be represented by an arrow.

Vein

An joint that is filled with minerals, typically deposited from groundwater.

Vergence

The direction in which rocks near the surface have moved relative to rocks deeper down.

Vertical exaggeration

Describes the distortion of a cross-section in which the vertical and horizontal scales are not equal. The vertical exaggeration is the ratio between the length of the representation of a vertical unit line and the representation of a horizontal unit line.

Viscous (Newtonian)

A deformation mode in which the strain rate is proportional to the stress.

Wrench regime

A state of stress in which the intermediate principal stress is vertical. Strike-slip faults are common.

Xenolith

A piece of host rock that is surrounded by an intrusion.

Zenith

The highest point on a spherical or curved surface.